Placing Numbers on Number Lines (B)

Name: _____ Date: _____ Score: _____

Draw a star at the place on the number line where you would find each number.

8

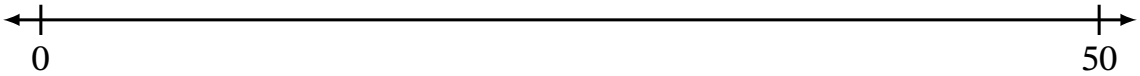

34

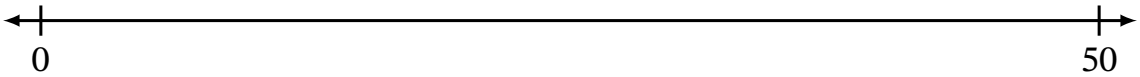

4

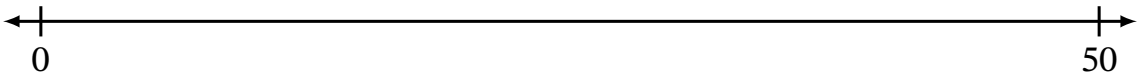

40

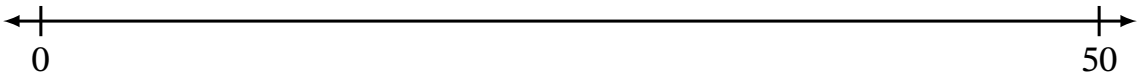

45

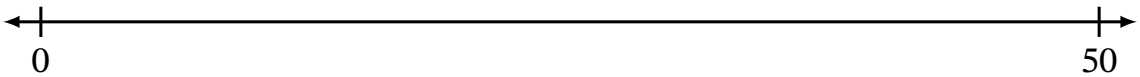

18

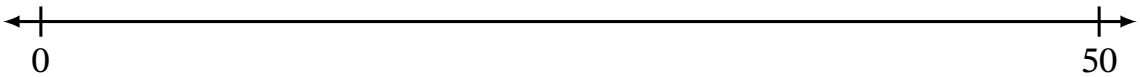

25

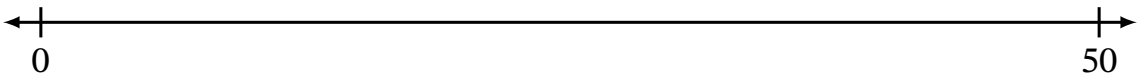

13

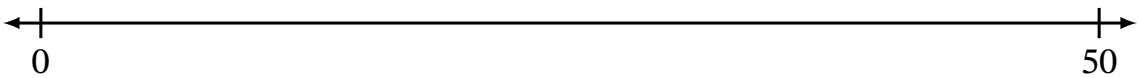

28

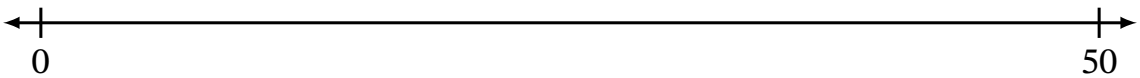

48

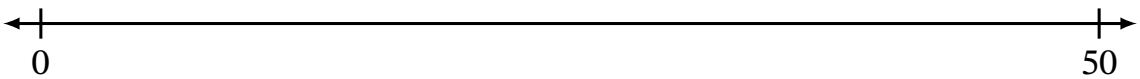

Placing Numbers on Number Lines (B) Answers

Name: _____ Date: _____ Score: _____

Draw a star at the place on the number line where you would find each number.

8

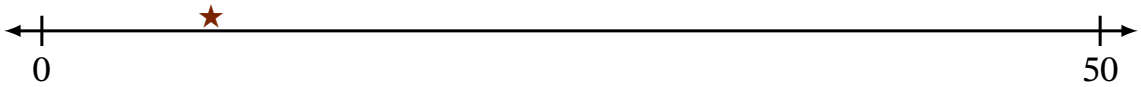

34

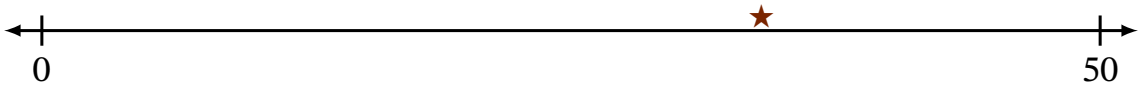

4

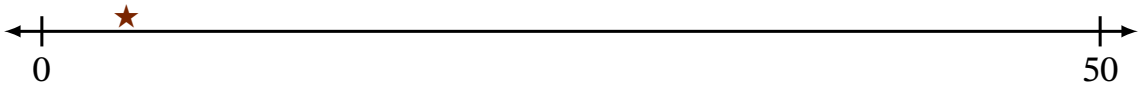

40

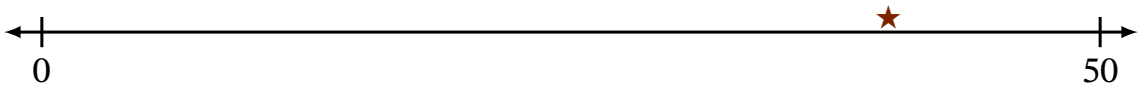

45

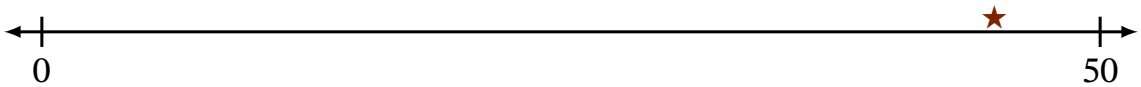

18

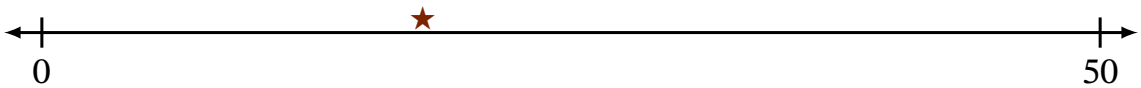

25

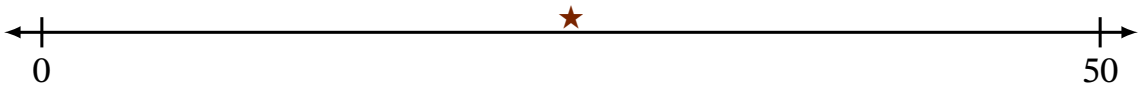

13

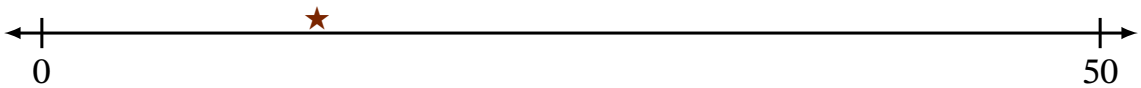

28

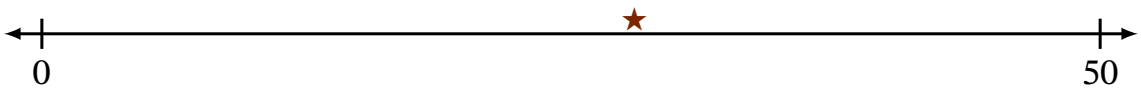

48

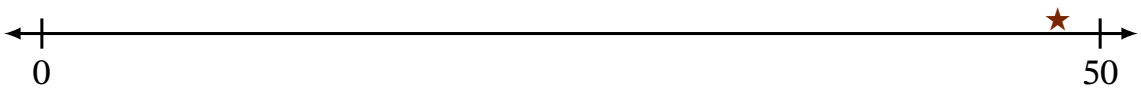