Placing Numbers on Number Lines (H)

Name: _____ Date: _____ Score: _____

Draw a star at the place on the number line where you would find each number.

70 000

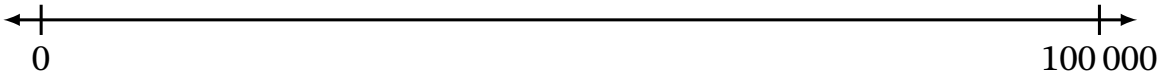

30 000

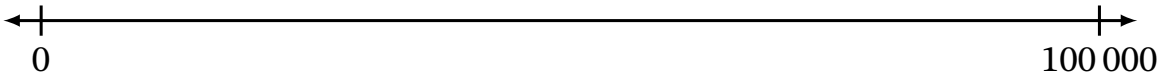

100 000

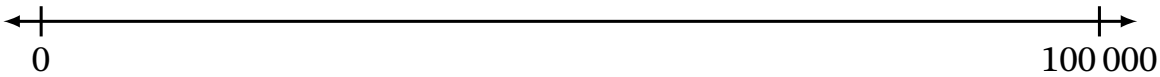

90 000

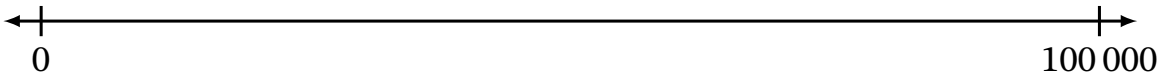

20 000

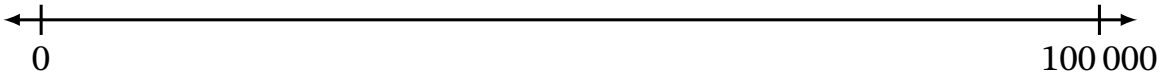

40 000

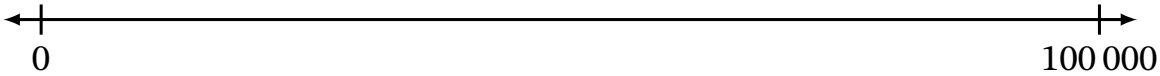

50 000

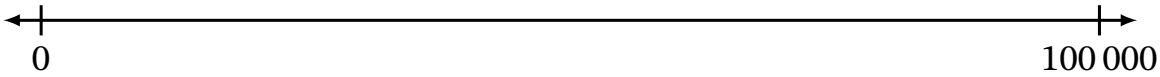

10 000

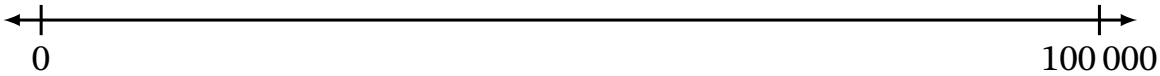

80 000

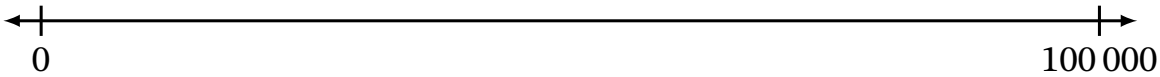

60 000

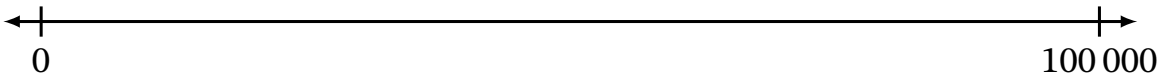

Placing Numbers on Number Lines (H) Answers

Name: _____ Date: _____ Score: _____

Draw a star at the place on the number line where you would find each number.

70 000

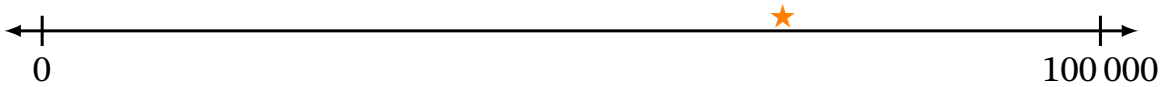

30 000

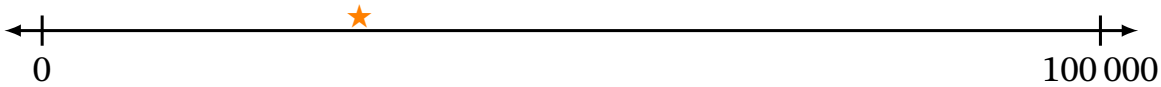

100 000

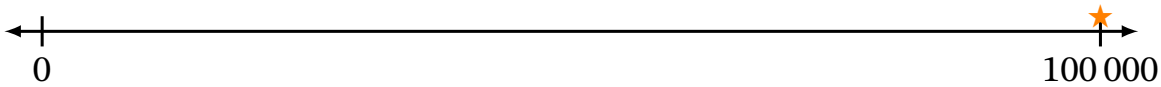

90 000

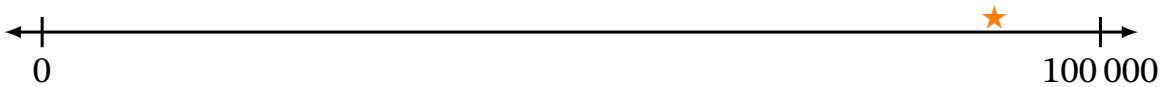

20 000

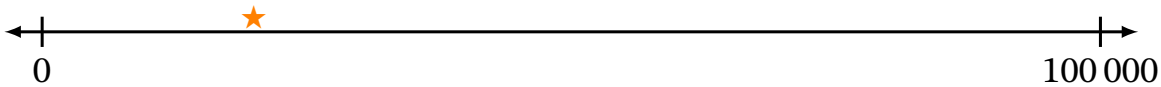

40 000

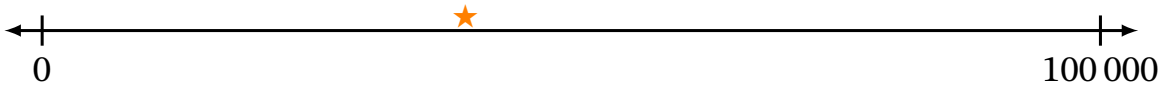

50 000

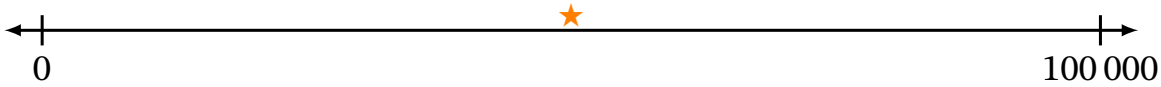

10 000

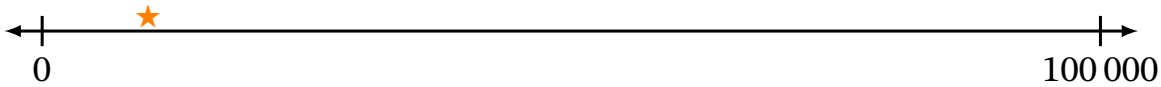

80 000

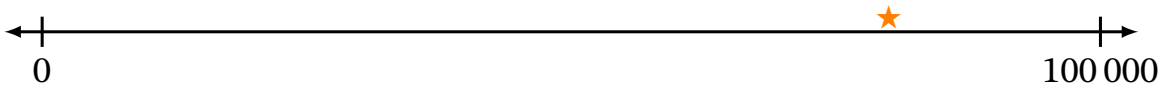

60 000

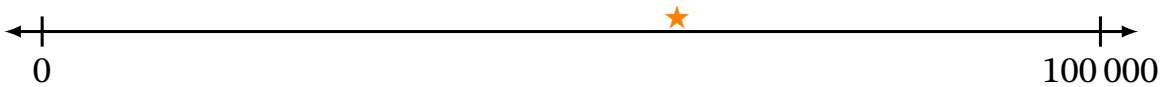