Placing Numbers on Number Lines (G)

Name: _____ Date: _____ Score: _____

Draw a star at the place on the number line where you would find each number.

30 000

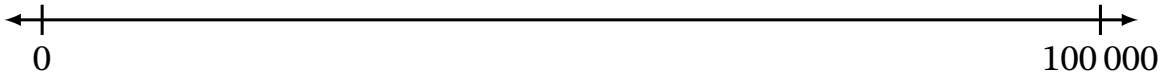

90 000

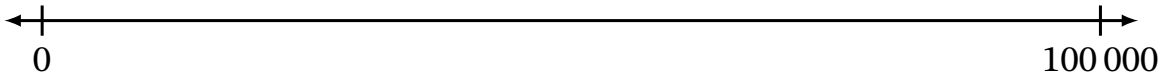

100 000

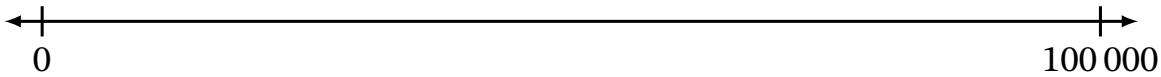

40 000

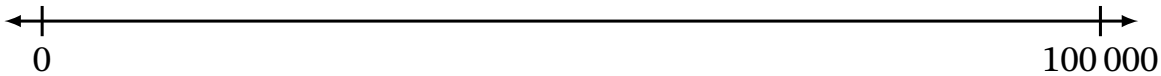

0

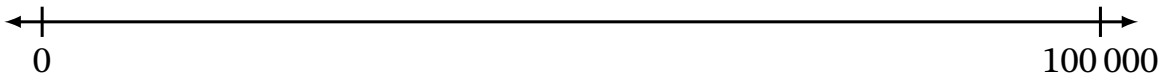

70 000

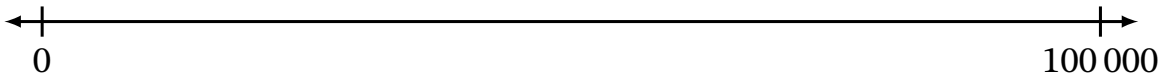

80 000

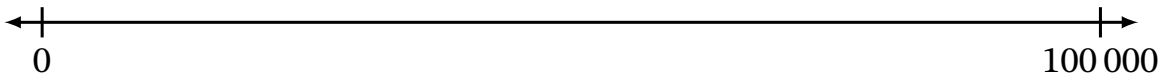

20 000

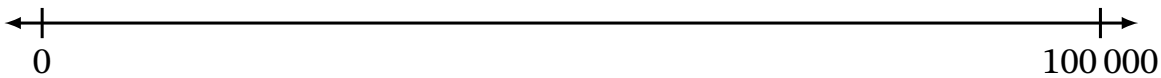

60 000

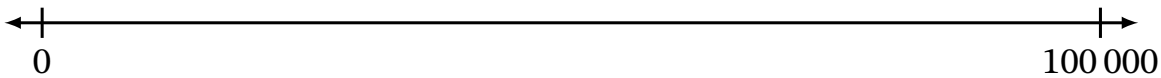

50 000

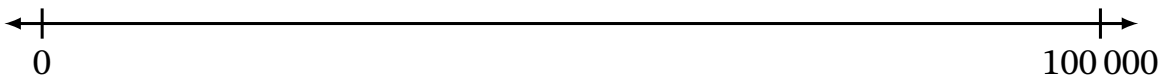

Placing Numbers on Number Lines (G) Answers

Name: _____ Date: _____ Score: _____

Draw a star at the place on the number line where you would find each number.

30 000

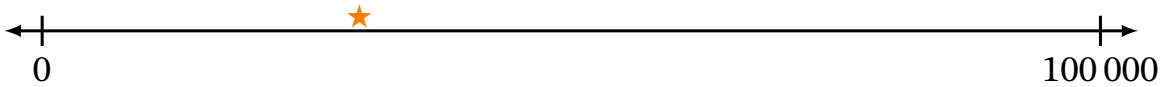

90 000

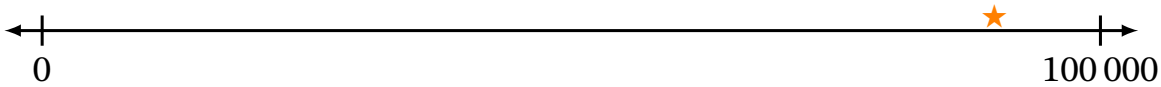

100 000

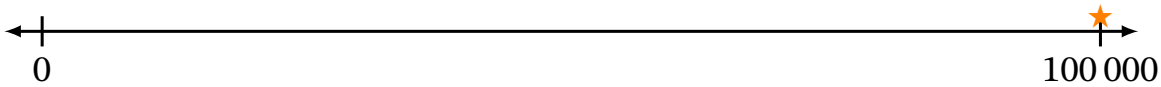

40 000

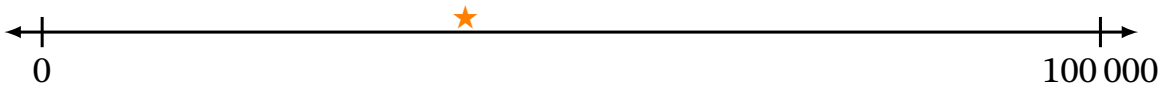

0

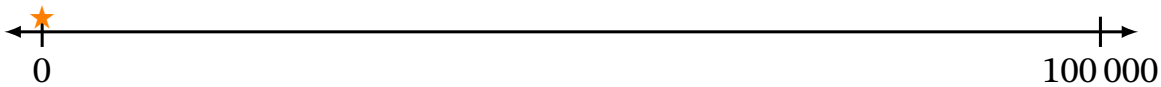

70 000

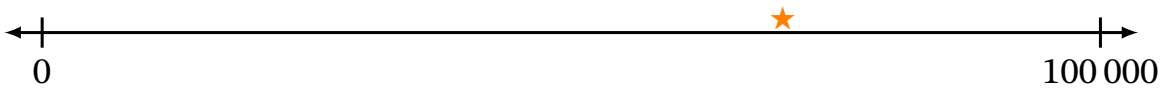

80 000

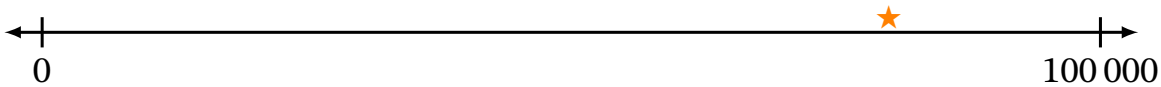

20 000

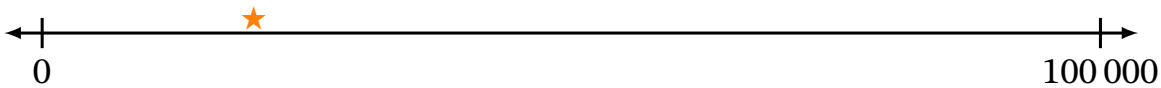

60 000

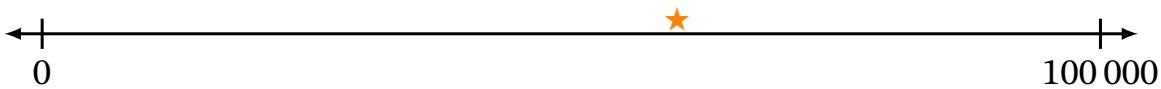

50 000

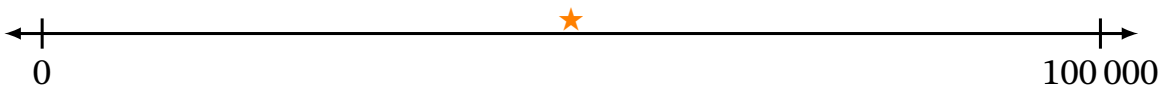