Placing Numbers on Number Lines (D)

Name: _____ Date: _____ Score: _____

Draw a star at the place on the number line where you would find each number.

0

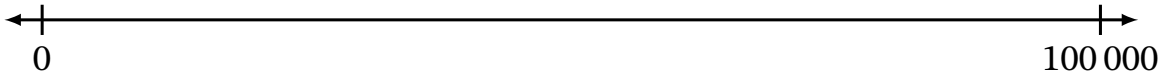

60 000

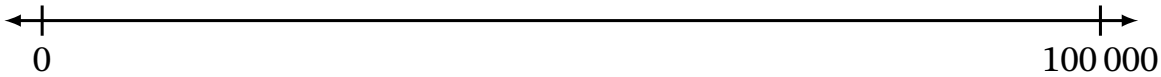

90 000

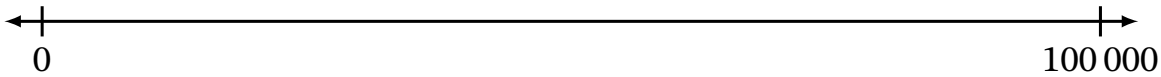

30 000

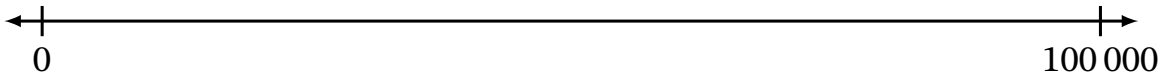

80 000

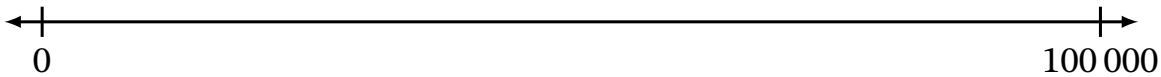

100 000

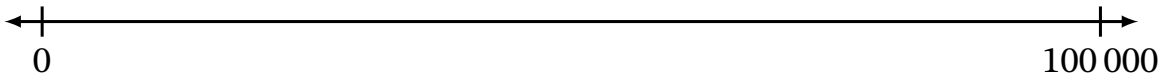

70 000

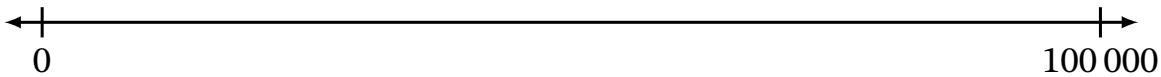

40 000

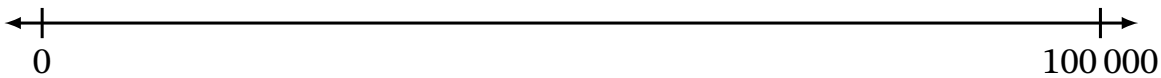

50 000

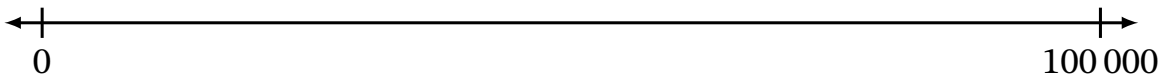

20 000

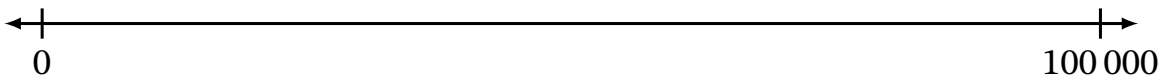

Placing Numbers on Number Lines (D) Answers

Name: _____ Date: _____ Score: _____

Draw a star at the place on the number line where you would find each number.

0

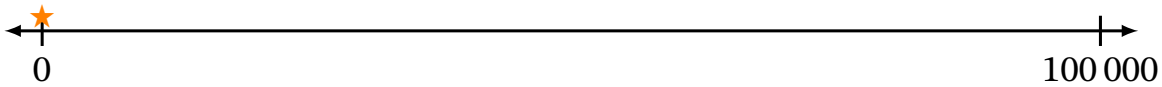

60 000

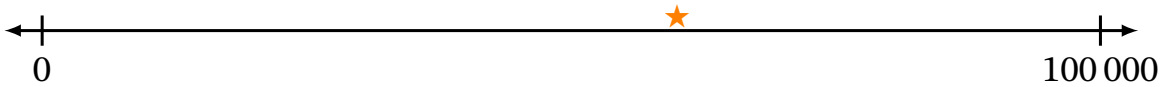

90 000

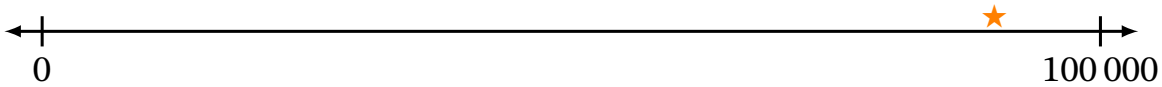

30 000

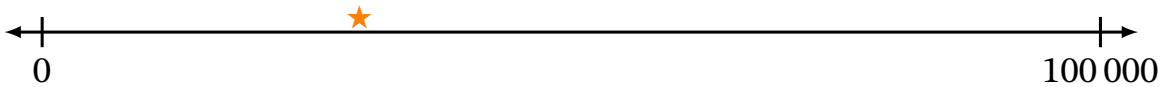

80 000

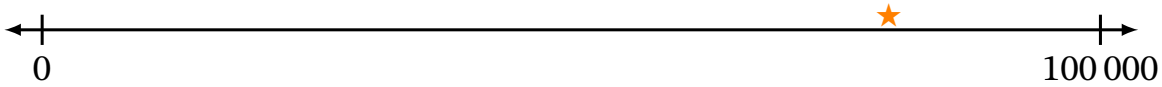

100 000

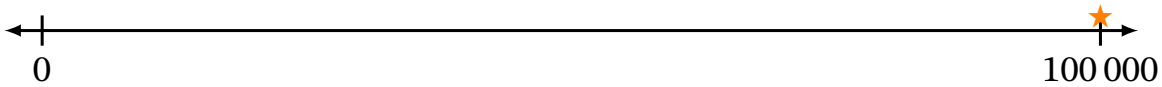

70 000

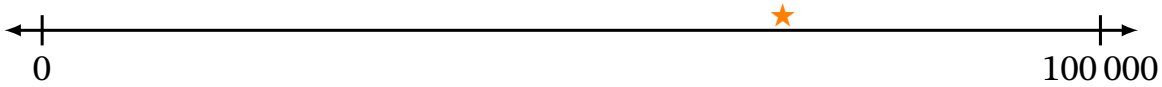

40 000

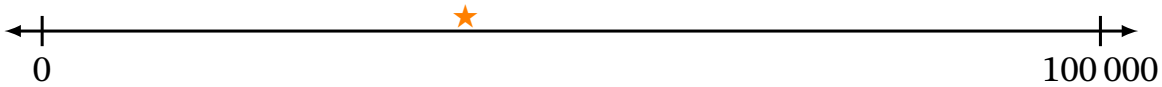

50 000

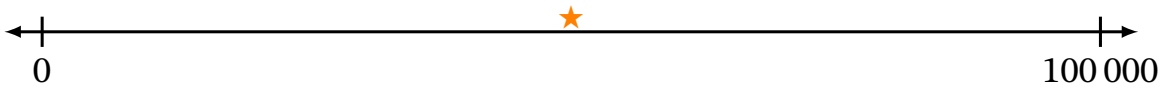

20 000

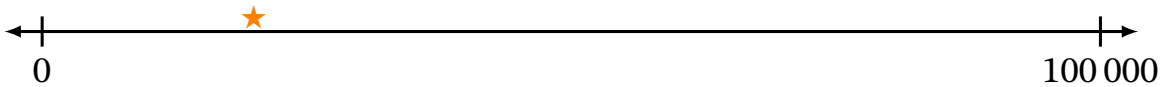