Placing Numbers on Number Lines (H)

Name: _____ Date: _____ Score: _____

Draw a star at the place on the number line where you would find each number.

100,000

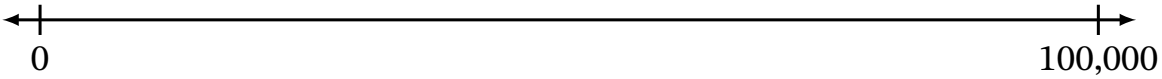

30,000

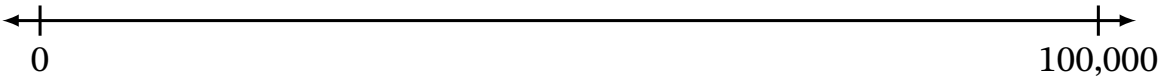

90,000

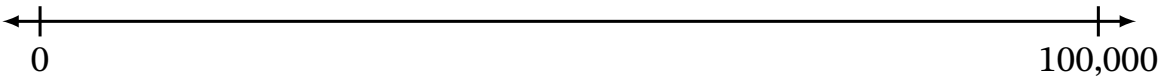

50,000

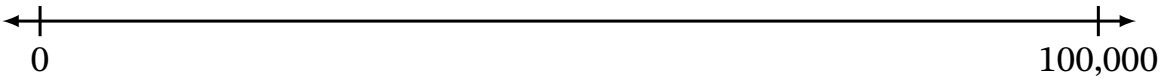

40,000

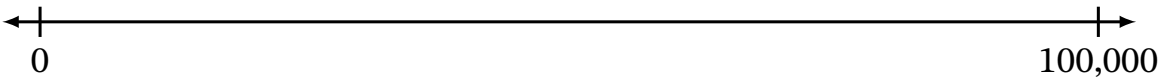

20,000

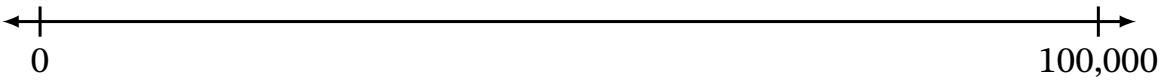

70,000

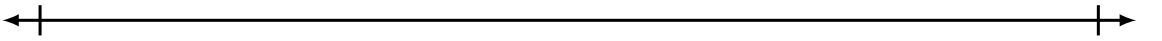

0

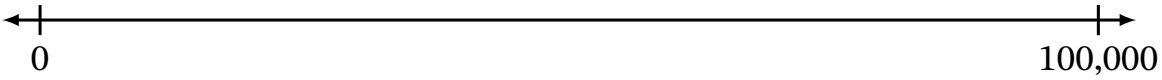

80,000

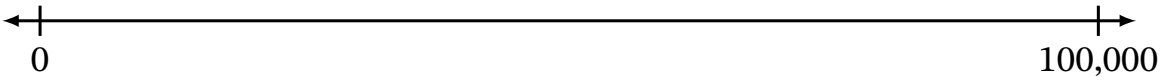

60,000

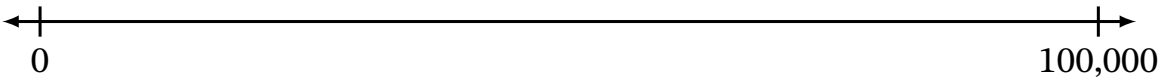

Placing Numbers on Number Lines (H) Answers

Name: _____ Date: _____ Score: _____

Draw a star at the place on the number line where you would find each number.

100,000

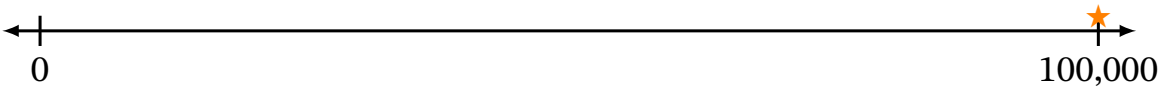

30,000

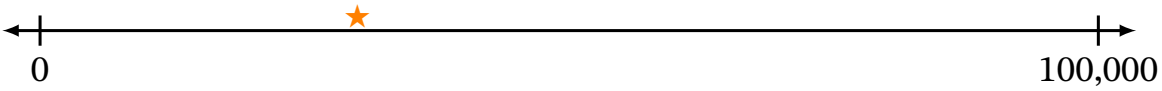

90,000

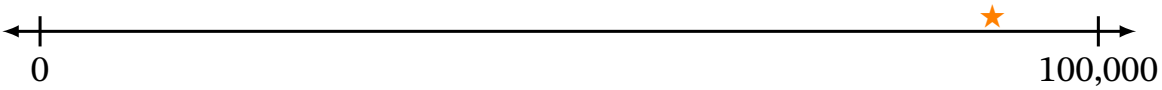

50,000

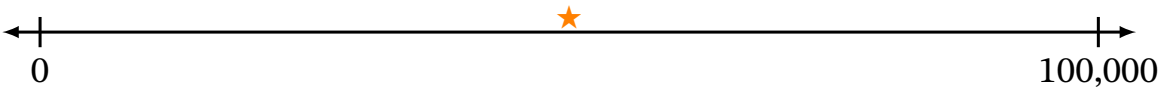

40,000

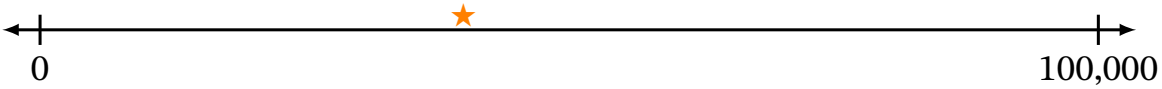

20,000

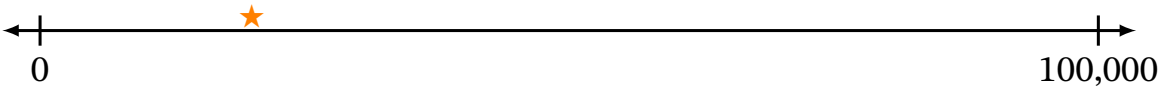

70,000

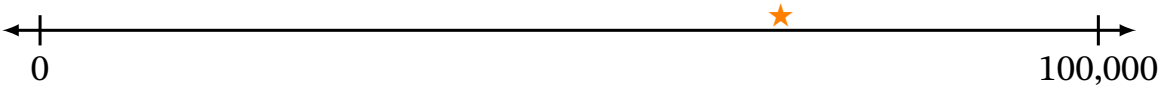

0

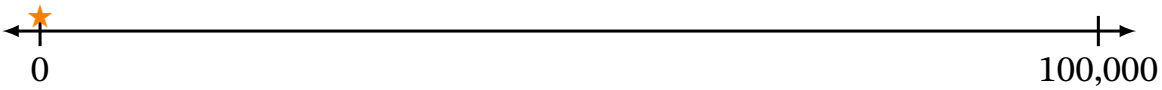

80,000

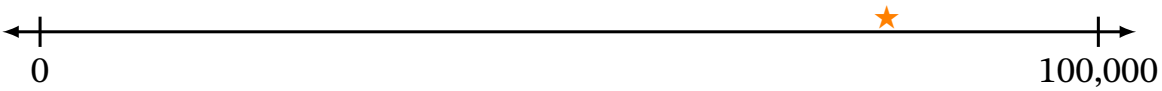

60,000

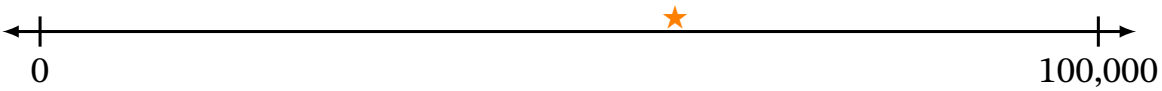