# Placing Numbers on Number Lines (F)

Name: _____ Date: _____ Score: _____

Draw a star at the place on the number line where you would find each number.

60,000

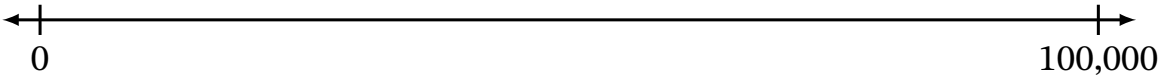


20,000

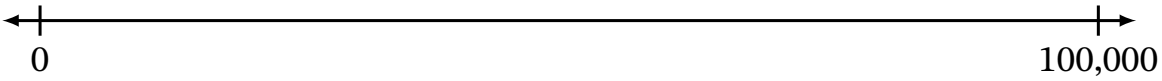


30,000

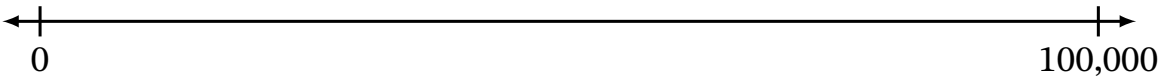


50,000

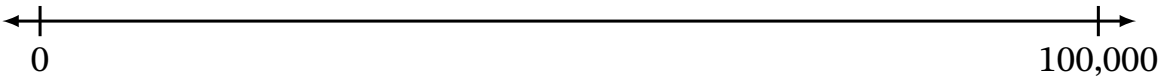


100,000

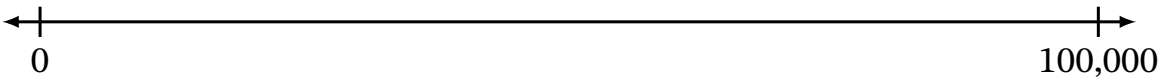


70,000

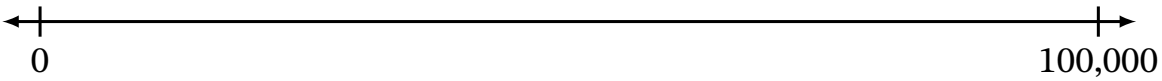


80,000

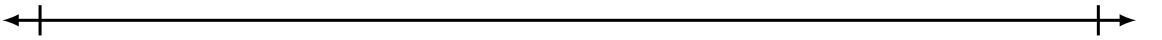


10,000

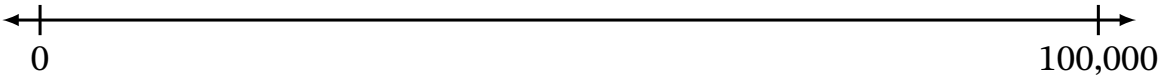


90,000

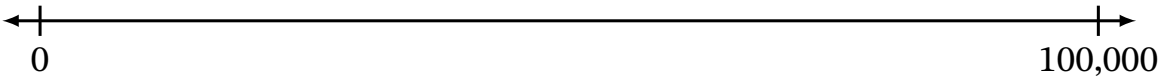


40,000

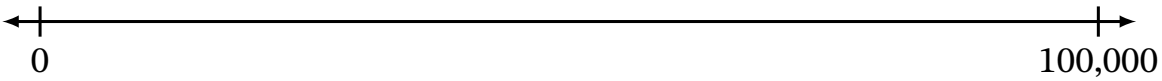

# Placing Numbers on Number Lines (F) Answers

Name: _____ Date: _____ Score: _____

Draw a star at the place on the number line where you would find each number.

60,000

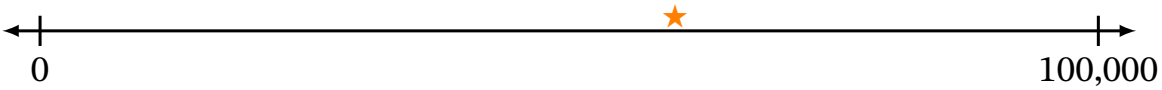


20,000

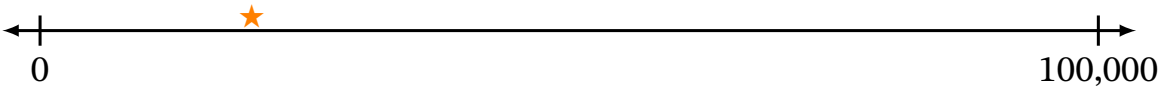


30,000

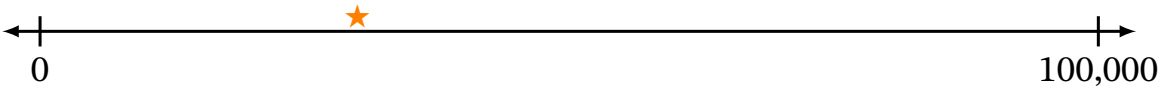


50,000

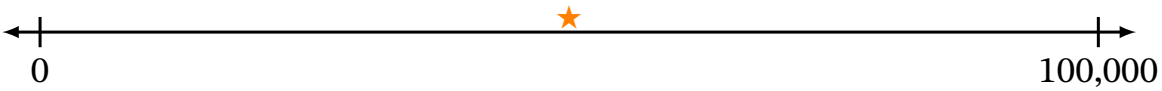


100,000

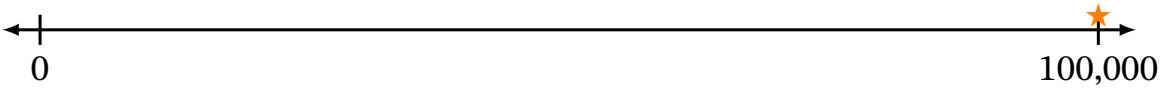


70,000

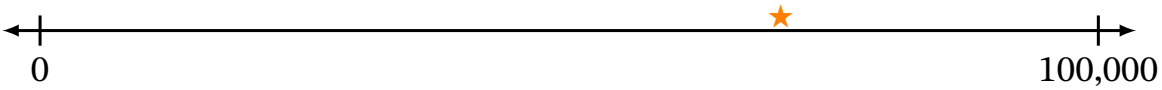


80,000

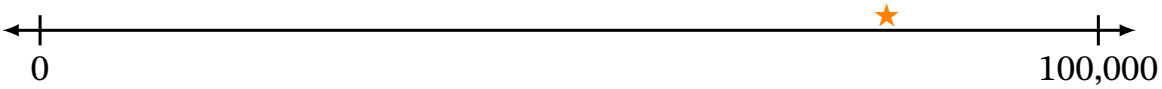


10,000

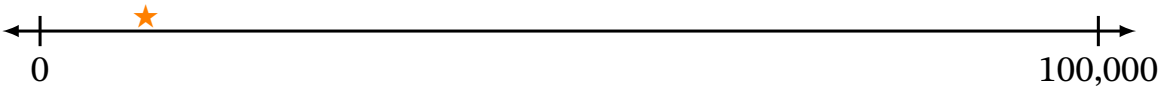


90,000

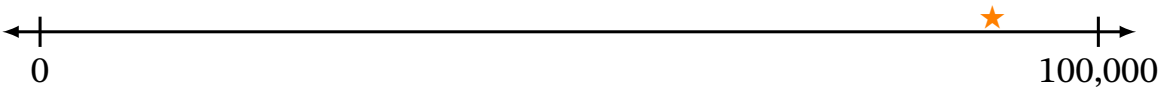


40,000

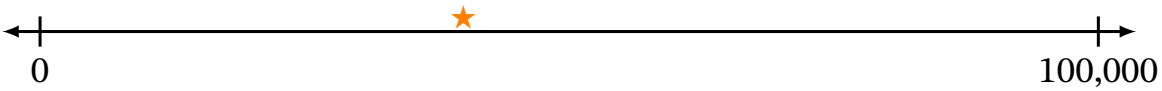