Placing Numbers on Number Lines (C)

Name: _____ Date: _____ Score: _____

Draw a star at the place on the number line where you would find each number.

20,000

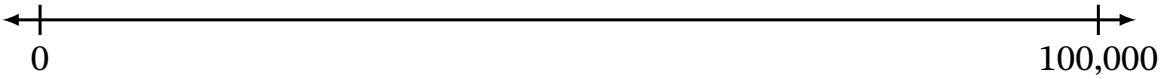

80,000

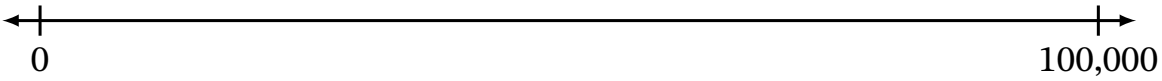

40,000

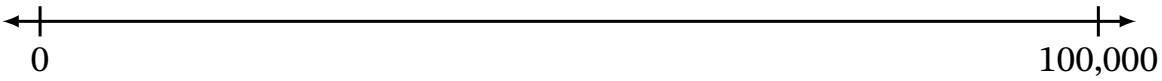

60,000

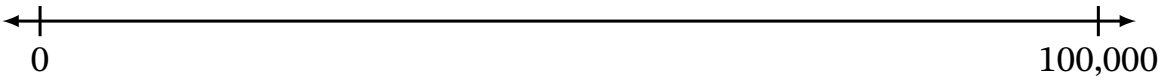

70,000

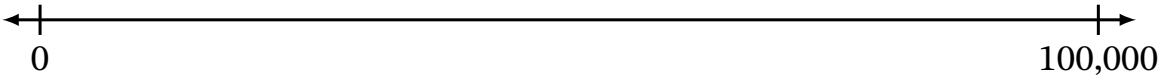

100,000

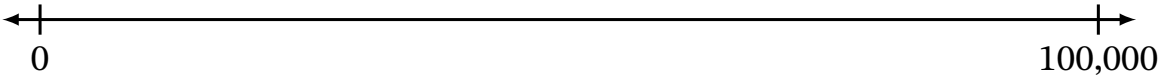

30,000

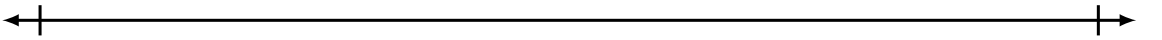

0

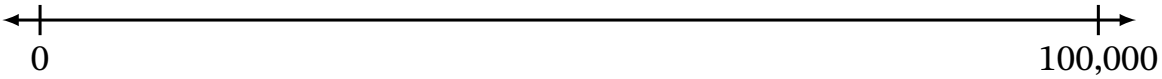

50,000

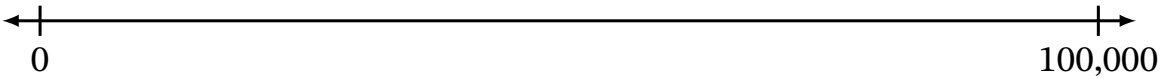

90,000

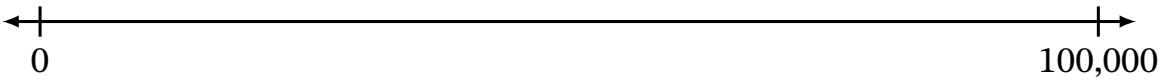

Placing Numbers on Number Lines (C) Answers

Name: _____ Date: _____ Score: _____

Draw a star at the place on the number line where you would find each number.

20,000

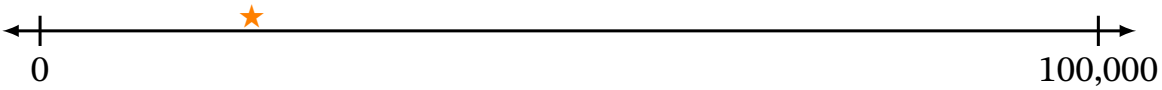

80,000

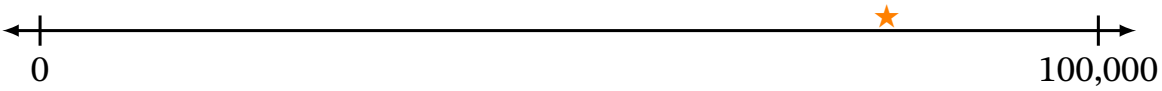

40,000

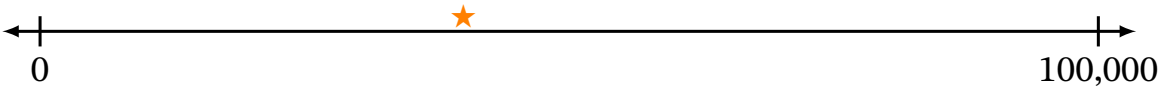

60,000

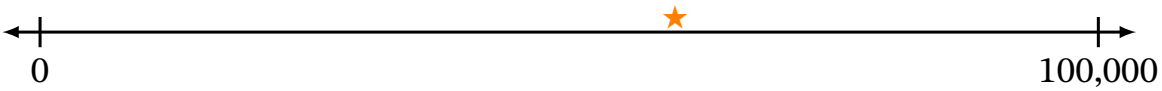

70,000

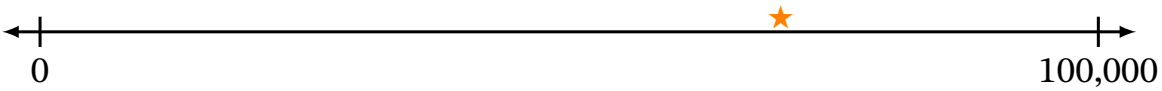

100,000

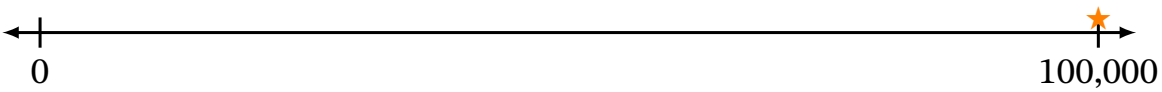

30,000

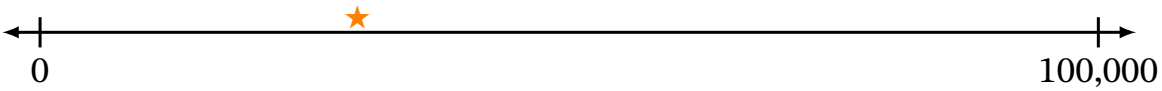

0

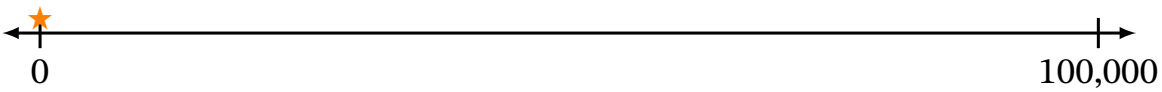

50,000

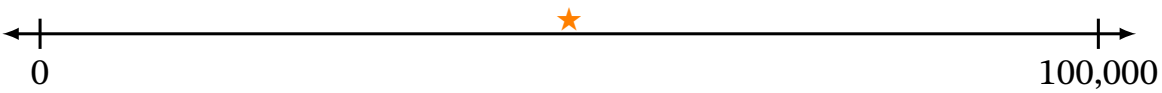

90,000

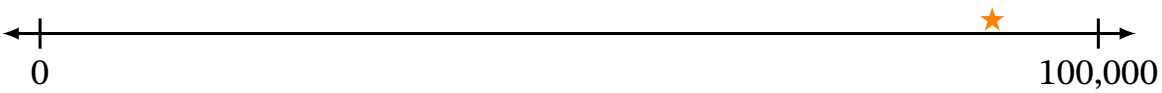