Placing Numbers on Number Lines (A)

Name: _____ Date: _____ Score: _____

Draw a star at the place on the number line where you would find each number.

40,000

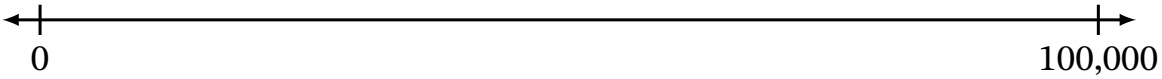

20,000

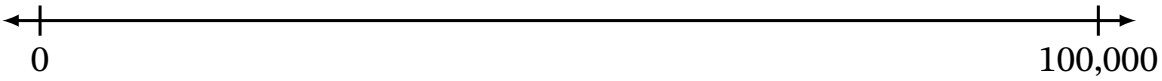

90,000

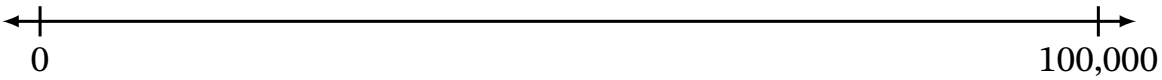

60,000

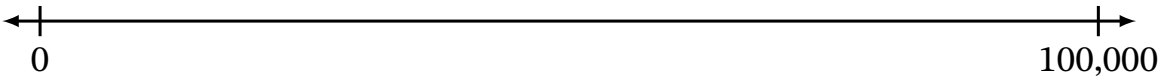

0

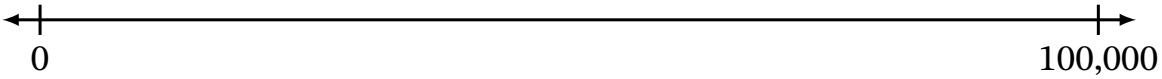

70,000

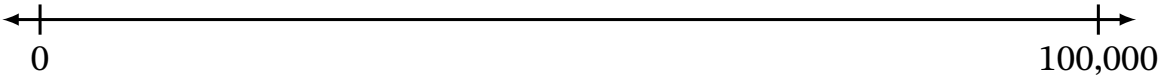

30,000

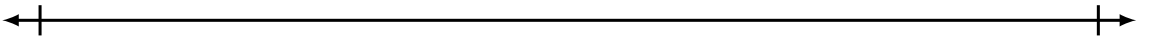

50,000

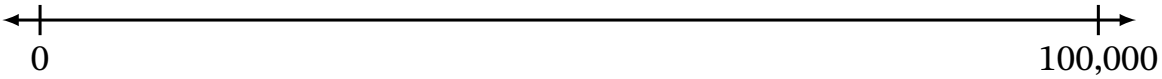

80,000

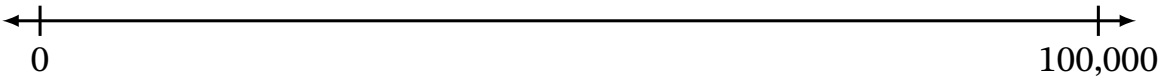

100,000

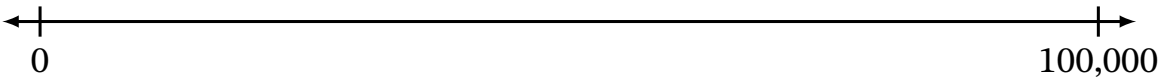

Placing Numbers on Number Lines (A) Answers

Name: _____ Date: _____ Score: _____

Draw a star at the place on the number line where you would find each number.

40,000

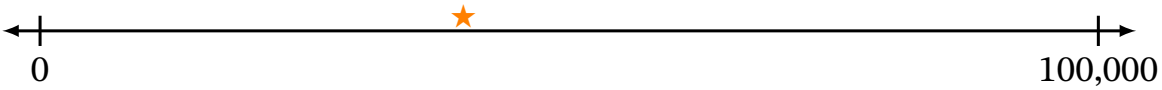

20,000

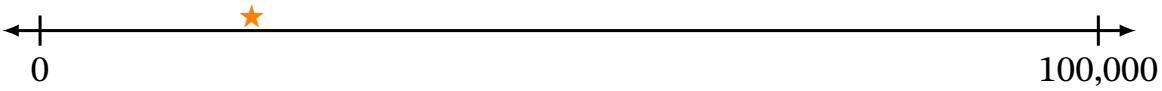

90,000

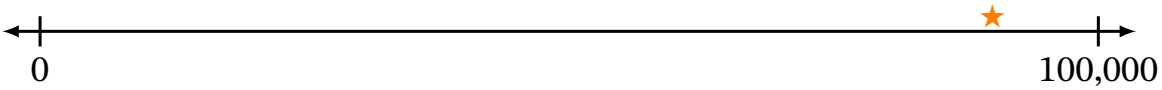

60,000

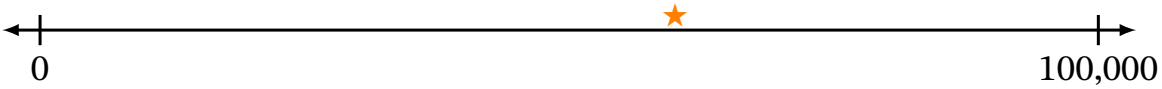

0

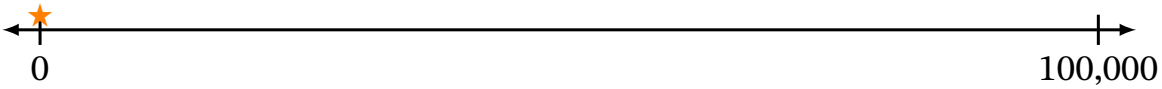

70,000

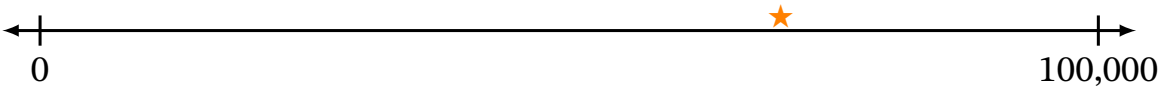

30,000

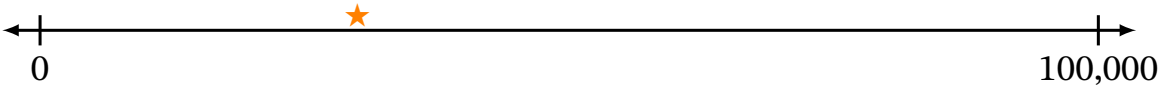

50,000

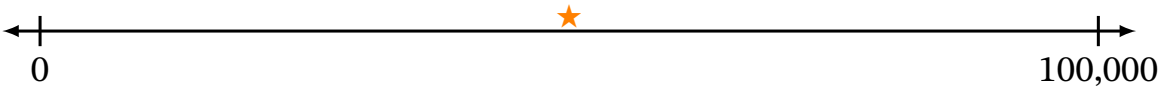

80,000

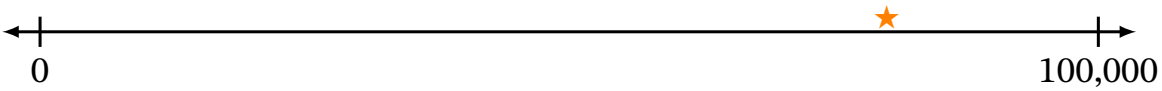

100,000

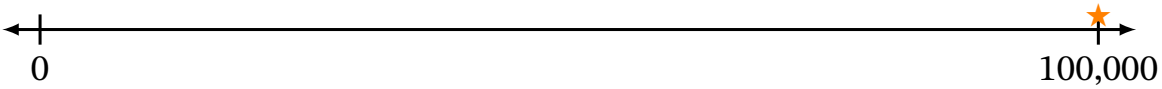