Placing Numbers on Number Lines (I)

Name: _____ Date: _____ Score: _____

Draw a star at the place on the number line where you would find each number.

8000

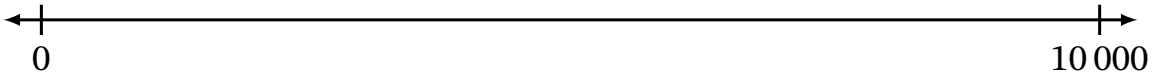

7000

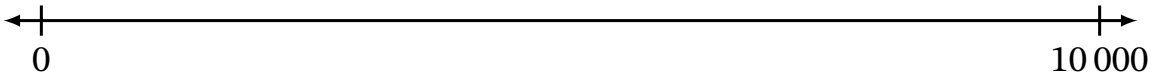

0

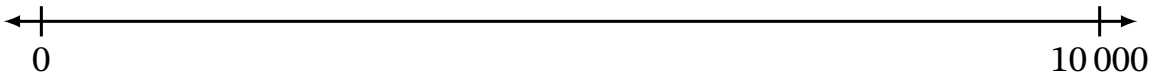

2000

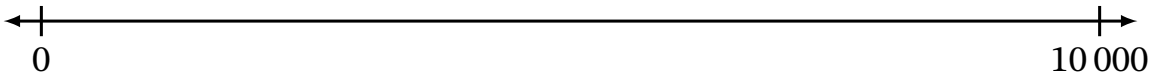

5000

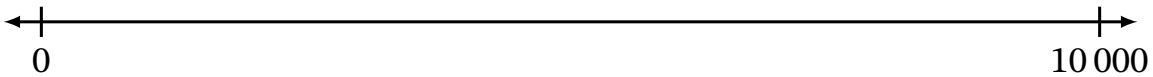

9000

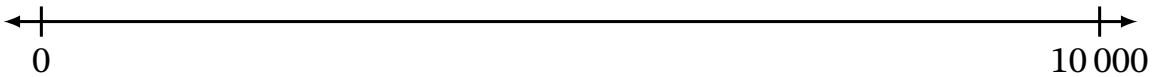

4000

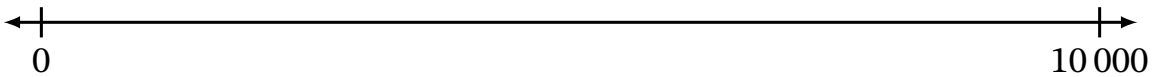

10 000

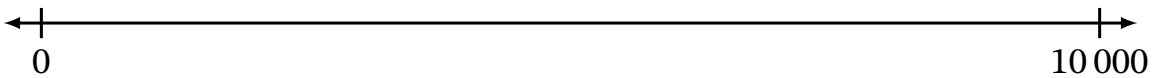

6000

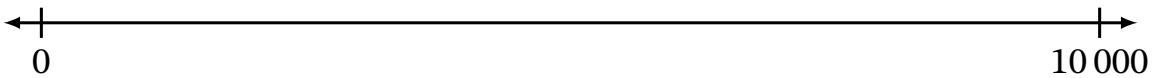

3000

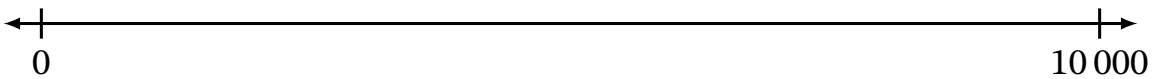

Placing Numbers on Number Lines (I) Answers

Name: _____ Date: _____ Score: _____

Draw a star at the place on the number line where you would find each number.

8000

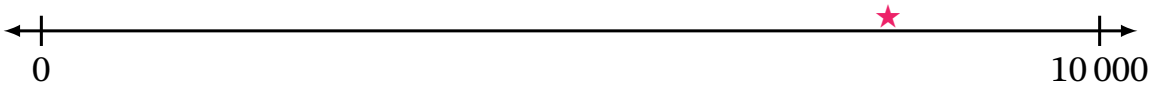

7000

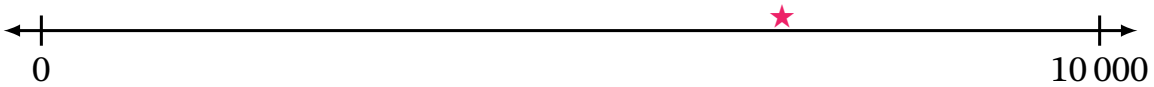

0

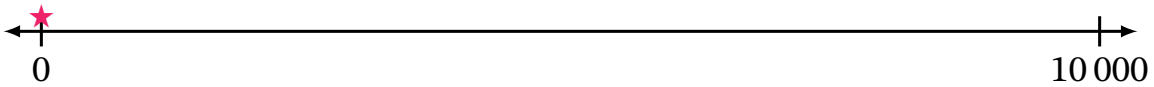

2000

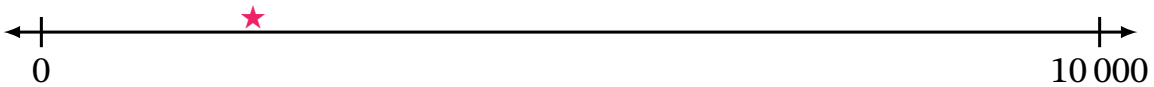

5000

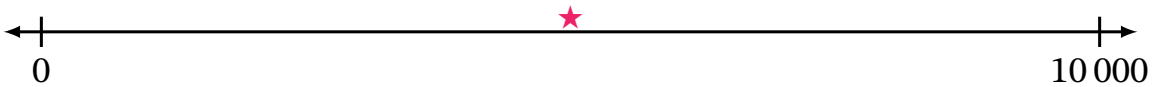

9000

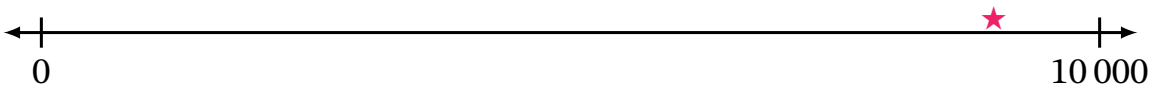

4000

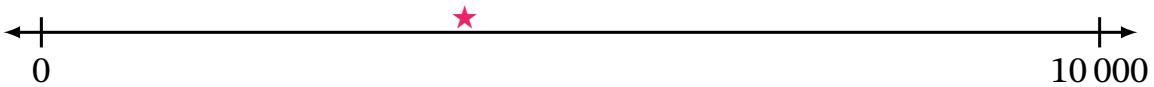

10 000

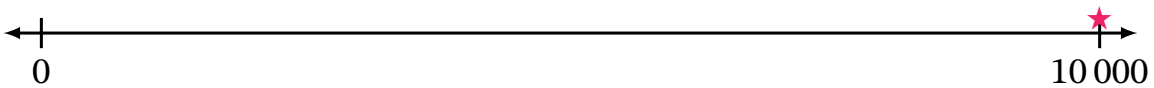

6000

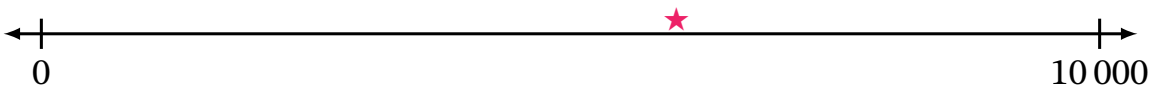

3000

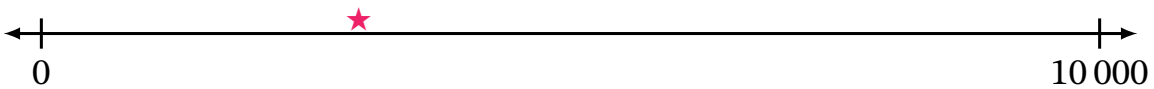