Placing Numbers on Number Lines (H)

Name: _____ Date: _____ Score: _____

Draw a star at the place on the number line where you would find each number.

2000

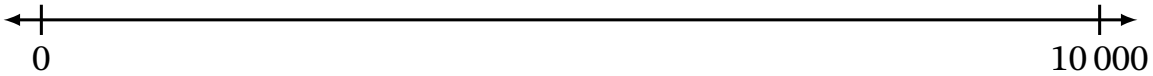

0

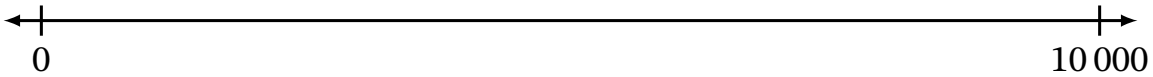

9000

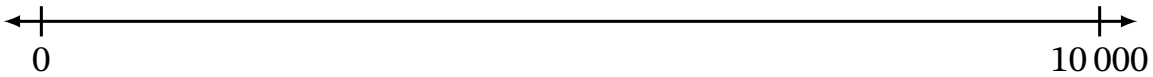

6000

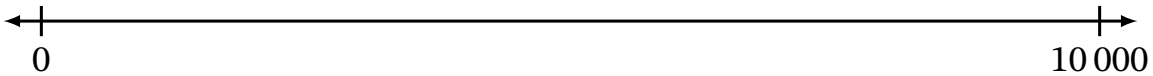

5000

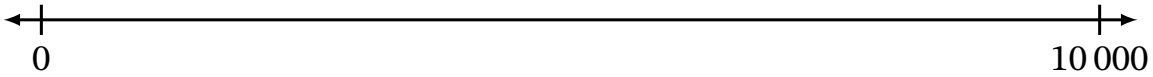

4000

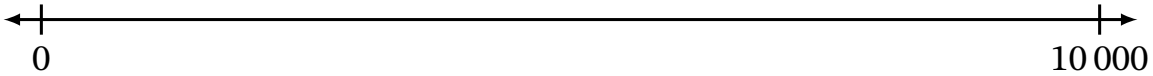

8000

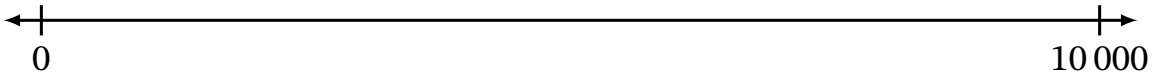

3000

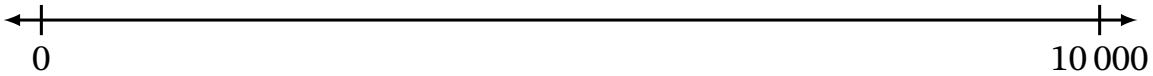

10 000

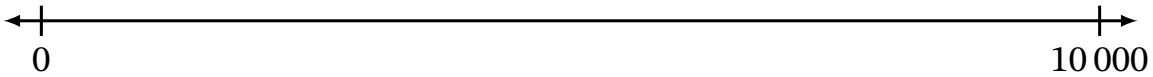

7000

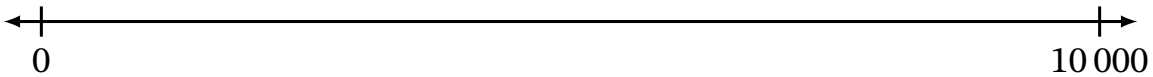

Placing Numbers on Number Lines (H) Answers

Name: _____ Date: _____ Score: _____

Draw a star at the place on the number line where you would find each number.

2000

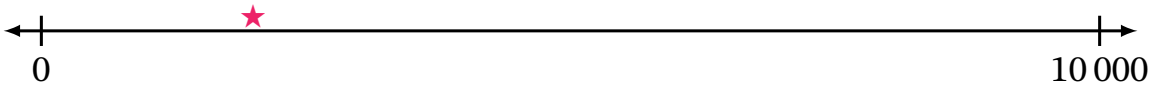

0

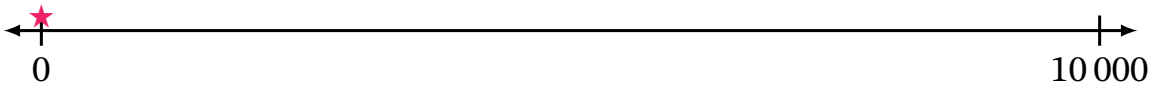

9000

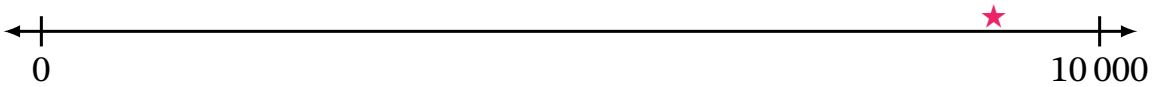

6000

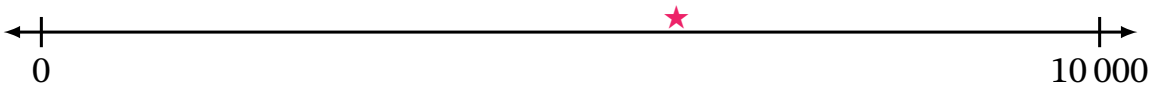

5000

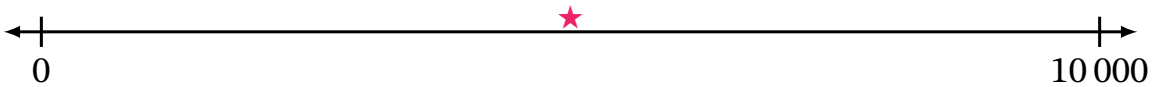

4000

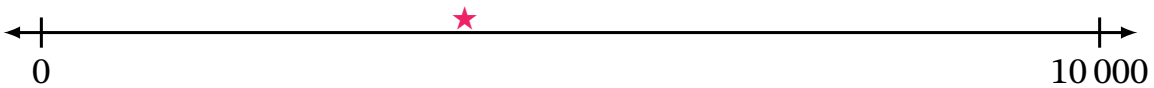

8000

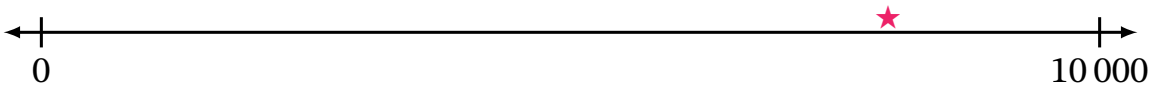

3000

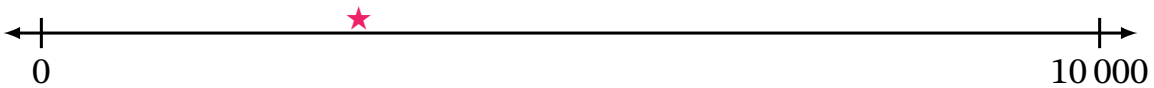

10 000

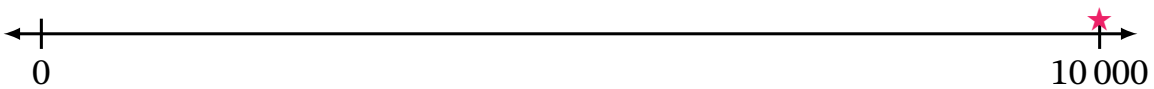

7000

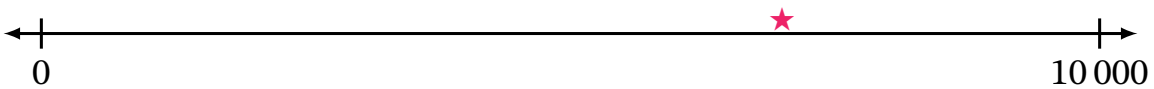