Placing Numbers on Number Lines (G)

Name: _____ Date: _____ Score: _____

Draw a star at the place on the number line where you would find each number.

7000

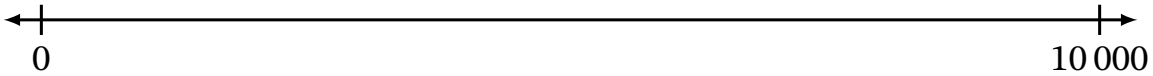

0

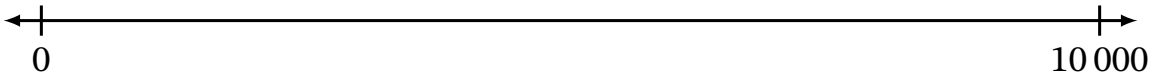

4000

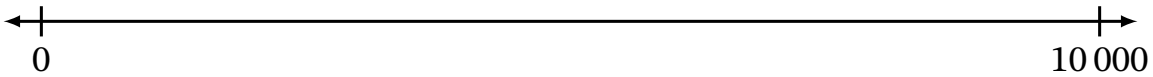

10 000

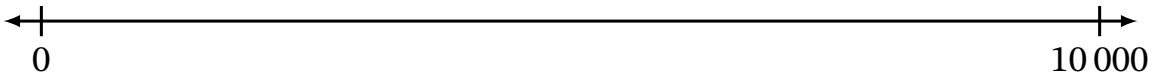

9000

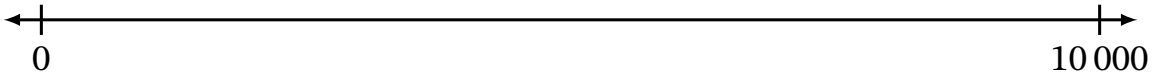

2000

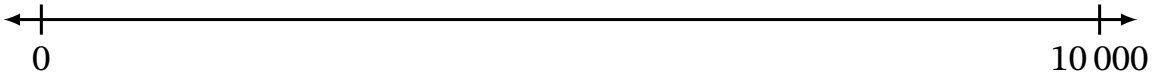

8000

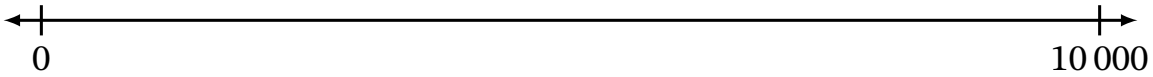

3000

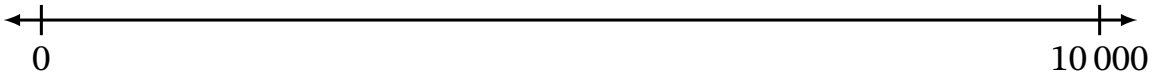

6000

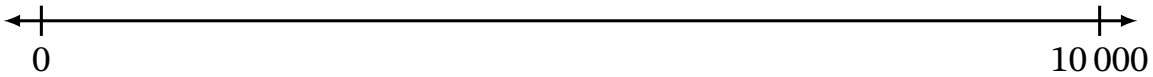

5000

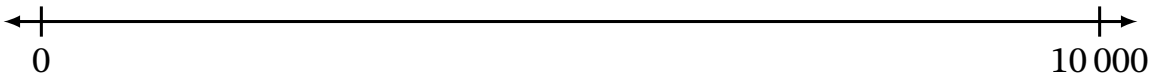

Placing Numbers on Number Lines (G) Answers

Name: _____ Date: _____ Score: _____

Draw a star at the place on the number line where you would find each number.

7000

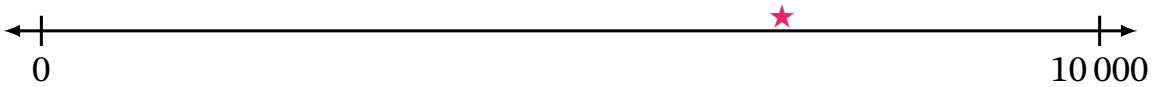

0

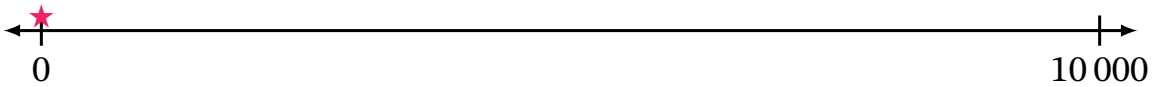

4000

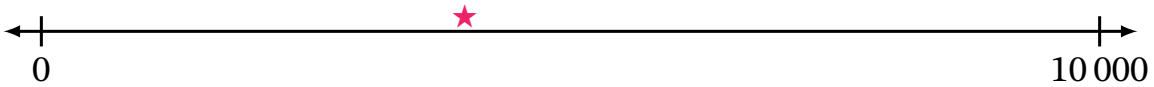

10 000

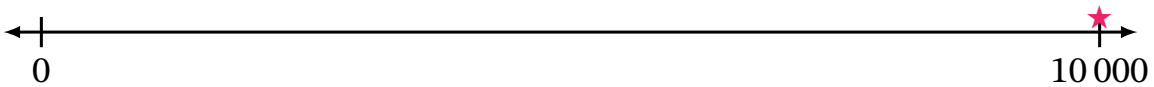

9000

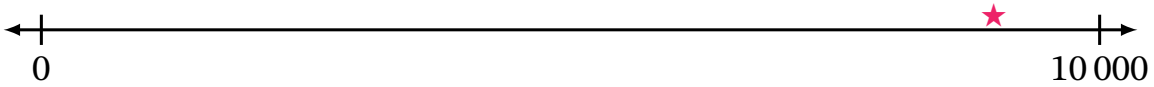

2000

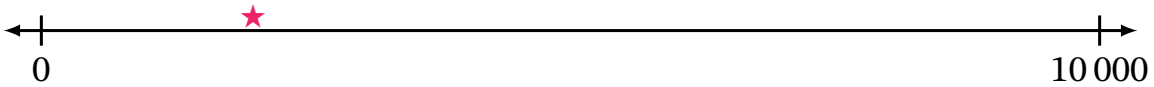

8000

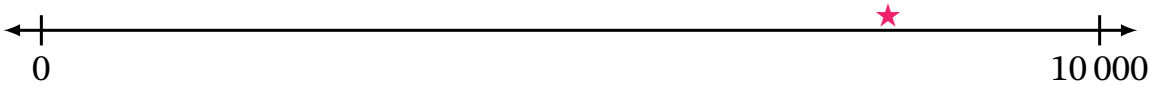

3000

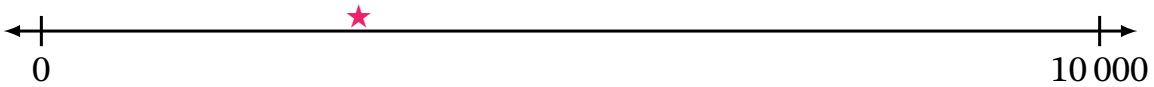

6000

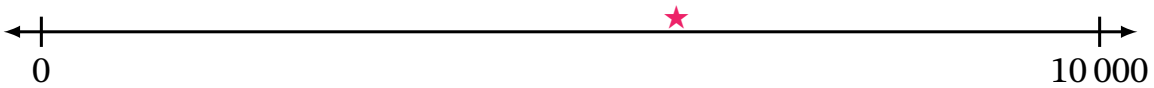

5000

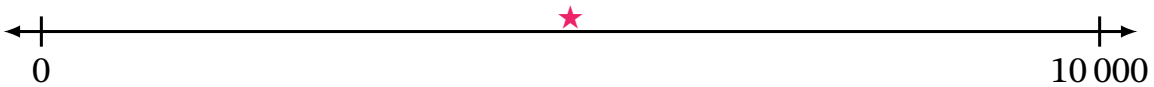