# Placing Numbers on Number Lines (D)

Name: _____ Date: _____ Score: _____

Draw a star at the place on the number line where you would find each number.

7000

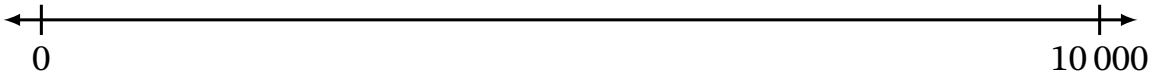


9000

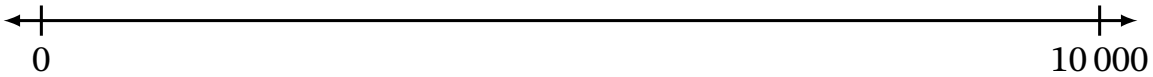


1000

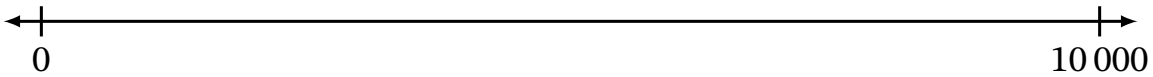


6000

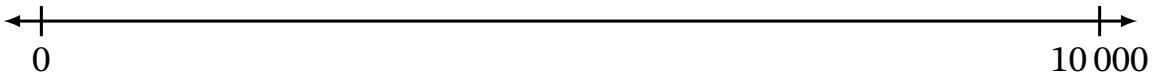


2000

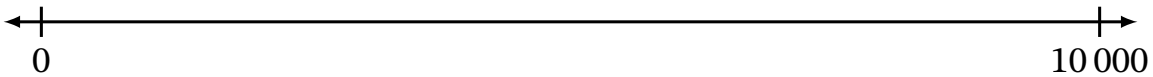


4000

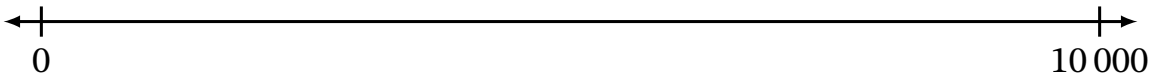


3000

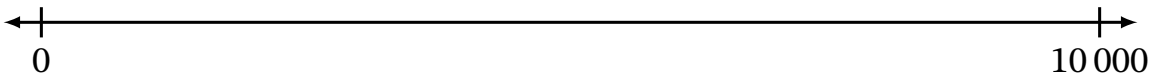


5000

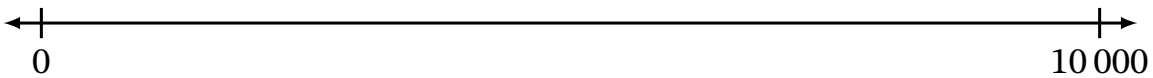


8000

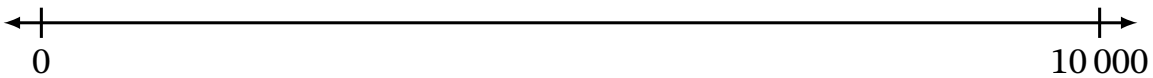


10 000

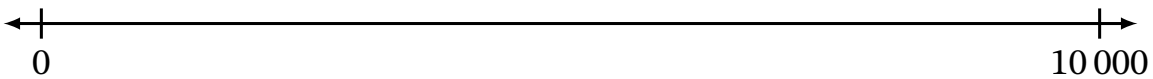

# Placing Numbers on Number Lines (D) Answers

Name: _____ Date: _____ Score: _____

Draw a star at the place on the number line where you would find each number.

7000

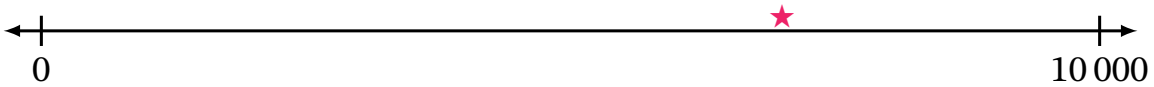


9000

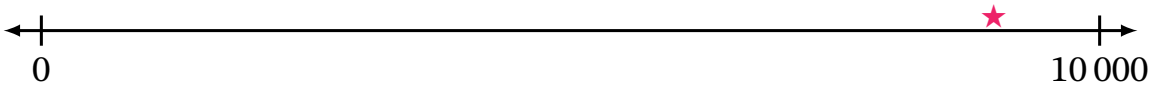


1000

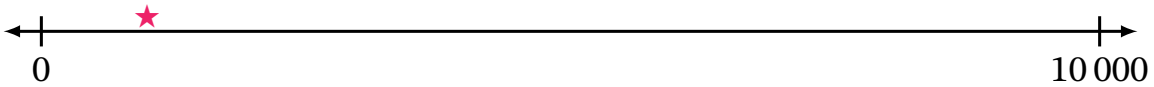


6000

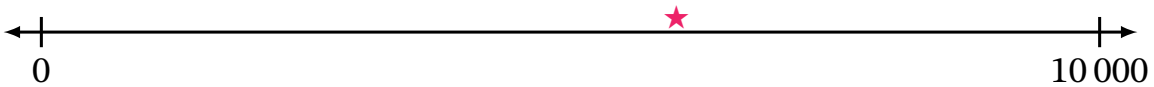


2000

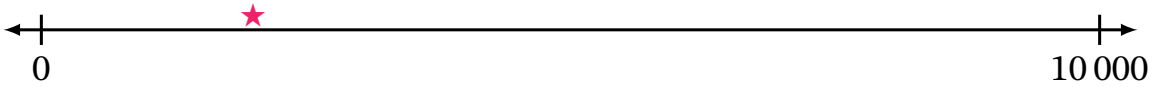


4000

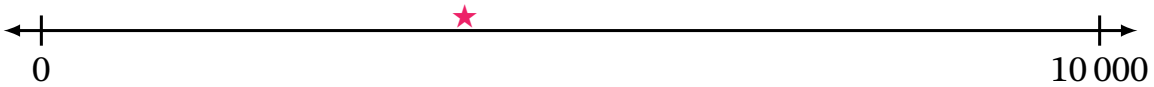


3000

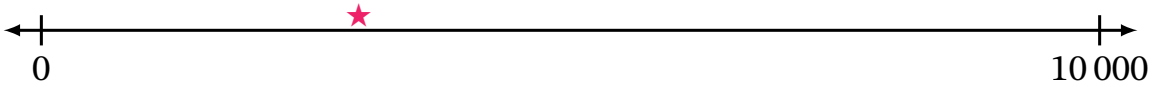


5000

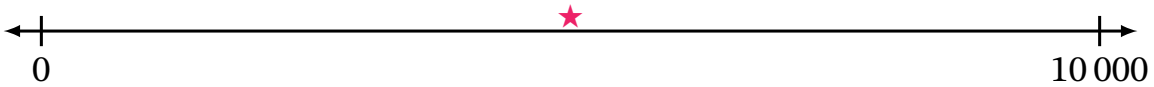


8000

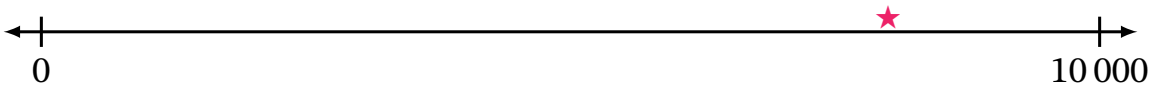


10 000

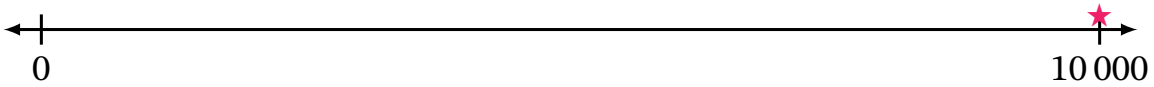