Placing Numbers on Number Lines (B)

Name: _____ Date: _____ Score: _____

Draw a star at the place on the number line where you would find each number.

2000

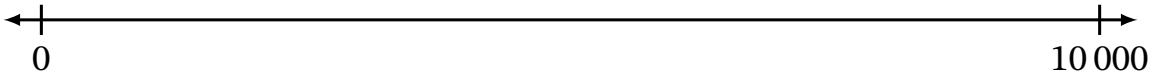

8000

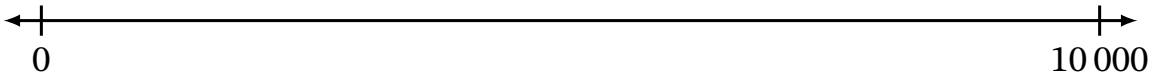

10 000

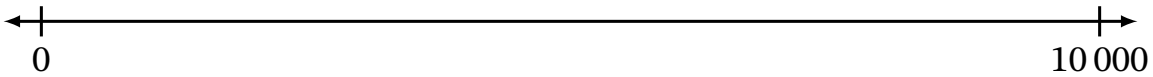

5000

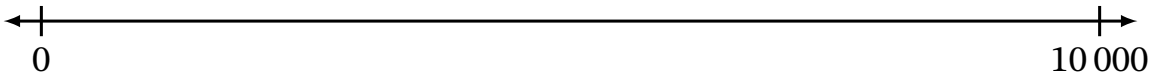

9000

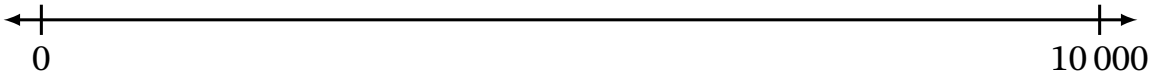

7000

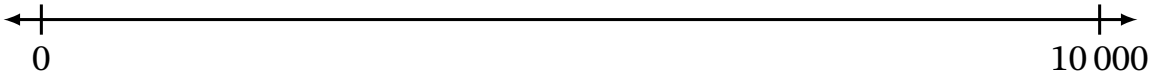

0

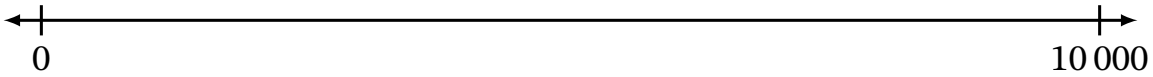

3000

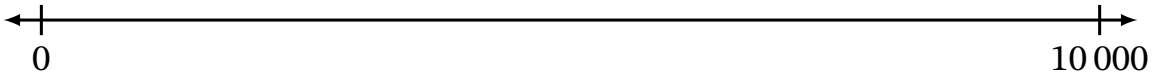

6000

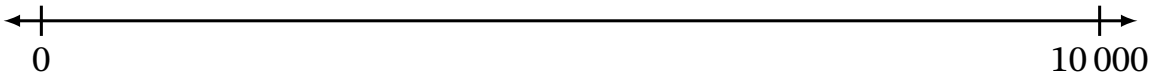

4000

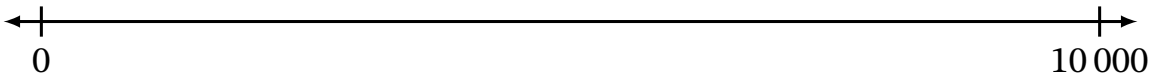

Placing Numbers on Number Lines (B) Answers

Name: _____ Date: _____ Score: _____

Draw a star at the place on the number line where you would find each number.

2000

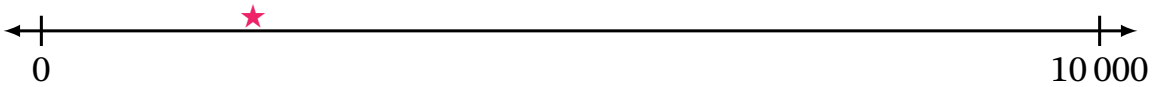

8000

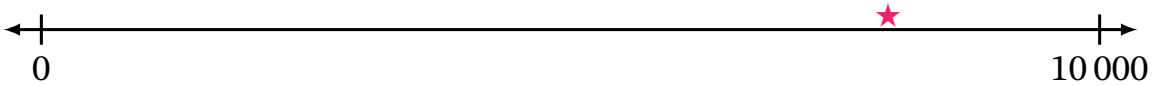

10 000

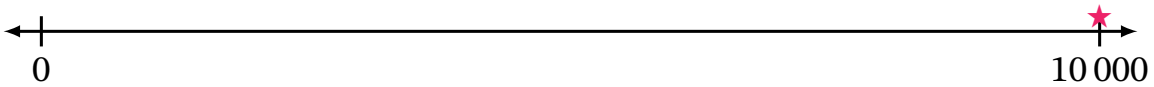

5000

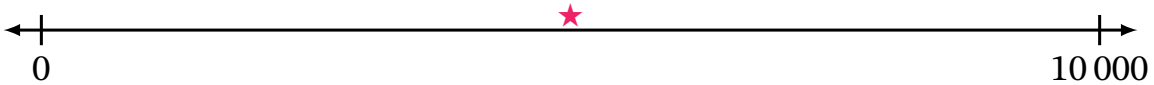

9000

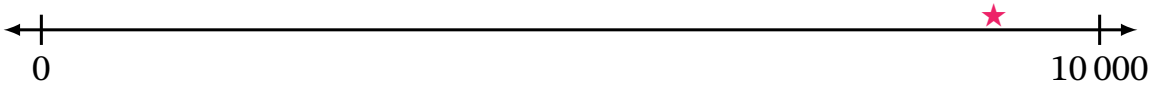

7000

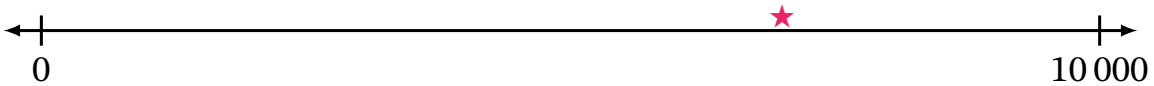

0

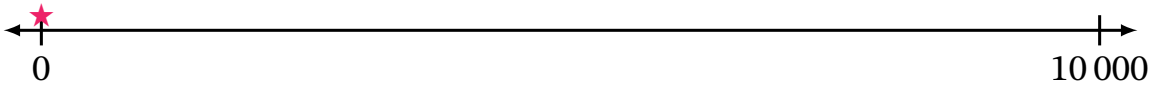

3000

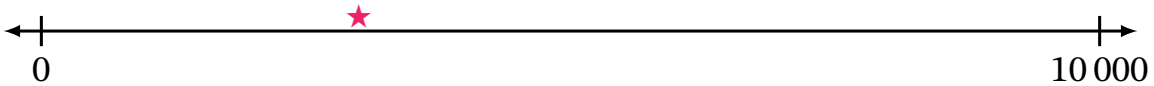

6000

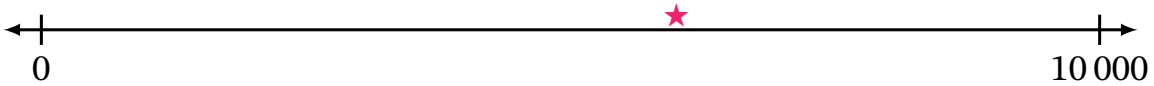

4000

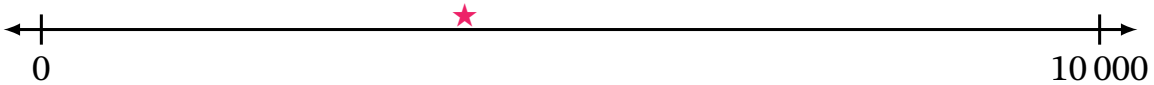