Placing Numbers on Number Lines (C)

Name: _____ Date: _____ Score: _____

Draw a star at the place on the number line where you would find each number.

9000

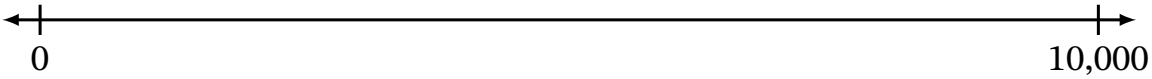

1000

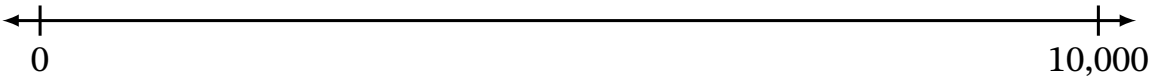

3000

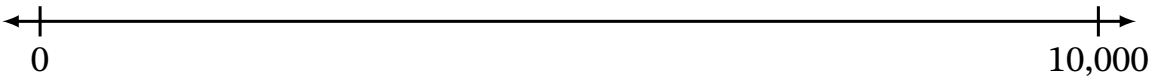

5000

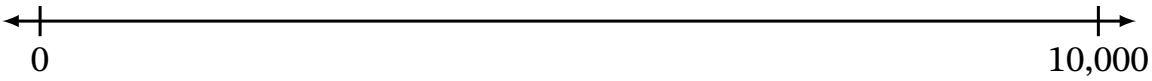

10,000

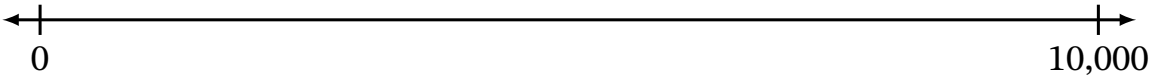

6000

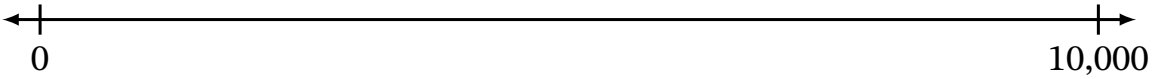

4000

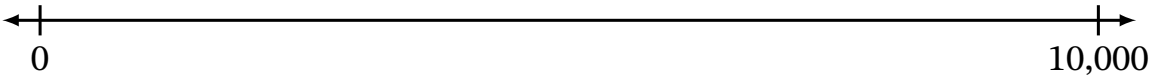

8000

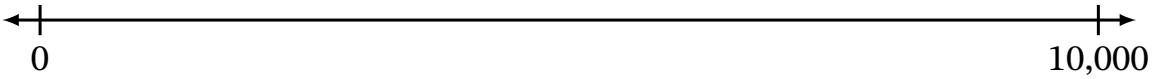

2000

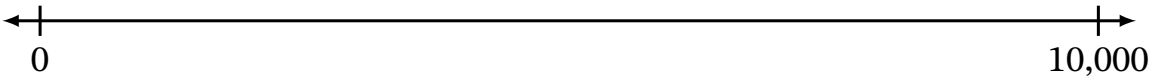

7000

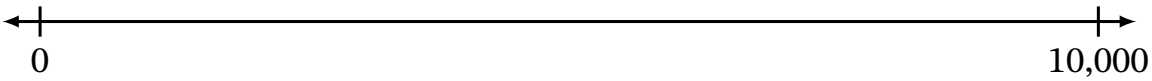

Placing Numbers on Number Lines (C) Answers

Name: _____ Date: _____ Score: _____

Draw a star at the place on the number line where you would find each number.

9000

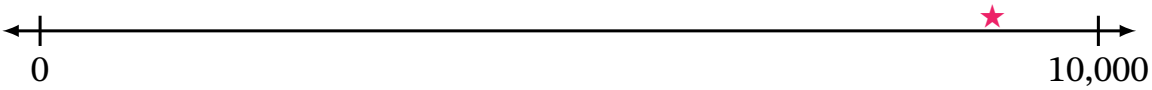

1000

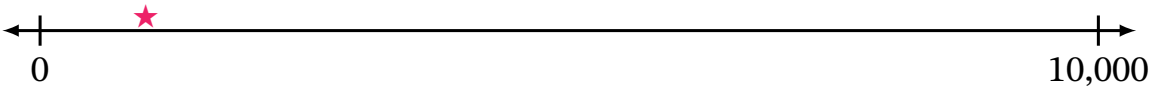

3000

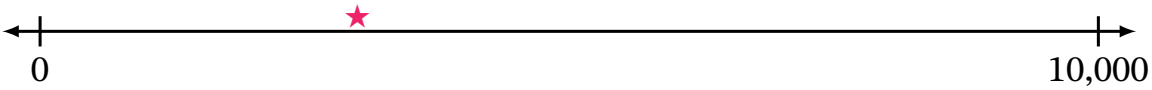

5000

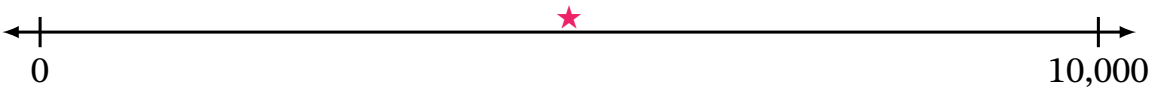

10,000

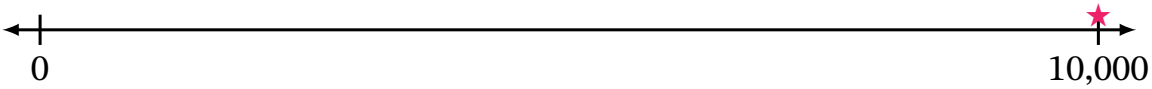

6000

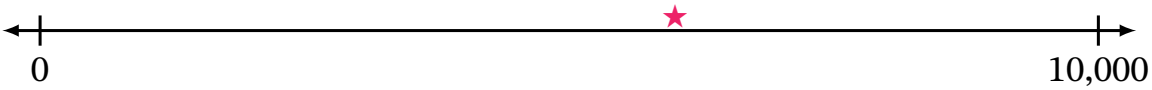

4000

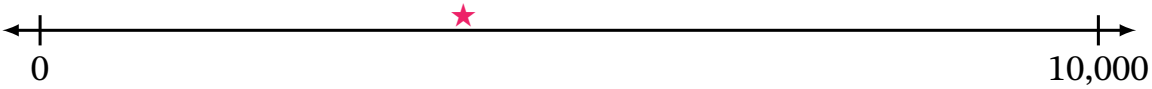

8000

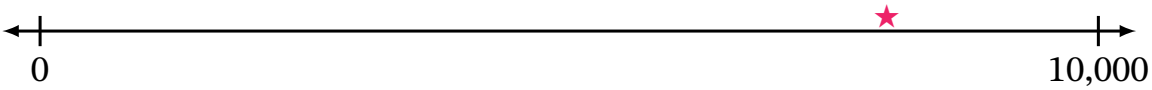

2000

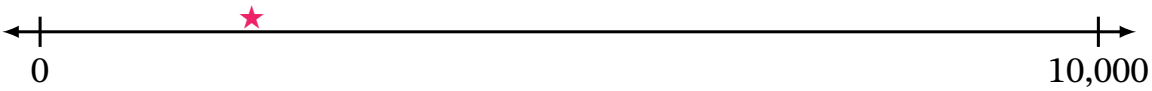

7000

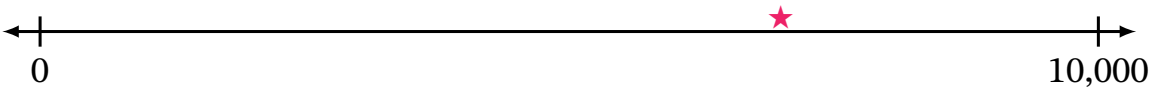