Placing Numbers on Number Lines (A)

Name: _____ Date: _____ Score: _____

Draw a star at the place on the number line where you would find each number.

500

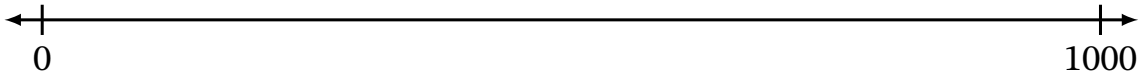

400

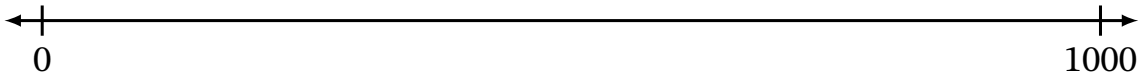

800

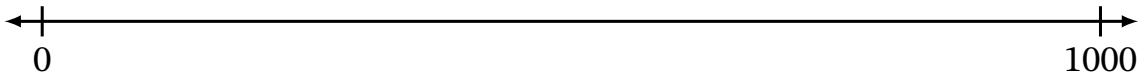

700

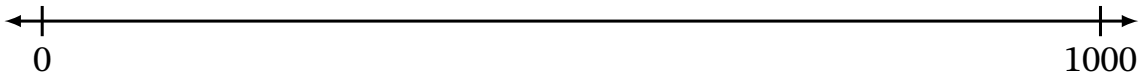

0

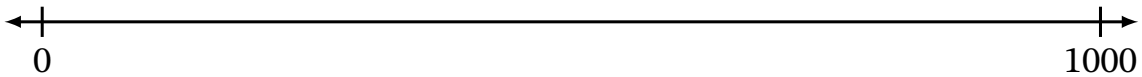

900

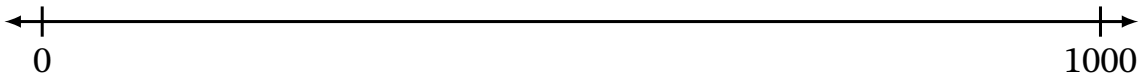

1000

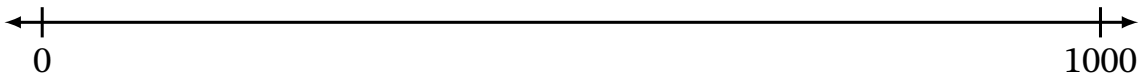

300

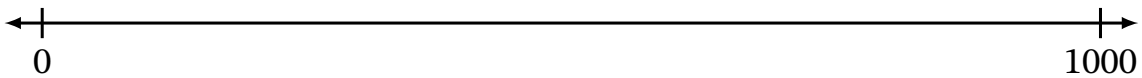

600

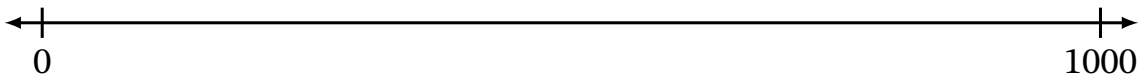

200

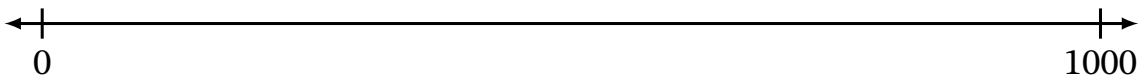

Placing Numbers on Number Lines (A) Answers

Name: _____ Date: _____ Score: _____

Draw a star at the place on the number line where you would find each number.

500

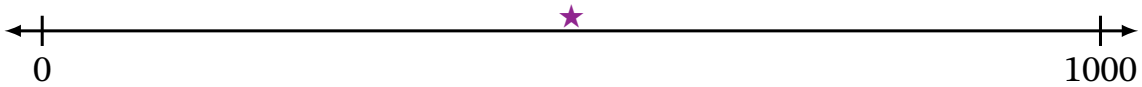

400

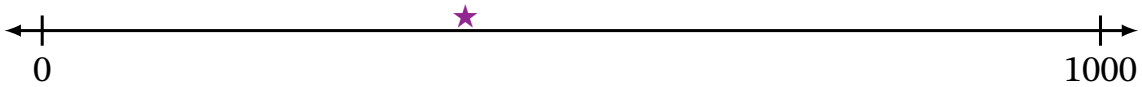

800

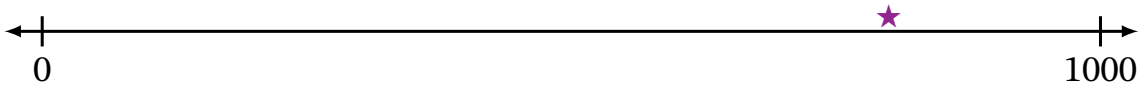

700

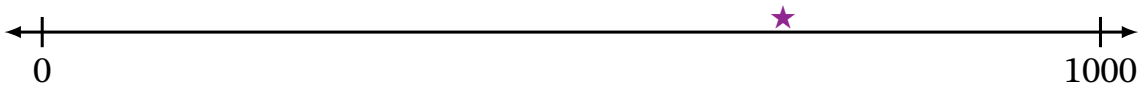

0

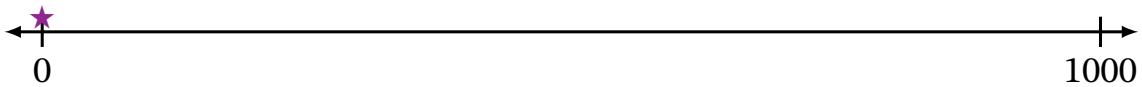

900

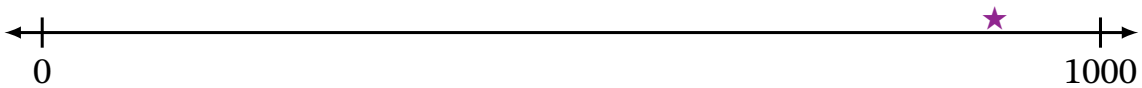

1000

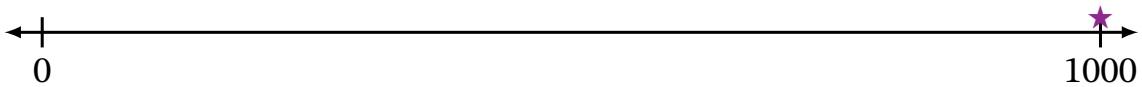

300

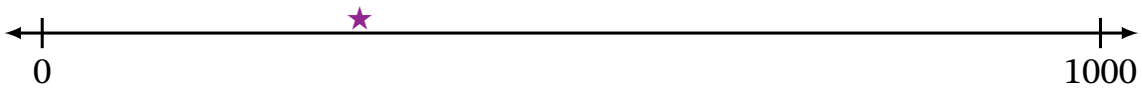

600

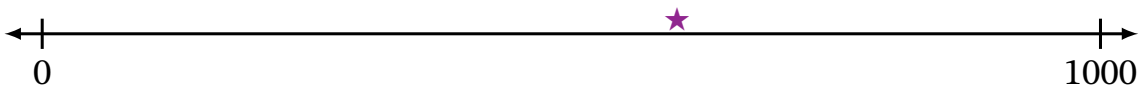

200

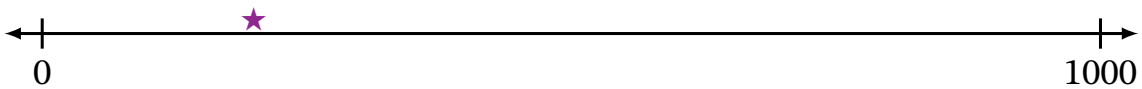

Placing Numbers on Number Lines (B)

Name: _____ Date: _____ Score: _____

Draw a star at the place on the number line where you would find each number.

1000

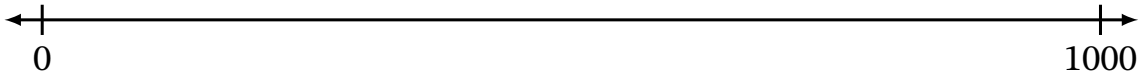

100

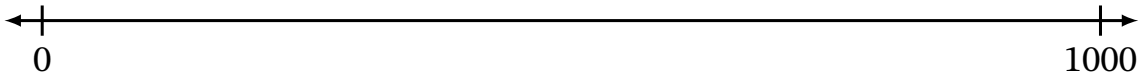

400

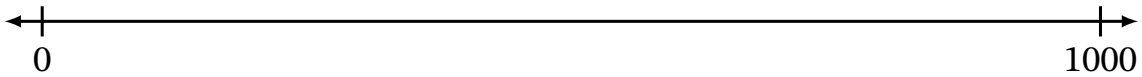

800

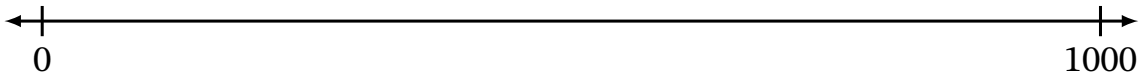

700

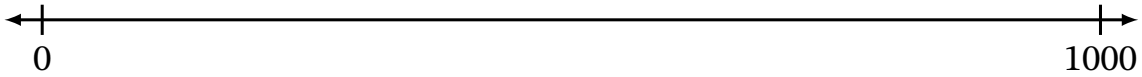

600

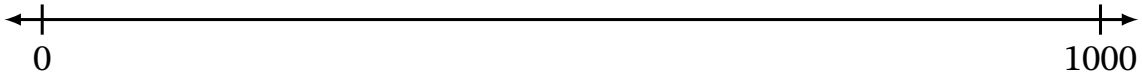

500

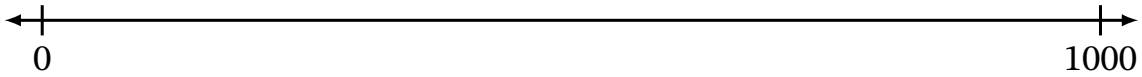

300

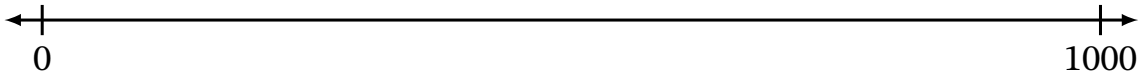

200

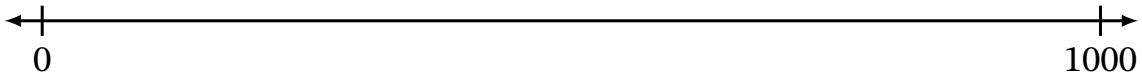

900

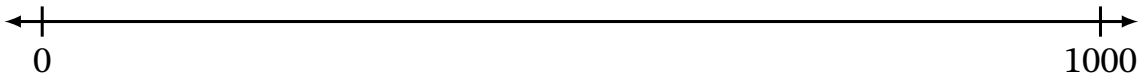

Placing Numbers on Number Lines (B) Answers

Name: _____ Date: _____ Score: _____

Draw a star at the place on the number line where you would find each number.

1000

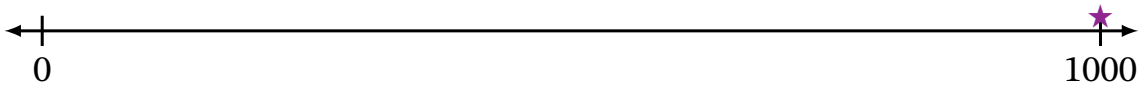

100

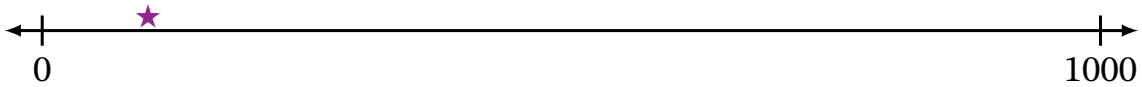

400

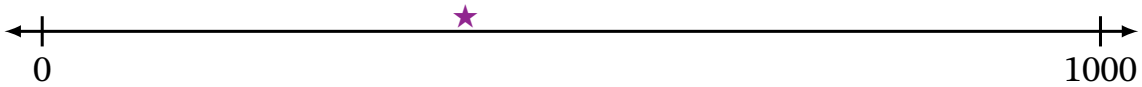

800

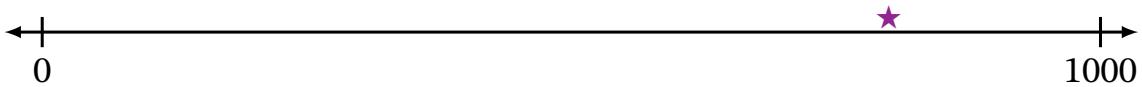

700

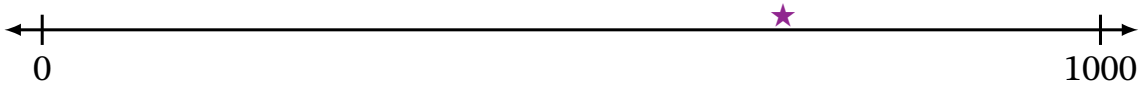

600

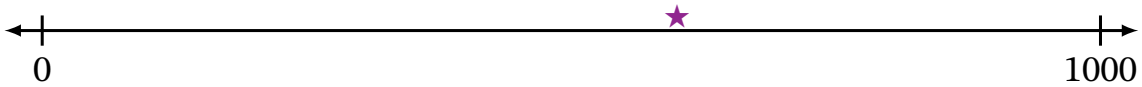

500

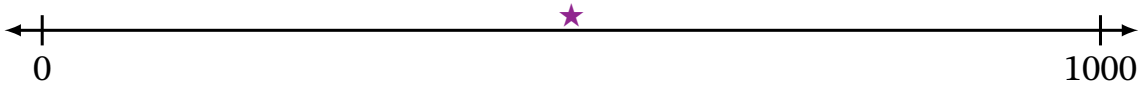

300

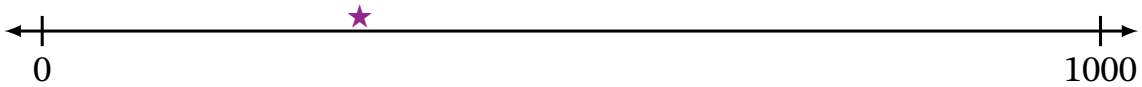

200

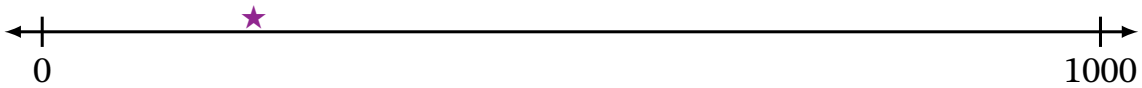

900

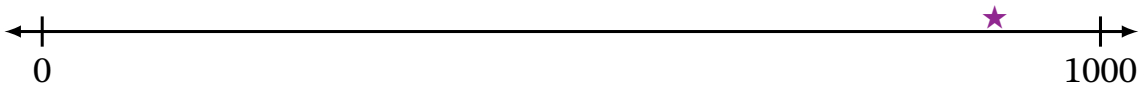

Placing Numbers on Number Lines (C)

Name: _____ Date: _____ Score: _____

Draw a star at the place on the number line where you would find each number.

600

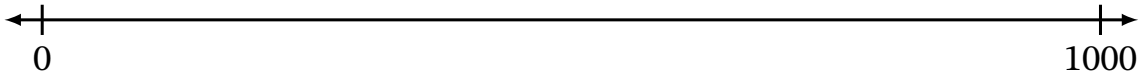

300

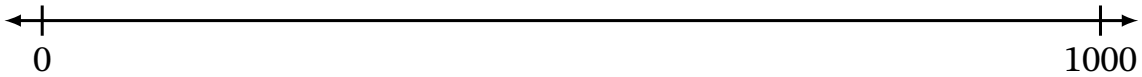

400

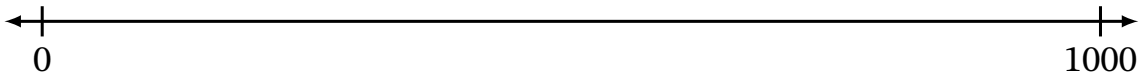

100

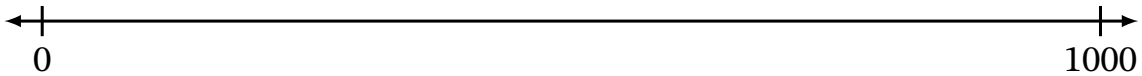

1000

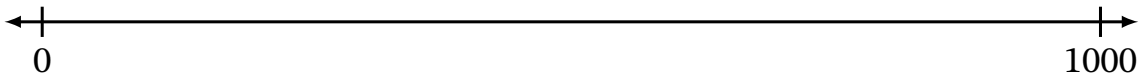

700

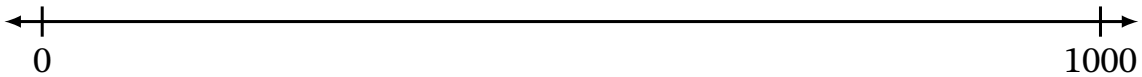

200

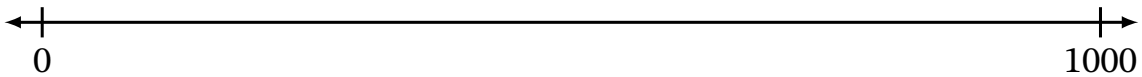

500

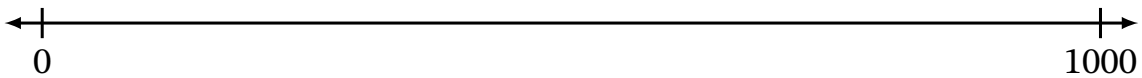

900

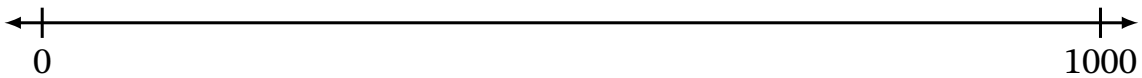

800

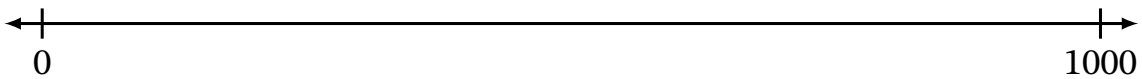

Placing Numbers on Number Lines (C) Answers

Name: _____ Date: _____ Score: _____

Draw a star at the place on the number line where you would find each number.

600

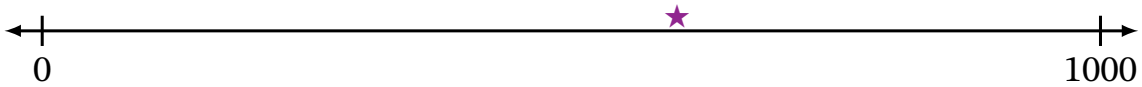

300

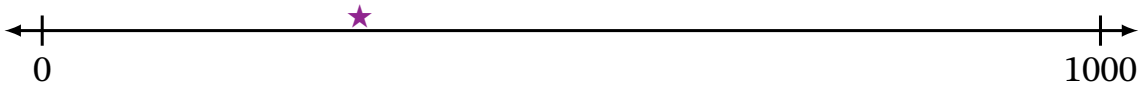

400

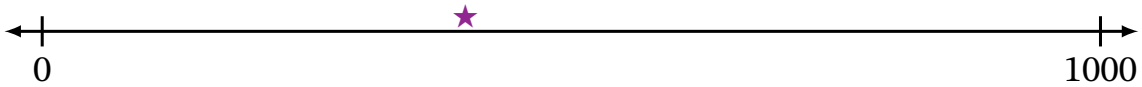

100

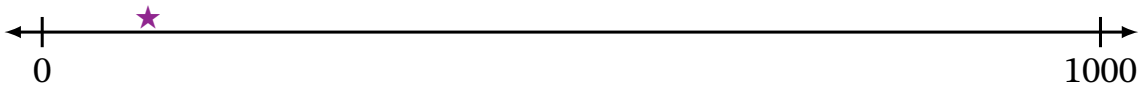

1000

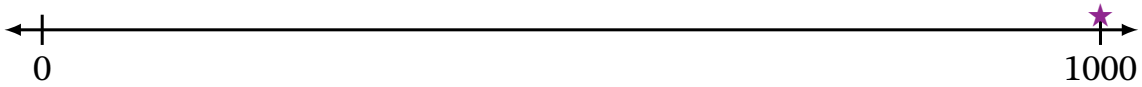

700

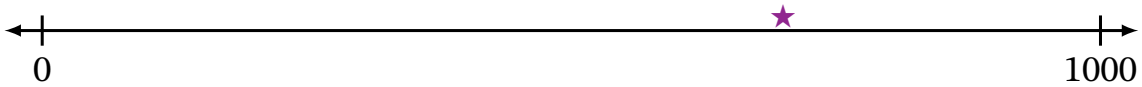

200

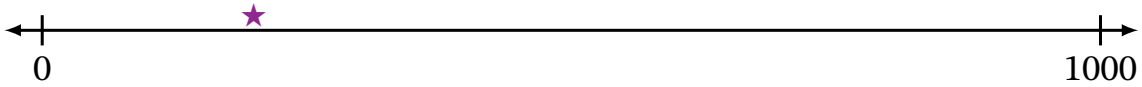

500

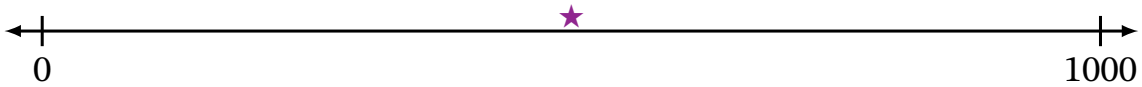

900

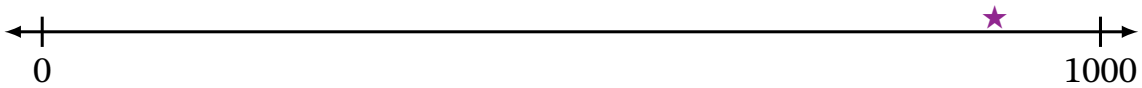

800

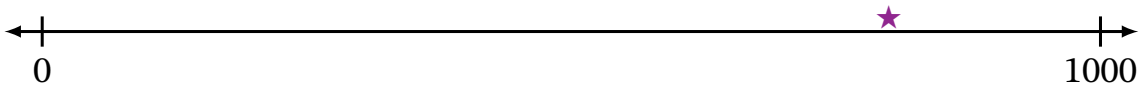

Placing Numbers on Number Lines (D)

Name: _____ Date: _____ Score: _____

Draw a star at the place on the number line where you would find each number.

1000

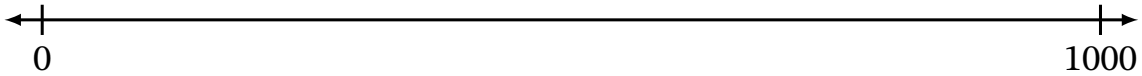

900

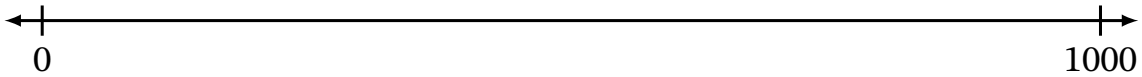

500

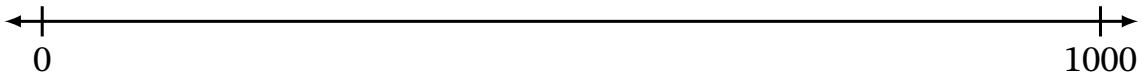

700

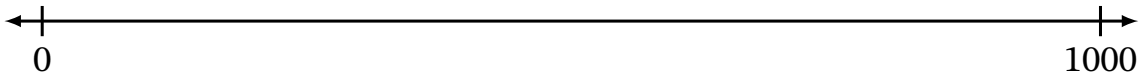

200

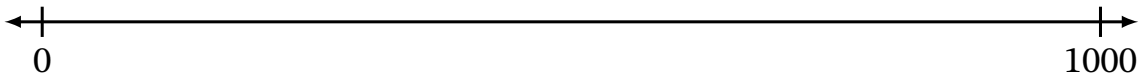

100

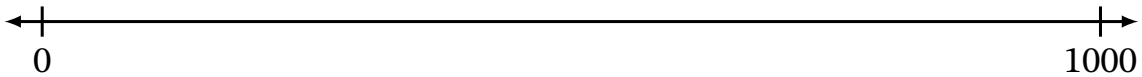

300

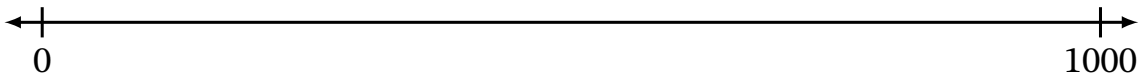

400

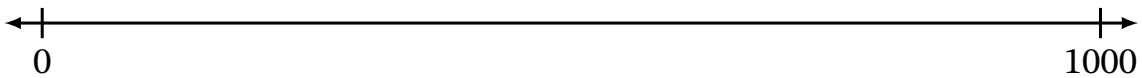

600

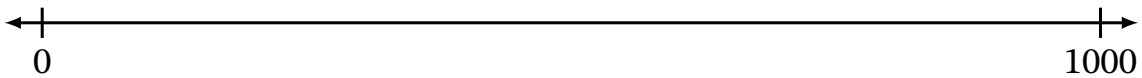

800

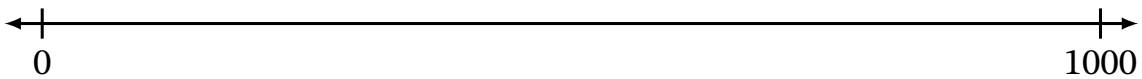

Placing Numbers on Number Lines (D) Answers

Name: _____ Date: _____ Score: _____

Draw a star at the place on the number line where you would find each number.

1000

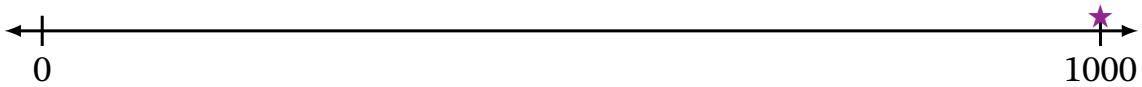

900

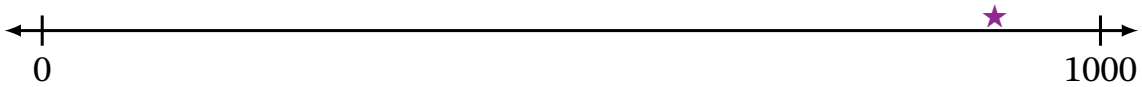

500

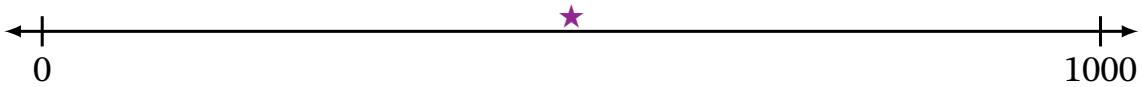

700

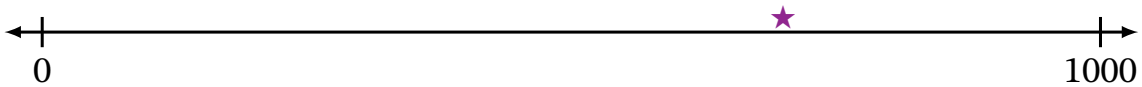

200

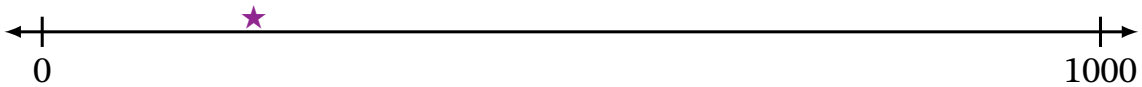

100

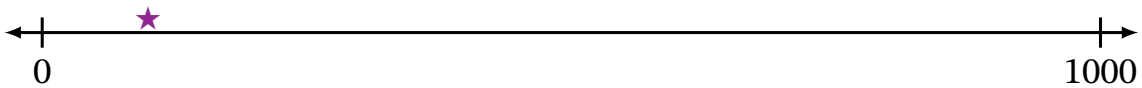

300

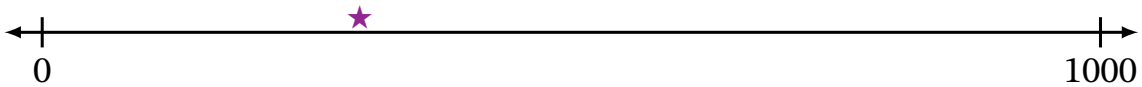

400

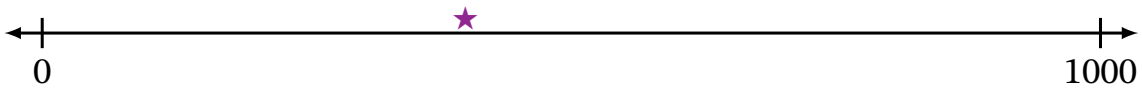

600

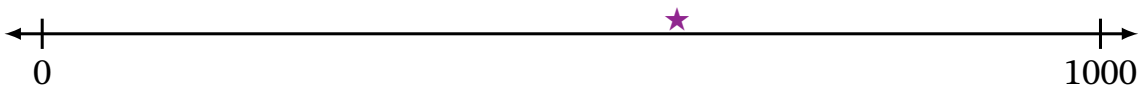

800

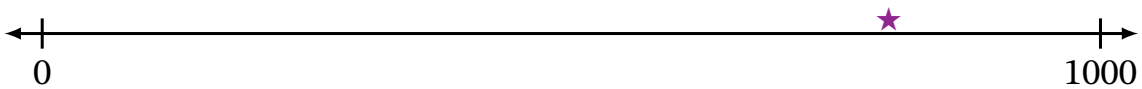

Placing Numbers on Number Lines (E)

Name: _____ Date: _____ Score: _____

Draw a star at the place on the number line where you would find each number.

700

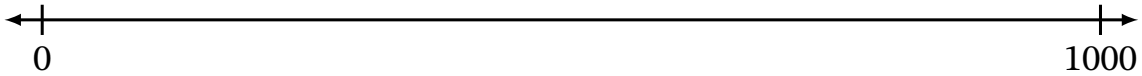

300

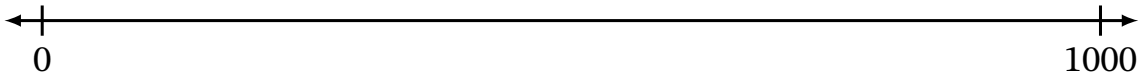

600

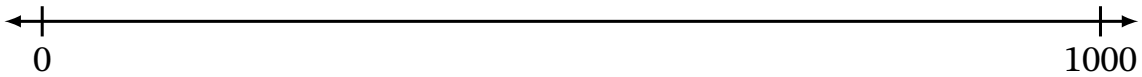

900

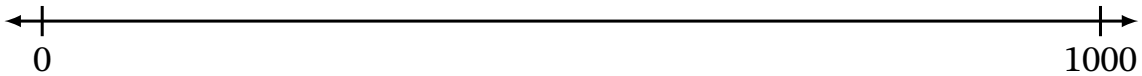

200

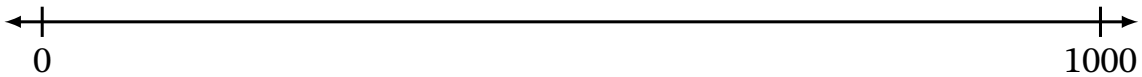

800

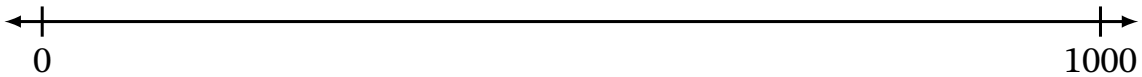

400

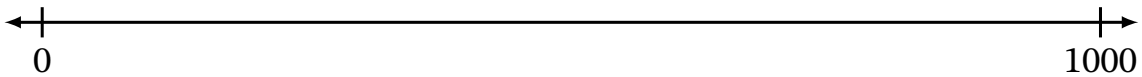

1000

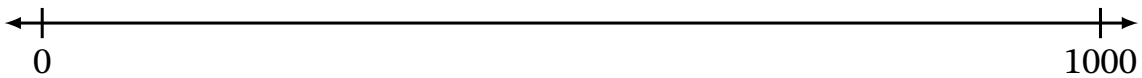

500

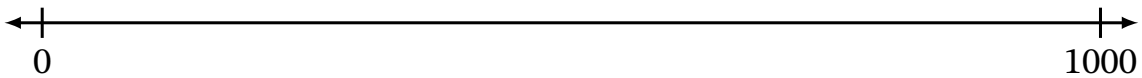

100

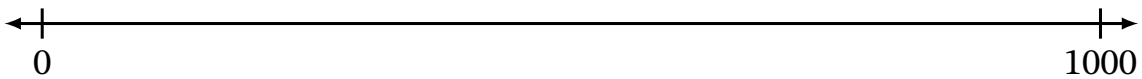

Placing Numbers on Number Lines (E) Answers

Name: _____ Date: _____ Score: _____

Draw a star at the place on the number line where you would find each number.

700

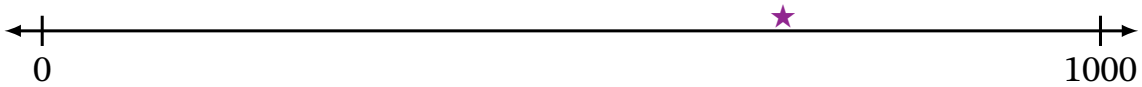

300

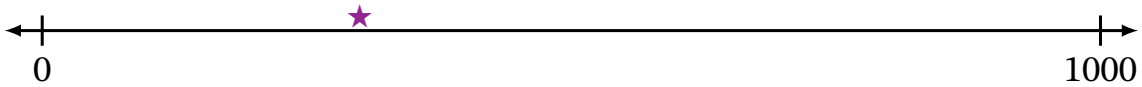

600

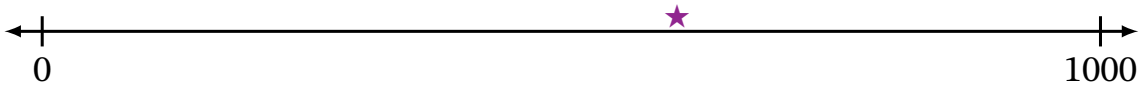

900

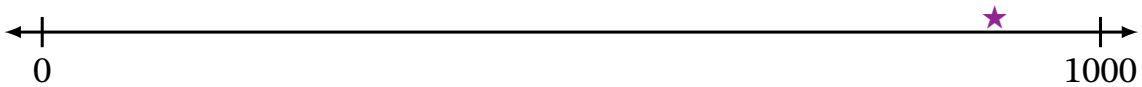

200

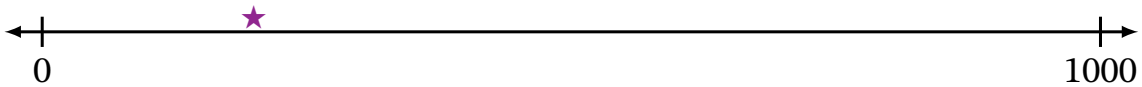

800

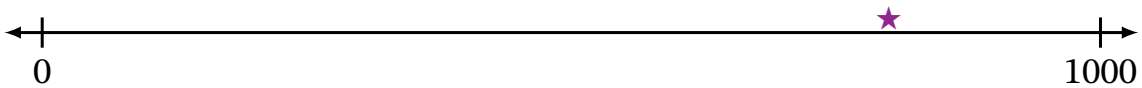

400

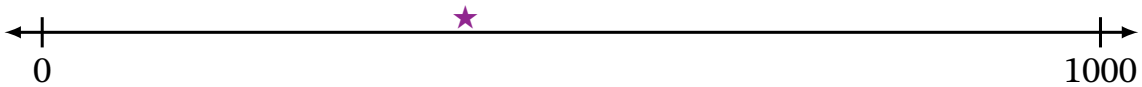

1000

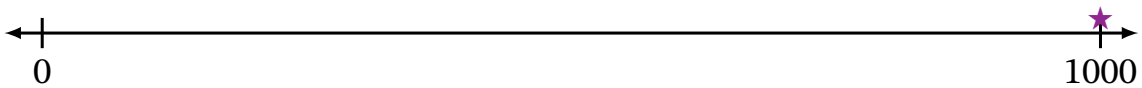

500

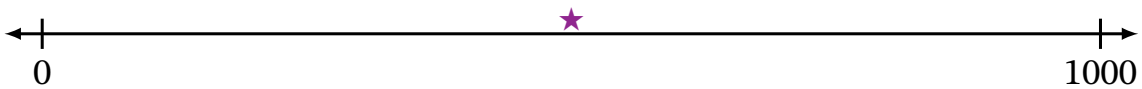

100

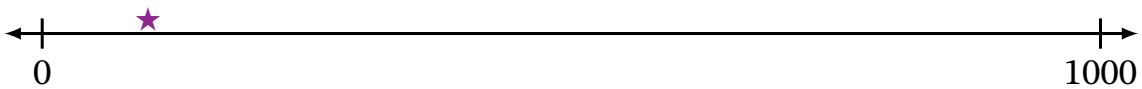

Placing Numbers on Number Lines (F)

Name: _____ Date: _____ Score: _____

Draw a star at the place on the number line where you would find each number.

800

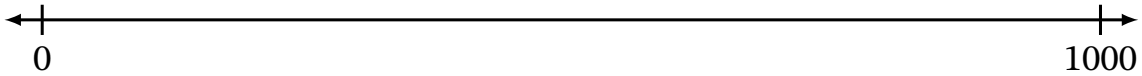

500

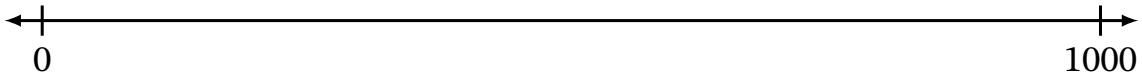

300

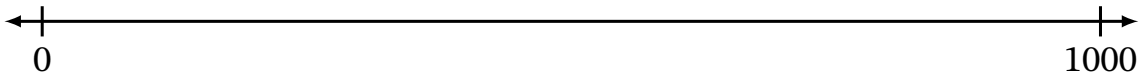

1000

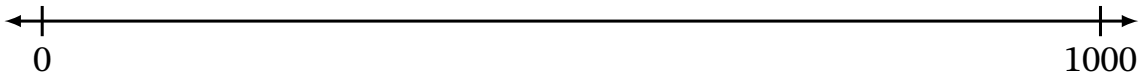

200

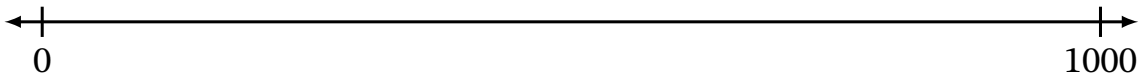

700

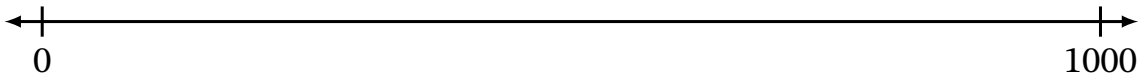

600

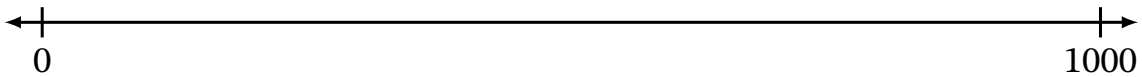

100

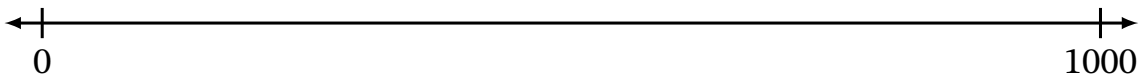

400

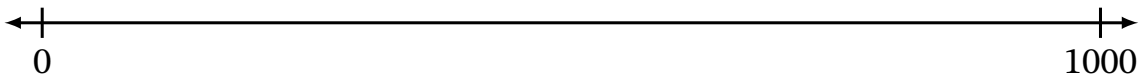

900

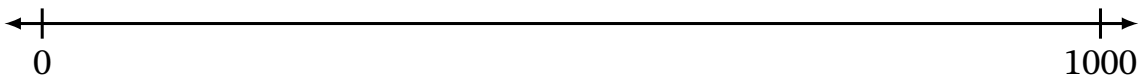

Placing Numbers on Number Lines (F) Answers

Name: _____ Date: _____ Score: _____

Draw a star at the place on the number line where you would find each number.

800

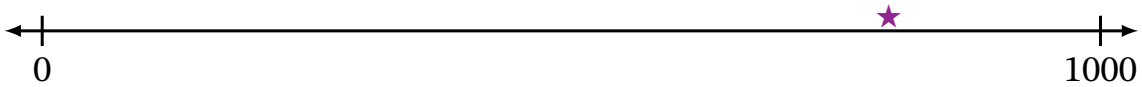

500

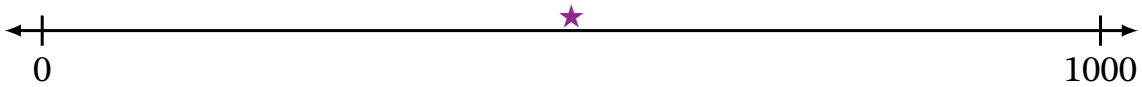

300

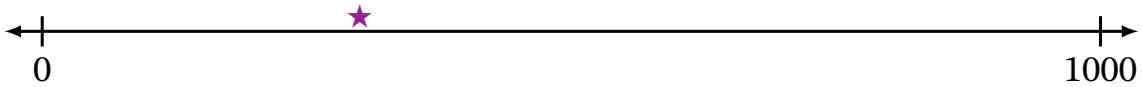

1000

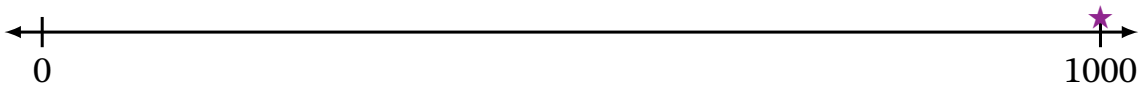

200

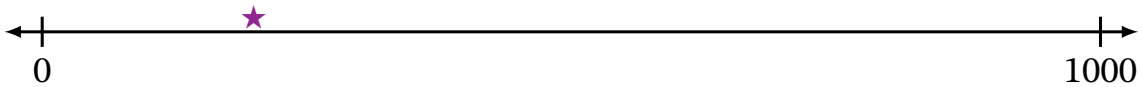

700

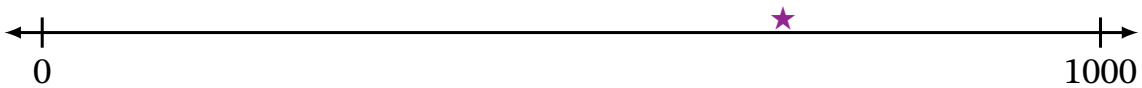

600

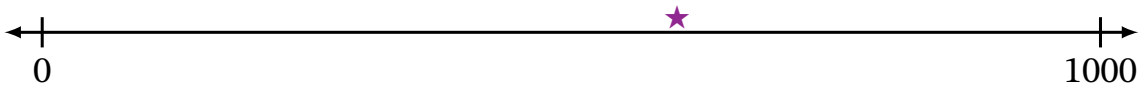

100

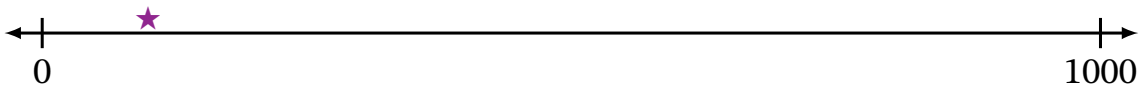

400

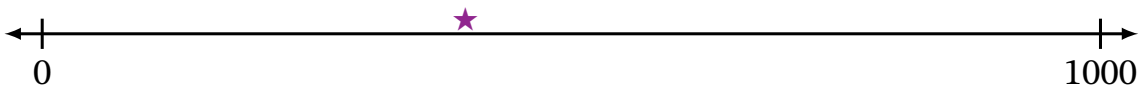

900

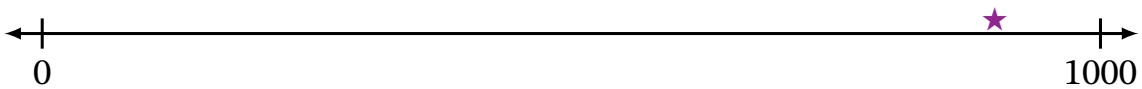

Placing Numbers on Number Lines (G)

Name: _____ Date: _____ Score: _____

Draw a star at the place on the number line where you would find each number.

1000

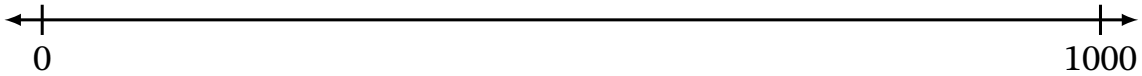

800

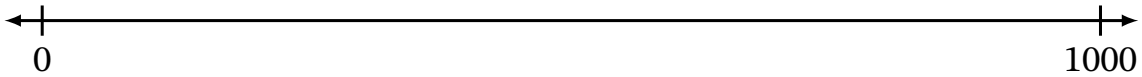

200

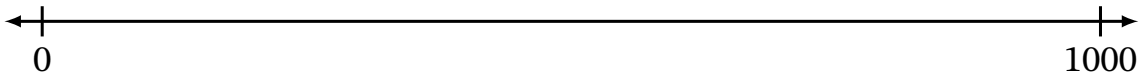

300

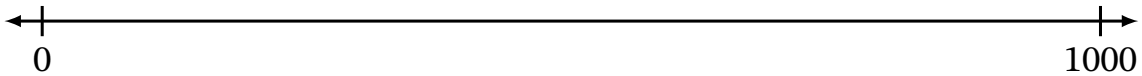

700

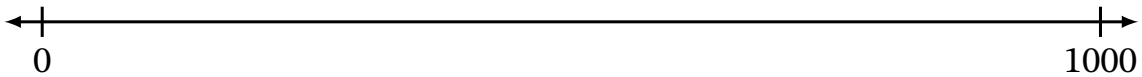

600

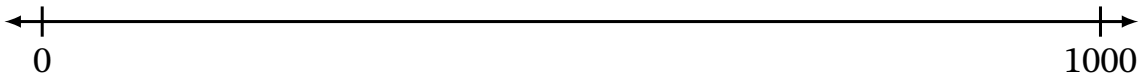

500

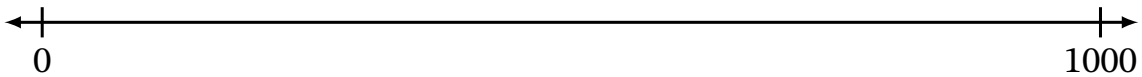

100

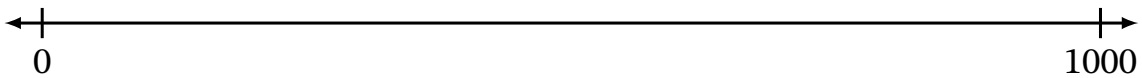

900

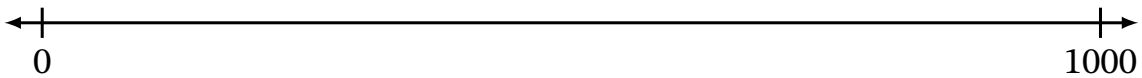

400

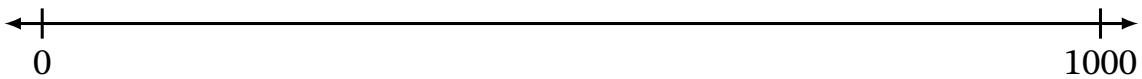

Placing Numbers on Number Lines (G) Answers

Name: _____ Date: _____ Score: _____

Draw a star at the place on the number line where you would find each number.

1000

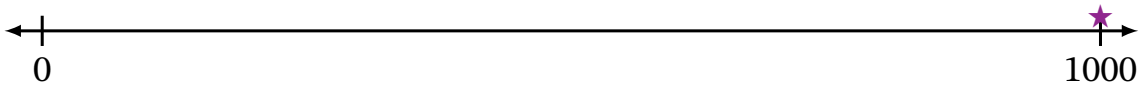

800

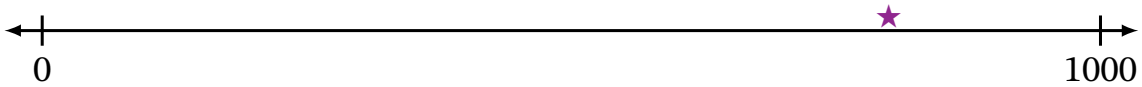

200

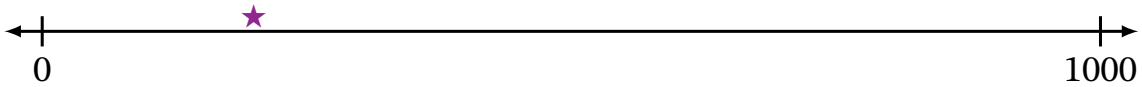

300

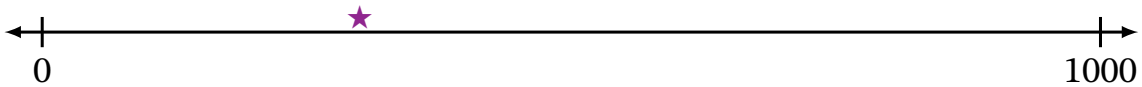

700

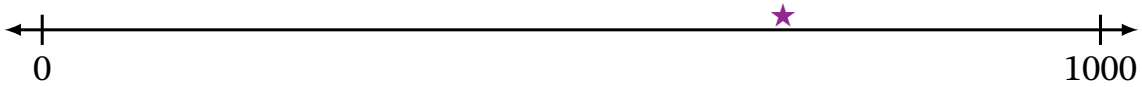

600

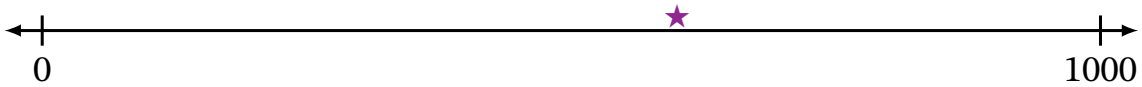

500

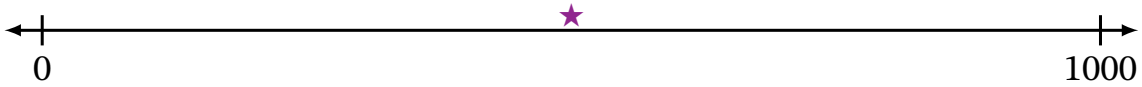

100

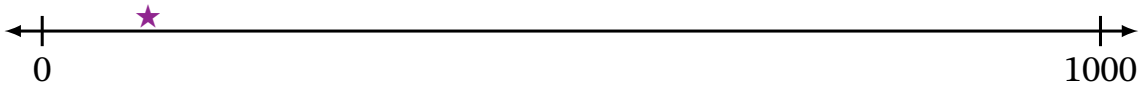

900

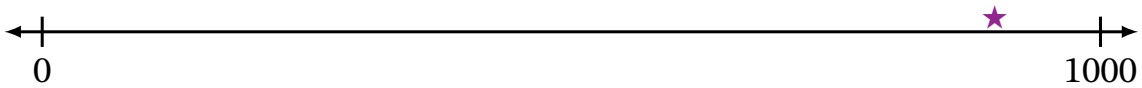

400

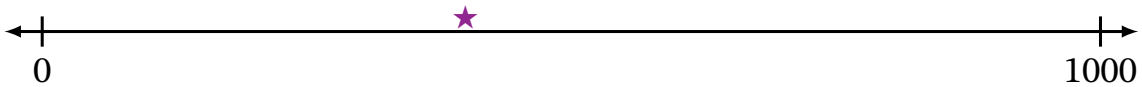

Placing Numbers on Number Lines (H)

Name: _____ Date: _____ Score: _____

Draw a star at the place on the number line where you would find each number.

0

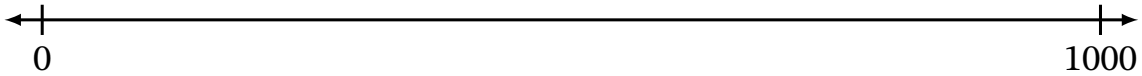

400

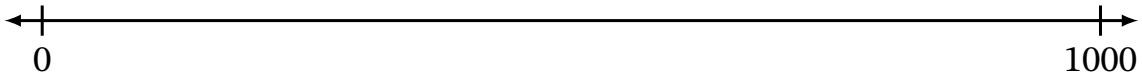

1000

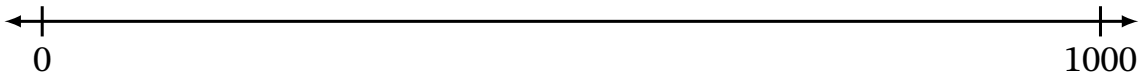

800

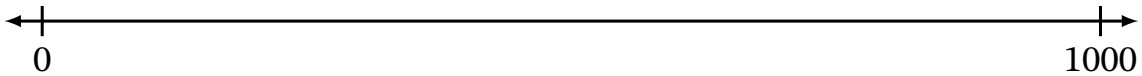

500

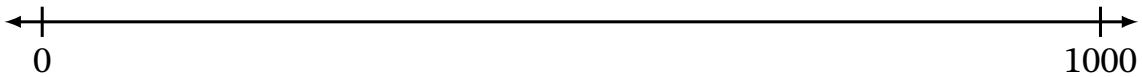

200

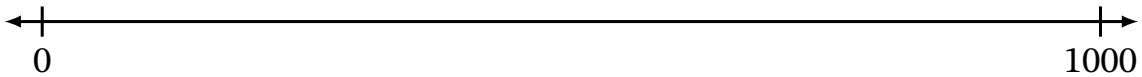

900

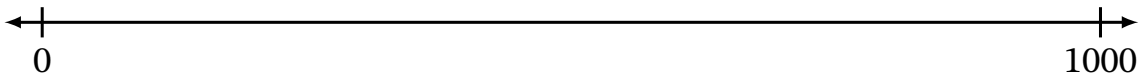

300

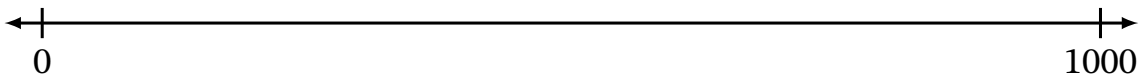

700

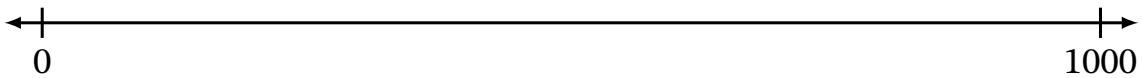

600

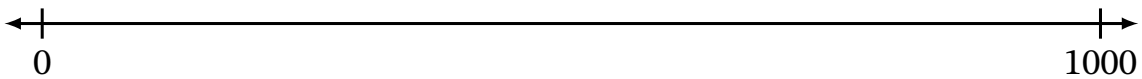

Placing Numbers on Number Lines (H) Answers

Name: _____ Date: _____ Score: _____

Draw a star at the place on the number line where you would find each number.

0

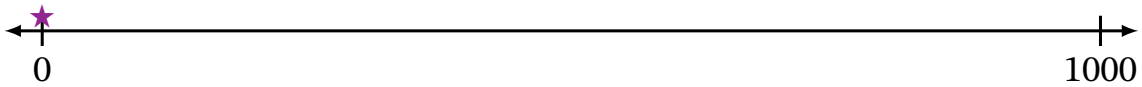

400

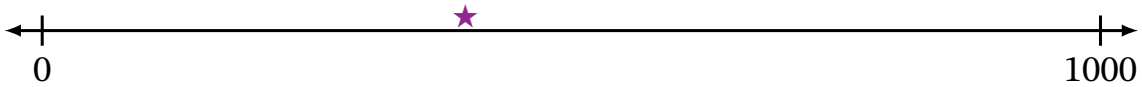

1000

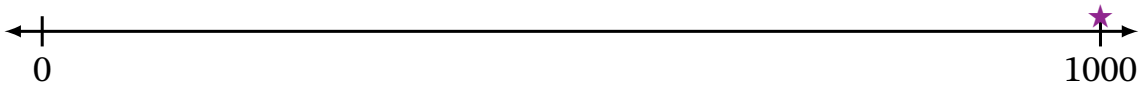

800

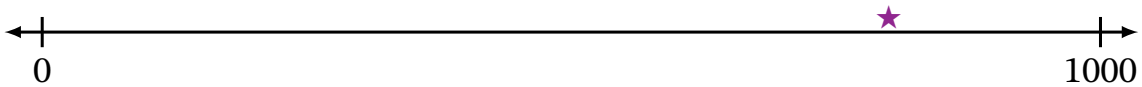

500

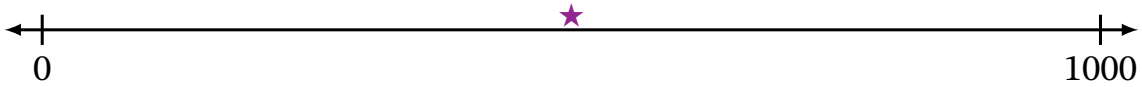

200

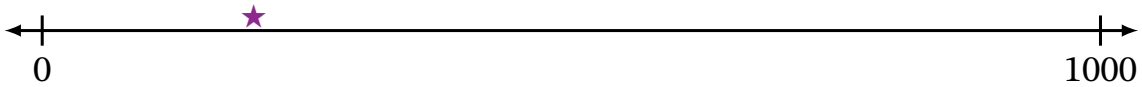

900

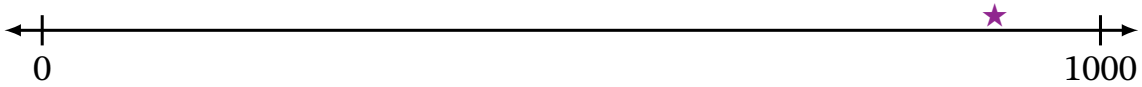

300

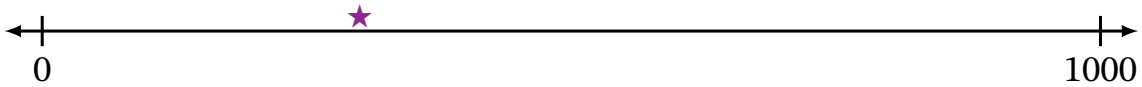

700

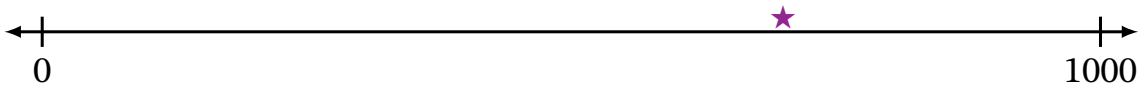

600

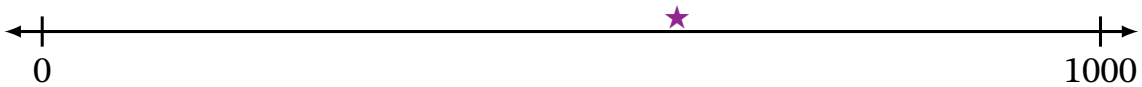

Placing Numbers on Number Lines (I)

Name: _____ Date: _____ Score: _____

Draw a star at the place on the number line where you would find each number.

100

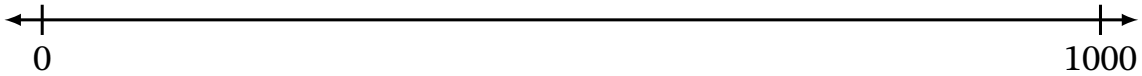

300

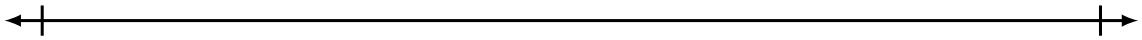

400

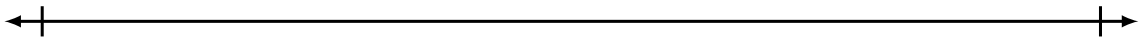

700

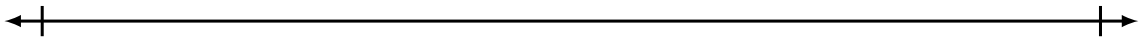

600

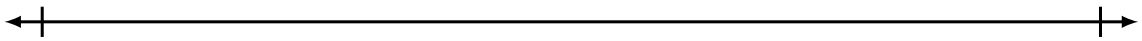

800

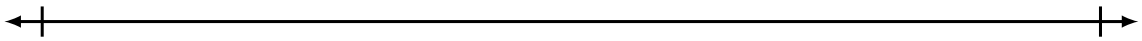

1000

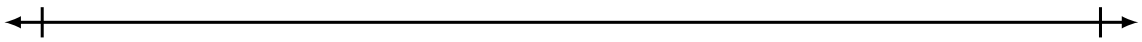

200

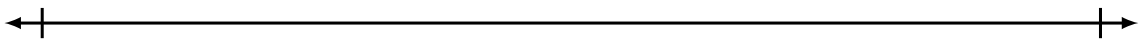

500

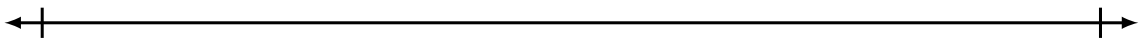

900

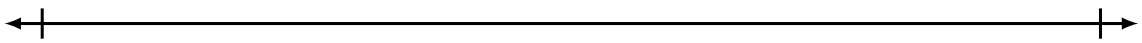

Placing Numbers on Number Lines (I) Answers

Name: _____ Date: _____ Score: _____

Draw a star at the place on the number line where you would find each number.

100

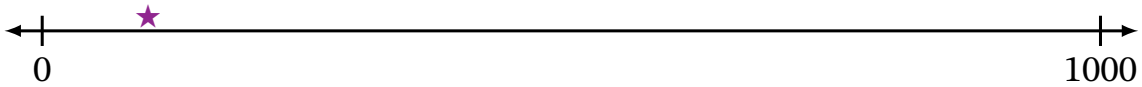

300

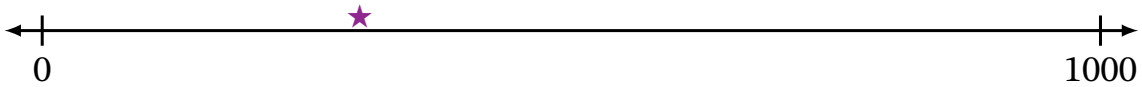

400

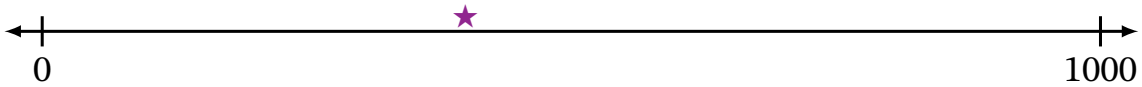

700

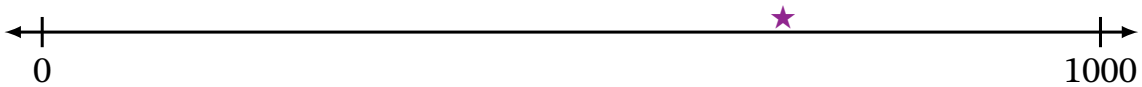

600

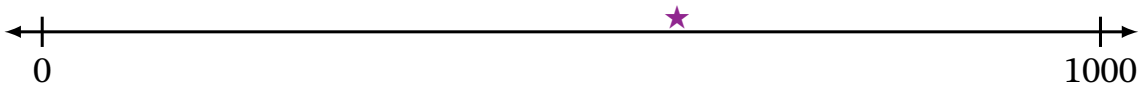

800

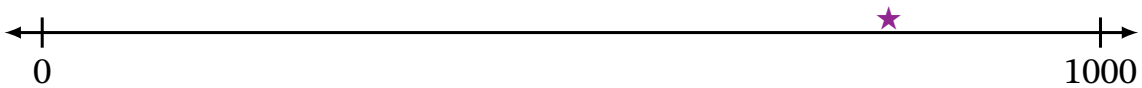

1000

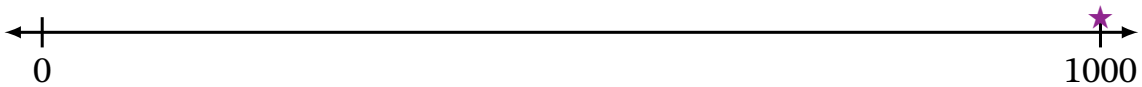

200

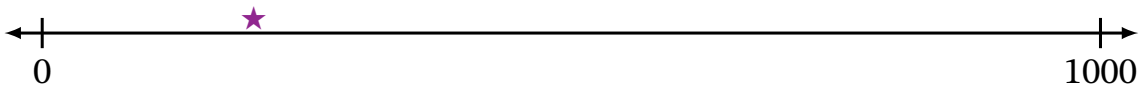

500

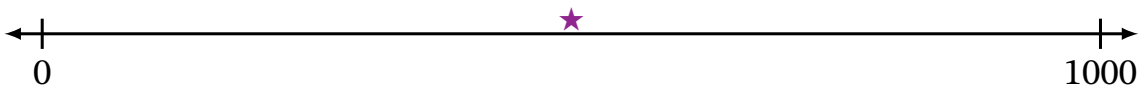

900

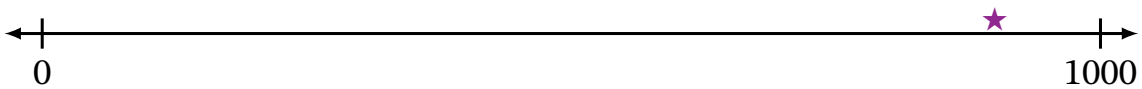

Placing Numbers on Number Lines (J)

Name: _____ Date: _____ Score: _____

Draw a star at the place on the number line where you would find each number.

300

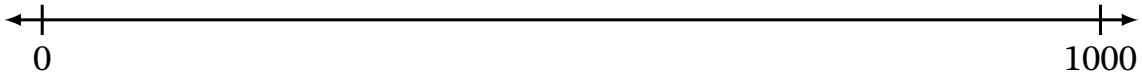

400

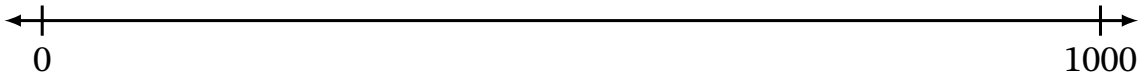

1000

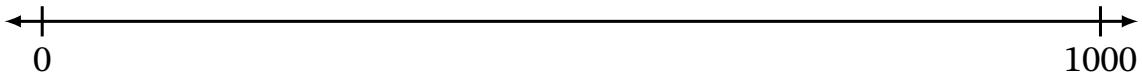

200

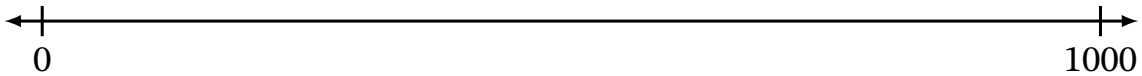

700

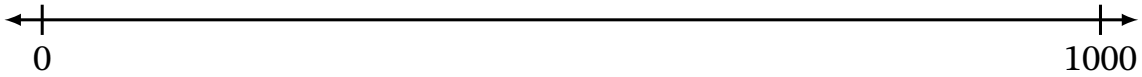

500

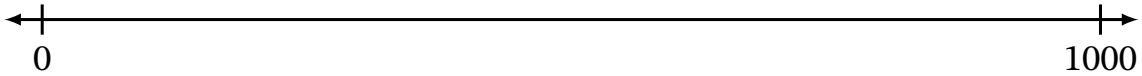

600

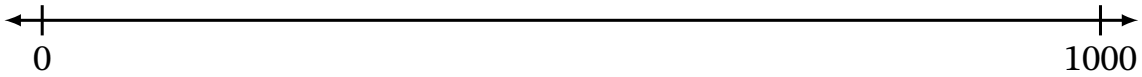

0

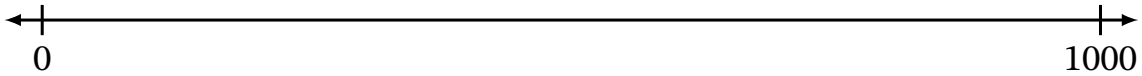

800

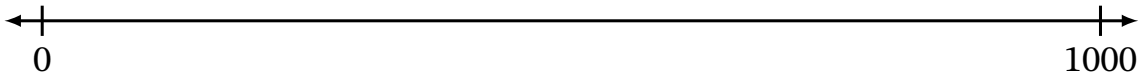

900

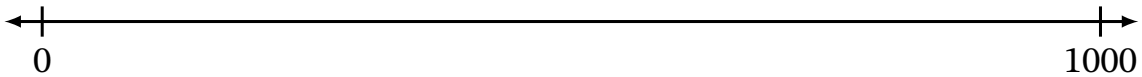

Placing Numbers on Number Lines (J) Answers

Name: _____ Date: _____ Score: _____

Draw a star at the place on the number line where you would find each number.

300

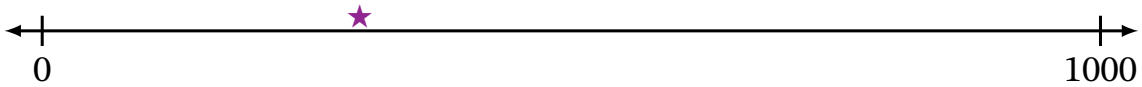

400

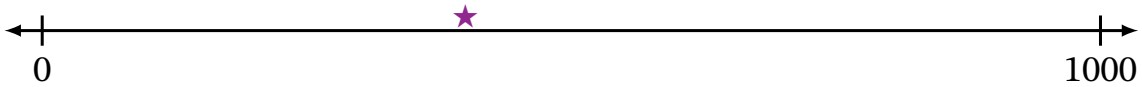

1000

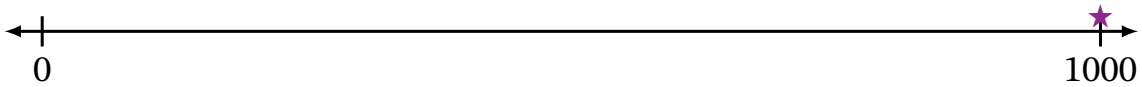

200

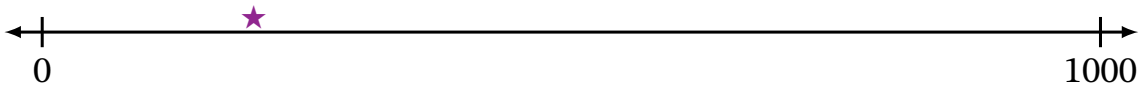

700

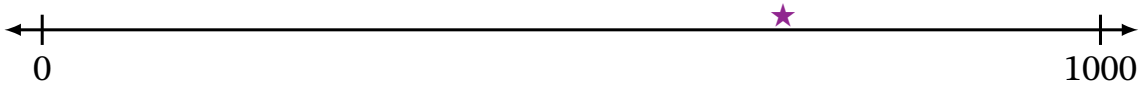

500

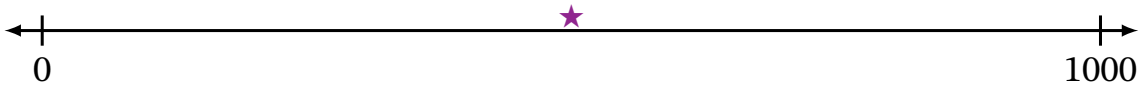

600

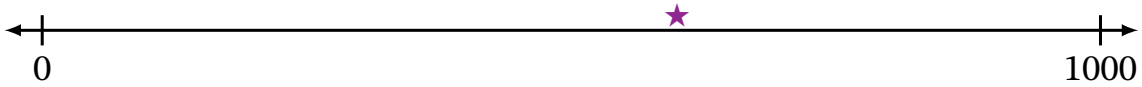

0

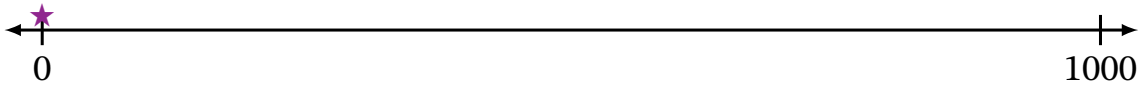

800

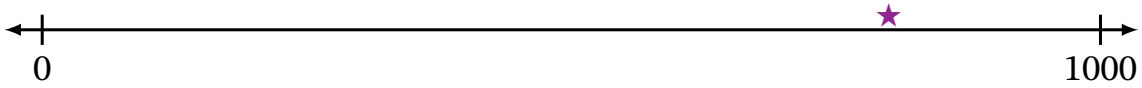

900

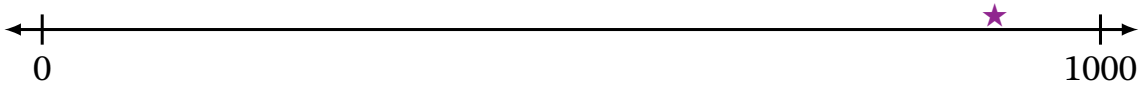