Placing Numbers on Number Lines (I)

Name: _____ Date: _____ Score: _____

Draw a star at the place on the number line where you would find each number.

100

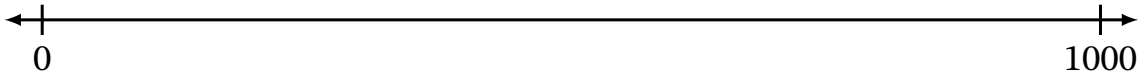

300

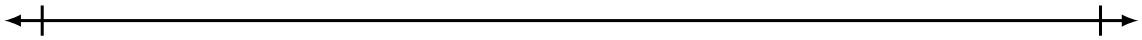

400

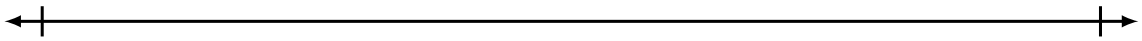

700

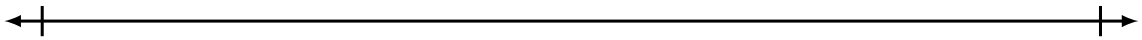

600

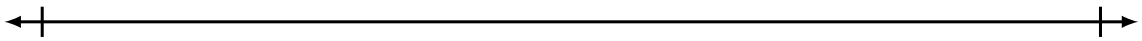

800

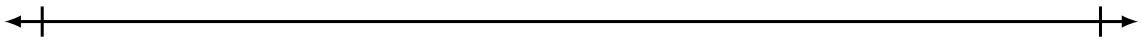

1000

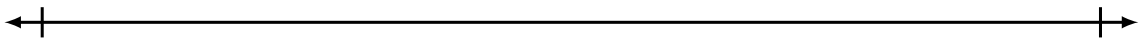

200

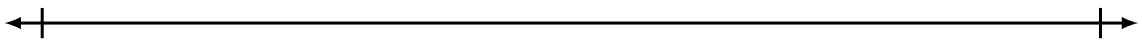

500

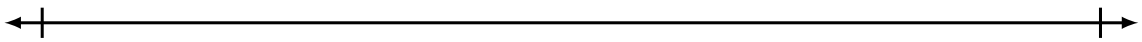

900

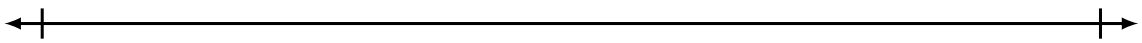

Placing Numbers on Number Lines (I) Answers

Name: _____ Date: _____ Score: _____

Draw a star at the place on the number line where you would find each number.

100

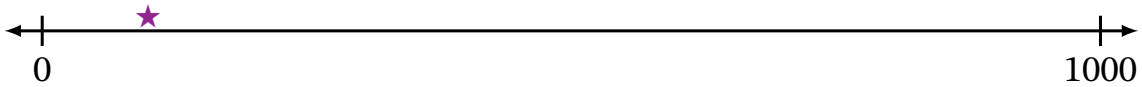

300

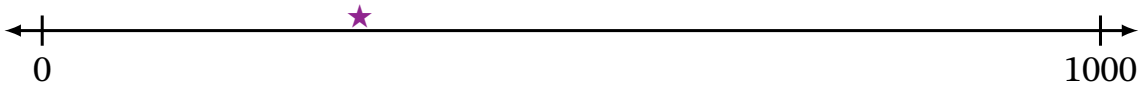

400

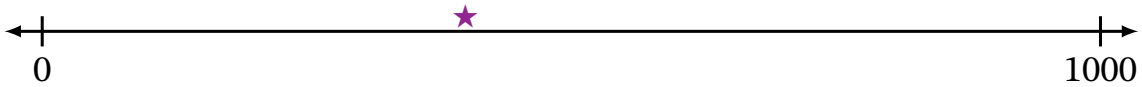

700

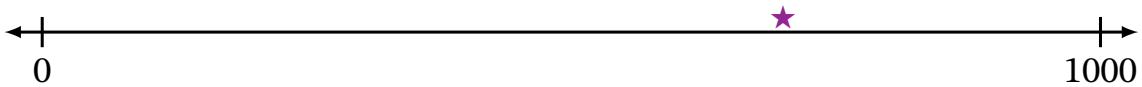

600

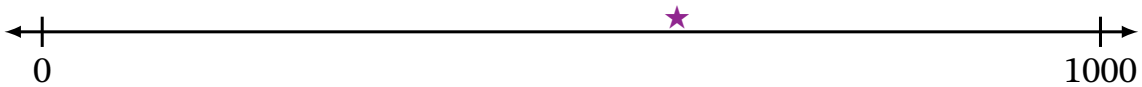

800

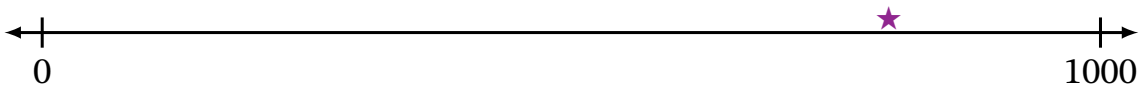

1000

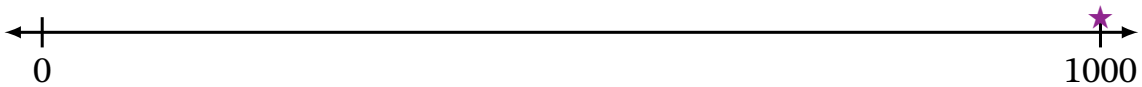

200

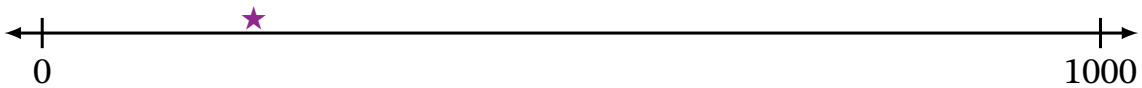

500

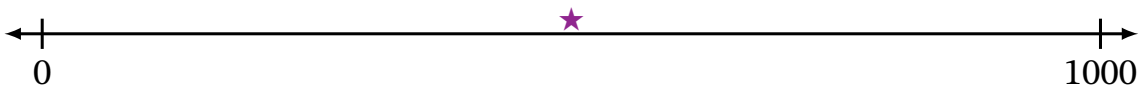

900

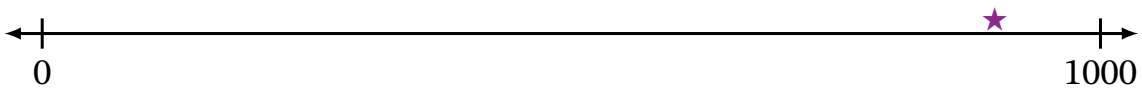