Placing Numbers on Number Lines (G)

Name: _____ Date: _____ Score: _____

Draw a star at the place on the number line where you would find each number.

1000

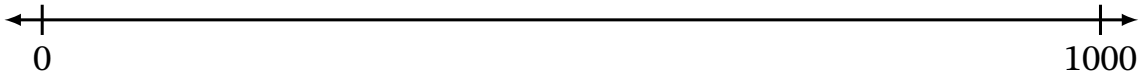

800

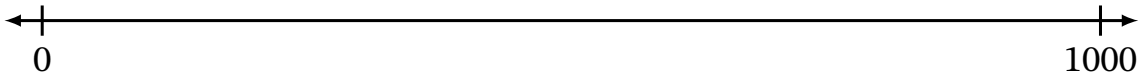

200

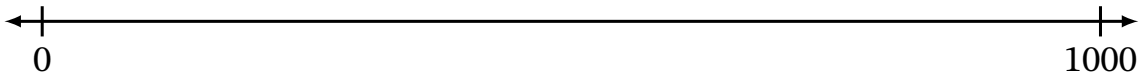

300

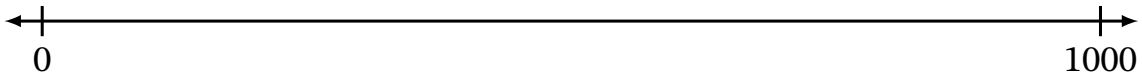

700

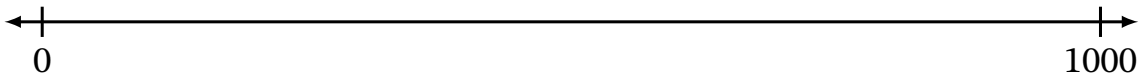

600

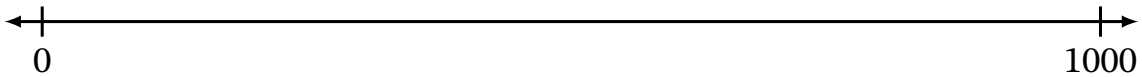

500

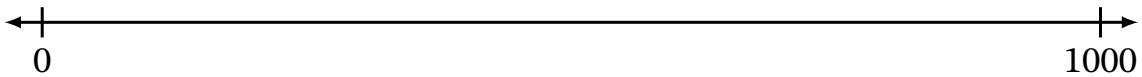

100

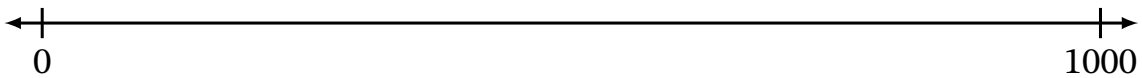

900

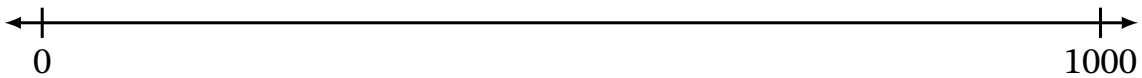

400

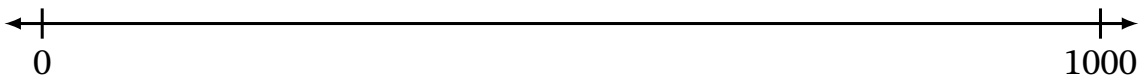

Placing Numbers on Number Lines (G) Answers

Name: _____ Date: _____ Score: _____

Draw a star at the place on the number line where you would find each number.

1000

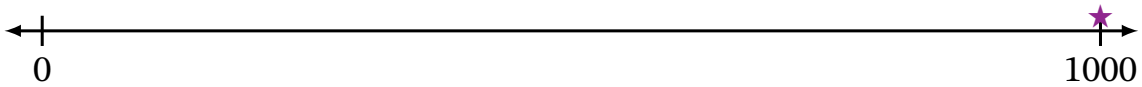

800

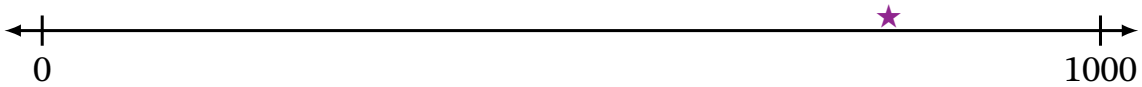

200

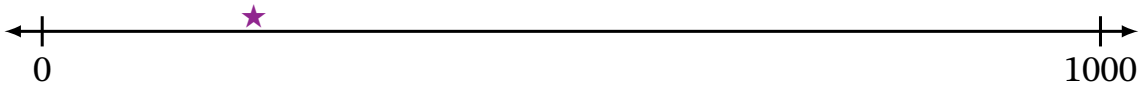

300

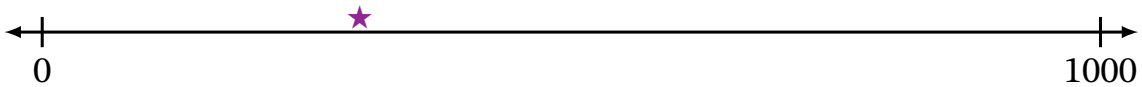

700

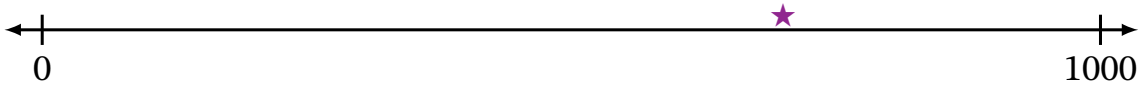

600

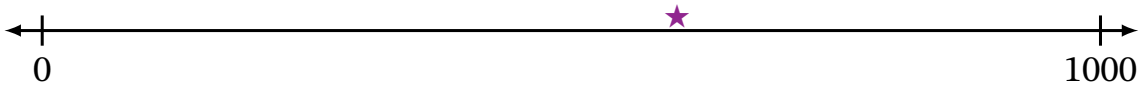

500

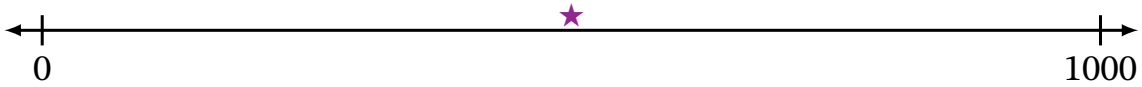

100

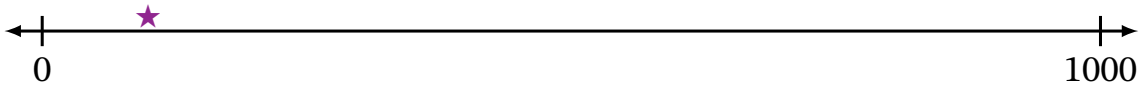

900

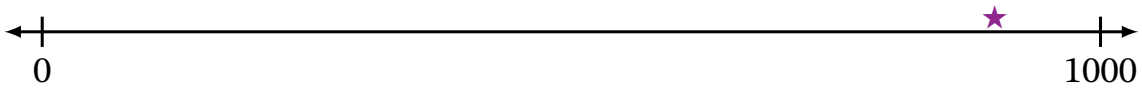

400

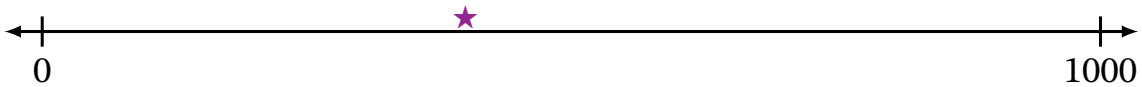