Placing Numbers on Number Lines (F)

Name: _____ Date: _____ Score: _____

Draw a star at the place on the number line where you would find each number.

800

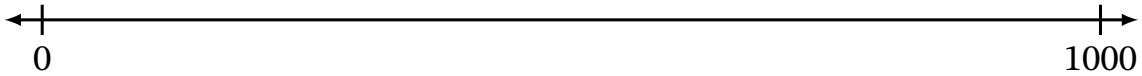

500

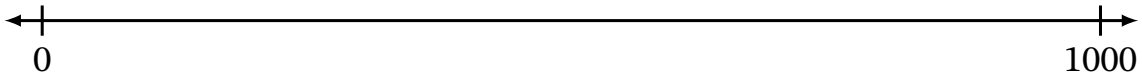

300

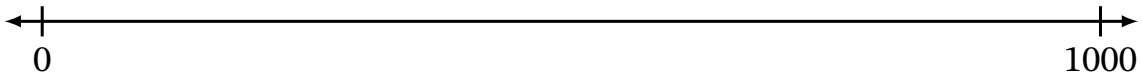

1000

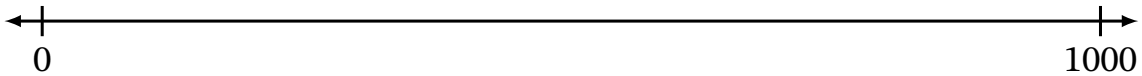

200

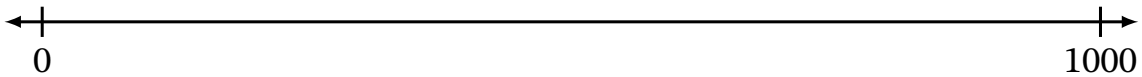

700

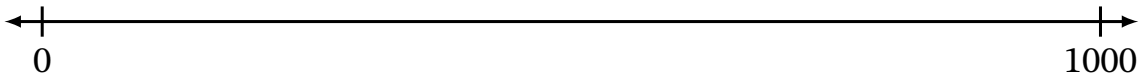

600

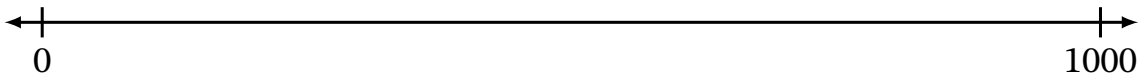

100

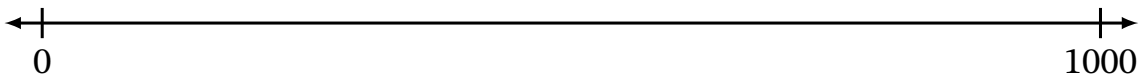

400

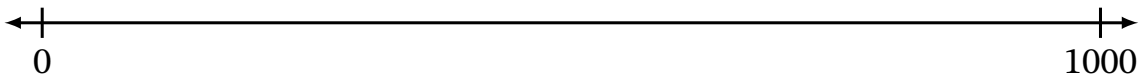

900

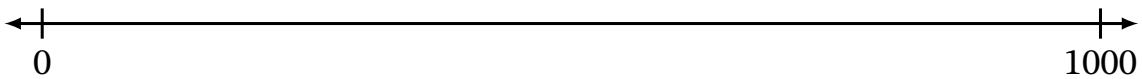

Placing Numbers on Number Lines (F) Answers

Name: _____ Date: _____ Score: _____

Draw a star at the place on the number line where you would find each number.

800

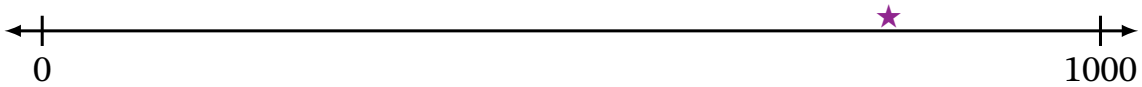

500

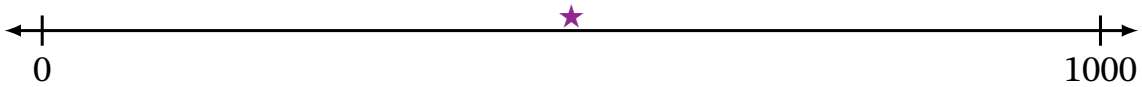

300

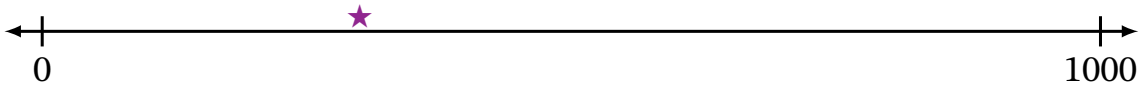

1000

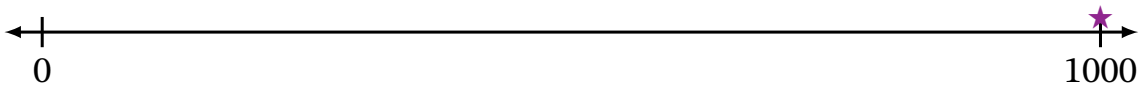

200

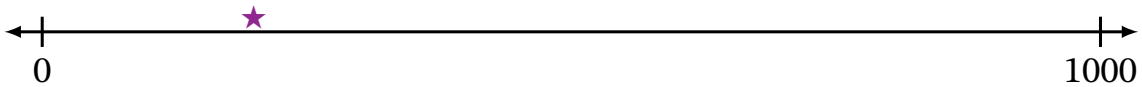

700

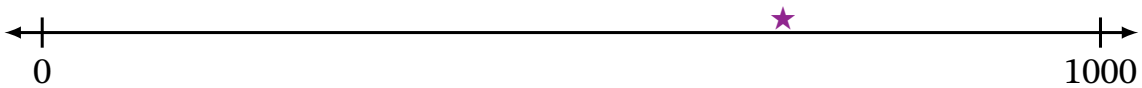

600

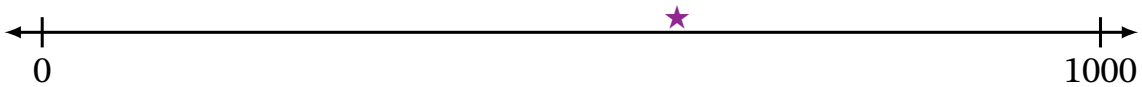

100

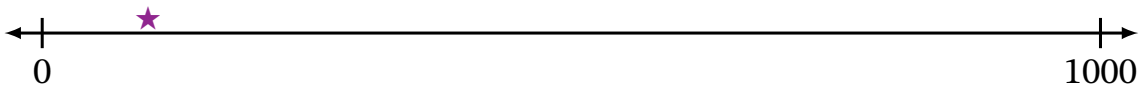

400

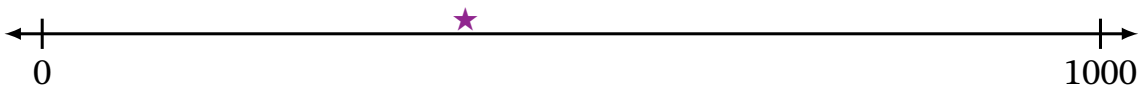

900

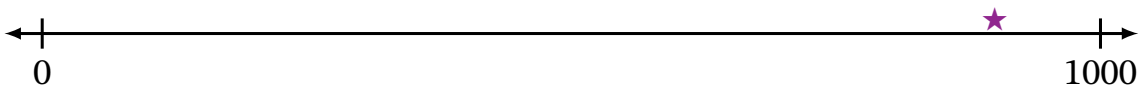