Placing Numbers on Number Lines (E)

Name: _____ Date: _____ Score: _____

Draw a star at the place on the number line where you would find each number.

700

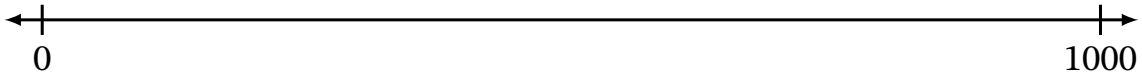

300

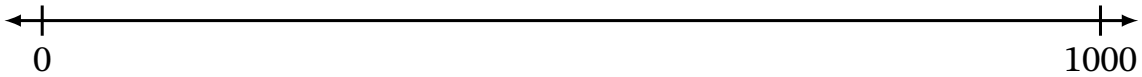

600

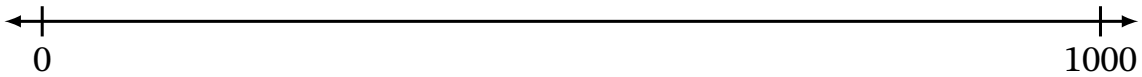

900

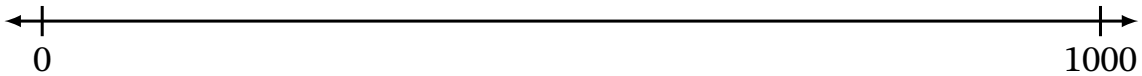

200

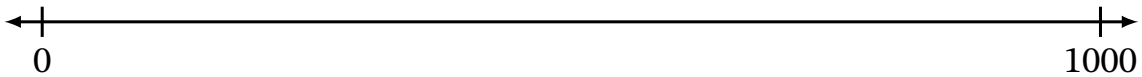

800

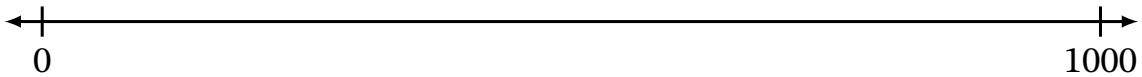

400

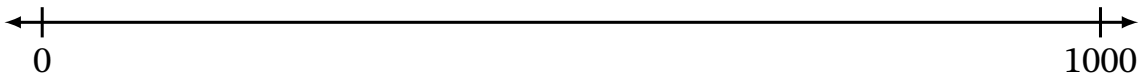

1000

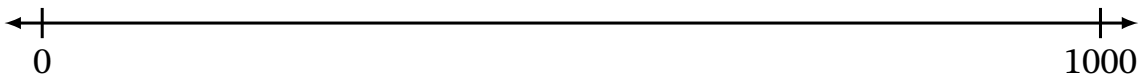

500

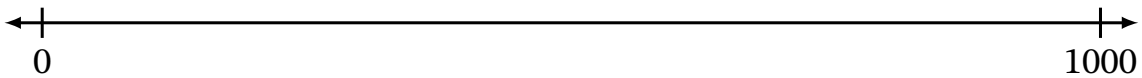

100

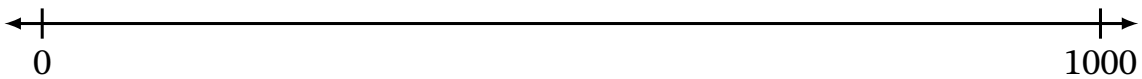

Placing Numbers on Number Lines (E) Answers

Name: _____ Date: _____ Score: _____

Draw a star at the place on the number line where you would find each number.

700

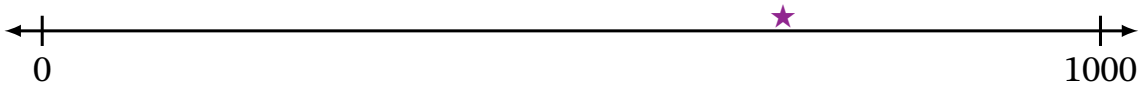

300

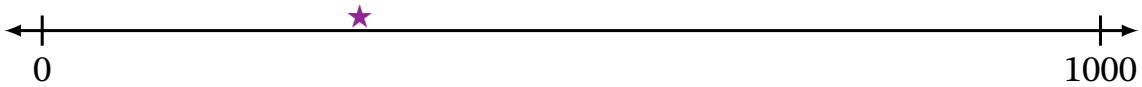

600

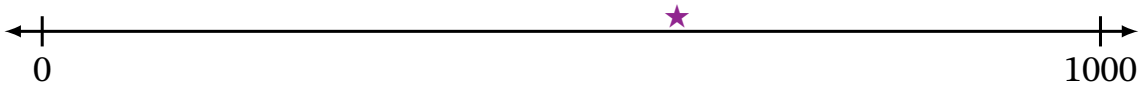

900

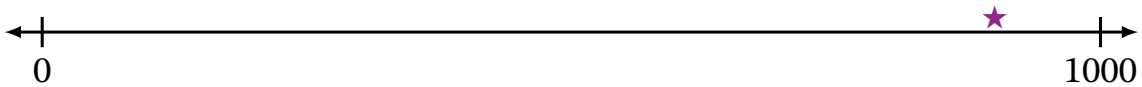

200

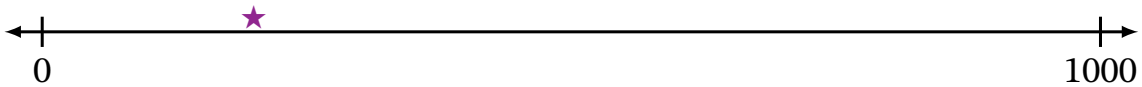

800

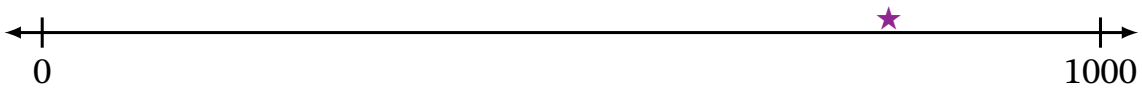

400

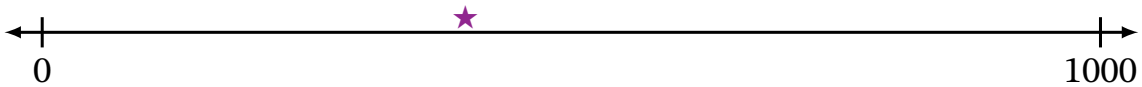

1000

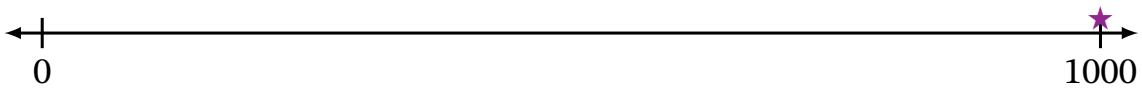

500

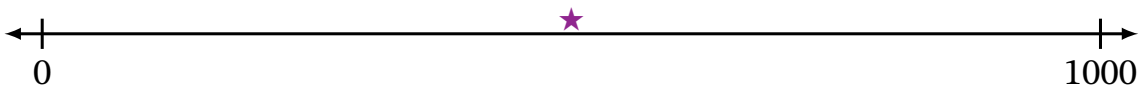

100

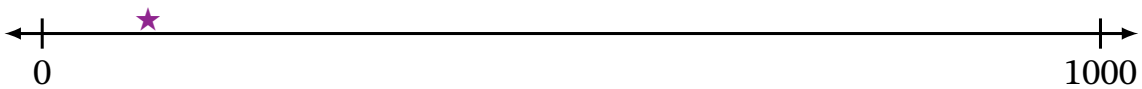