Placing Numbers on Number Lines (D)

Name: _____ Date: _____ Score: _____

Draw a star at the place on the number line where you would find each number.

1000

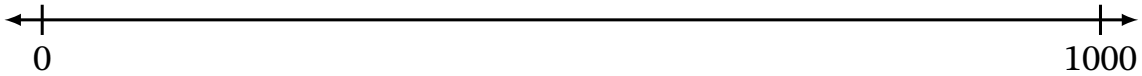

900

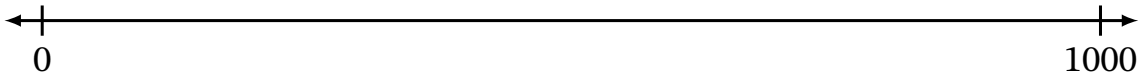

500

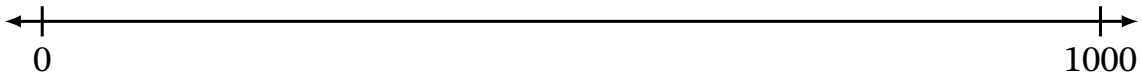

700

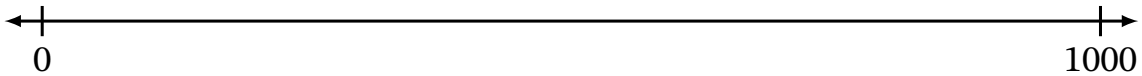

200

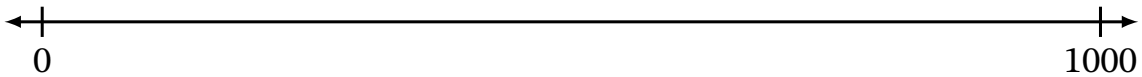

100

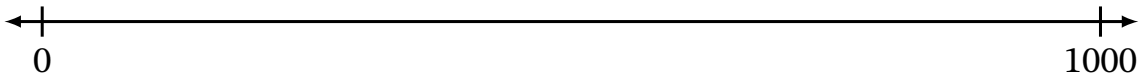

300

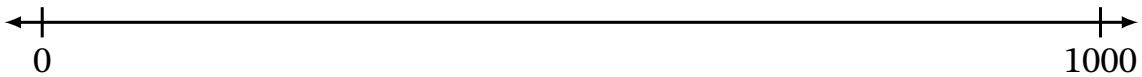

400

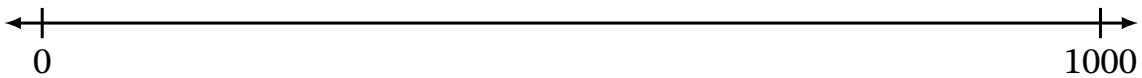

600

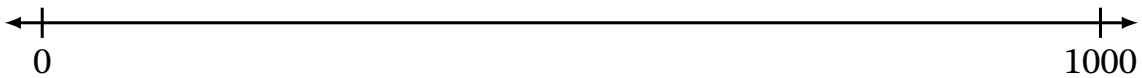

800

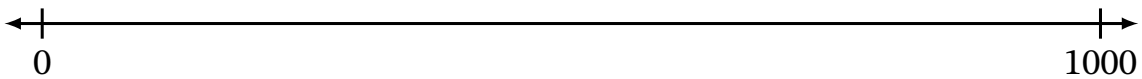

Placing Numbers on Number Lines (D) Answers

Name: _____ Date: _____ Score: _____

Draw a star at the place on the number line where you would find each number.

1000

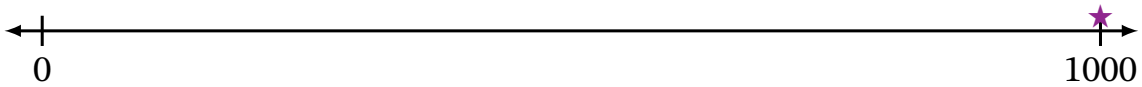

900

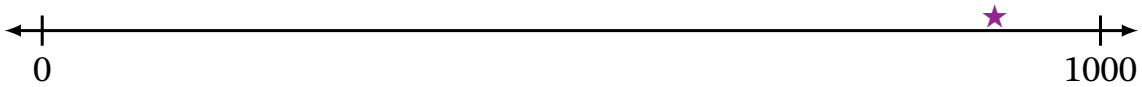

500

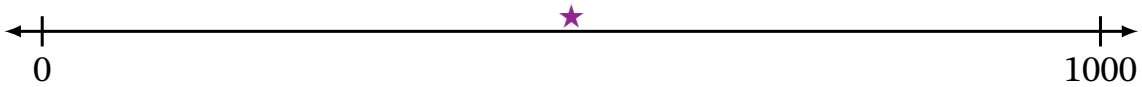

700

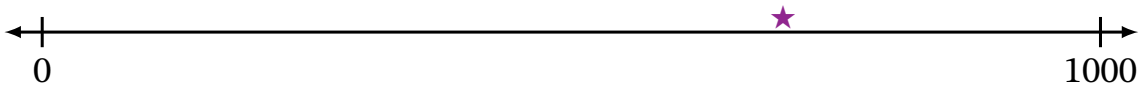

200

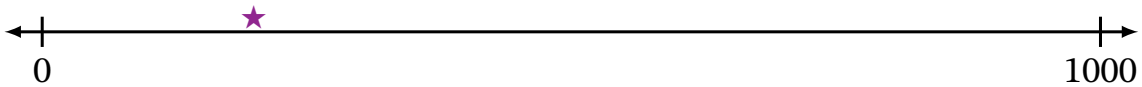

100

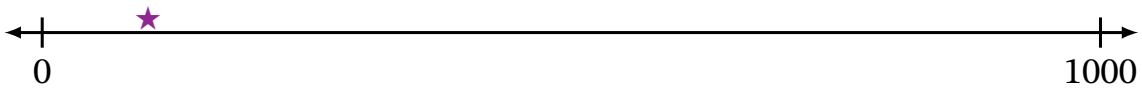

300

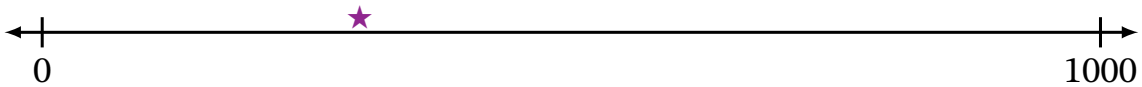

400

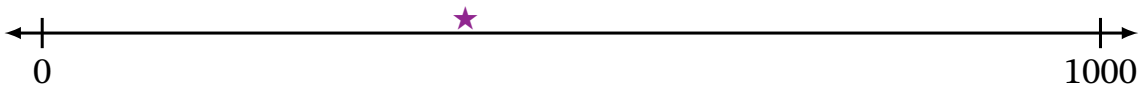

600

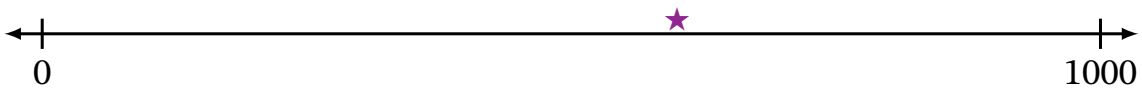

800

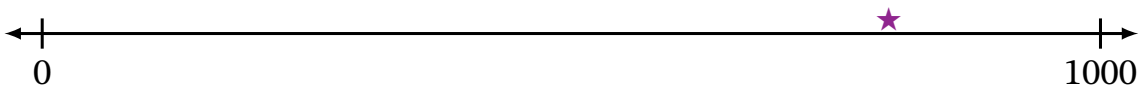