Placing Numbers on Number Lines (C)

Name: _____ Date: _____ Score: _____

Draw a star at the place on the number line where you would find each number.

600

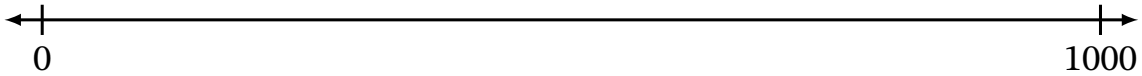

300

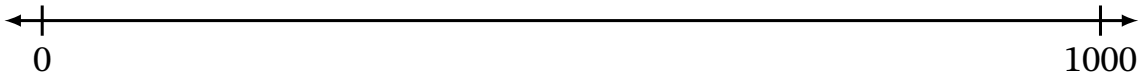

400

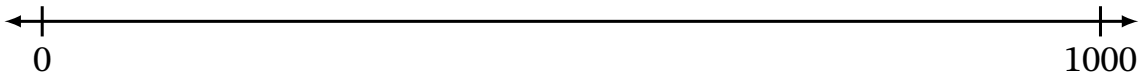

100

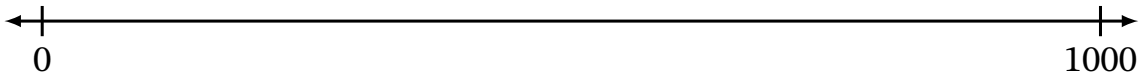

1000

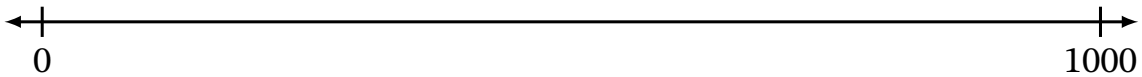

700

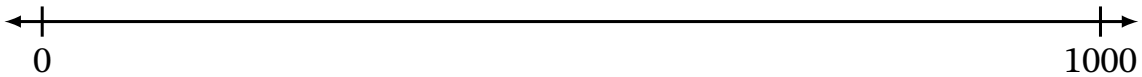

200

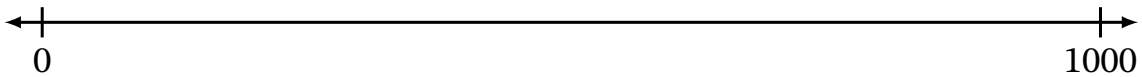

500

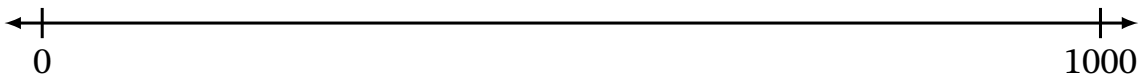

900

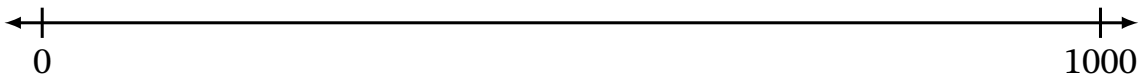

800

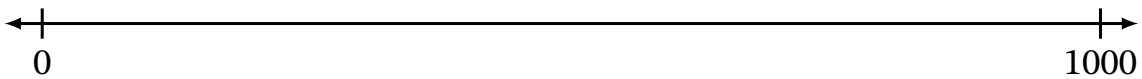

Placing Numbers on Number Lines (C) Answers

Name: _____ Date: _____ Score: _____

Draw a star at the place on the number line where you would find each number.

600

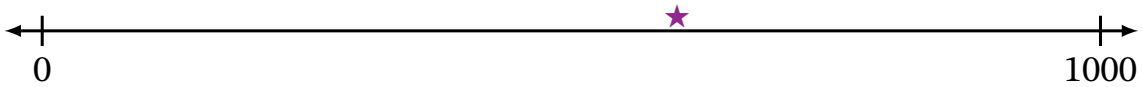

300

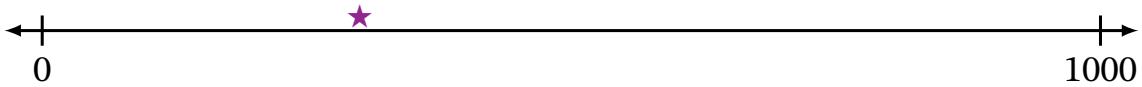

400

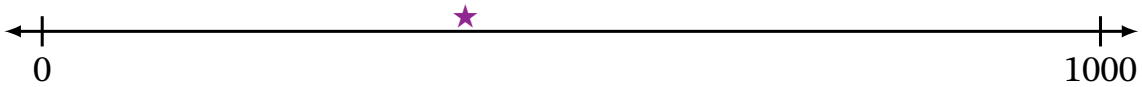

100

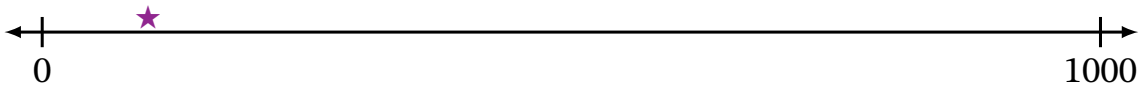

1000

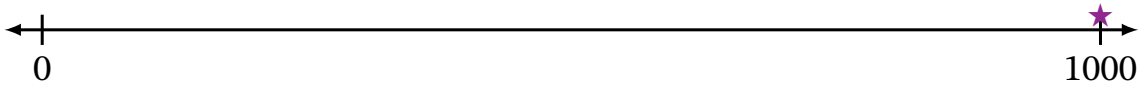

700

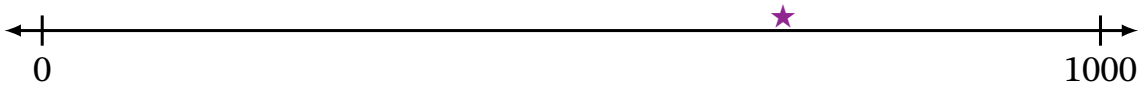

200

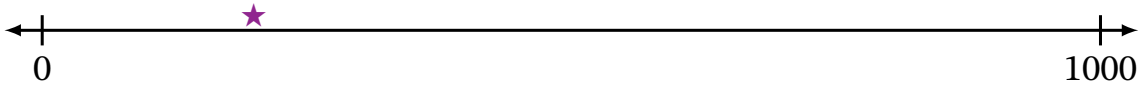

500

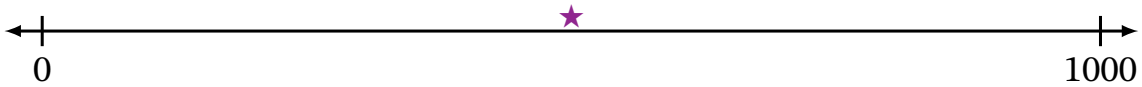

900

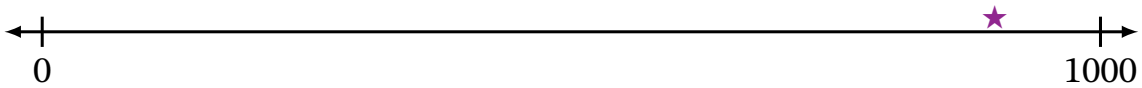

800

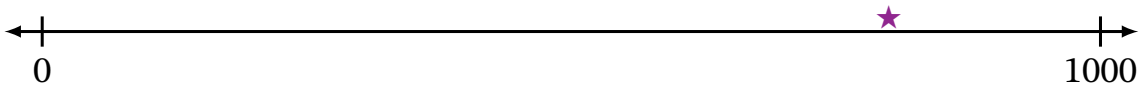