# Placing Numbers on Number Lines (A)

Name: _____ Date: _____ Score: _____

Draw a star at the place on the number line where you would find each number.

50

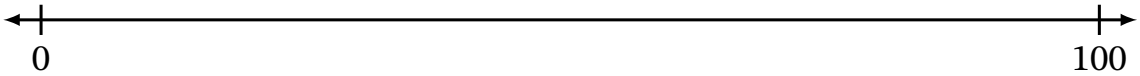


100

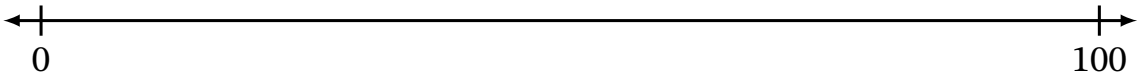


90

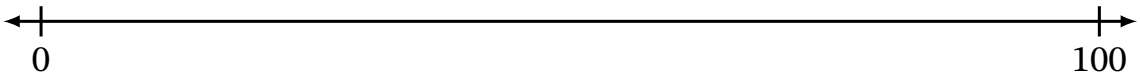


0

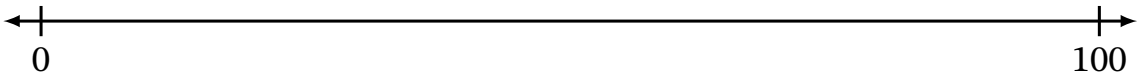


40

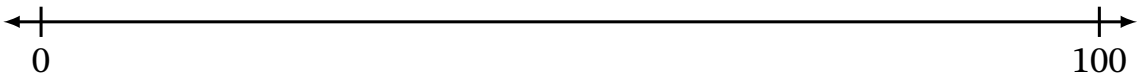


30

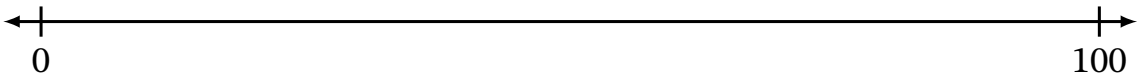


60

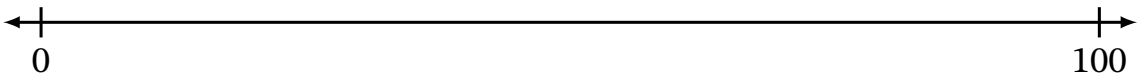


20

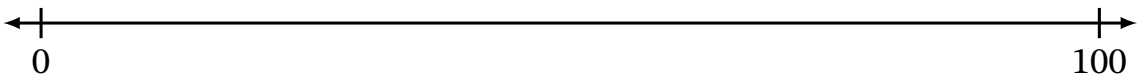


80

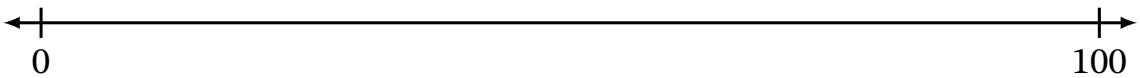


70

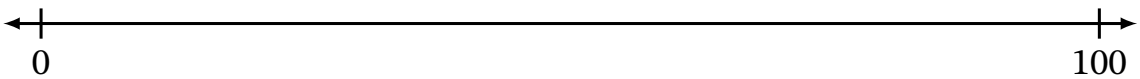

# Placing Numbers on Number Lines (A) Answers

Name: _____ Date: _____ Score: _____

Draw a star at the place on the number line where you would find each number.

50

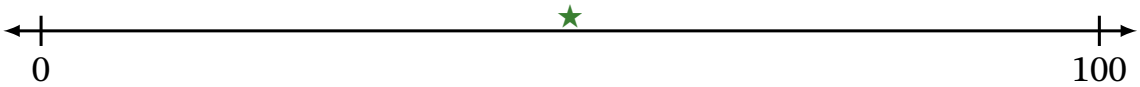


100

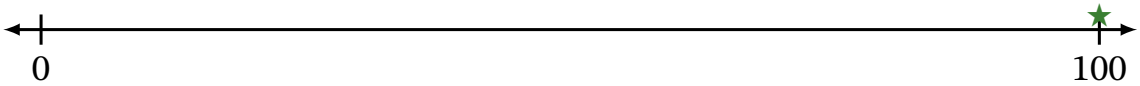


90

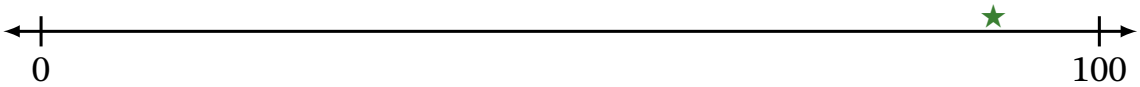


0

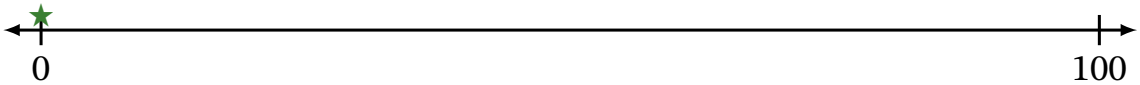


40

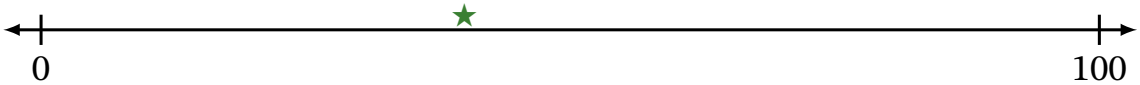


30

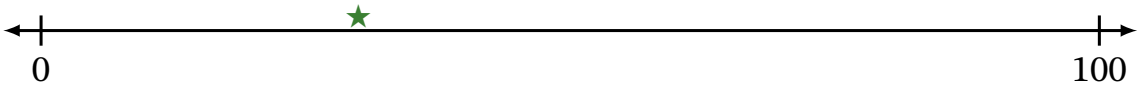


60

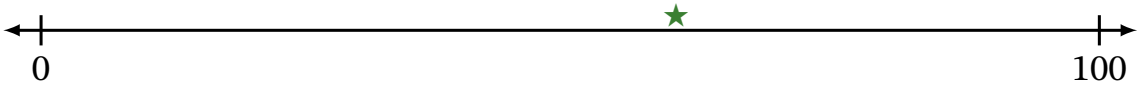


20

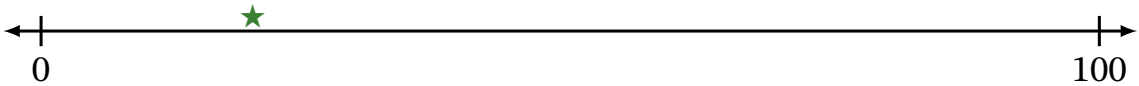


80

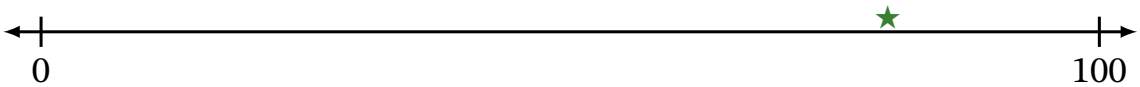


70

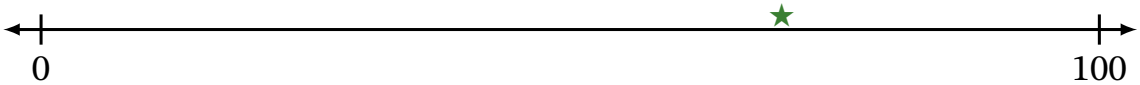

# Placing Numbers on Number Lines (B)

Name: _____ Date: _____ Score: _____

Draw a star at the place on the number line where you would find each number.

70

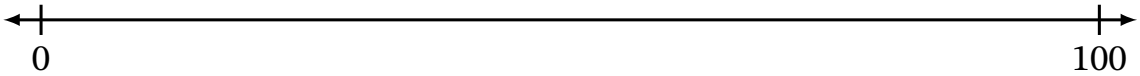


60

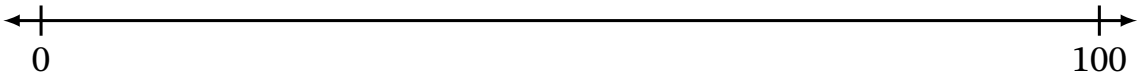


100

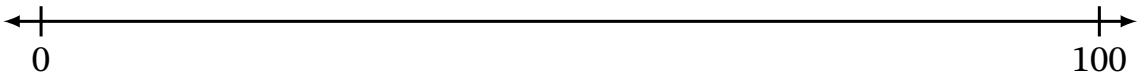


20

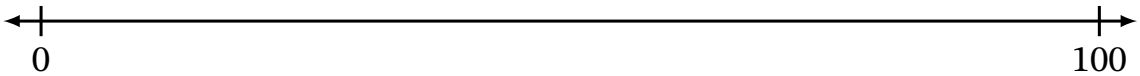


50

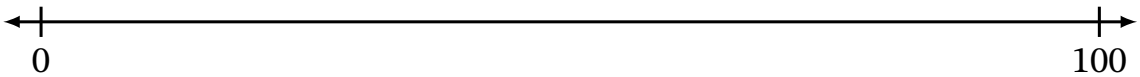


30

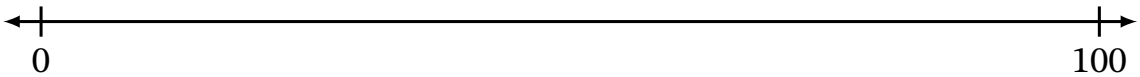


80

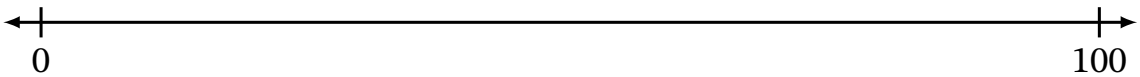


90

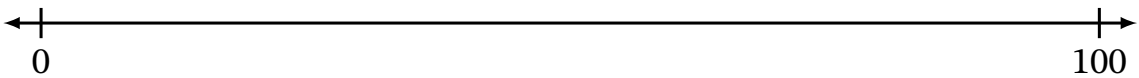


40

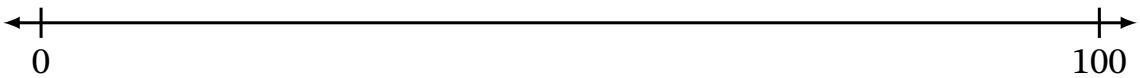


10

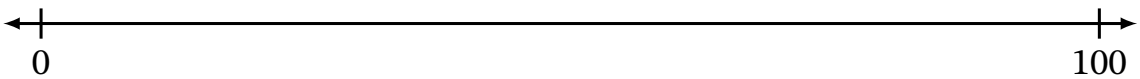

# Placing Numbers on Number Lines (B) Answers

Name: _____ Date: _____ Score: _____

Draw a star at the place on the number line where you would find each number.

70

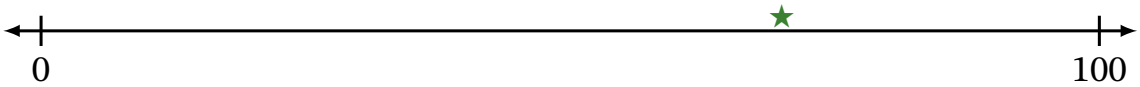


60

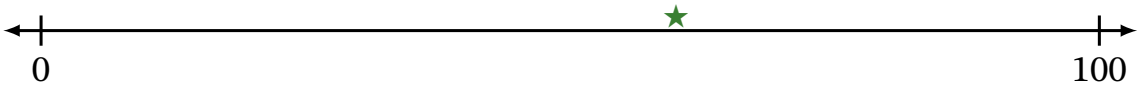


100

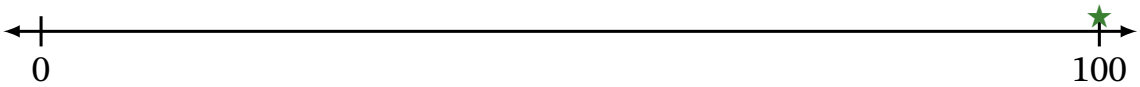


20

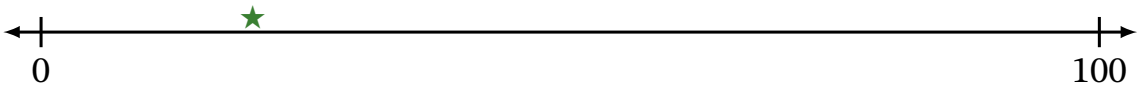


50

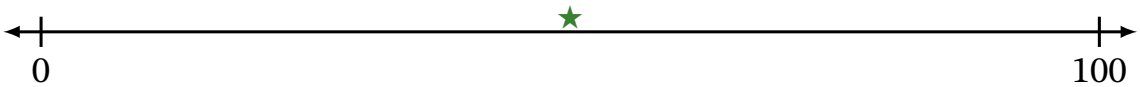


30

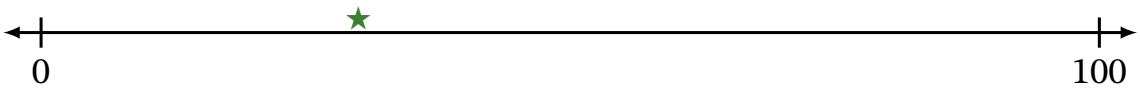


80

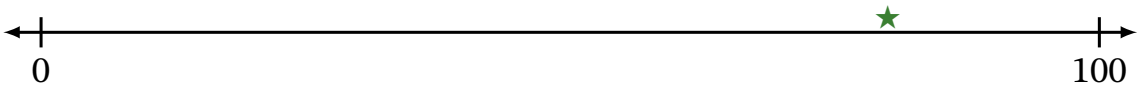


90

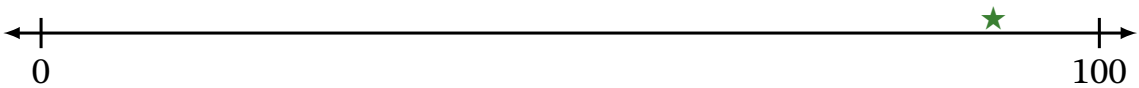


40

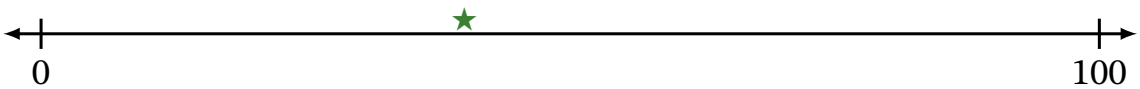


10

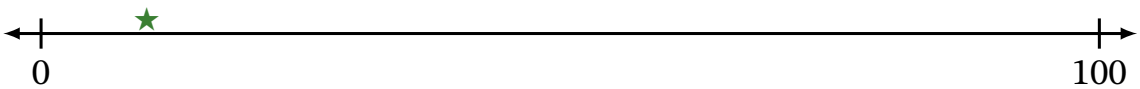

# Placing Numbers on Number Lines (C)

Name: _____ Date: _____ Score: _____

Draw a star at the place on the number line where you would find each number.

50

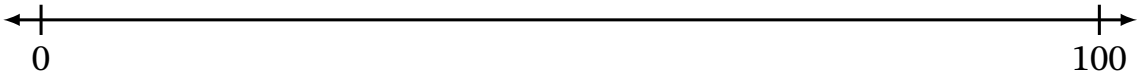


70

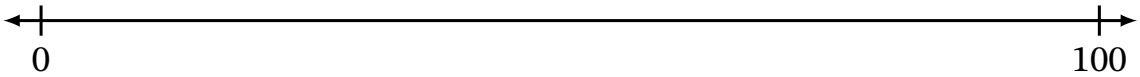


80

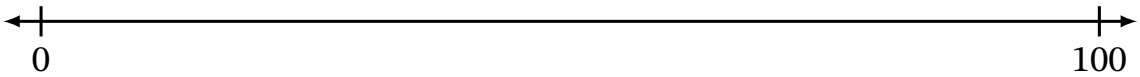


20

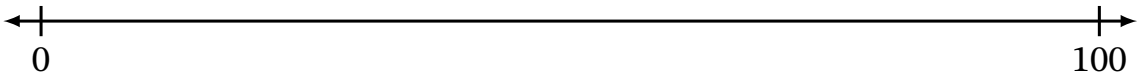


90

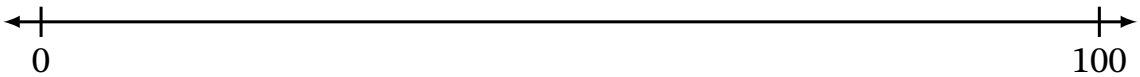


60

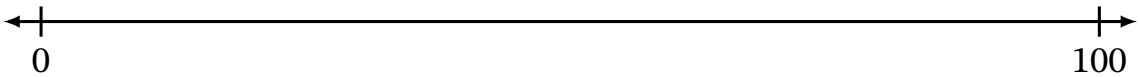


0

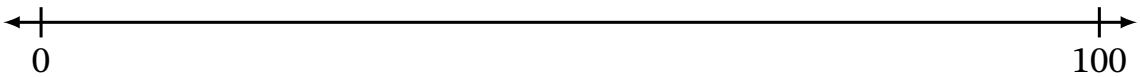


30

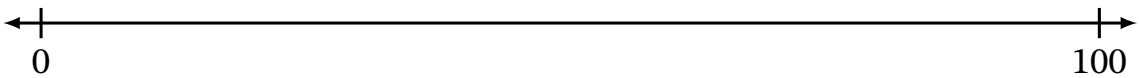


100

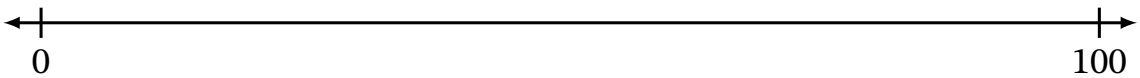


40

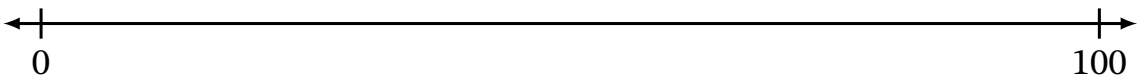

# Placing Numbers on Number Lines (C) Answers

Name: _____ Date: _____ Score: _____

Draw a star at the place on the number line where you would find each number.

50

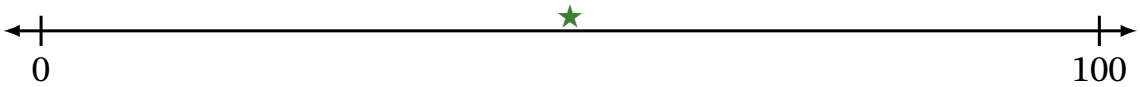


70

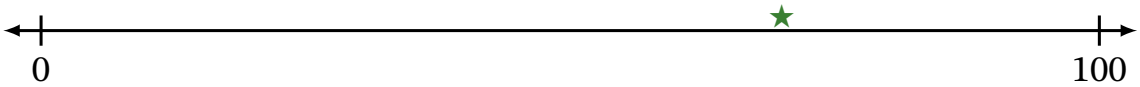


80

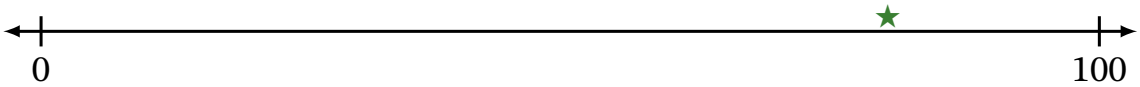


20

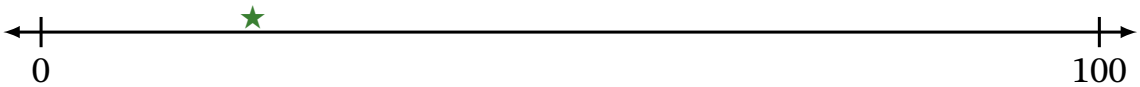


90

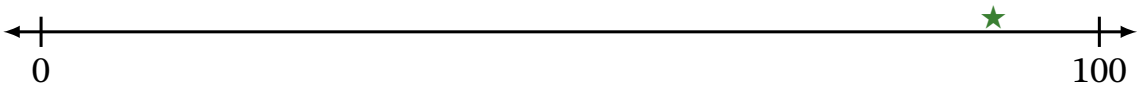


60

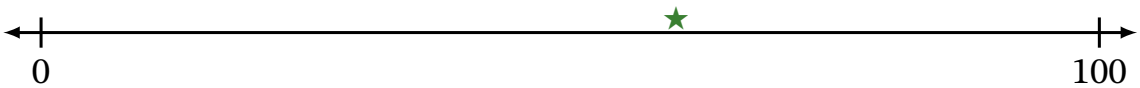


0

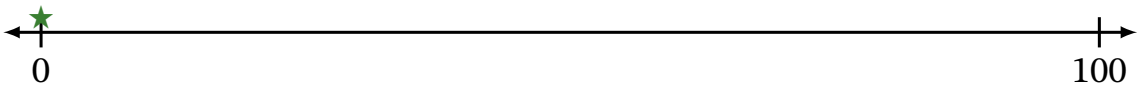


30

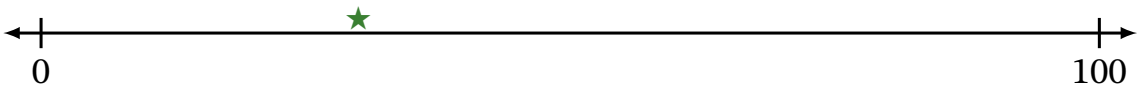


100

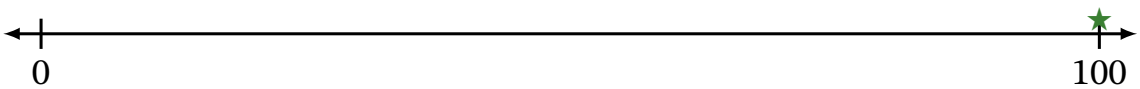


40

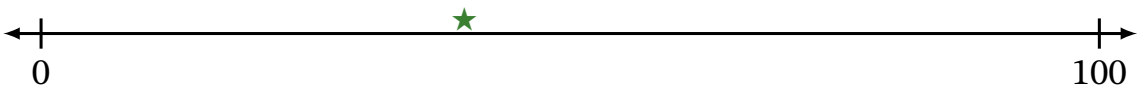

# Placing Numbers on Number Lines (D)

Name: _____ Date: _____ Score: _____

Draw a star at the place on the number line where you would find each number.

90

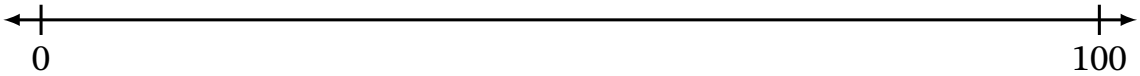


60

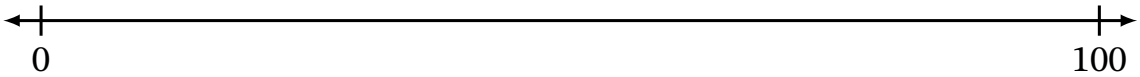


40

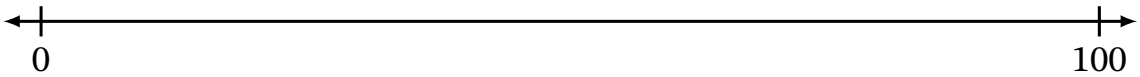


50

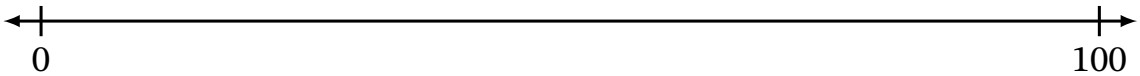


10

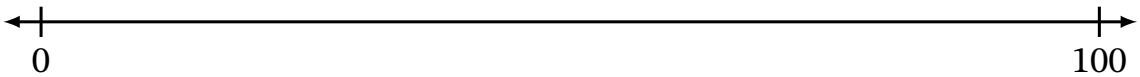


80

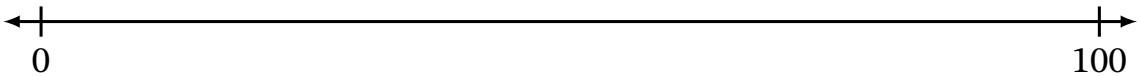


30

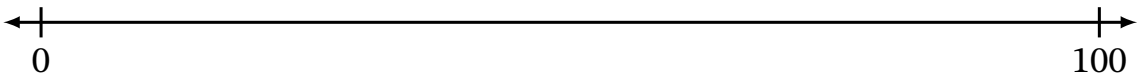


20

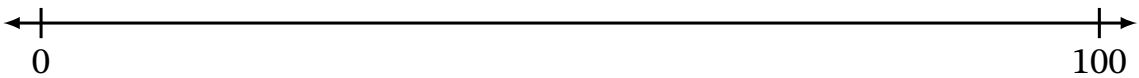


100

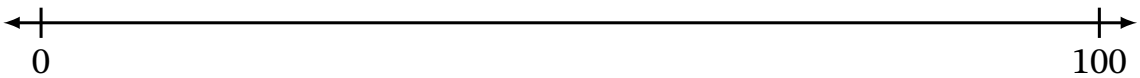


70

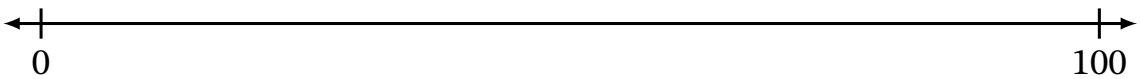

# Placing Numbers on Number Lines (D) Answers

Name: _____ Date: _____ Score: _____

Draw a star at the place on the number line where you would find each number.

90

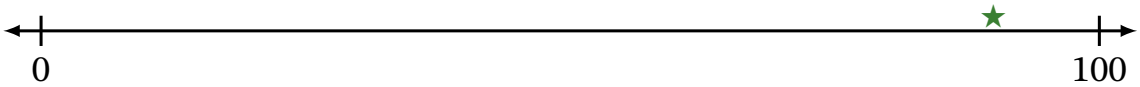


60

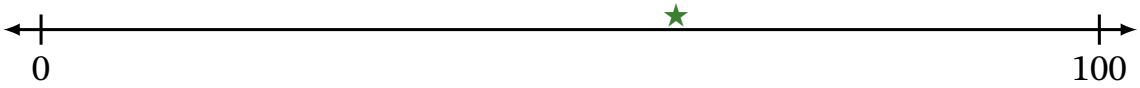


40

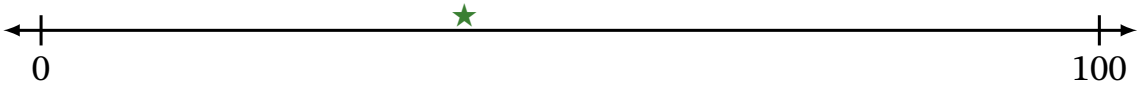


50

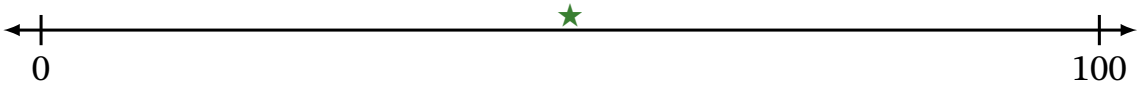


10

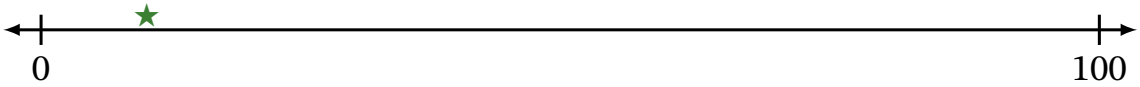


80

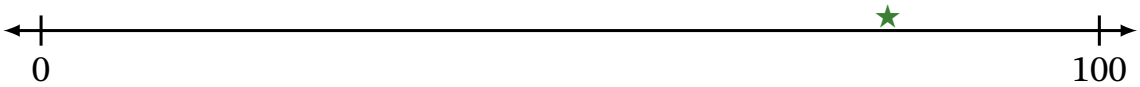


30

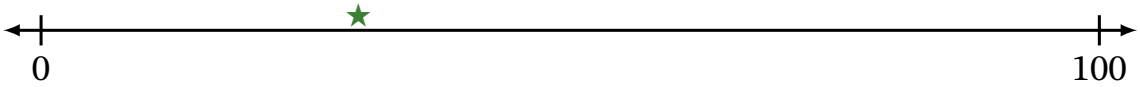


20

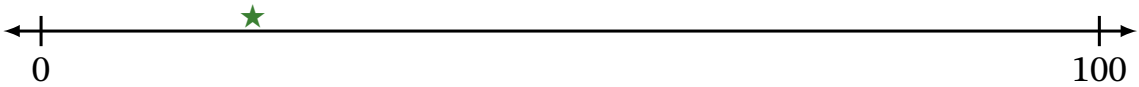


100

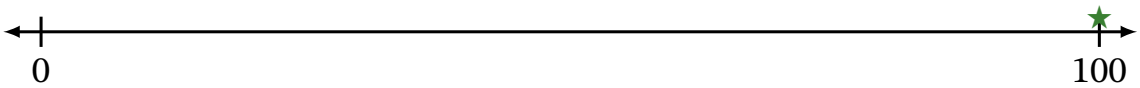


70

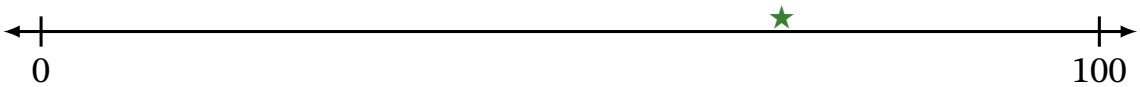

# Placing Numbers on Number Lines (E)

Name: _____ Date: _____ Score: _____

Draw a star at the place on the number line where you would find each number.

90

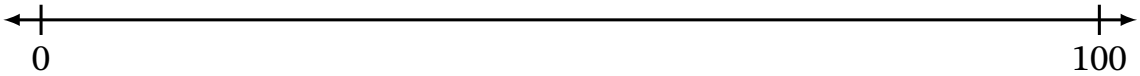


80

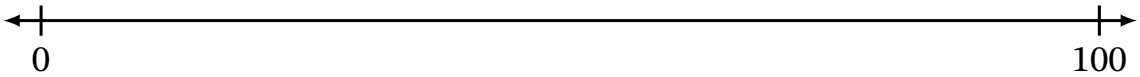


40

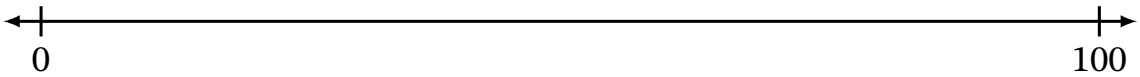


20

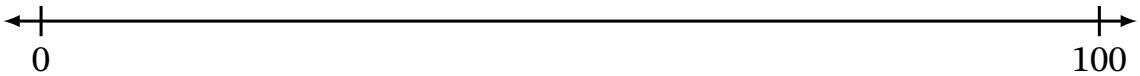


30

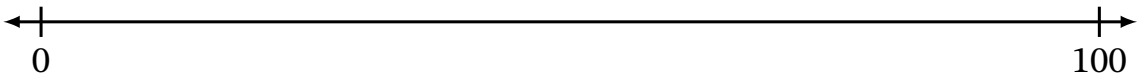


100

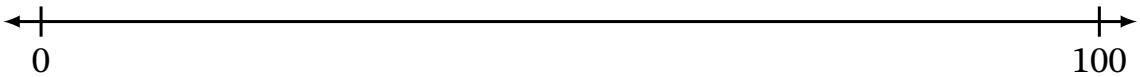


10

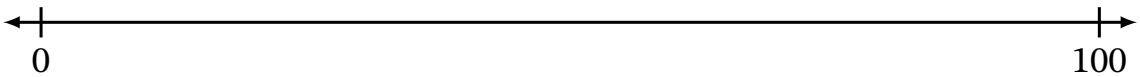


70

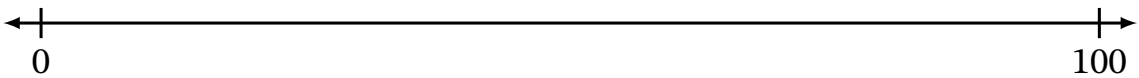


60

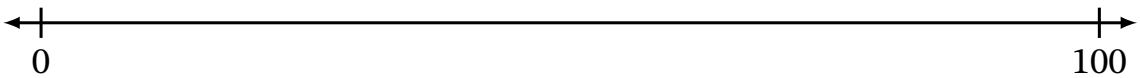


50

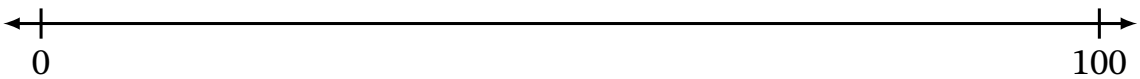

# Placing Numbers on Number Lines (E) Answers

Name: _____ Date: _____ Score: _____

Draw a star at the place on the number line where you would find each number.

90

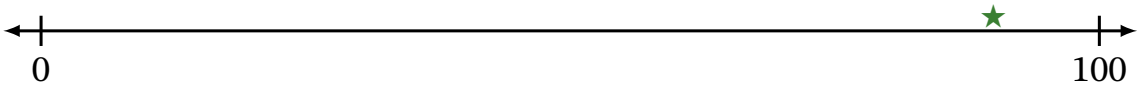


80

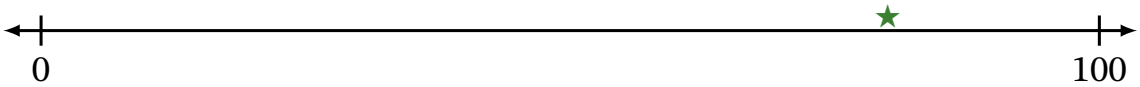


40

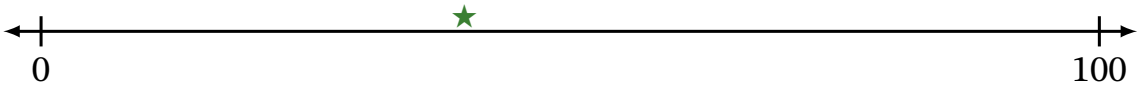


20

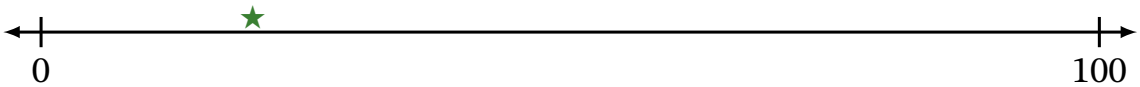


30

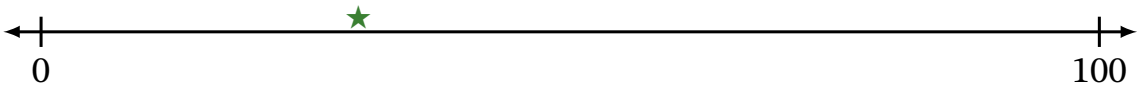


100

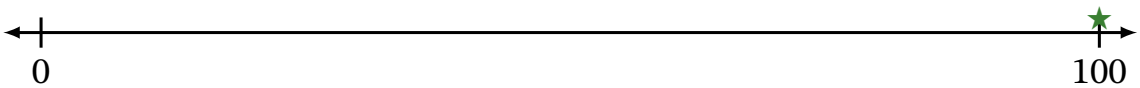


10

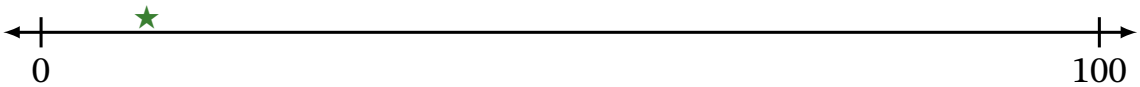


70

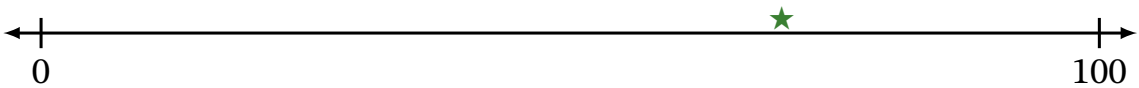


60

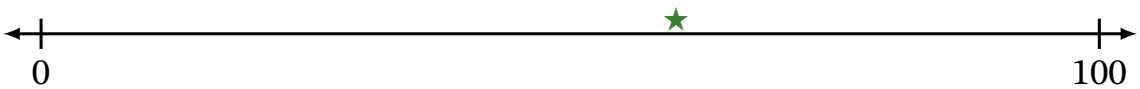


50

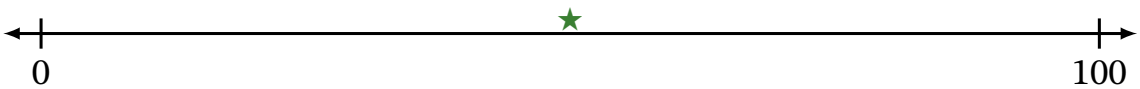

# Placing Numbers on Number Lines (F)

Name: _____ Date: _____ Score: _____

Draw a star at the place on the number line where you would find each number.

10

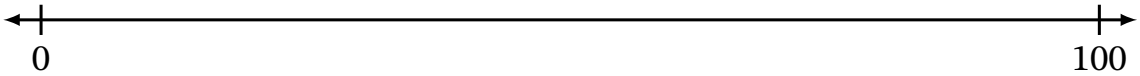


70

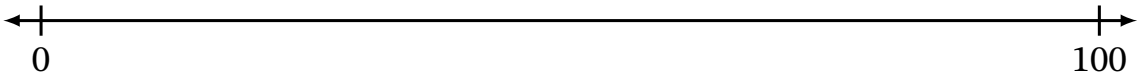


30

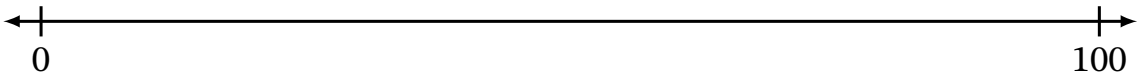


100

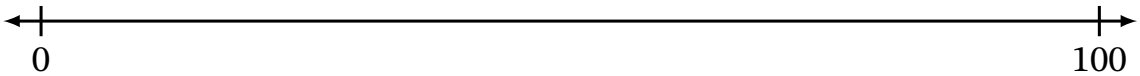


20

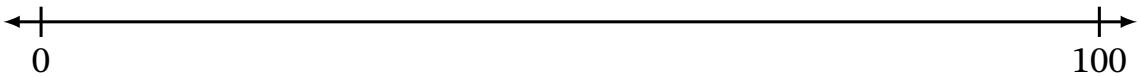


60

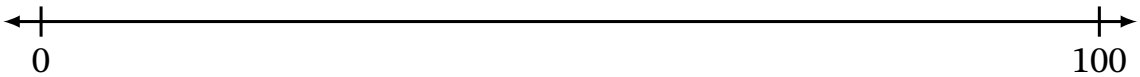


40

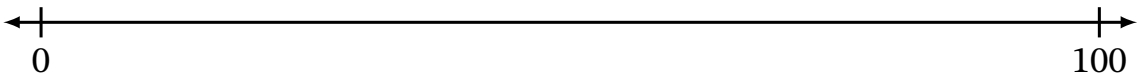


50

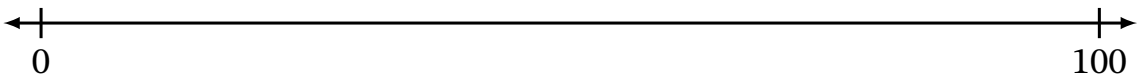


80

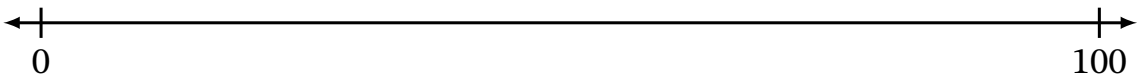


90

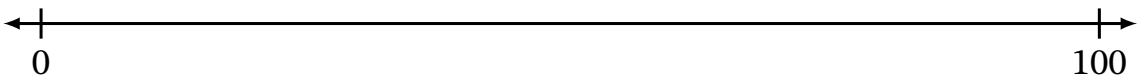

# Placing Numbers on Number Lines (F) Answers

Name: _____ Date: _____ Score: _____

Draw a star at the place on the number line where you would find each number.

10

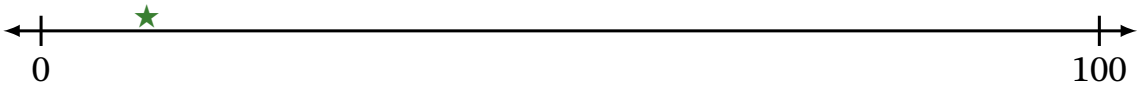


70

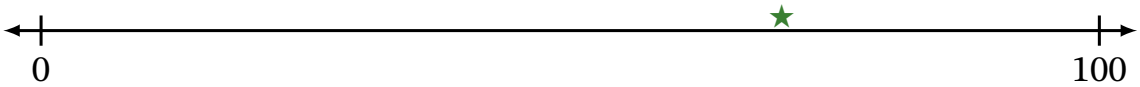


30

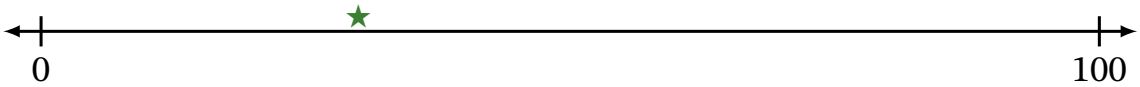


100

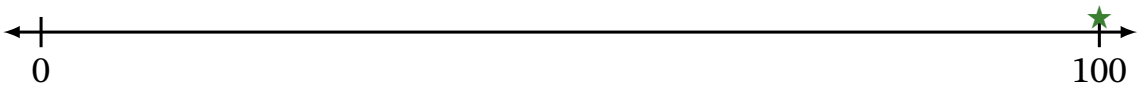


20

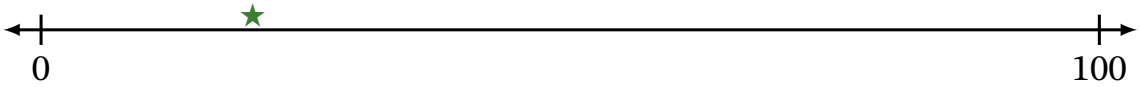


60

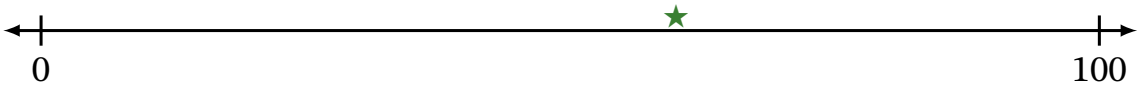


40

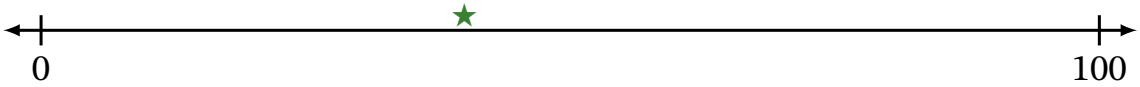


50

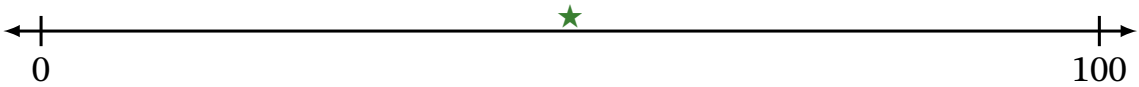


80

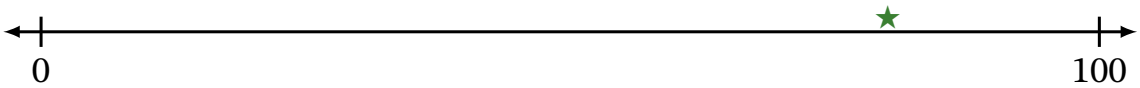


90

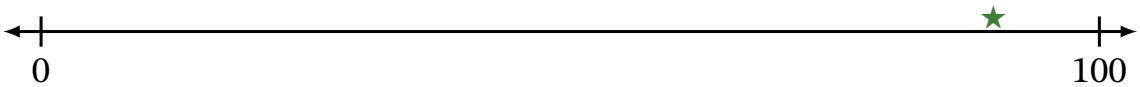

# Placing Numbers on Number Lines (G)

Name: _____ Date: _____ Score: _____

Draw a star at the place on the number line where you would find each number.

20

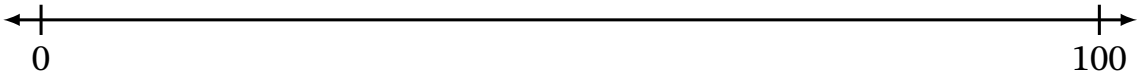


90

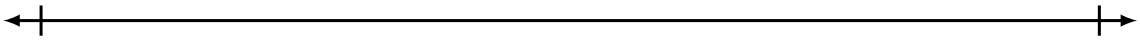


100

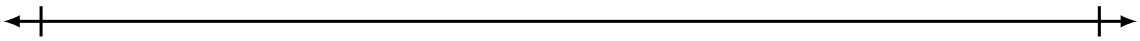


10

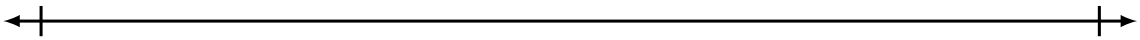


40

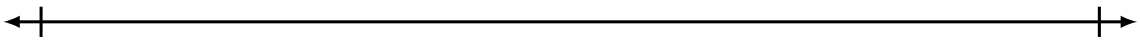


80

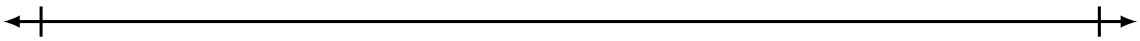


30

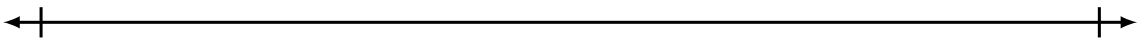


60

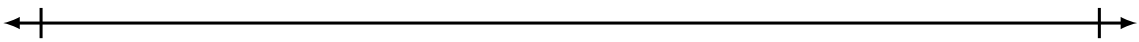


70

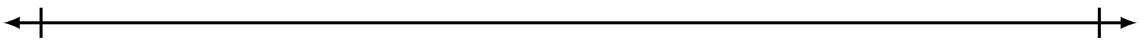


50

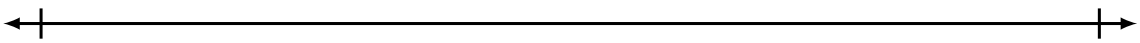

# Placing Numbers on Number Lines (G) Answers

Name: _____ Date: _____ Score: _____

Draw a star at the place on the number line where you would find each number.

20

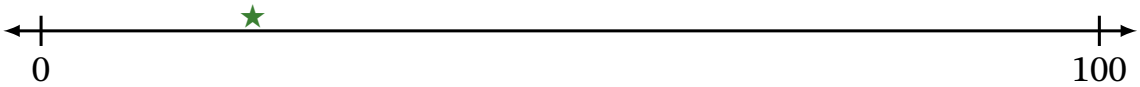


90

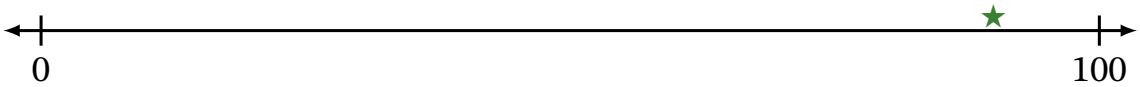


100

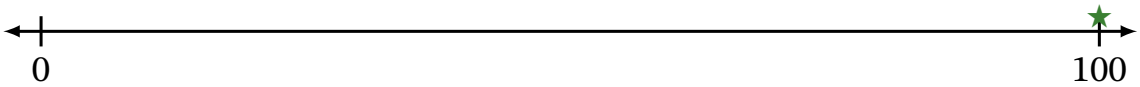


10

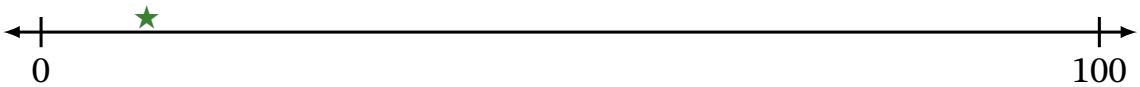


40

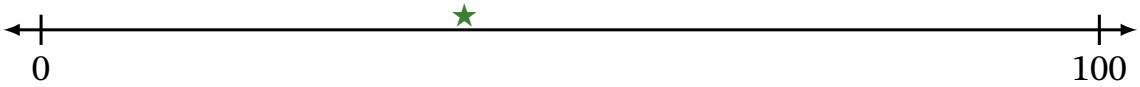


80

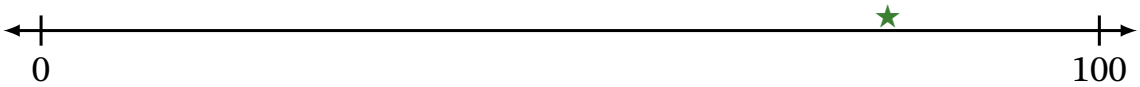


30

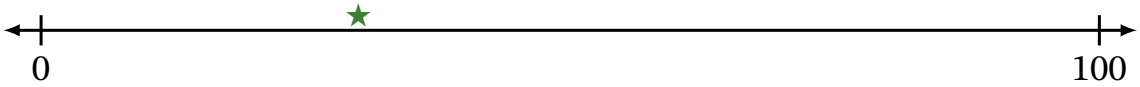


60

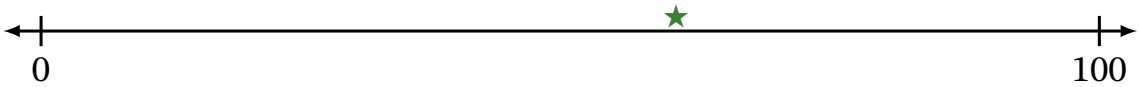


70

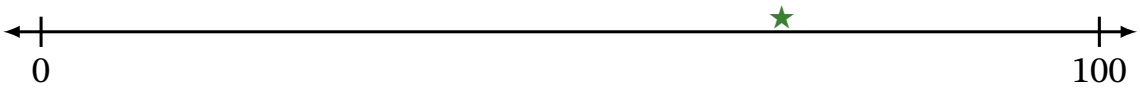


50

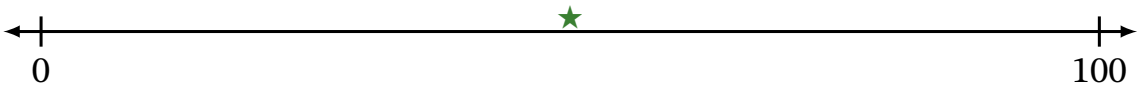

# Placing Numbers on Number Lines (H)

Name: _____ Date: _____ Score: _____

Draw a star at the place on the number line where you would find each number.

80

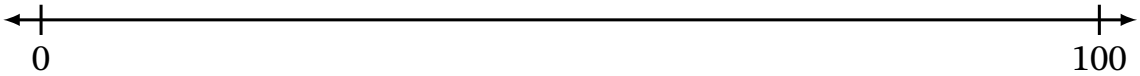


10

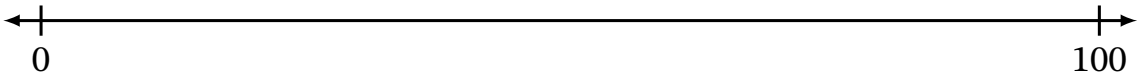


70

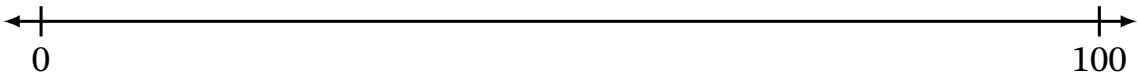


50

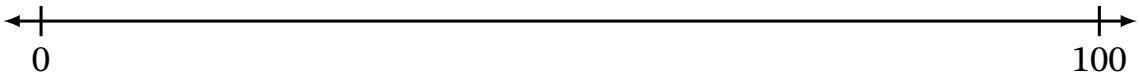


30

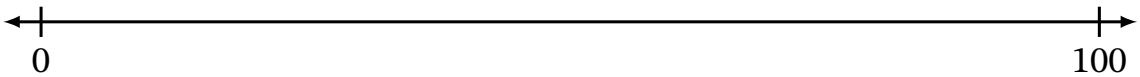


20

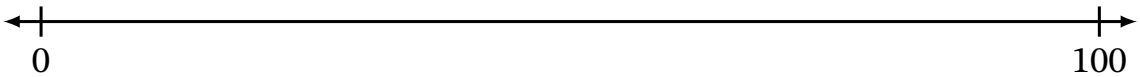


60

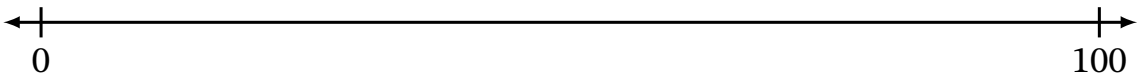


90

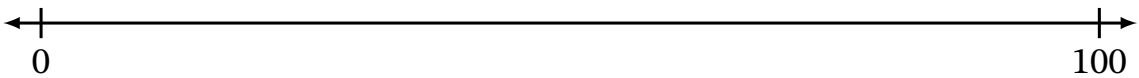


100

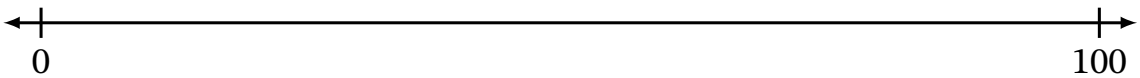


40

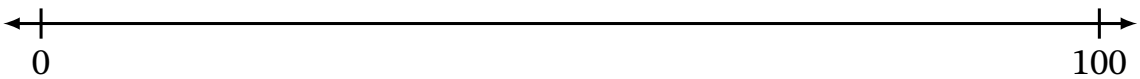

# Placing Numbers on Number Lines (H) Answers

Name: _____ Date: _____ Score: _____

Draw a star at the place on the number line where you would find each number.

80

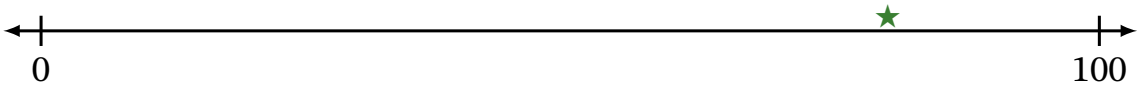


10

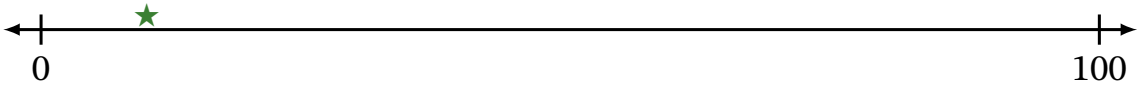


70

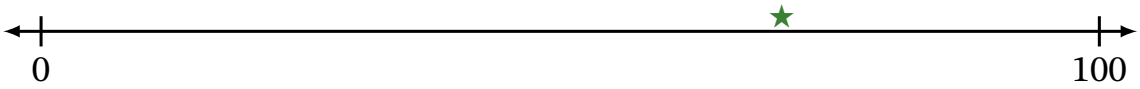


50

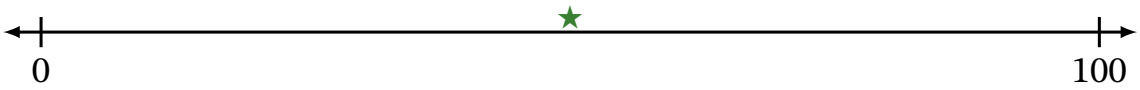


30

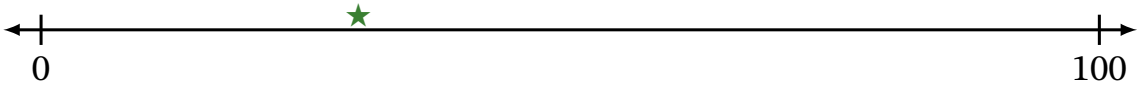


20

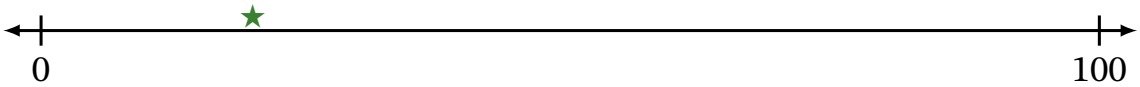


60

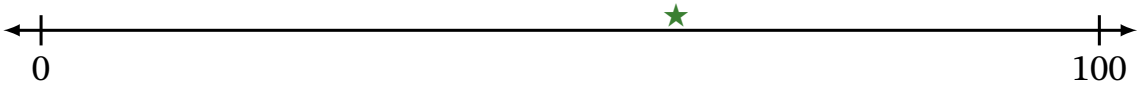


90

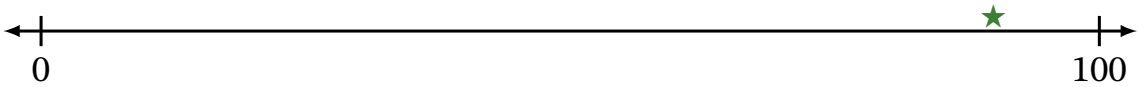


100

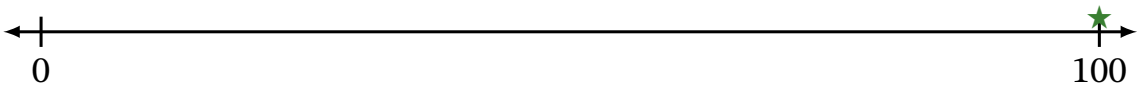


40

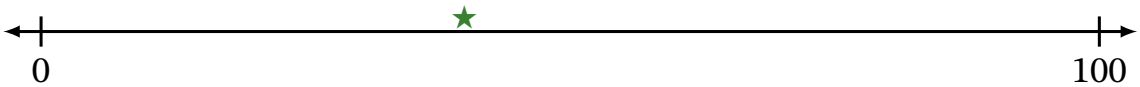

# Placing Numbers on Number Lines (I)

Name: _____ Date: _____ Score: _____

Draw a star at the place on the number line where you would find each number.

40

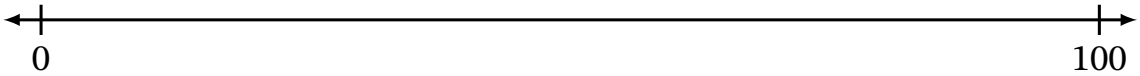


60

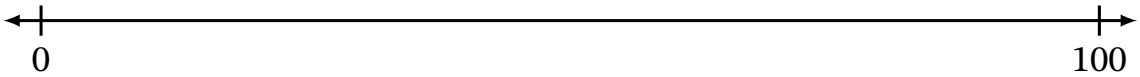


20

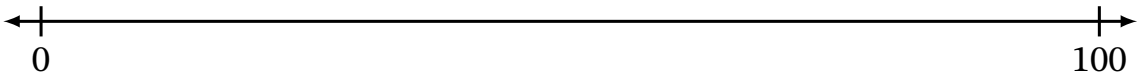


100

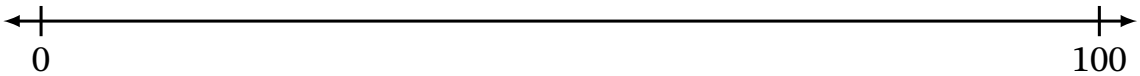


90

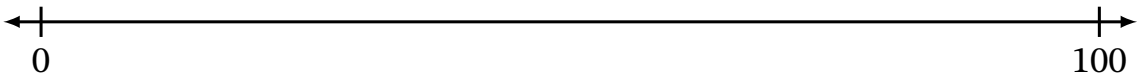


50

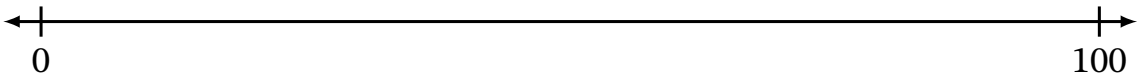


30

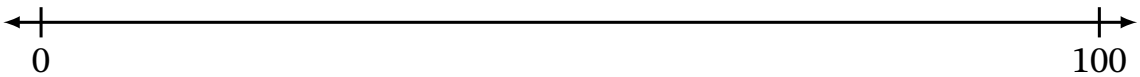


70

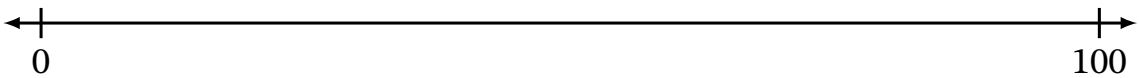


80

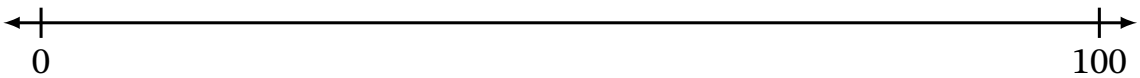


10

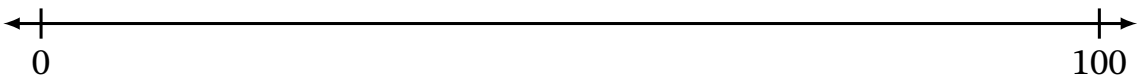

# Placing Numbers on Number Lines (I) Answers

Name: _____ Date: _____ Score: _____

Draw a star at the place on the number line where you would find each number.

40

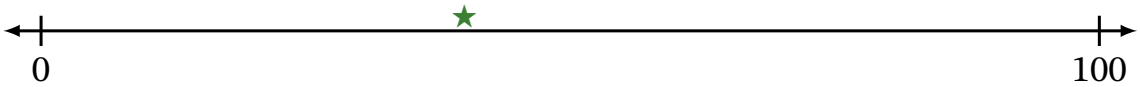


60

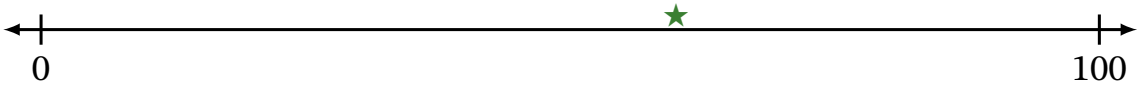


20

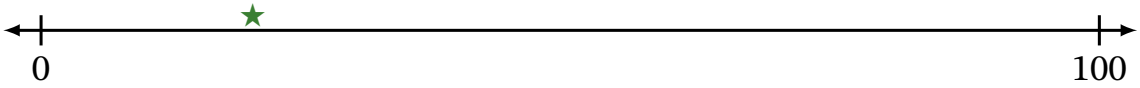


100

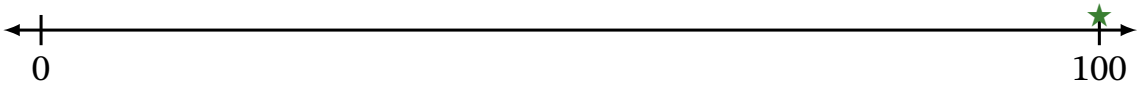


90

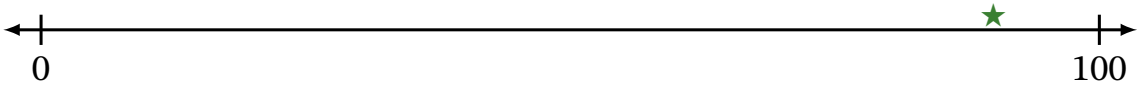


50

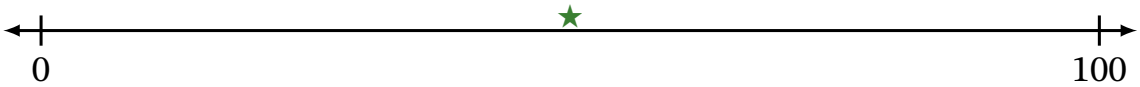


30

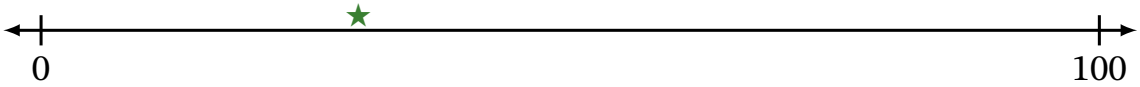


70

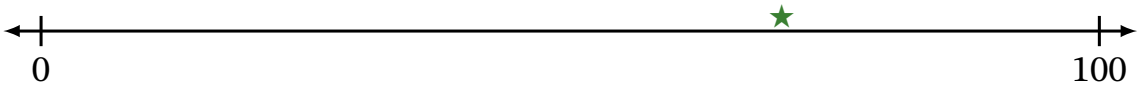


80

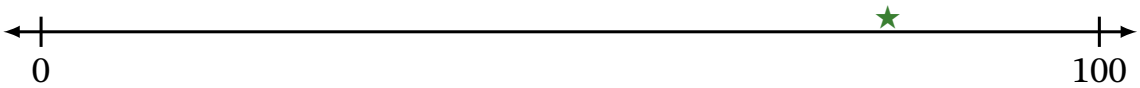


10

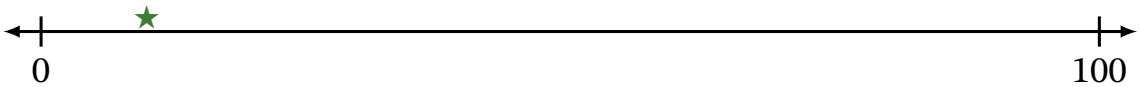

# Placing Numbers on Number Lines (J)

Name: _____ Date: _____ Score: _____

Draw a star at the place on the number line where you would find each number.

100

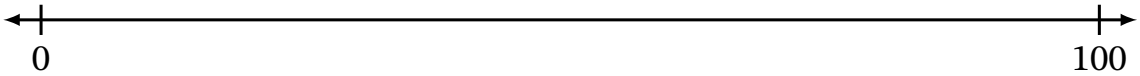


50

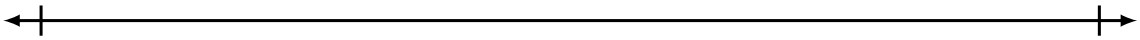


60

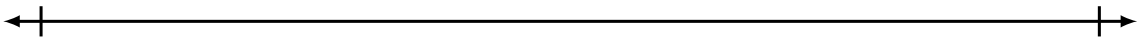


90

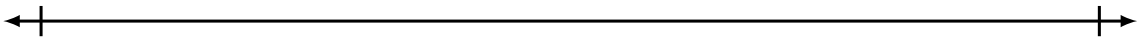


40

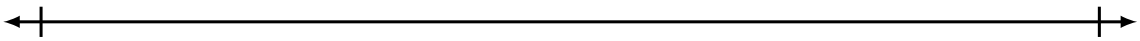


20

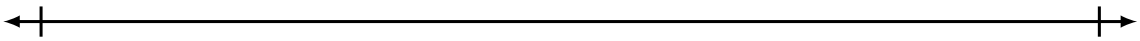


10

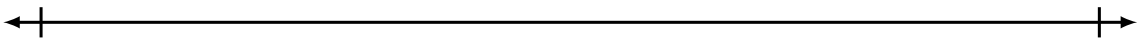


30

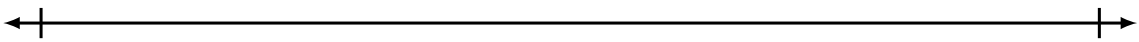


70

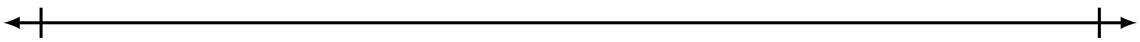


80

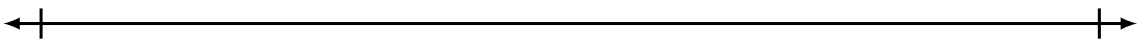

# Placing Numbers on Number Lines (J) Answers

Name: _____ Date: _____ Score: _____

Draw a star at the place on the number line where you would find each number.

100

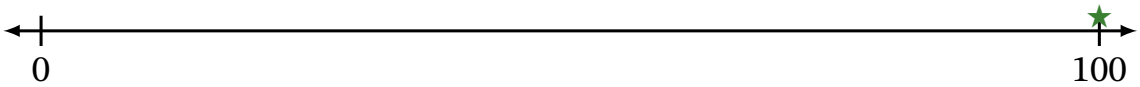


50

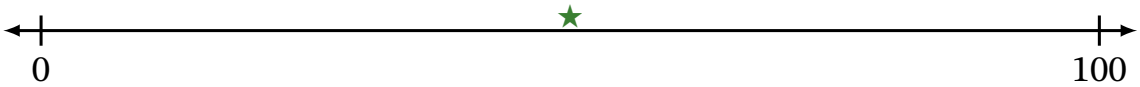


60

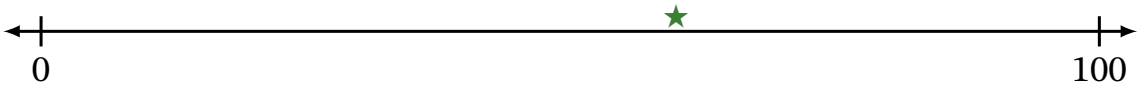


90

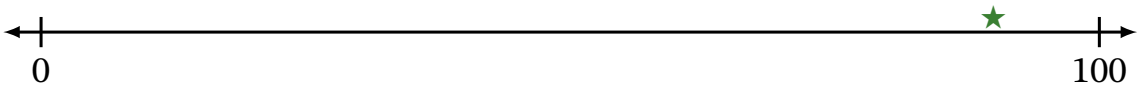


40

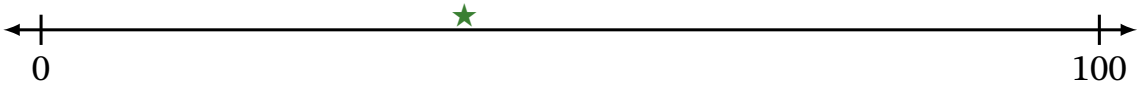


20

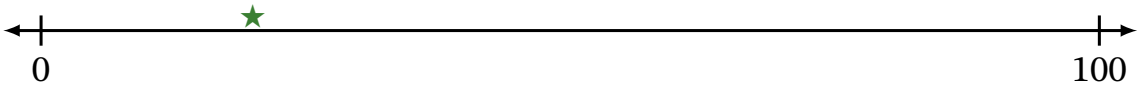


10

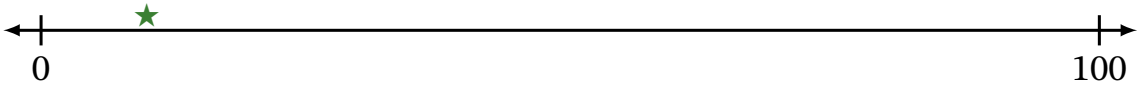


30

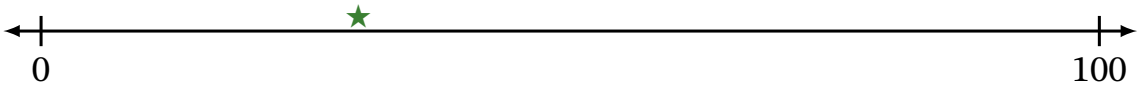


70

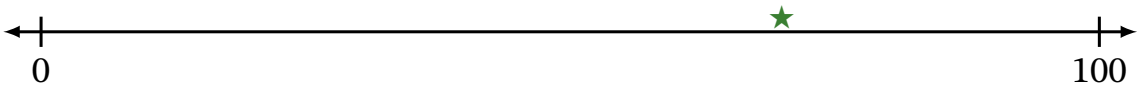


80

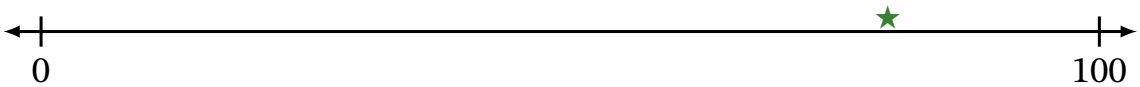