Placing Numbers on Number Lines (E)

Name: _____ Date: _____ Score: _____

Draw a star at the place on the number line where you would find each number.

90

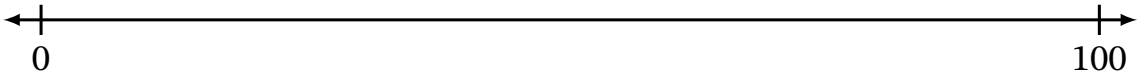

80

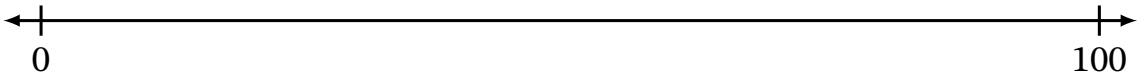

40

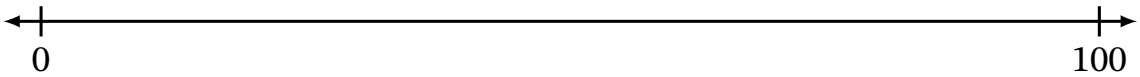

20

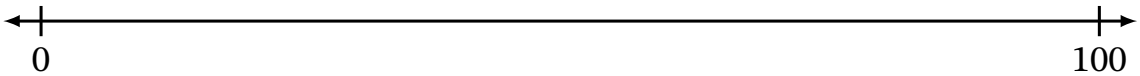

30

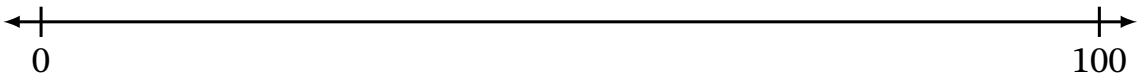

100

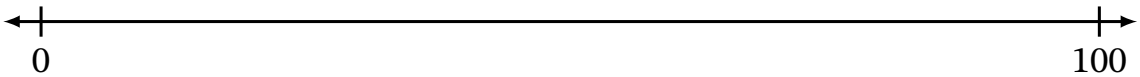

10

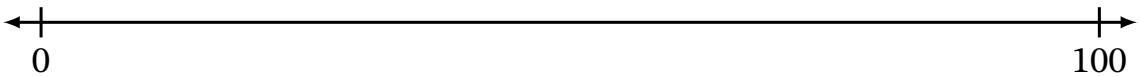

70

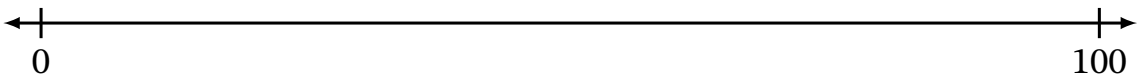

60

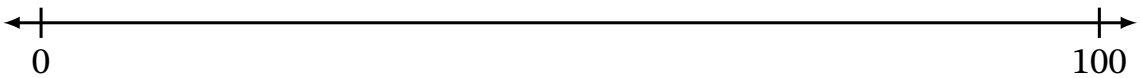

50

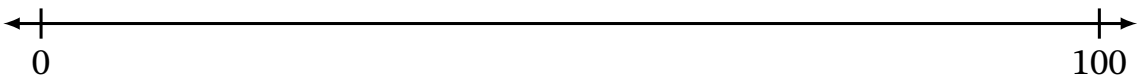

Placing Numbers on Number Lines (E) Answers

Name: _____ Date: _____ Score: _____

Draw a star at the place on the number line where you would find each number.

90

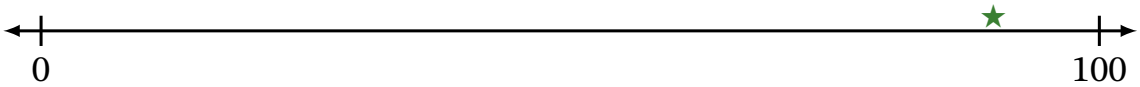

80

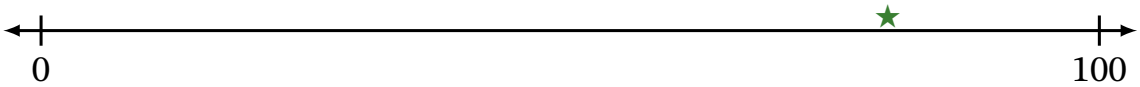

40

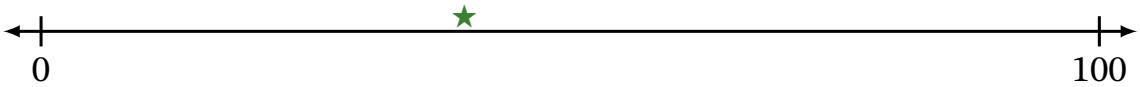

20

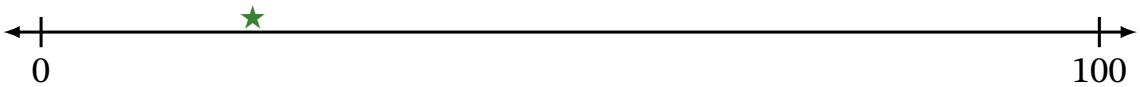

30

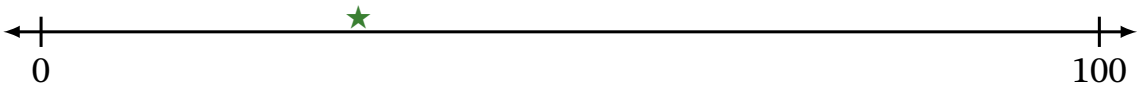

100

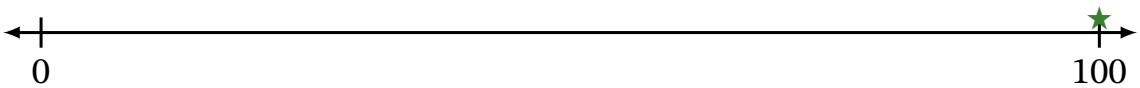

10

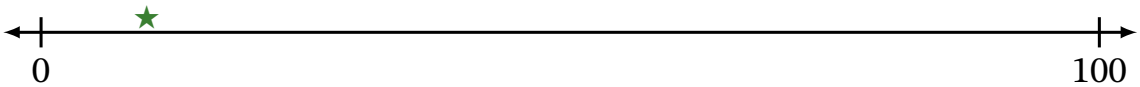

70

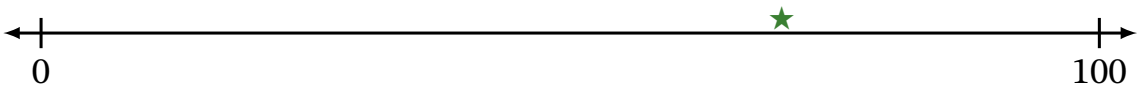

60

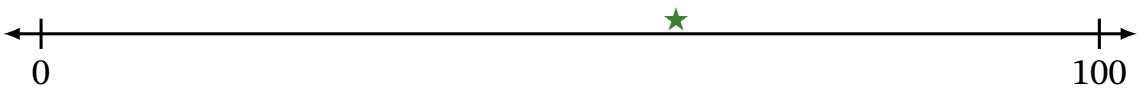

50

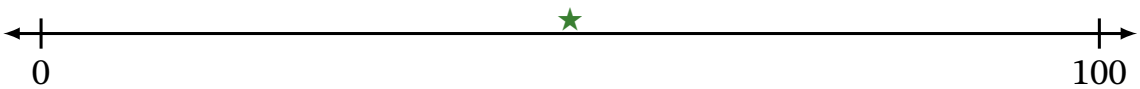