Placing Numbers on Number Lines (C)

Name: _____ Date: _____ Score: _____

Draw a star at the place on the number line where you would find each number.

50

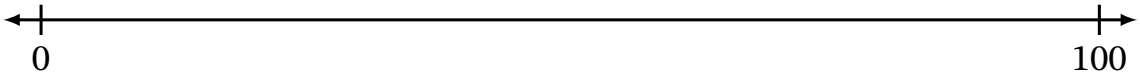

70

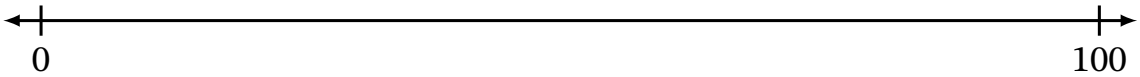

80

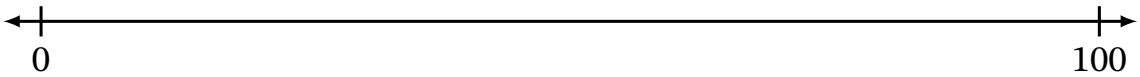

20

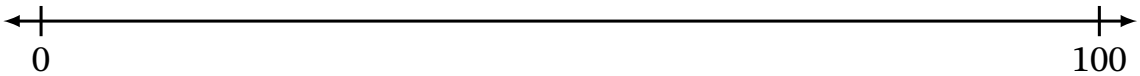

90

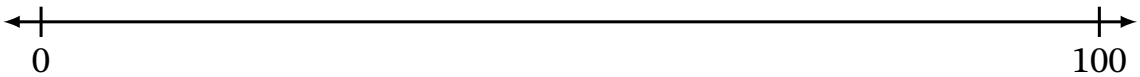

60

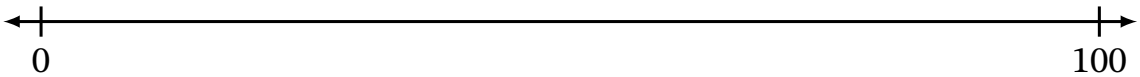

0

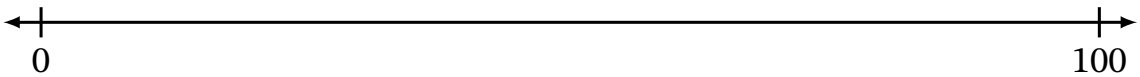

30

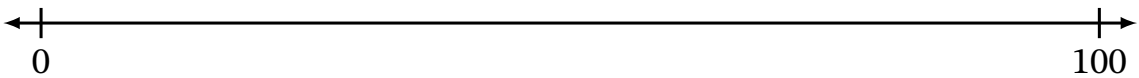

100

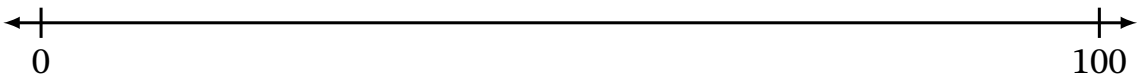

40

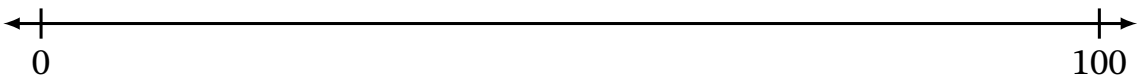

Placing Numbers on Number Lines (C) Answers

Name: _____ Date: _____ Score: _____

Draw a star at the place on the number line where you would find each number.

50

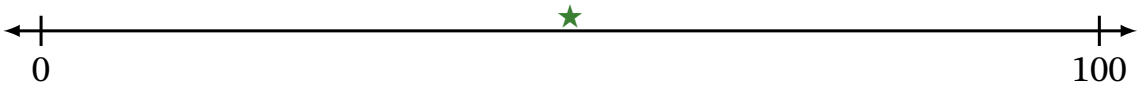

70

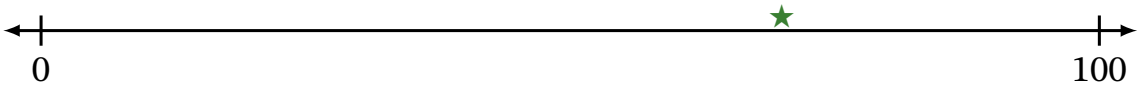

80

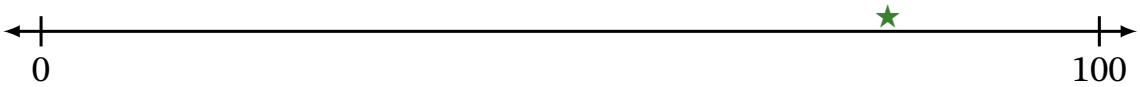

20

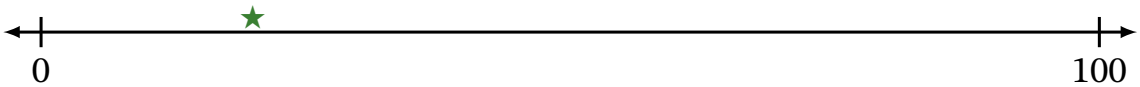

90

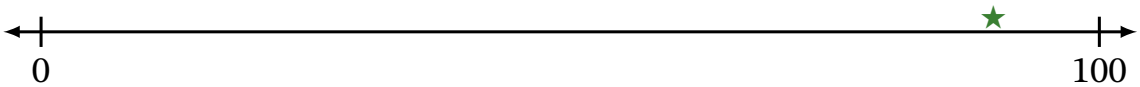

60

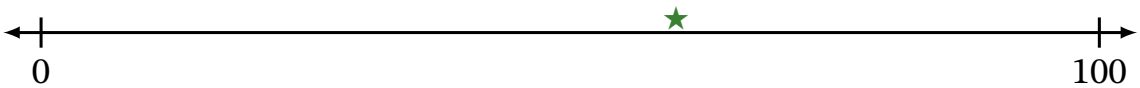

0

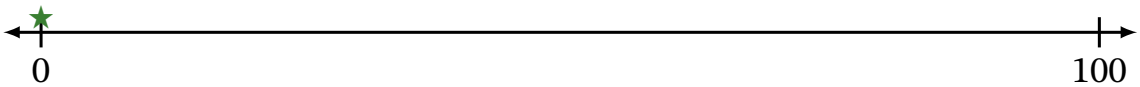

30

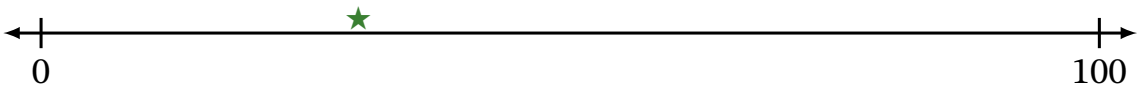

100

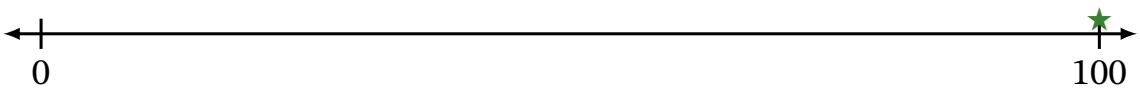

40

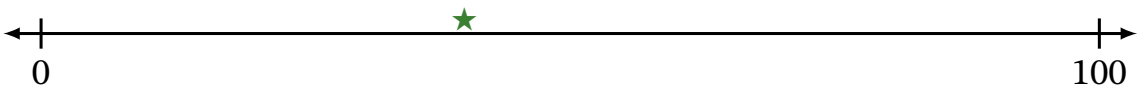