Placing Numbers on Number Lines (B)

Name: _____ Date: _____ Score: _____

Draw a star at the place on the number line where you would find each number.

70

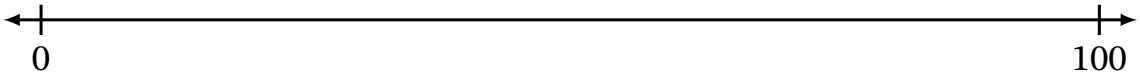

60

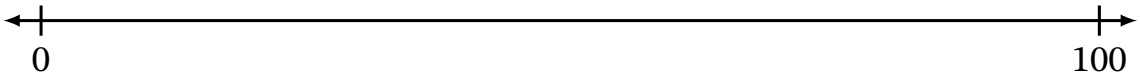

100

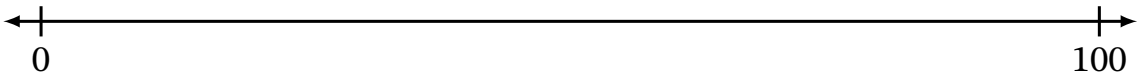

20

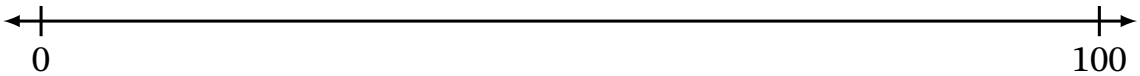

50

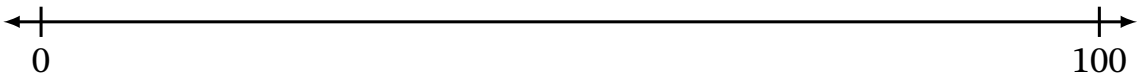

30

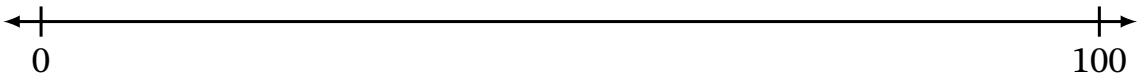

80

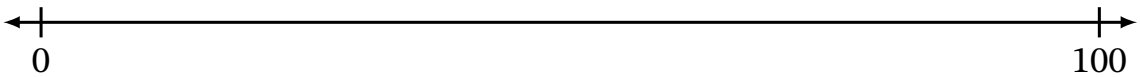

90

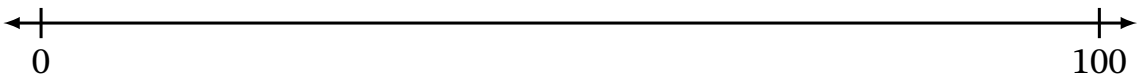

40

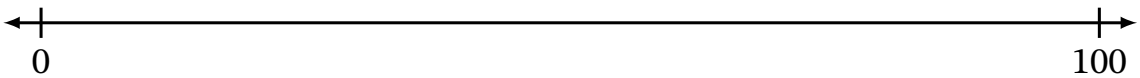

10

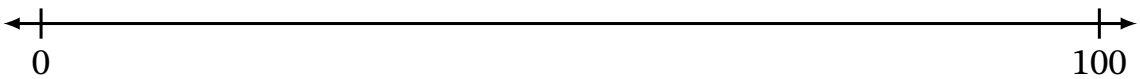

Placing Numbers on Number Lines (B) Answers

Name: _____ Date: _____ Score: _____

Draw a star at the place on the number line where you would find each number.

70

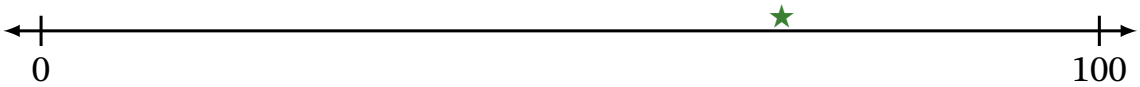

60

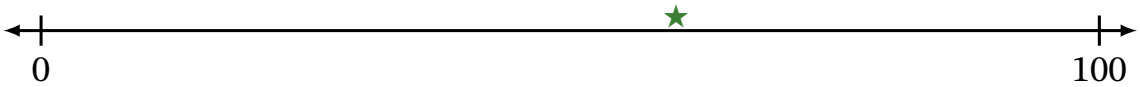

100

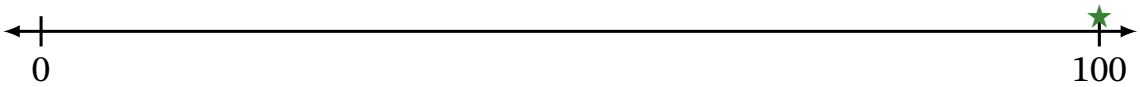

20

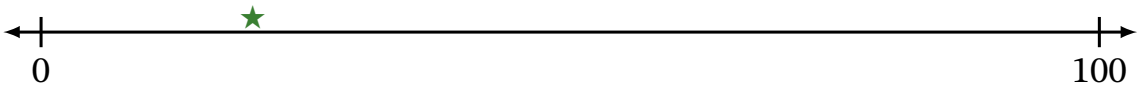

50

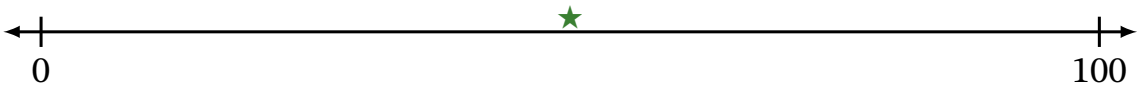

30

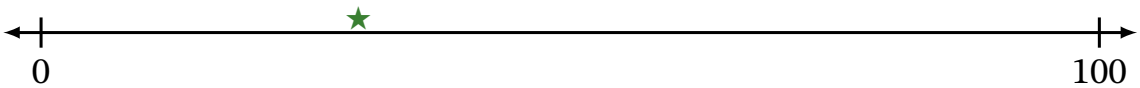

80

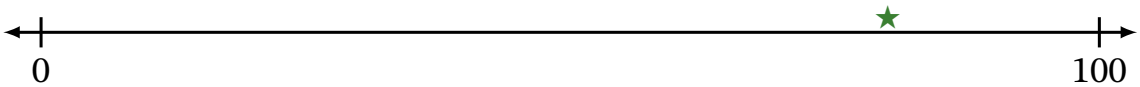

90

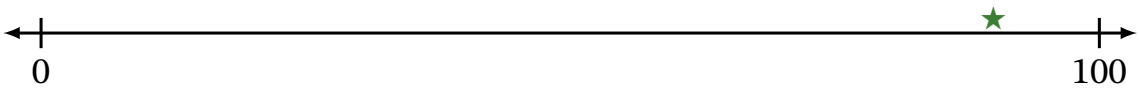

40

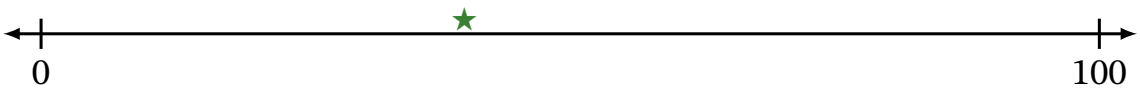

10

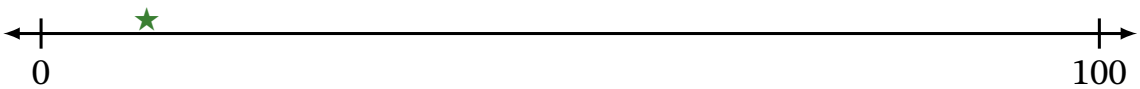