Placing Numbers on Number Lines (A)

Name: _____ Date: _____ Score: _____

Draw a star at the place on the number line where you would find each number.

50

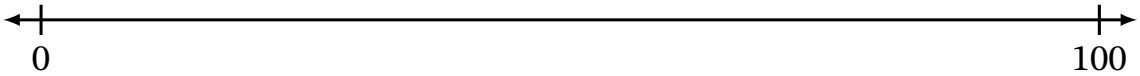

100

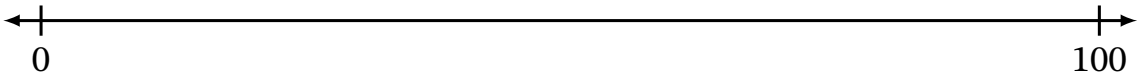

90

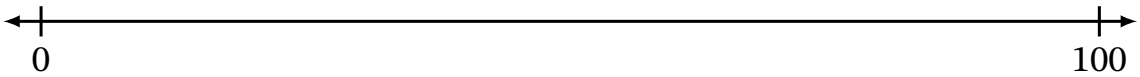

0

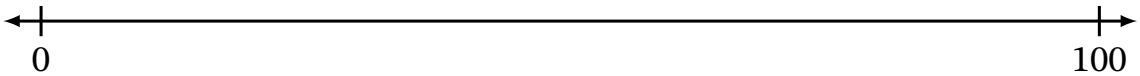

40

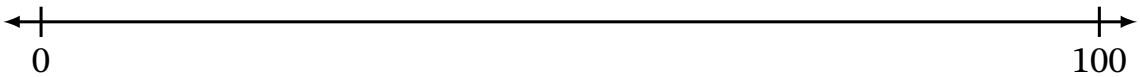

30

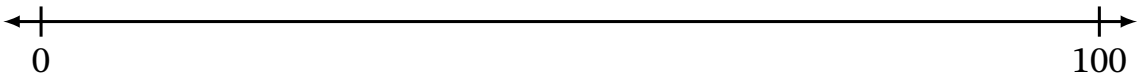

60

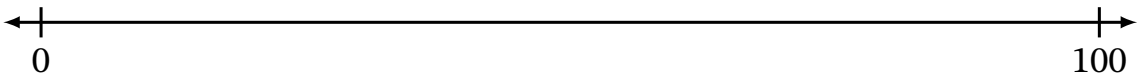

20

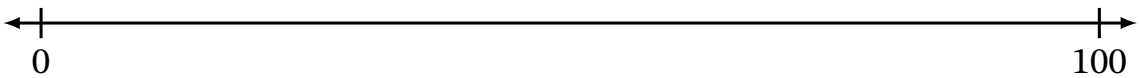

80

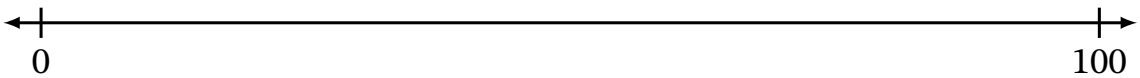

70

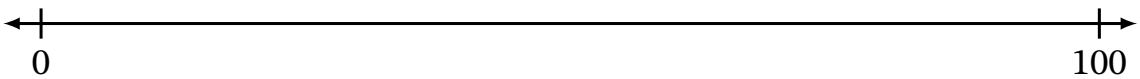

Placing Numbers on Number Lines (A) Answers

Name: _____ Date: _____ Score: _____

Draw a star at the place on the number line where you would find each number.

50

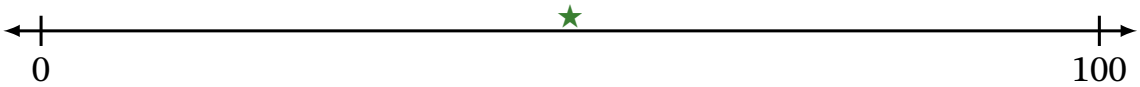

100

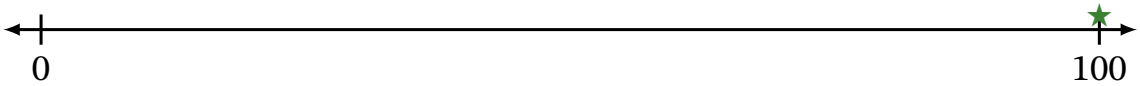

90

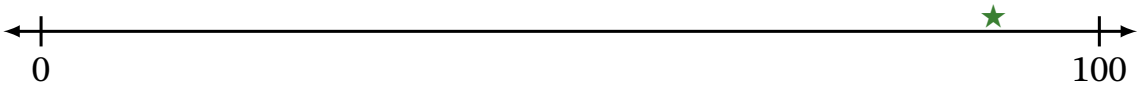

0

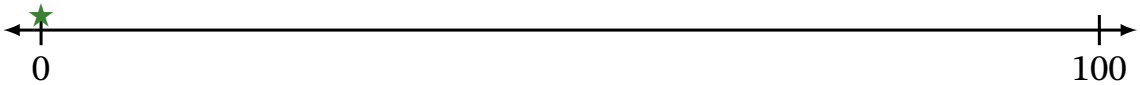

40

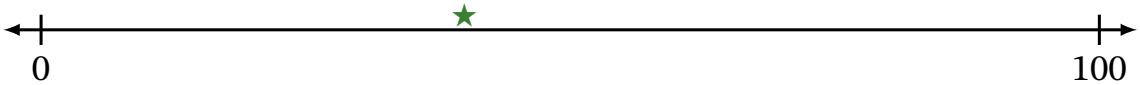

30

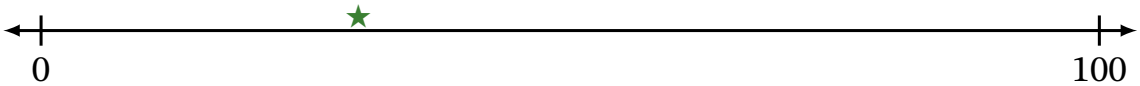

60

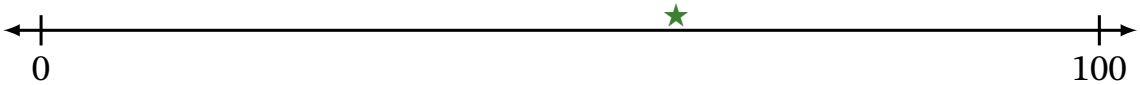

20

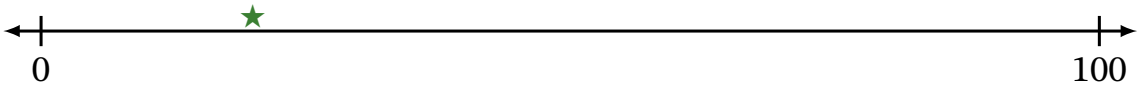

80

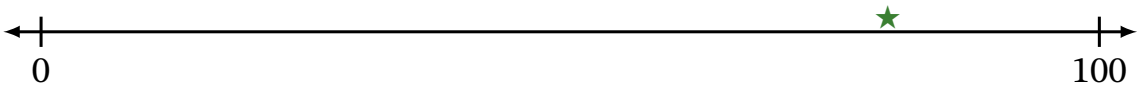

70

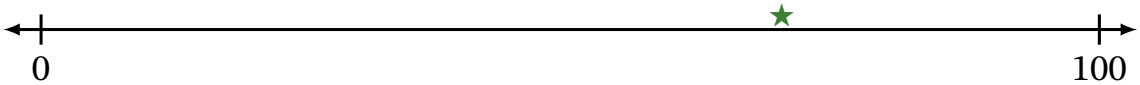