# Number Line Sequences (G)

Fill in the missing numbers on each number line.

1. 91 89 85 81

Common difference: _____

2. 76 55 48 41 20 13

Common difference: _____

3. 48 28 23 18

Common difference: _____

4. 58 46 43 40

Common difference: _____

5. 100 95 90 85 75 65 55

Common difference: _____

6. 32 28 26 22 18

Common difference: _____

7. 57 45 42 39

Common difference: _____

8. 74 71 65 56 50 47

Common difference: _____

# Number Line Sequences (G) Answers

Fill in the missing numbers on each number line.

1. 99 97 95 93 91 89 87 85 83 81

Common difference: -2

2. 76 69 62 55 48 41 34 27 20 13

Common difference: -7

3. 63 58 53 48 43 38 33 28 23 18

Common difference: -5

4. 61 58 55 52 49 46 43 40 37 34

Common difference: -3

5. 100 95 90 85 80 75 70 65 60 55

Common difference: -5

6. 32 30 28 26 24 22 20 18 16 14

Common difference: -2

7. 57 54 51 48 45 42 39 36 33 30

Common difference: -3

8. 74 71 68 65 62 59 56 53 50 47

Common difference: -3