5-digit by 4-digit Multiplication on a Grid (G)

Name: _____ Date: _____ Score: _____

Calculate each product. Use the grid to help you line up the numbers.

				6	9	0	3	0
			×		8	0	4	8

				6	9	7	8	2
			×		8	5	6	0

				6	8	0	1	3
			×		7	3	6	8

				4	6	9	7	9
			×		3	5	6	5

				1	0	7	3	9
			×		9	7	8	5

				7	7	3	4	1
			×		7	0	9	0