4-digit by 3-digit Multiplication on a Grid (E)

Name: _____ Date: _____ Score: _____

Calculate each product. Use the grid to help you line up the numbers.

			8	8	3	8
		×		9	2	3

			6	1	0	1
		×		5	8	4

			3	3	5	0
		×		3	3	3

			8	7	2	2
		×		1	3	0

			3	8	8	0
		×		3	1	1

			5	3	0	4
		×		2	9	1

			1	3	8	7
		×		3	3	3

			8	3	2	3
		×		1	7	6

			8	8	7	4
		×		9	9	2