Lattice Multiplication (I)

Use lattice multiplication to find each product.

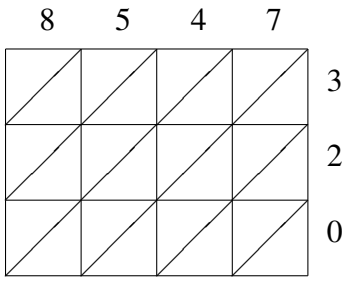

$8547 \times 320 =$ _____

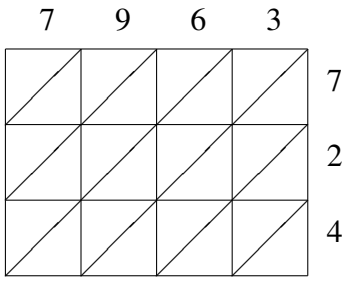

$7963 \times 724 =$ _____

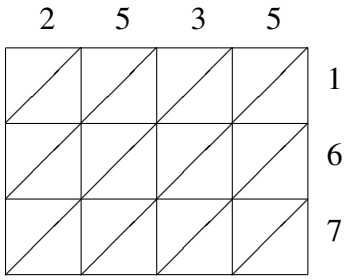

$2535 \times 167 =$ _____

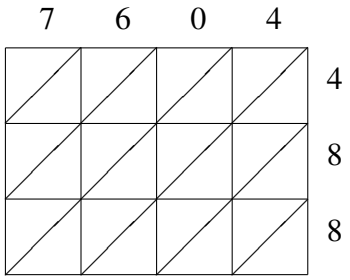

$7604 \times 488 =$ _____

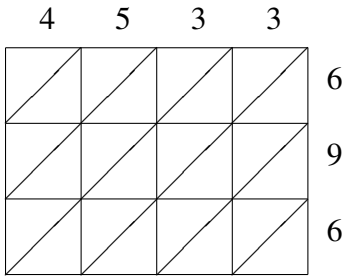

$4533 \times 696 =$ _____

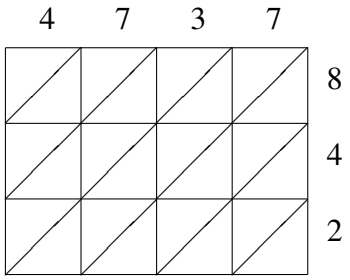

$4737 \times 842 =$ _____