Area and Perimeter of Rectangles (J)

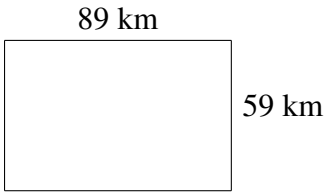

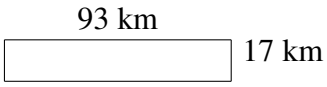

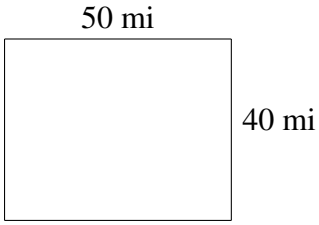

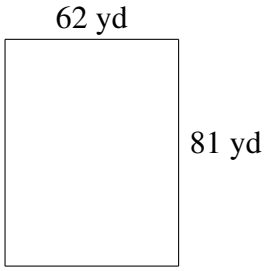

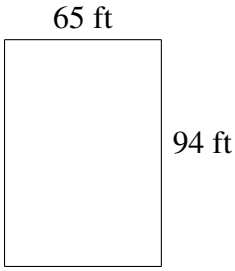

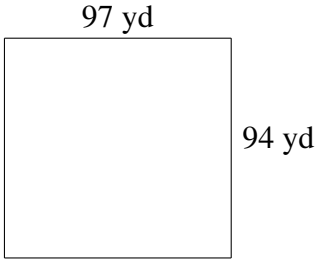

Find the area and perimeter of each rectangle.

Area and Perimeter of Rectangles (J) Answers

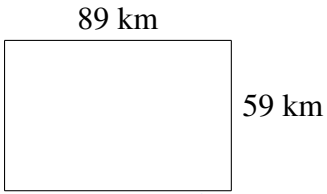

Find the area and perimeter of each rectangle.

A = 5251 km^2
P = 296 km

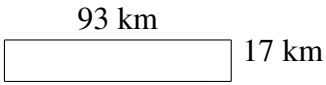

A = 1581 km^2
P = 220 km

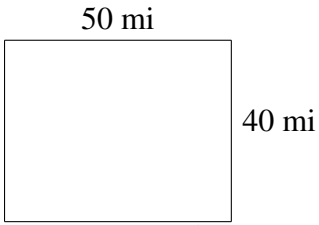

A = 2000 mi^2
P = 180 mi

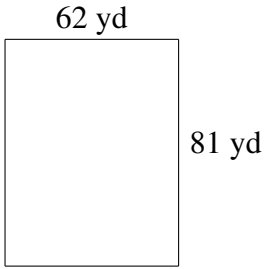

A = 5022 yd^2
P = 286 yd

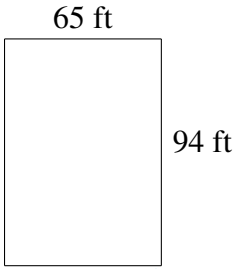

A = 6110 ft^2
P = 318 ft

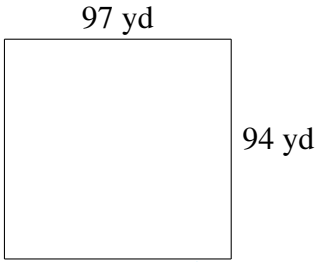

A = 9118 yd^2
P = 382 yd