Area and Perimeter of Rectangles (I)

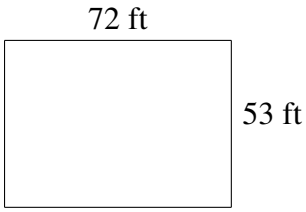

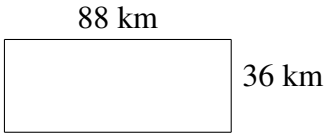

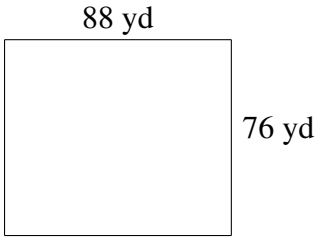

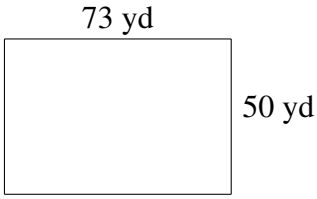

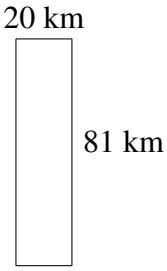

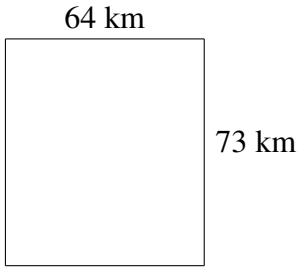

Find the area and perimeter of each rectangle.

Area and Perimeter of Rectangles (I) Answers

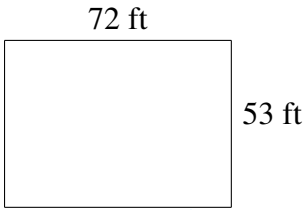

Find the area and perimeter of each rectangle.

A = 3816 ft^2
P = 250 ft

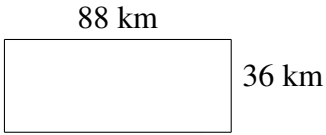

A = 3168 km^2
P = 248 km

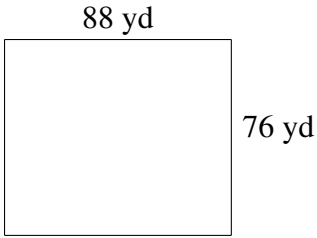

A = 6688 yd^2
P = 328 yd

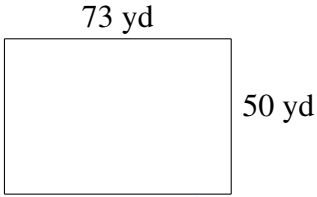

A = 3650 yd^2
P = 246 yd

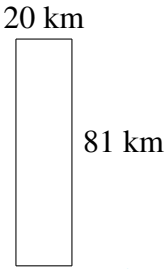

A = 1620 km^2
P = 202 km

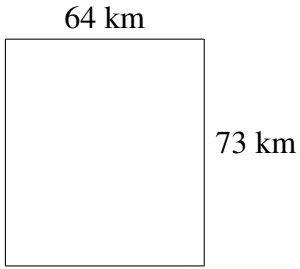

A = 4672 km^2
P = 274 km