Area and Perimeter of Rectangles (F)

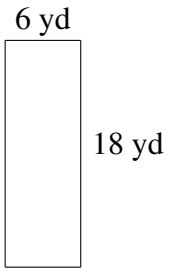

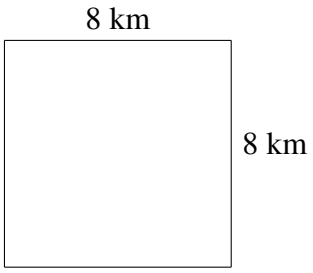

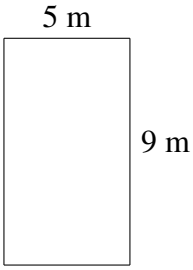

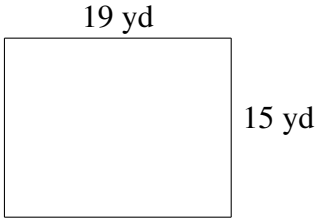

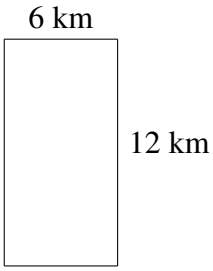

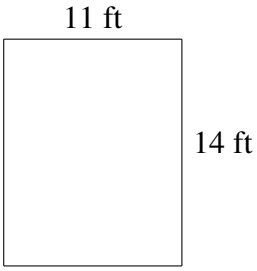

Find the area and perimeter of each rectangle.

Area and Perimeter of Rectangles (F) Answers

Find the area and perimeter of each rectangle.

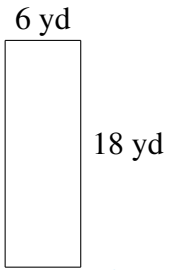

A = 108 yd^2
P = 48 yd

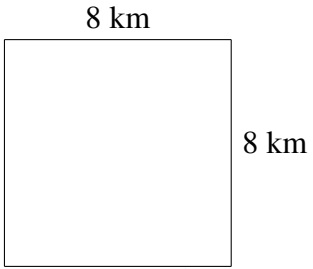

A = 64 km^2
P = 32 km

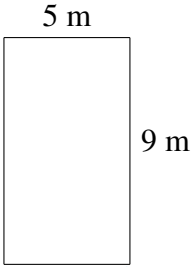

A = 45 m^2
P = 28 m

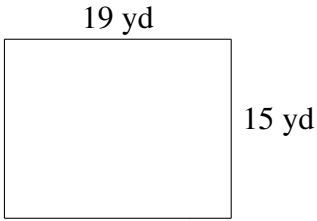

A = 285 yd^2
P = 68 yd

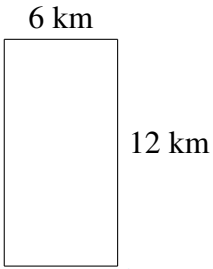

A = 72 km^2
P = 36 km

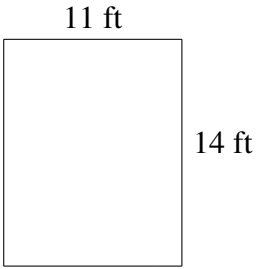

A = 154 ft^2
P = 50 ft