Area of Rectangles (H)

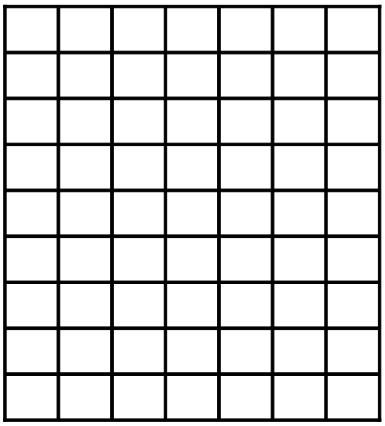

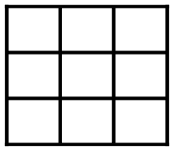

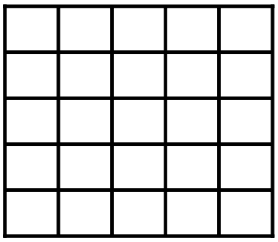

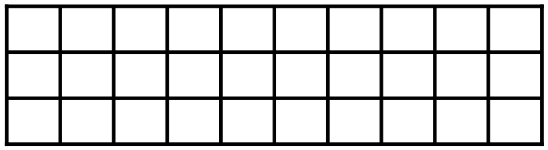

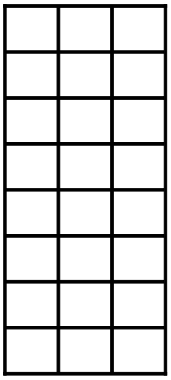

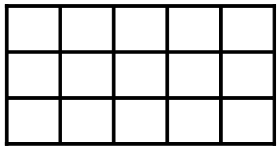

Instructions: Find the area of each rectangle in units².

Area of Rectangles (H) Answers

Instructions: Find the area of each rectangle in units².

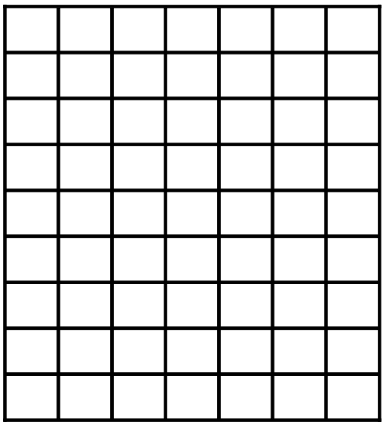

63 units²

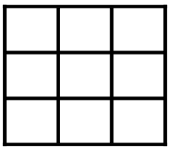

9 units²

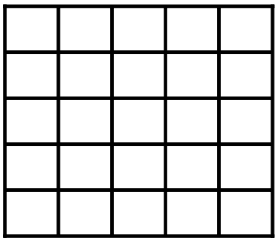

25 units²

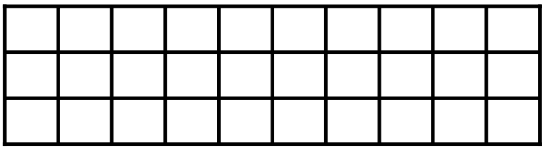

30 units²

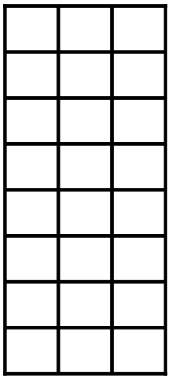

24 units²

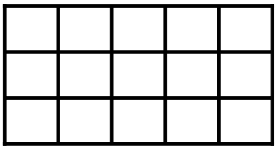

15 units²