Area of Rectangles (D)

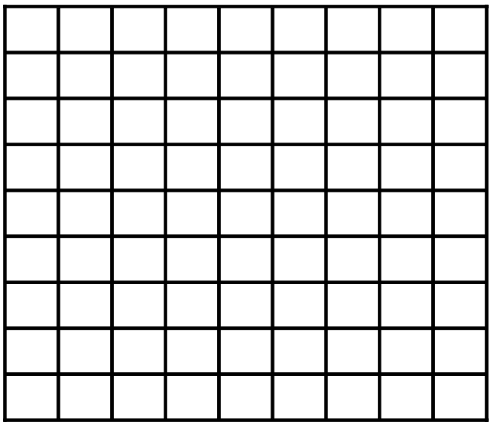

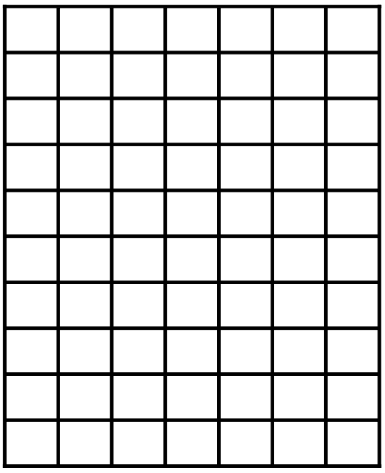

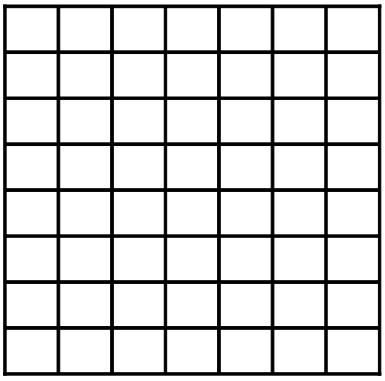

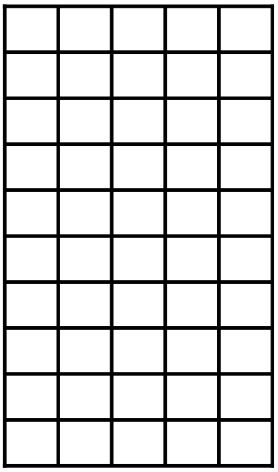

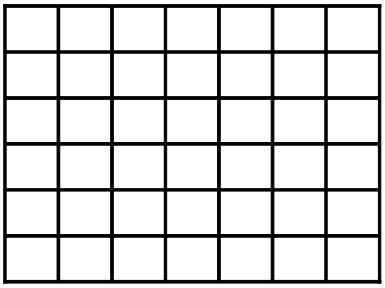

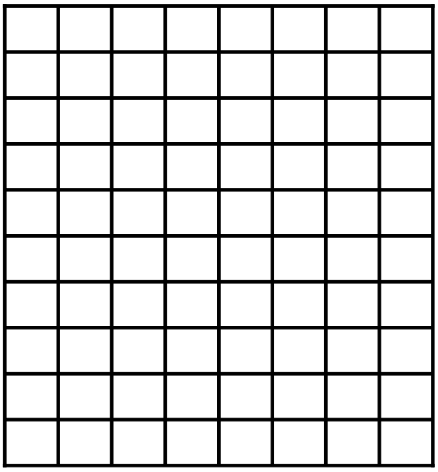

Instructions: Find the area of each rectangle in units².

Area of Rectangles (D) Answers

Instructions: Find the area of each rectangle in units².

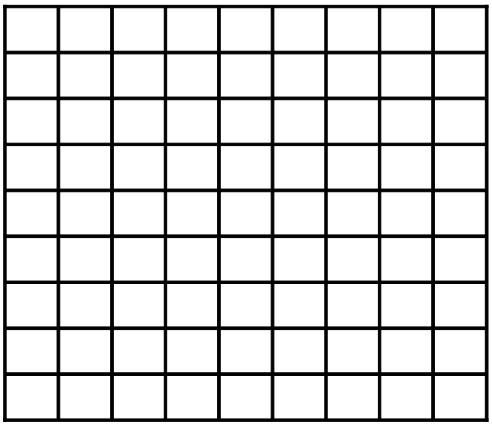

81 units²

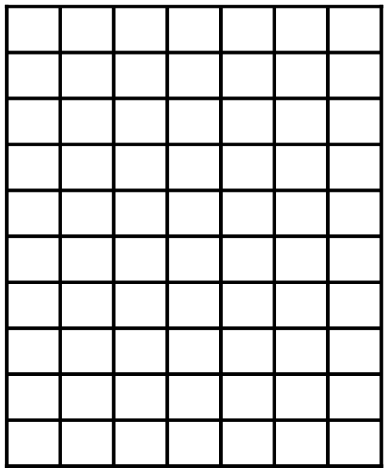

70 units²

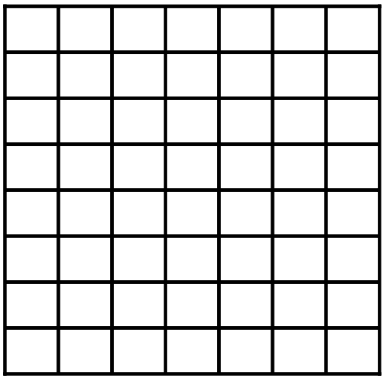

56 units²

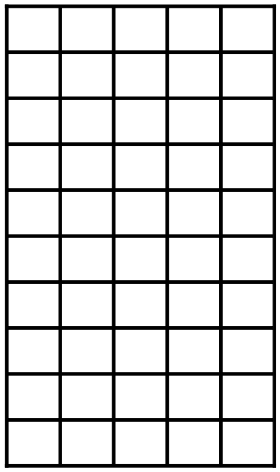

50 units²

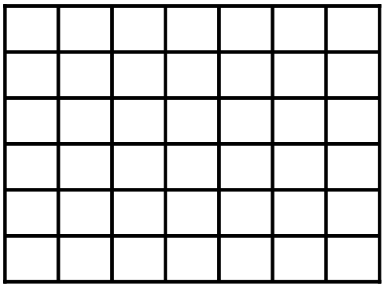

42 units²

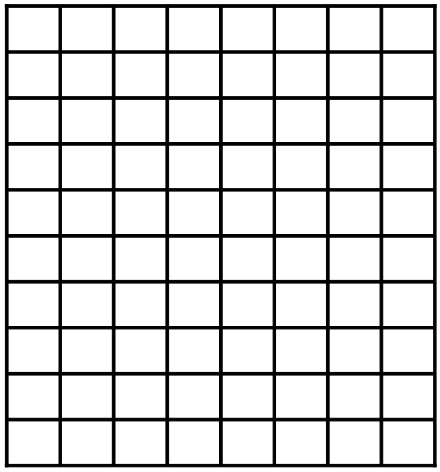

80 units²