Area of Rectangles (B)

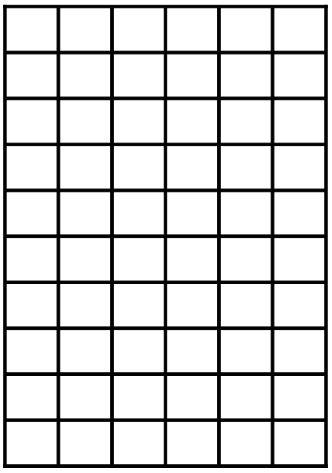

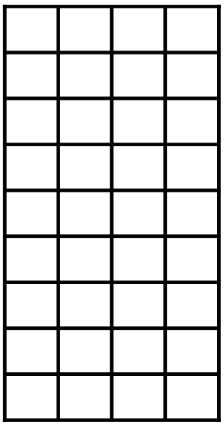

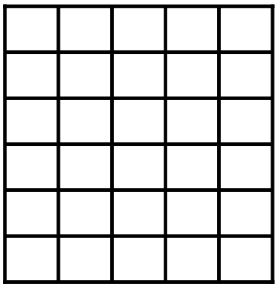

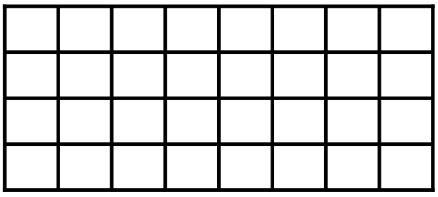

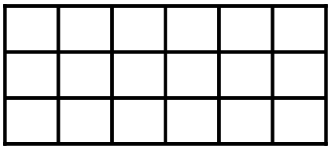

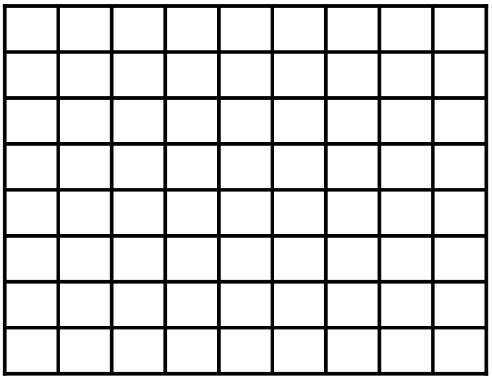

Instructions: Find the area of each rectangle in units².

Area of Rectangles (B) Answers

Instructions: Find the area of each rectangle in units².

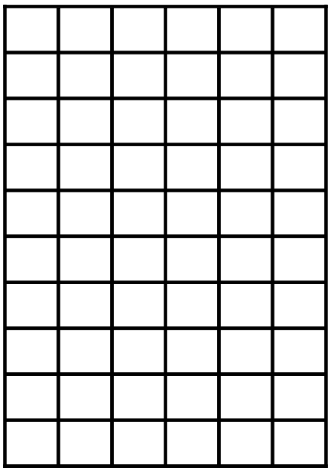

60 units²

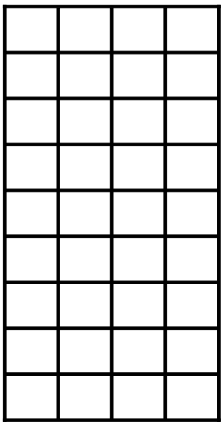

36 units²

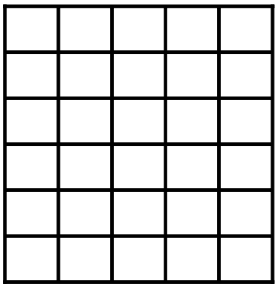

30 units²

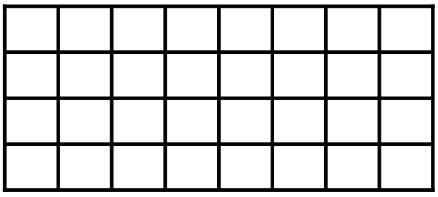

32 units²

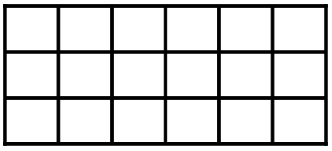

18 units²

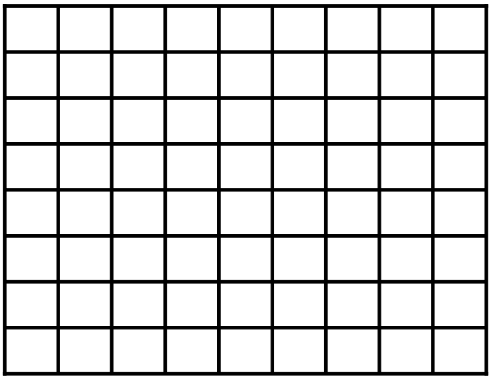

72 units²