Plotting Coordinate Points (A)

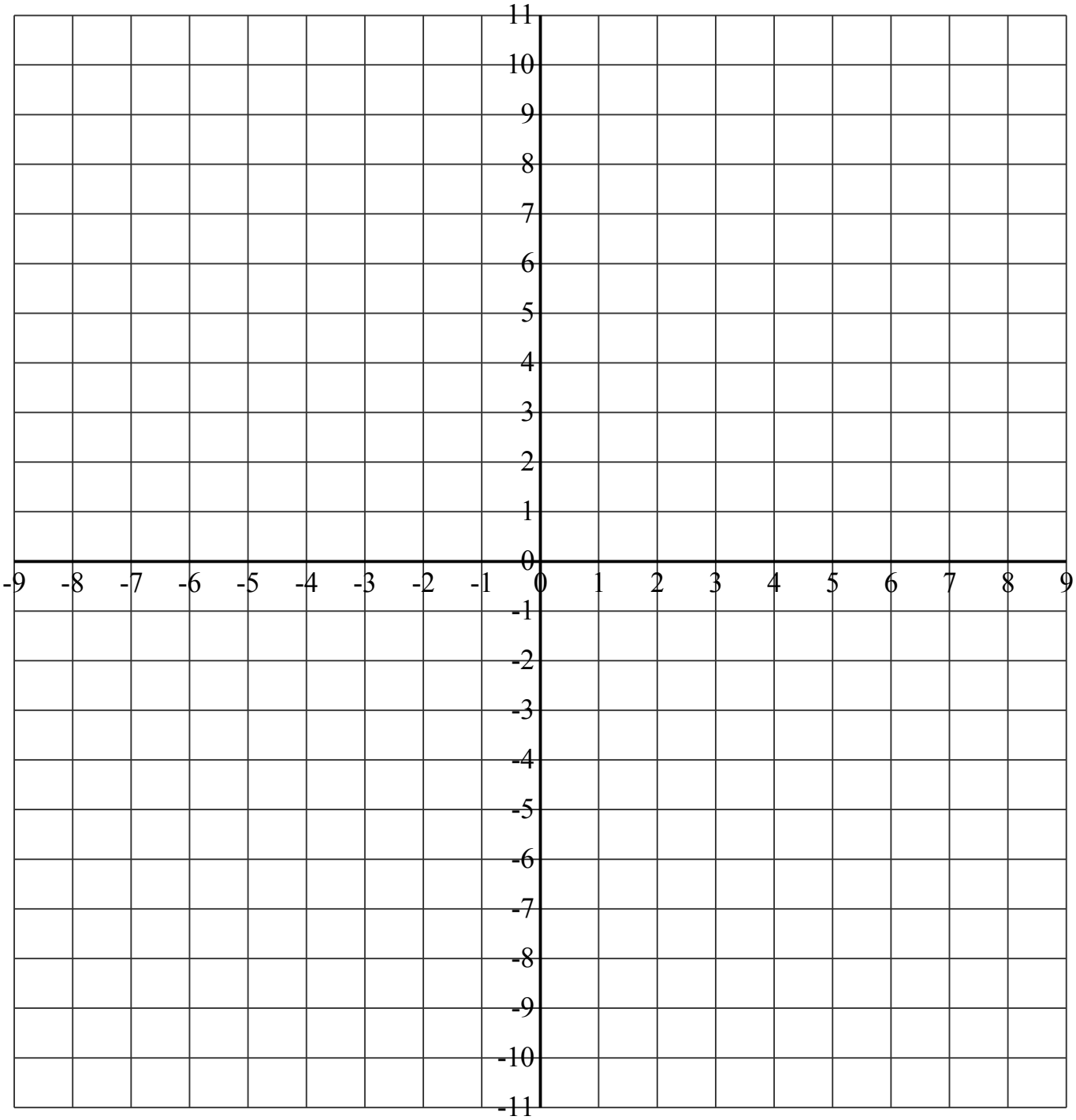

Plot the coordinate points below.

(-4, 10)	(7, -9)	(0, 9)	(-8, 6)	(-4, -6)	(6, 5)	(-3, -1)	(5, 5)
(-5, 6)	(-3, -6)	(-1, -6)	(5, 9)	(8, 6)	(1, 5)	(-4, 9)	(2, 8)

Plotting Coordinate Points (A) Answers

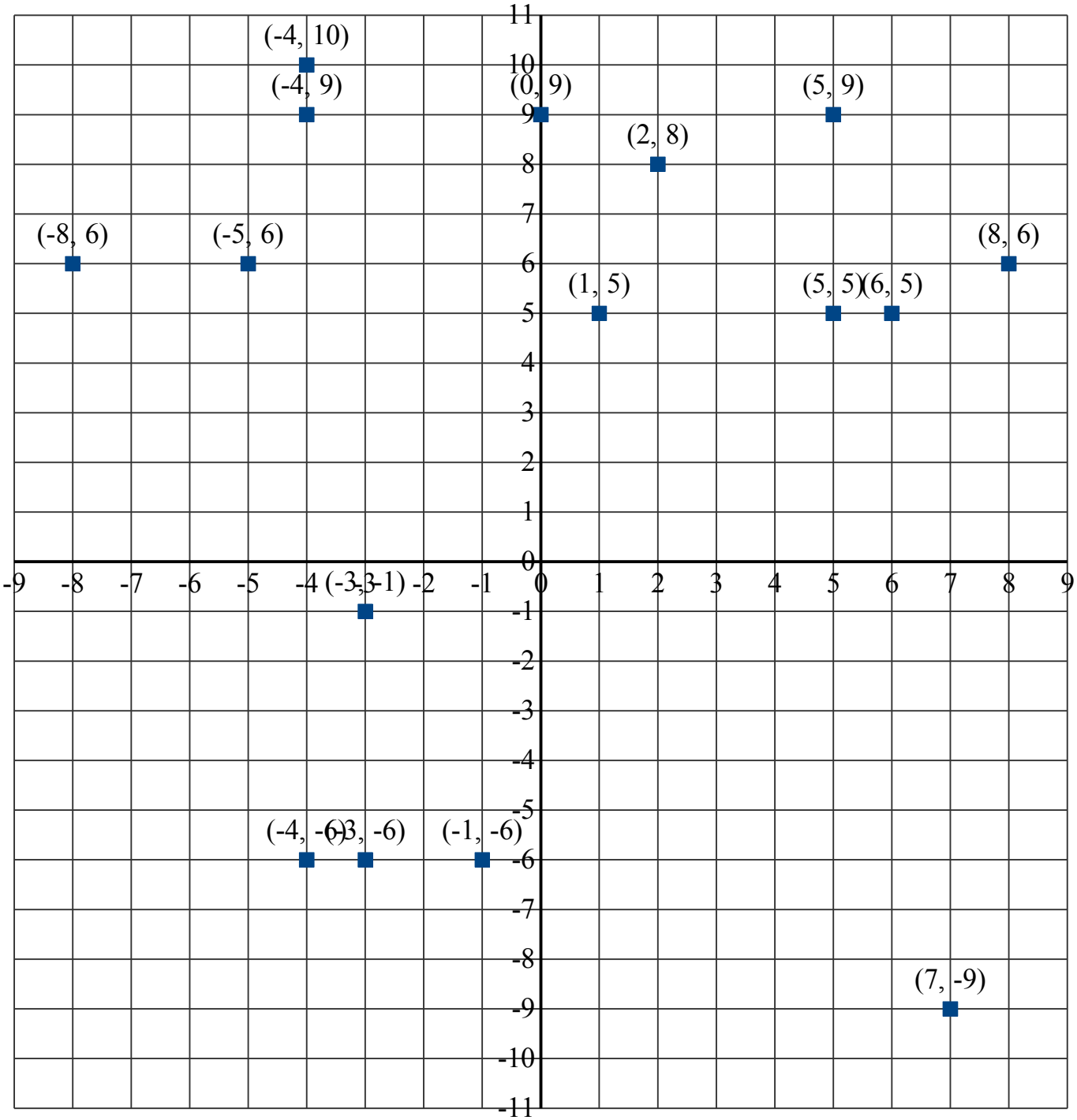

Plot the coordinate points below.

(-4, 10)	(7, -9)	(0, 9)	(-8, 6)	(-4, -6)	(6, 5)	(-3, -1)	(5, 5)
(-5, 6)	(-3, -6)	(-1, -6)	(5, 9)	(8, 6)	(1, 5)	(-4, 9)	(2, 8)

Plotting Coordinate Points (B)

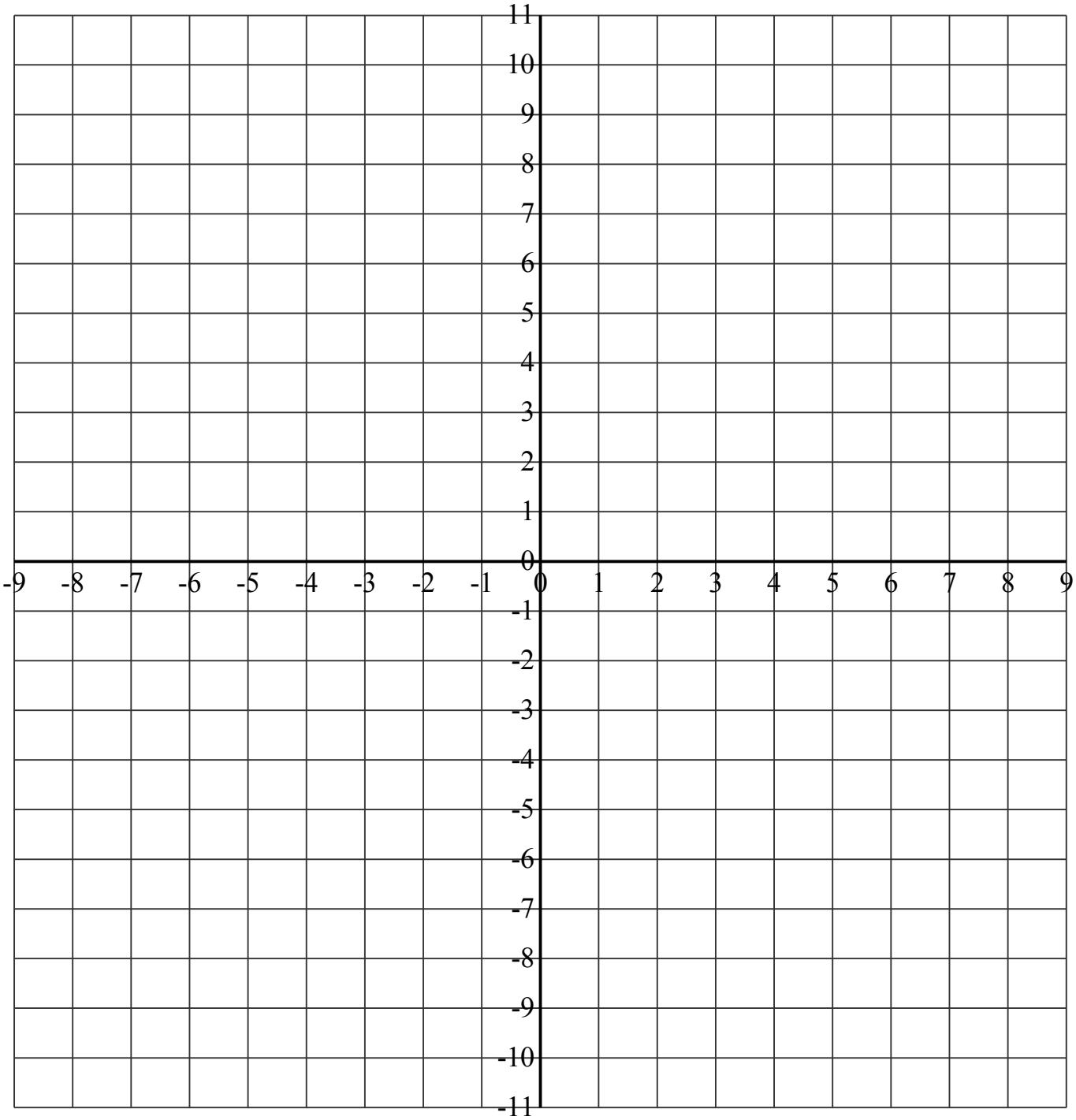

Plot the coordinate points below.

(4, -3)	(-7, 3)	(-5, -1)	(7, 9)	(-2, 1)	(-7, -1)	(7, -2)	(-4, 1)
(-7, 0)	(-5, -5)	(6, -7)	(5, 6)	(3, 3)	(8, -6)	(8, -5)	(-7, 7)

Plotting Coordinate Points (B) Answers

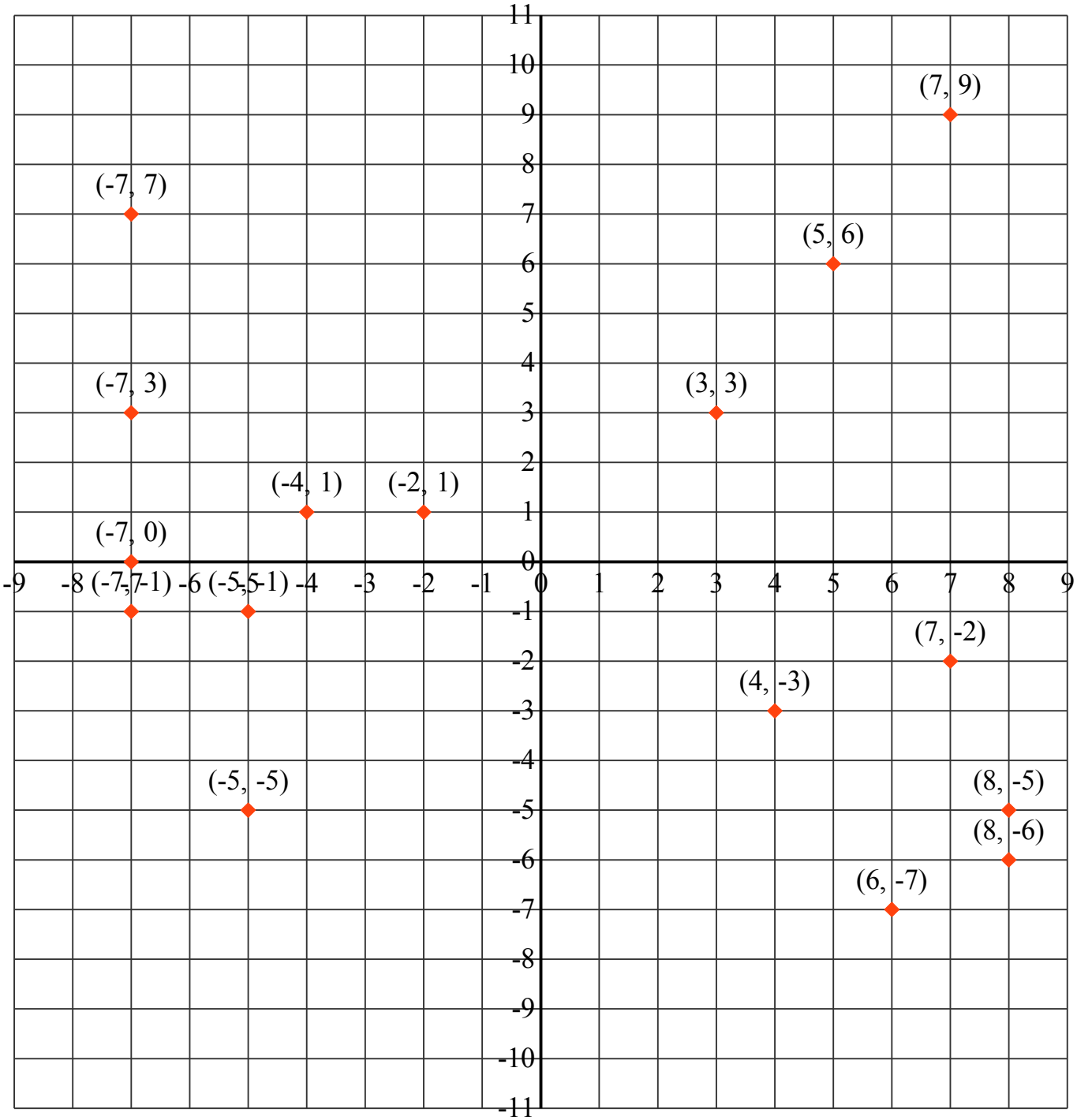

Plot the coordinate points below.

(4, -3)	(-7, 3)	(-5, -1)	(7, 9)	(-2, 1)	(-7, -1)	(7, -2)	(-4, 1)
(-7, 0)	(-5, -5)	(6, -7)	(5, 6)	(3, 3)	(8, -6)	(8, -5)	(-7, 7)

Plotting Coordinate Points (C)

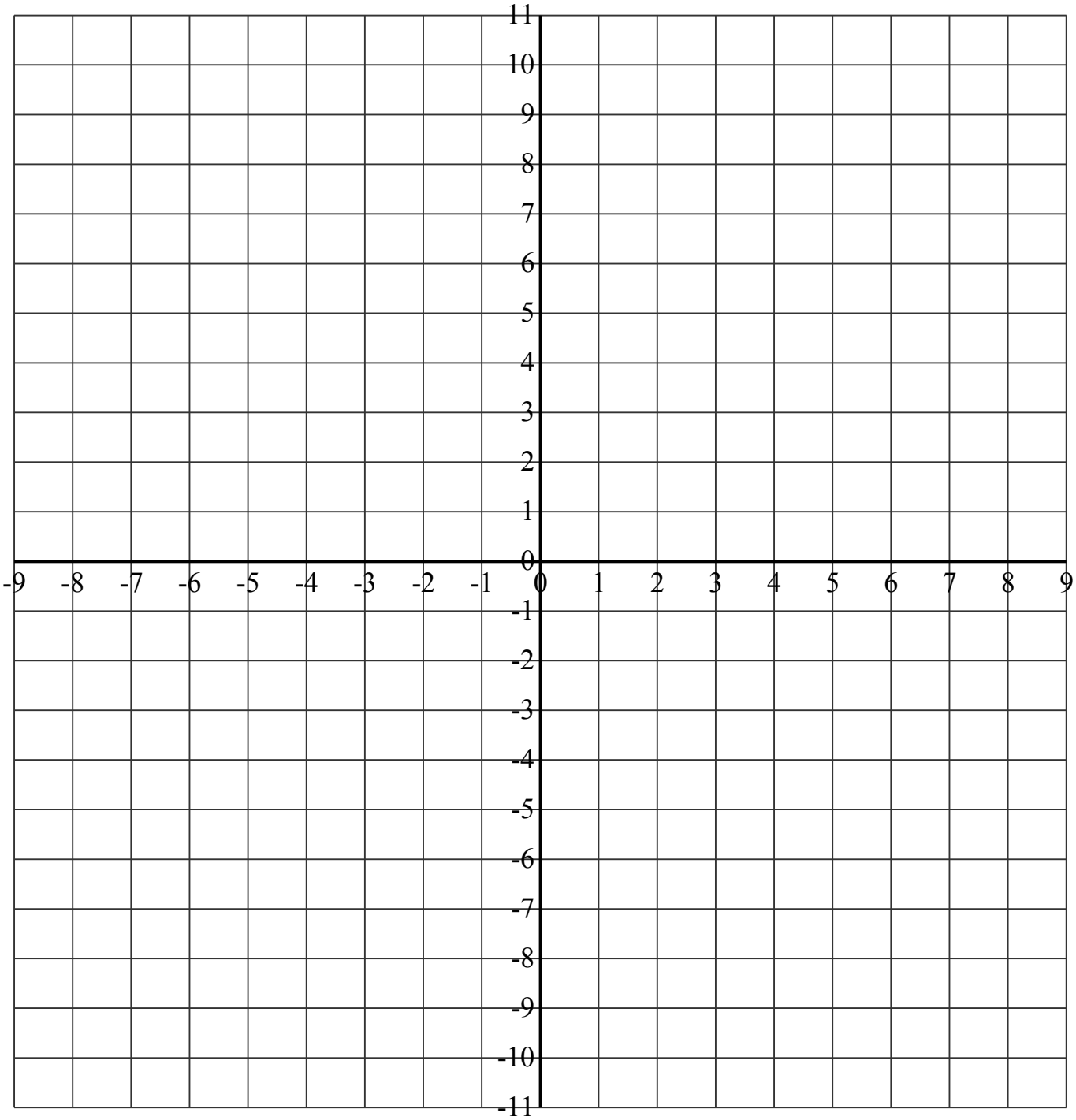

Plot the coordinate points below.

(-5, -5)	(6, 5)	(-5, -10)	(2, -10)	(8, -9)	(2, 10)	(-2, -1)	(-3, 9)
(2, 9)	(-8, -4)	(-4, 8)	(3, 6)	(1, -3)	(-8, -7)	(7, -5)	(-6, 4)

Plotting Coordinate Points (C) Answers

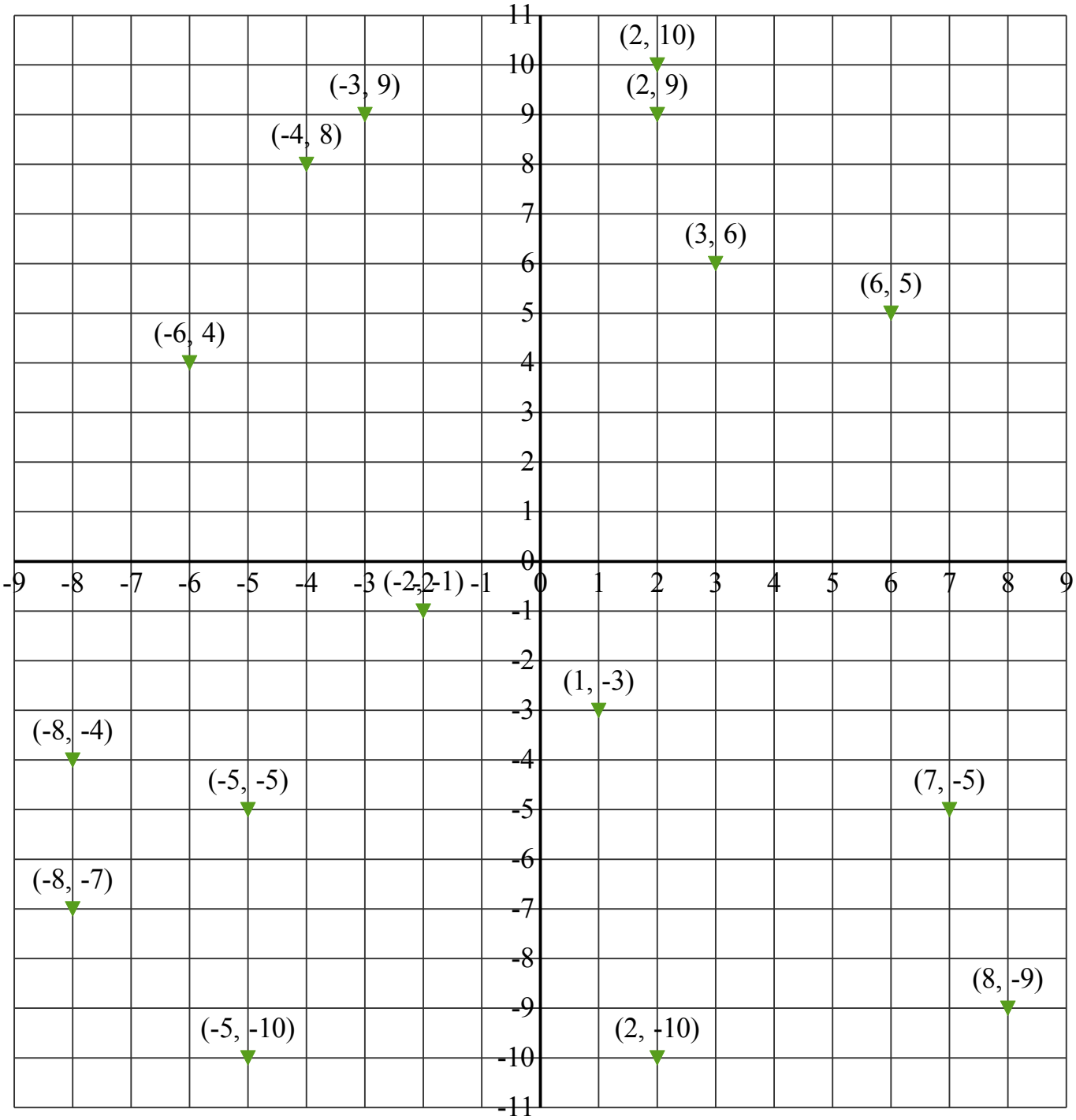

Plot the coordinate points below.

(-5, -5)	(6, 5)	(-5, -10)	(2, -10)	(8, -9)	(2, 10)	(-2, -1)	(-3, 9)
(2, 9)	(-8, -4)	(-4, 8)	(3, 6)	(1, -3)	(-8, -7)	(7, -5)	(-6, 4)

Plotting Coordinate Points (D)

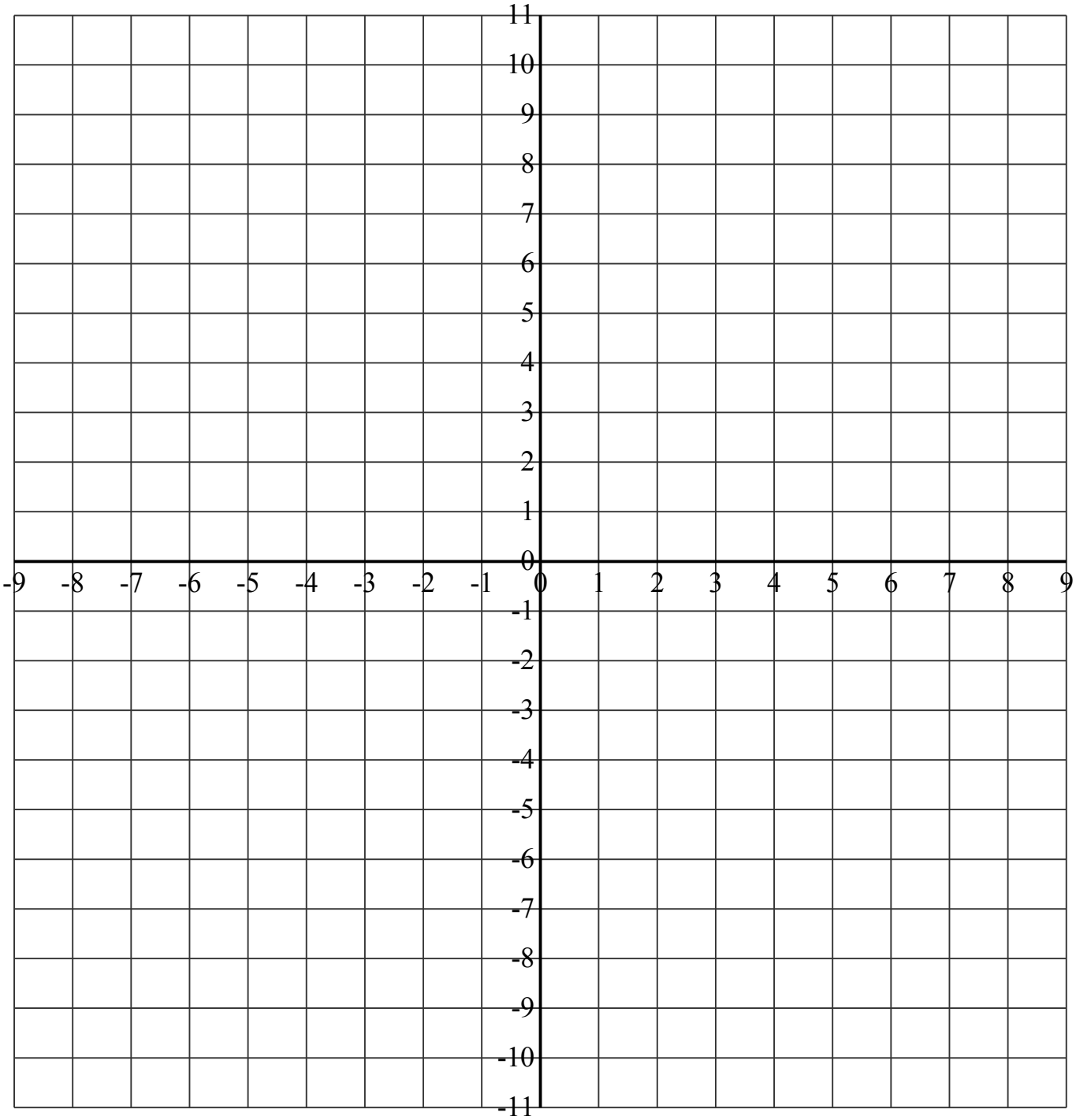

Plot the coordinate points below.

(-7, 5)	(-6, -2)	(-6, 9)	(-2, 7)	(2, -2)	(-5, 5)	(-5, 10)	(8, -3)
(1, 9)	(-4, 4)	(1, -10)	(-7, -1)	(-7, -10)	(-8, 10)	(-4, -1)	(6, 8)

Plotting Coordinate Points (D) Answers

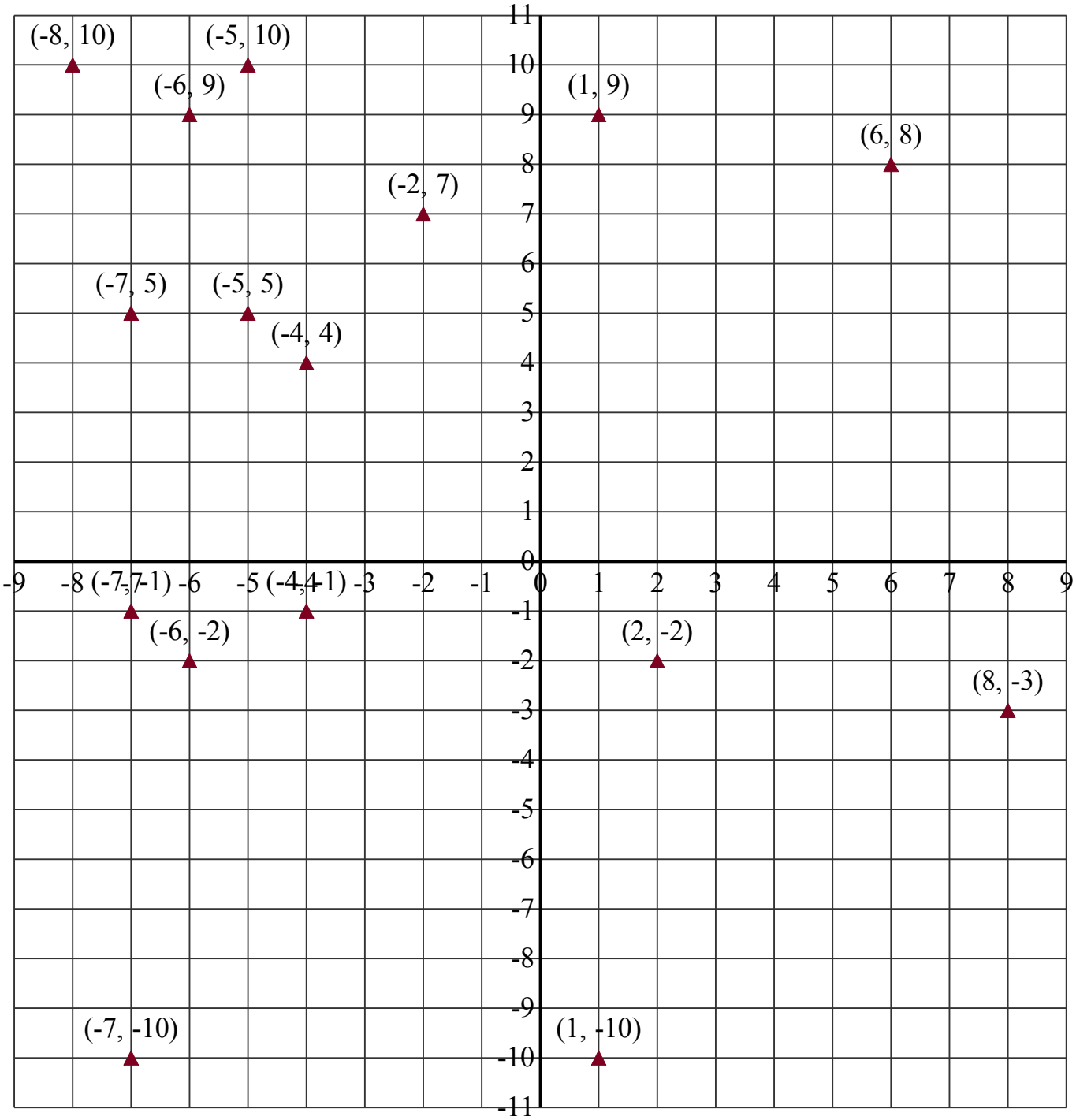

Plot the coordinate points below.

(-7, 5)	(-6, -2)	(-6, 9)	(-2, 7)	(2, -2)	(-5, 5)	(-5, 10)	(8, -3)
(1, 9)	(-4, 4)	(1, -10)	(-7, -1)	(-7, -10)	(-8, 10)	(-4, -1)	(6, 8)

Plotting Coordinate Points (E)

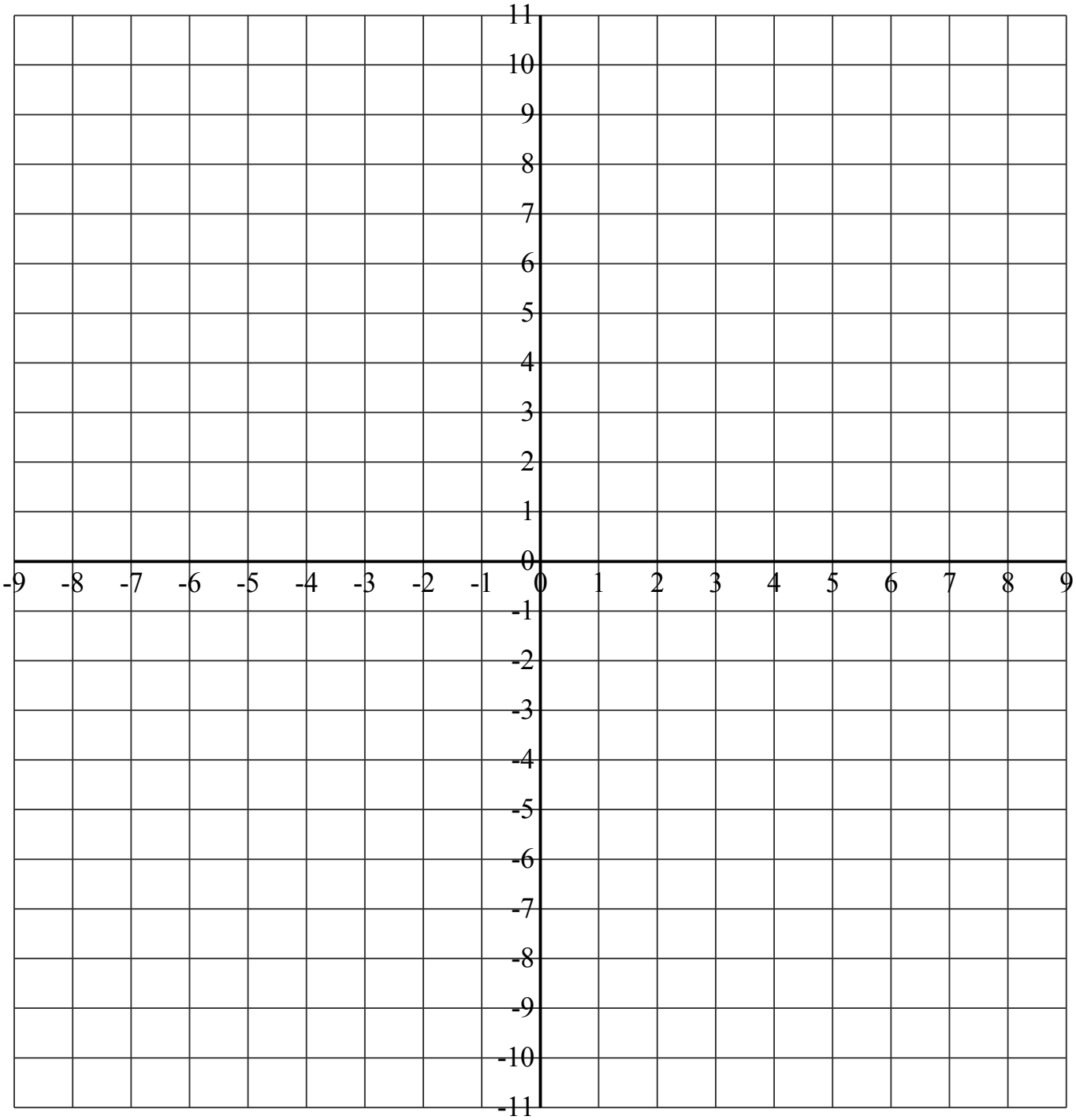

Plot the coordinate points below.

(-2, -1)	(0, -3)	(-3, -5)	(-6, -10)	(-4, 1)	(3, 7)	(-5, -3)	(3, -9)
(-1, -5)	(-3, 9)	(0, 6)	(-1, -5)	(5, 0)	(-5, 7)	(-1, 9)	(-5, -2)

Plotting Coordinate Points (E) Answers

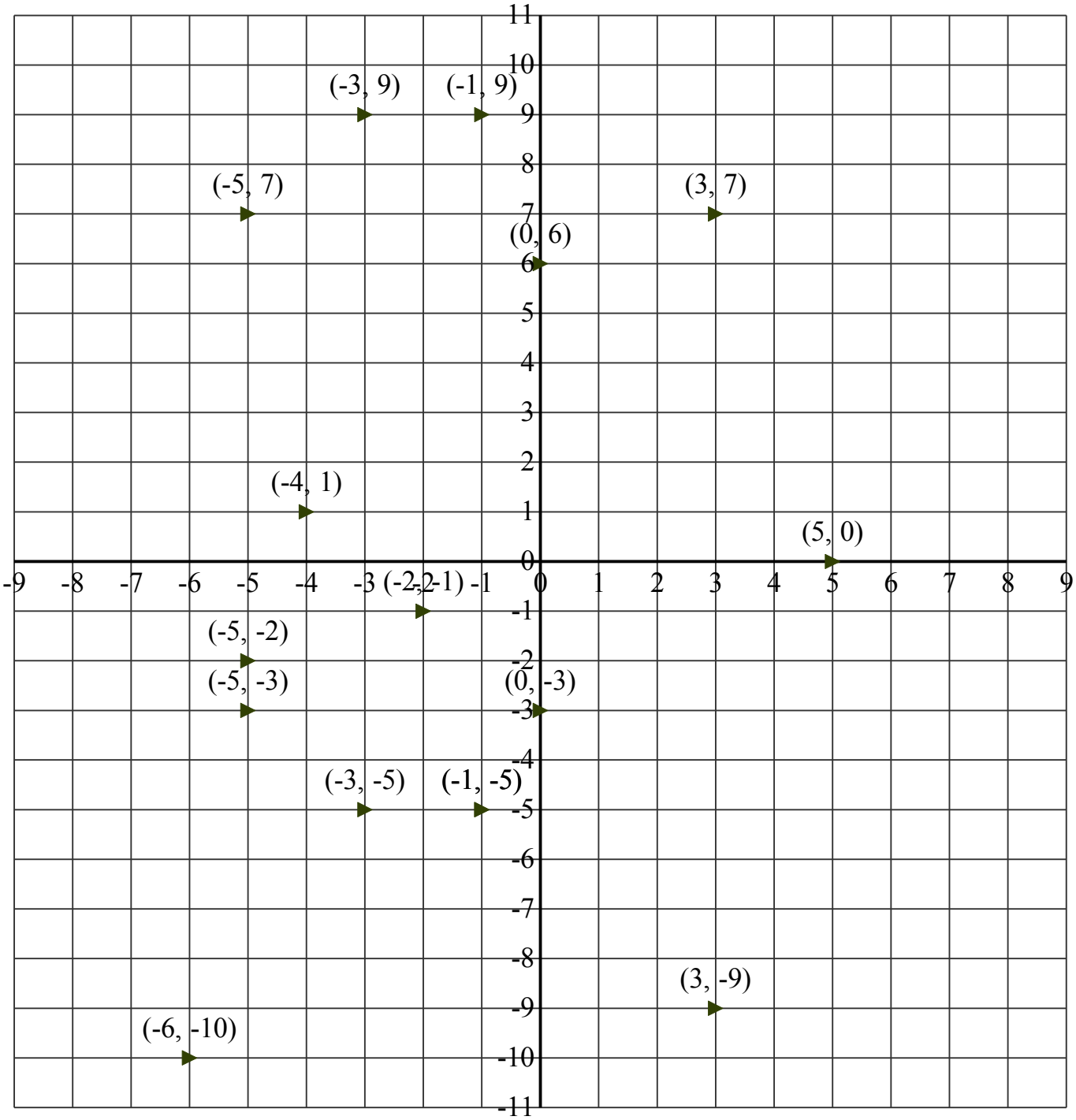

Plot the coordinate points below.

(-2, -1)	(0, -3)	(-3, -5)	(-6, -10)	(-4, 1)	(3, 7)	(-5, -3)	(3, -9)
(-1, -5)	(-3, 9)	(0, 6)	(-1, -5)	(5, 0)	(-5, 7)	(-1, 9)	(-5, -2)

Plotting Coordinate Points (F)

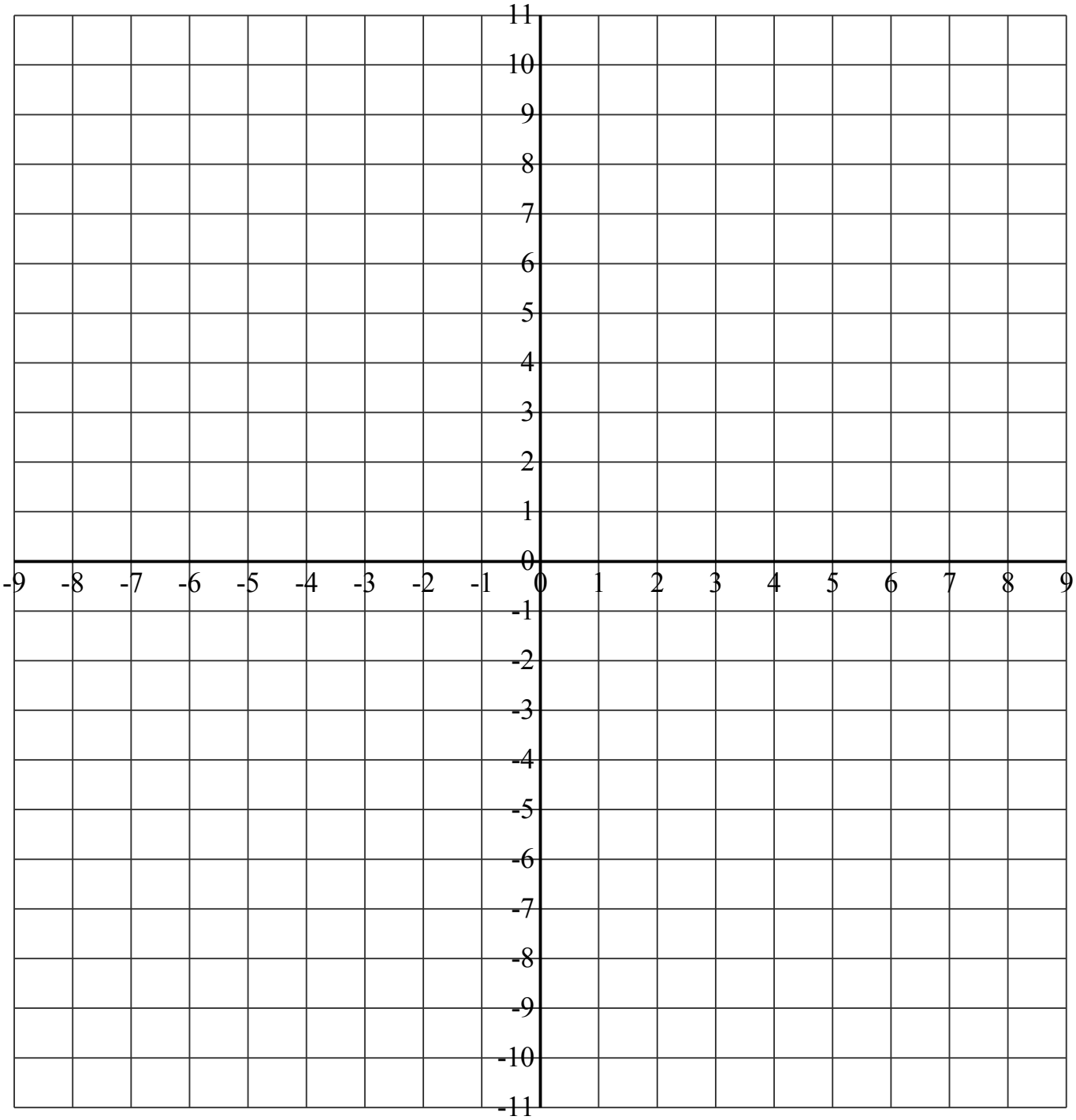

Plot the coordinate points below.

(-3, 3)	(8, -4)	(-7, 3)	(-7, -5)	(-3, -6)	(3, 3)	(0, -7)	(1, 8)
(-3, 2)	(0, -5)	(-1, 6)	(-7, 2)	(-6, -7)	(-7, 0)	(6, -9)	(-6, 3)

Plotting Coordinate Points (F) Answers

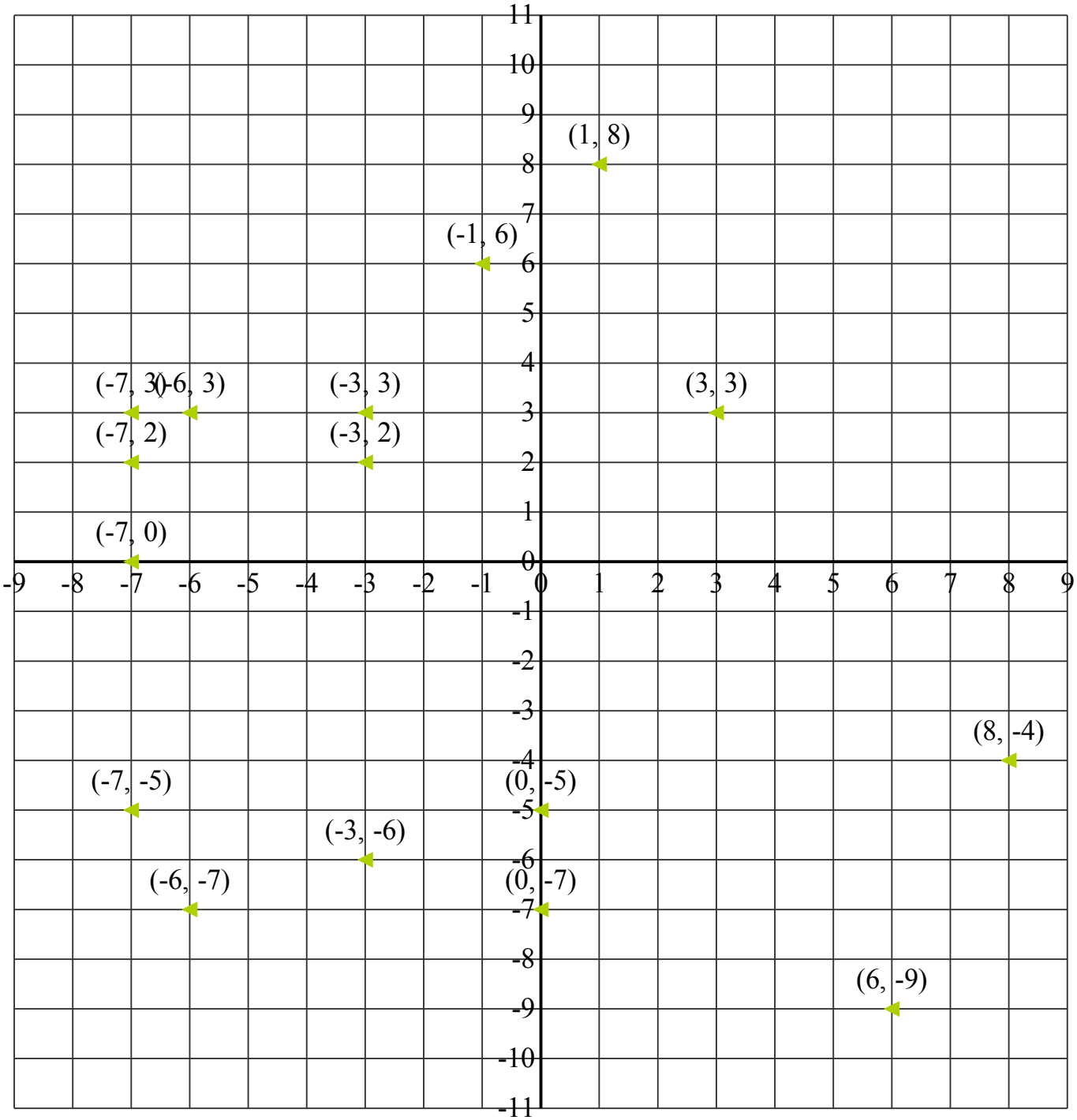

Plot the coordinate points below.

(-3, 3)	(8, -4)	(-7, 3)	(-7, -5)	(-3, -6)	(3, 3)	(0, -7)	(1, 8)
(-3, 2)	(0, -5)	(-1, 6)	(-7, 2)	(-6, -7)	(-7, 0)	(6, -9)	(-6, 3)

Plotting Coordinate Points (G)

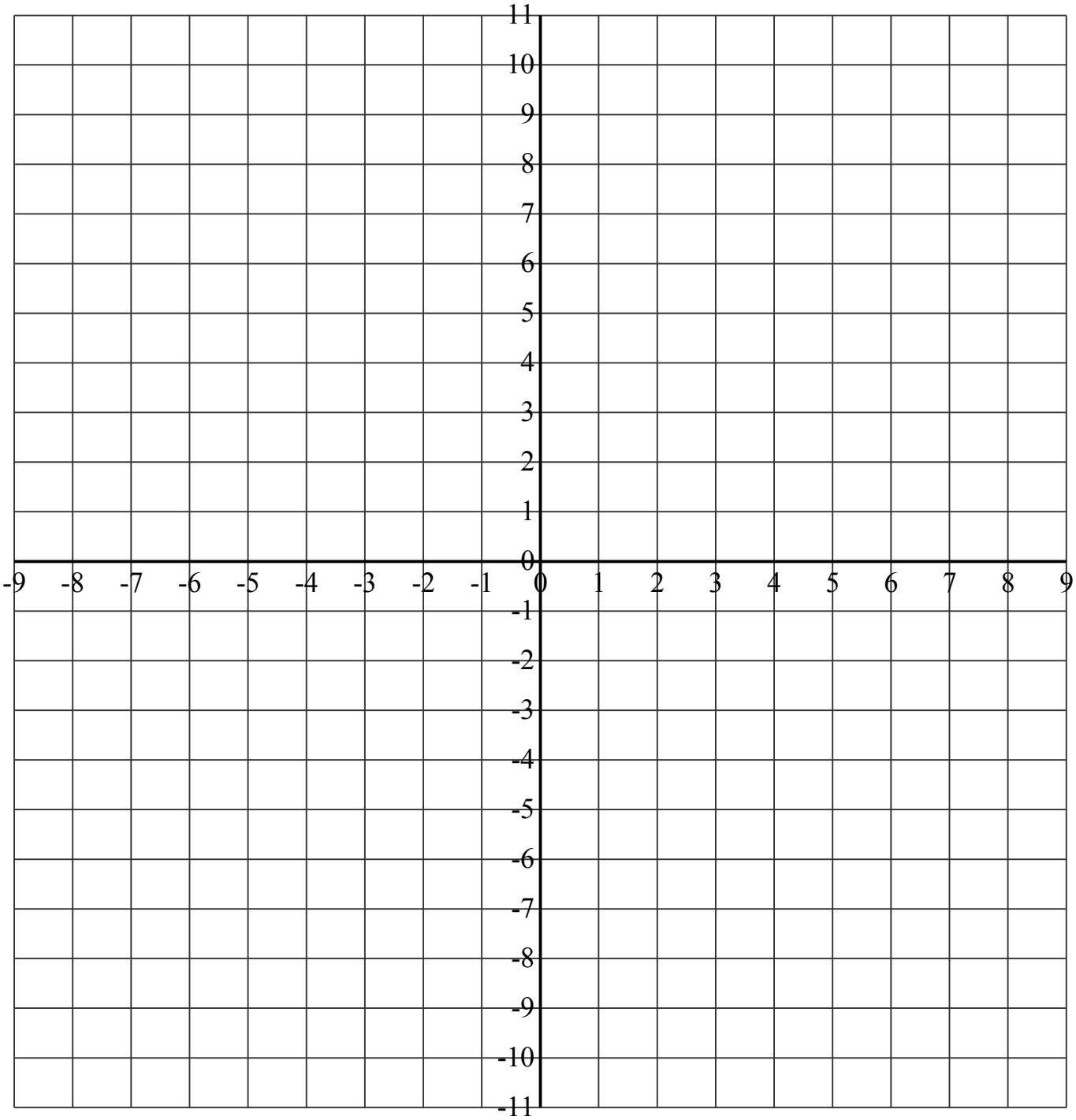

Plot the coordinate points below.

(1, 0)	(-7, 6)	(4, -8)	(-3, 6)	(8, -3)	(-5, 0)	(1, 7)	(-4, -4)
(-8, 5)	(-8, 5)	(5, -9)	(-8, 1)	(3, -6)	(-6, -9)	(5, 3)	(1, -8)

Plotting Coordinate Points (G) Answers

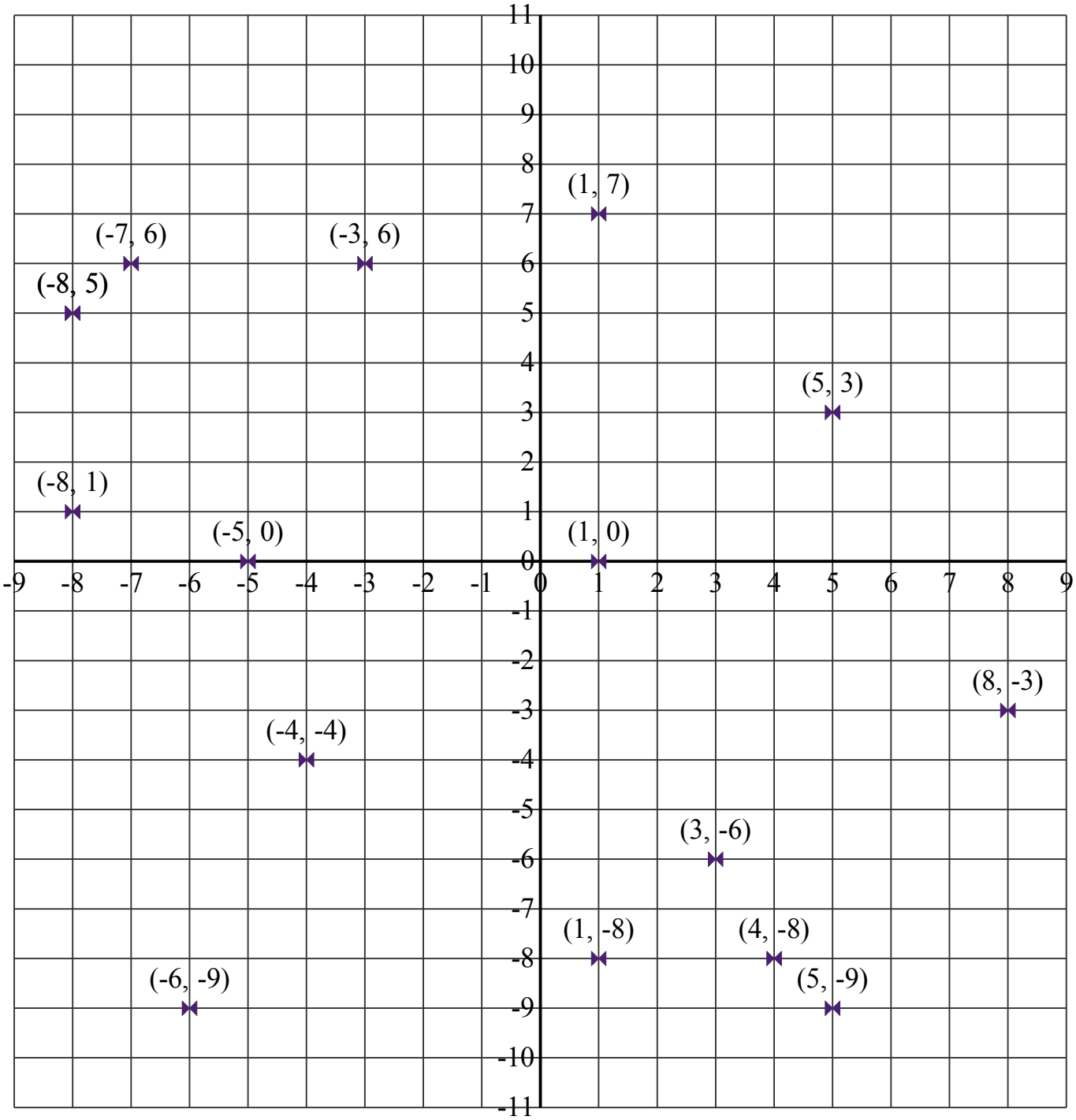

Plot the coordinate points below.

(1, 0)	(-7, 6)	(4, -8)	(-3, 6)	(8, -3)	(-5, 0)	(1, 7)	(-4, -4)
(-8, 5)	(-8, 5)	(5, -9)	(-8, 1)	(3, -6)	(-6, -9)	(5, 3)	(1, -8)

Plotting Coordinate Points (H)

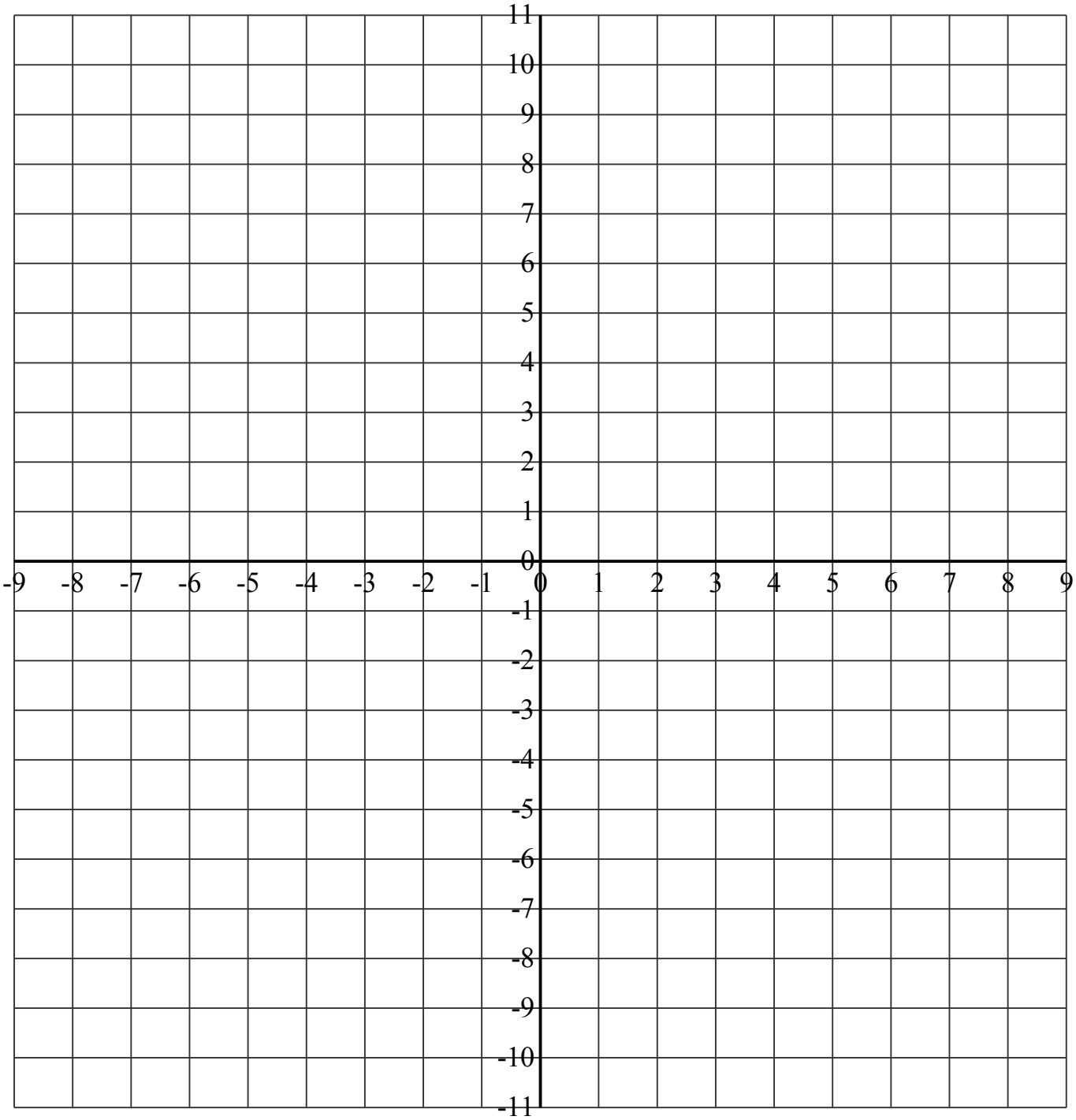

Plot the coordinate points below.

(-7, -9)	(-7, -1)	(-6, 10)	(-6, -1)	(2, -7)	(-4, 2)	(3, 7)	(-2, -1)
(-1, 10)	(6, 2)	(1, -6)	(3, 10)	(1, 0)	(6, -1)	(8, -6)	(3, 4)

Plotting Coordinate Points (H) Answers

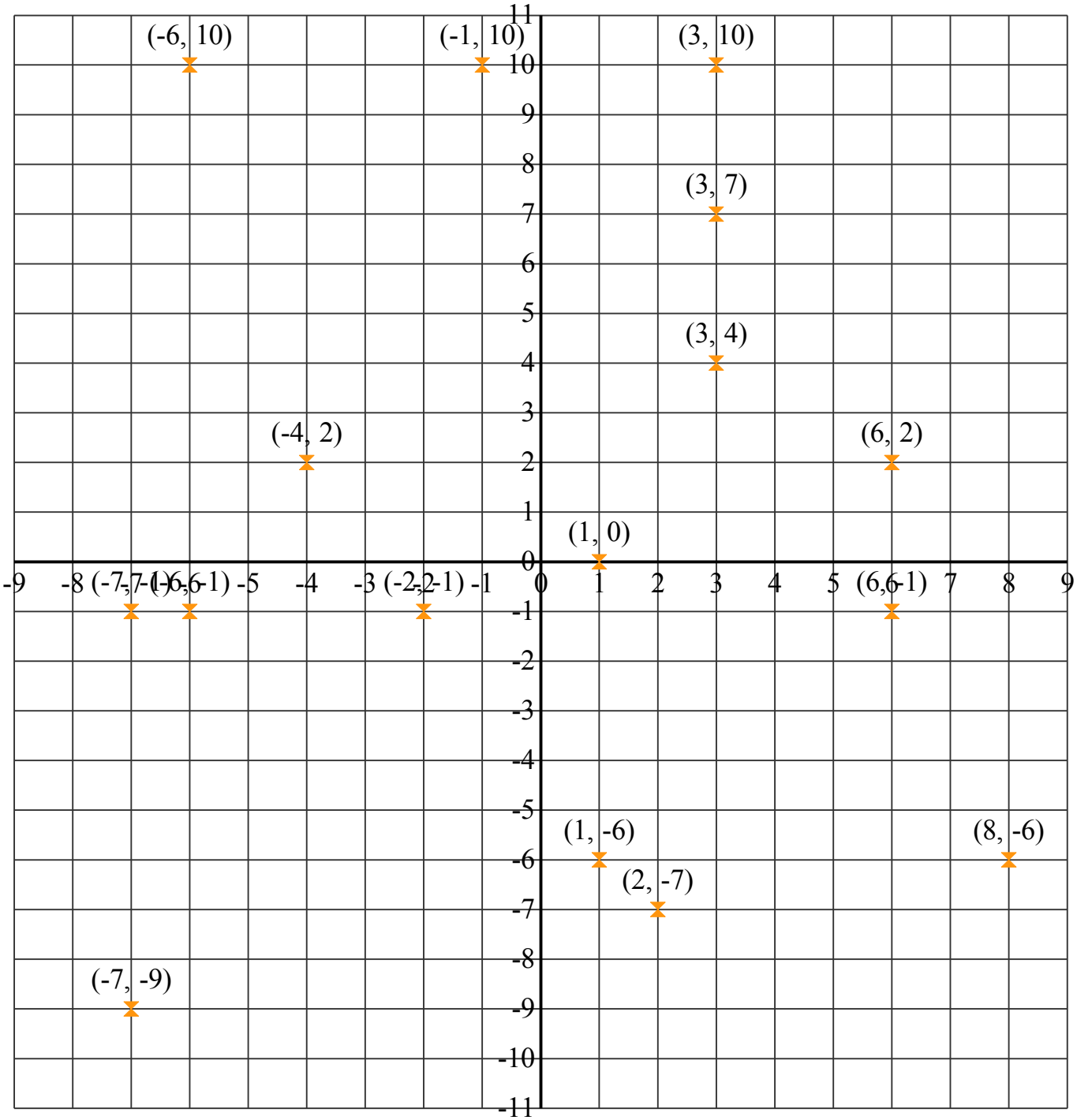

Plot the coordinate points below.

(-7, -9)	(-7, -1)	(-6, 10)	(-6, -1)	(2, -7)	(-4, 2)	(3, 7)	(-2, -1)
(-1, 10)	(6, 2)	(1, -6)	(3, 10)	(1, 0)	(6, -1)	(8, -6)	(3, 4)

Plotting Coordinate Points (I)

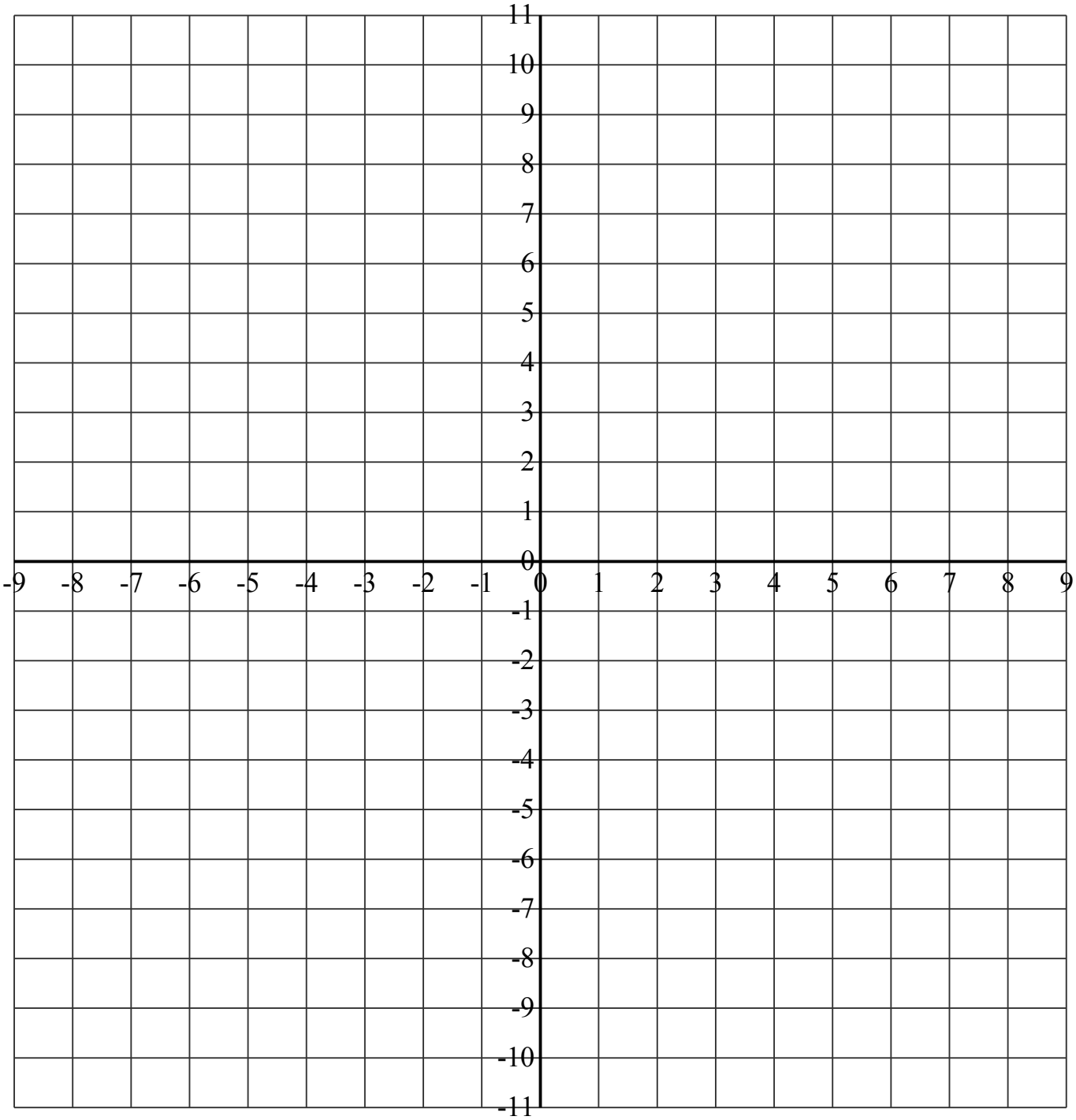

Plot the coordinate points below.

(-7, 5)	(4, 6)	(5, 5)	(5, 4)	(4, -3)	(8, 8)	(-5, 9)	(-6, 8)
(5, 4)	(-7, 2)	(0, 8)	(2, -7)	(7, -8)	(-2, 2)	(-3, 9)	(7, 7)

Plotting Coordinate Points (I) Answers

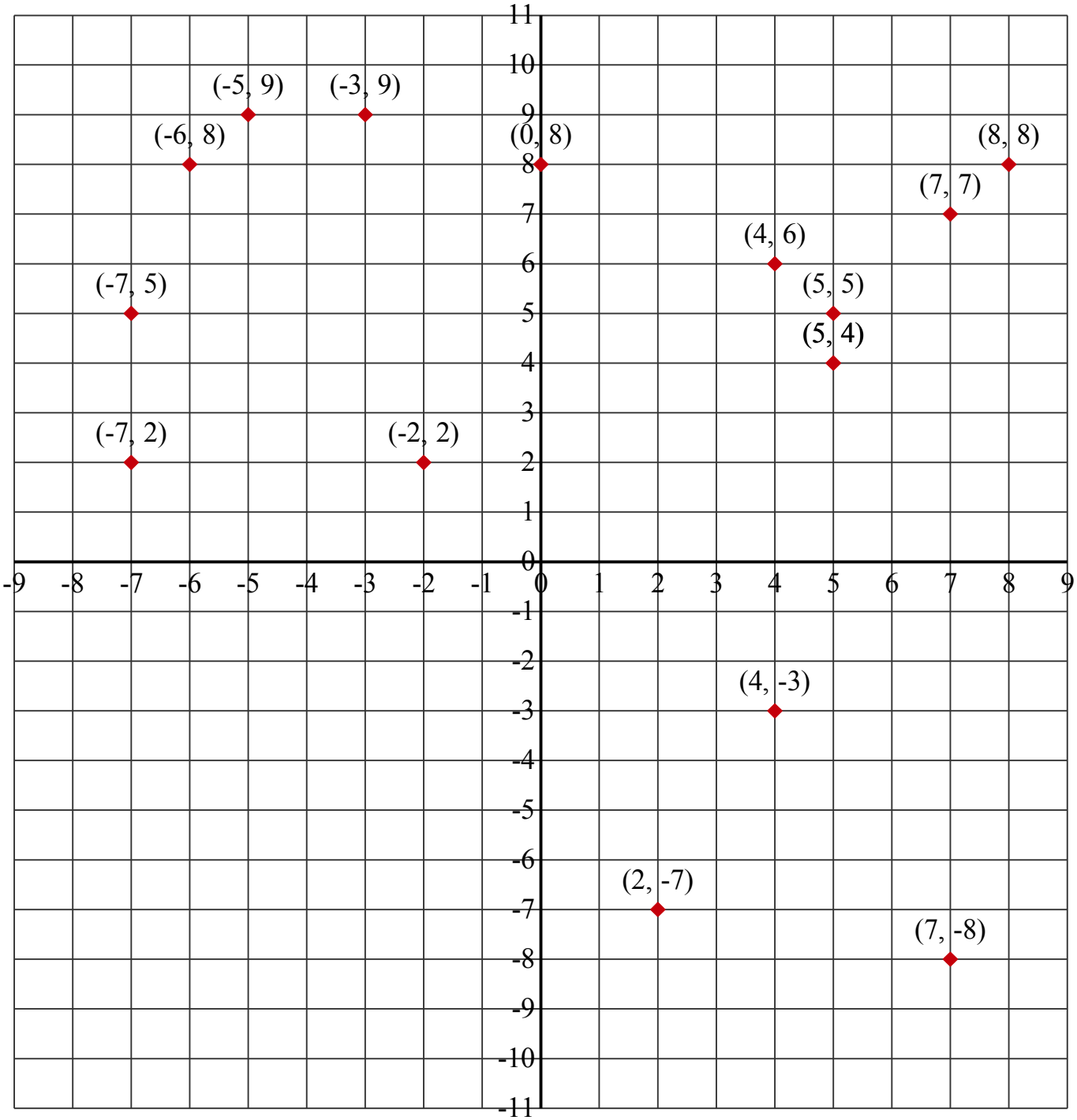

Plot the coordinate points below.

(-7, 5)	(4, 6)	(5, 5)	(5, 4)	(4, -3)	(8, 8)	(-5, 9)	(-6, 8)
(5, 4)	(-7, 2)	(0, 8)	(2, -7)	(7, -8)	(-2, 2)	(-3, 9)	(7, 7)

Plotting Coordinate Points (J)

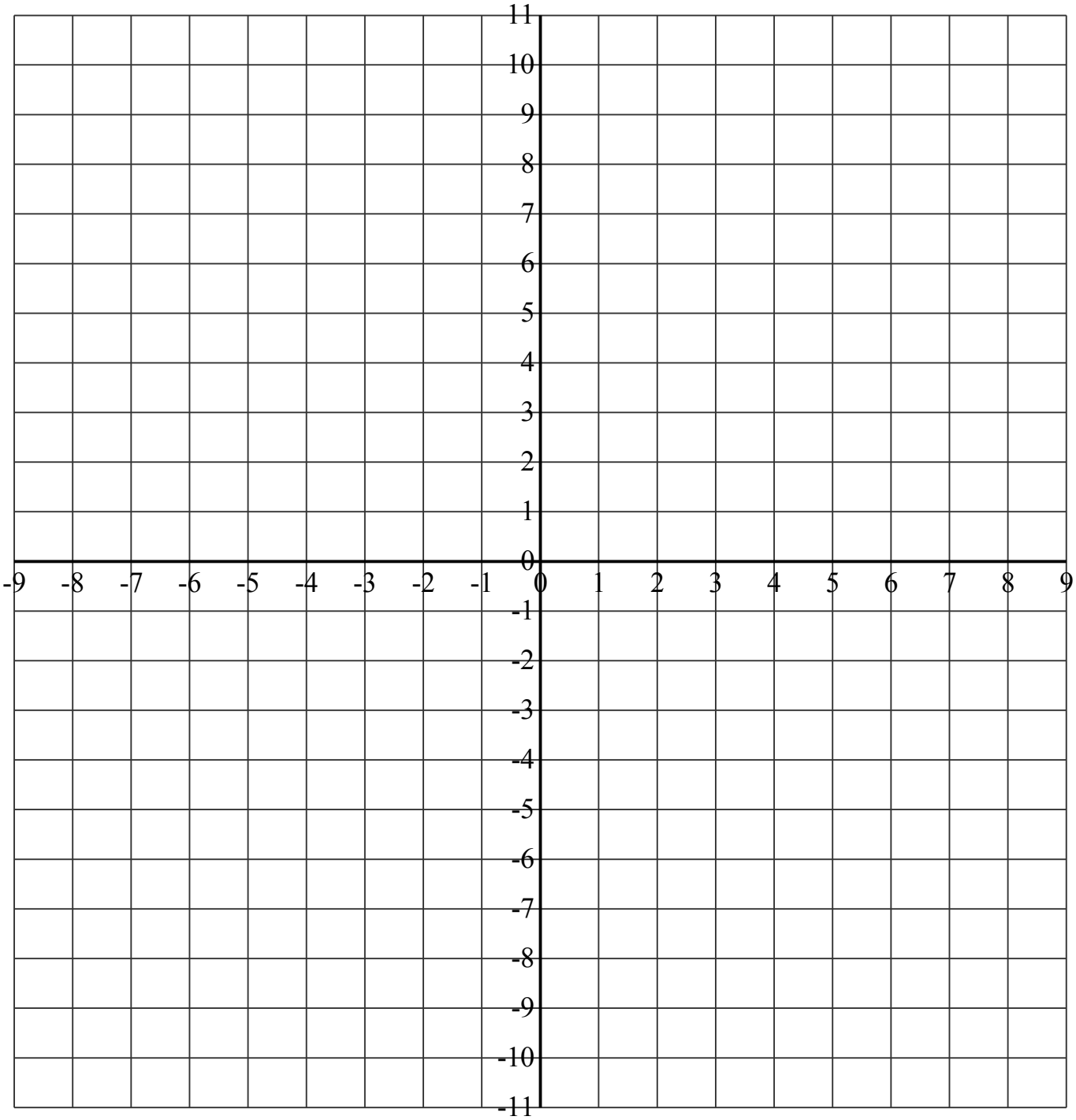

Plot the coordinate points below.

(7, -3)	(-6, -7)	(-1, -5)	(0, 5)	(6, -5)	(5, 10)	(-4, 6)	(-1, -6)
(-3, -8)	(-3, 6)	(5, -10)	(-6, 2)	(0, 0)	(-5, -5)	(-5, 3)	(-2, -8)

Plotting Coordinate Points (J) Answers

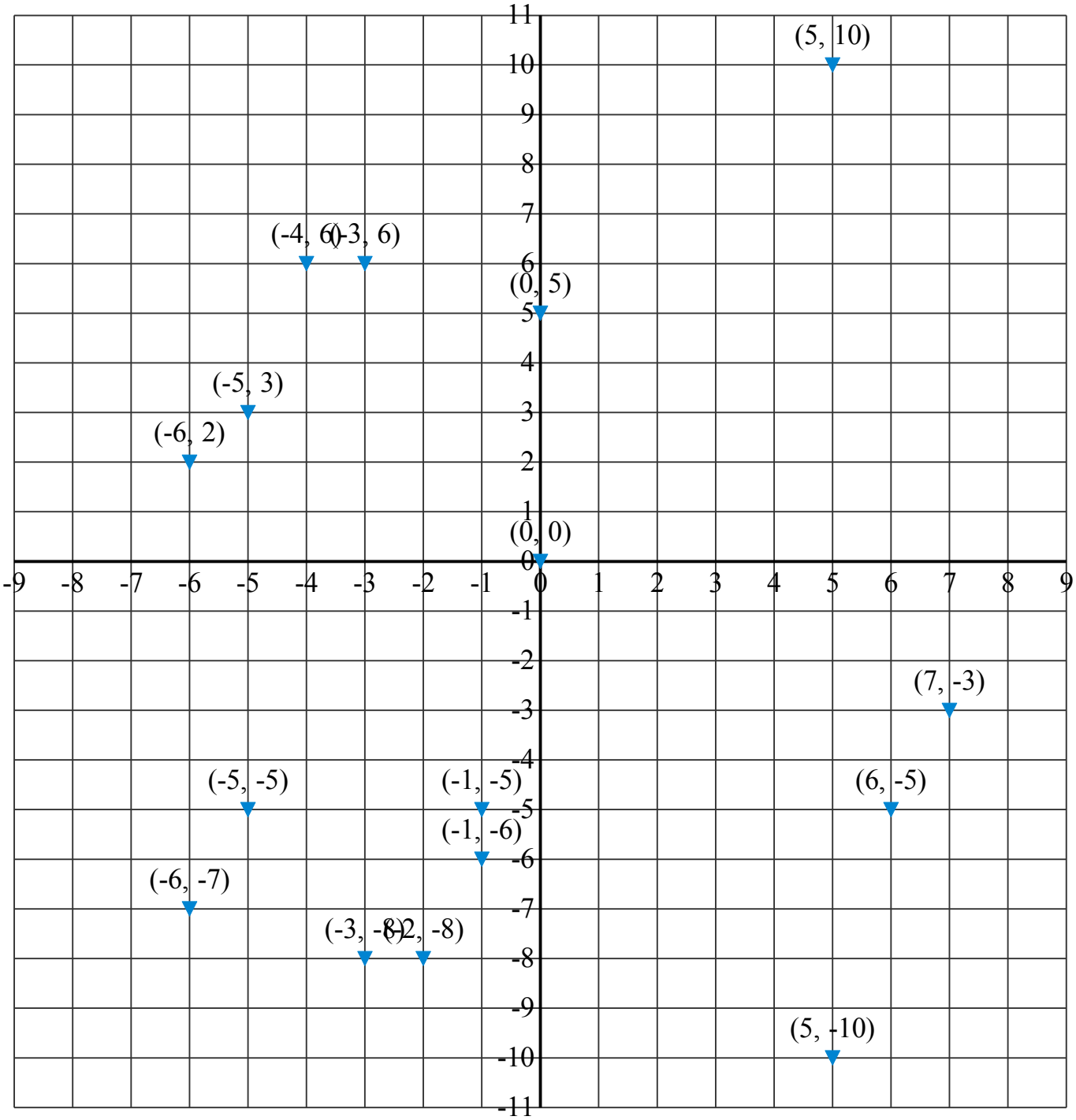

Plot the coordinate points below.

(7, -3)	(-6, -7)	(-1, -5)	(0, 5)	(6, -5)	(5, 10)	(-4, 6)	(-1, -6)
(-3, -8)	(-3, 6)	(5, -10)	(-6, 2)	(0, 0)	(-5, -5)	(-5, 3)	(-2, -8)