Perpendicular Lines (D)

Construct a line perpendicular to the segment through the unlabeled point.

1.

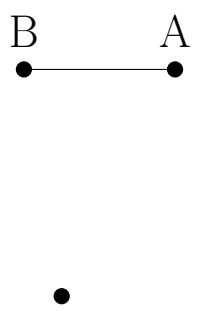

2.

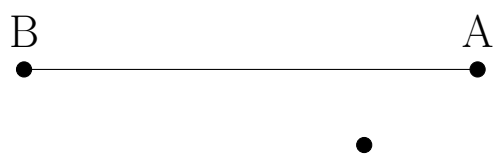

3.

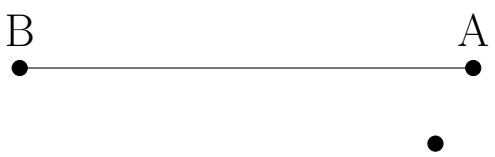

4.

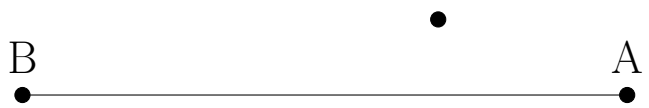

Perpendicular Lines (D) Answers

Construct a line perpendicular to the segment through the unlabeled point.

1.

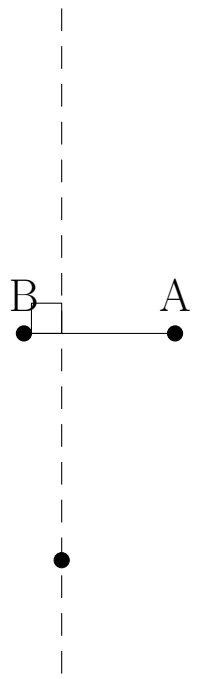

2.

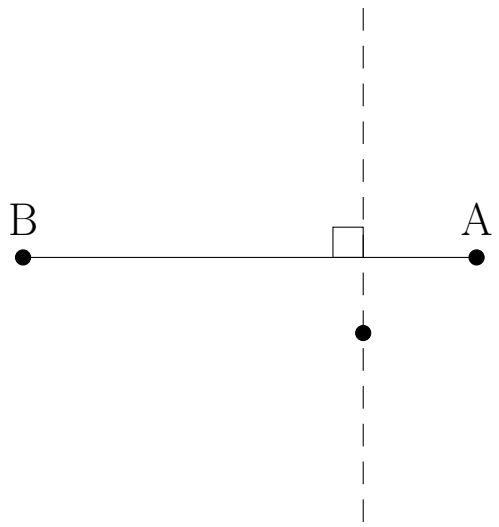

3.

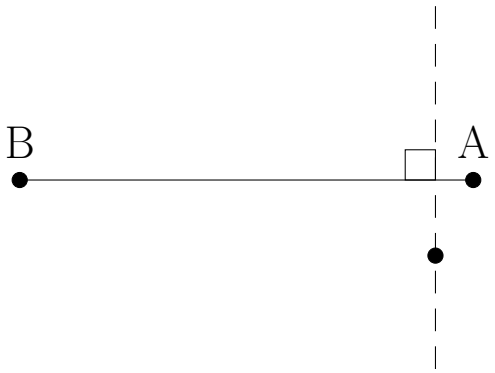

4.

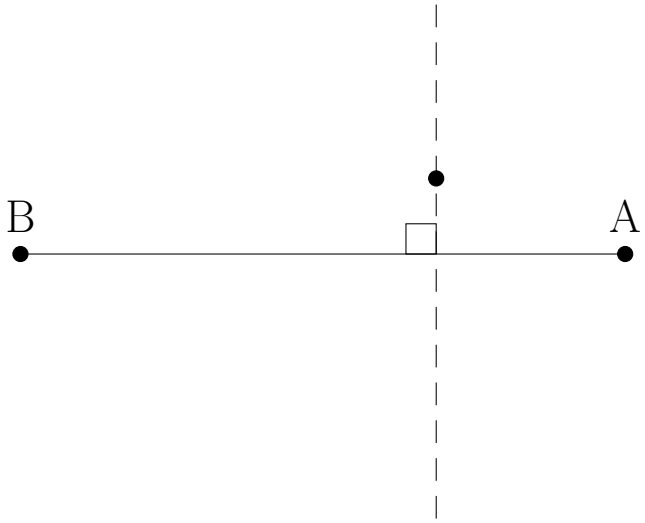