Easter Item Frequencies (I)

Name: _____ Date: _____ Score: _____

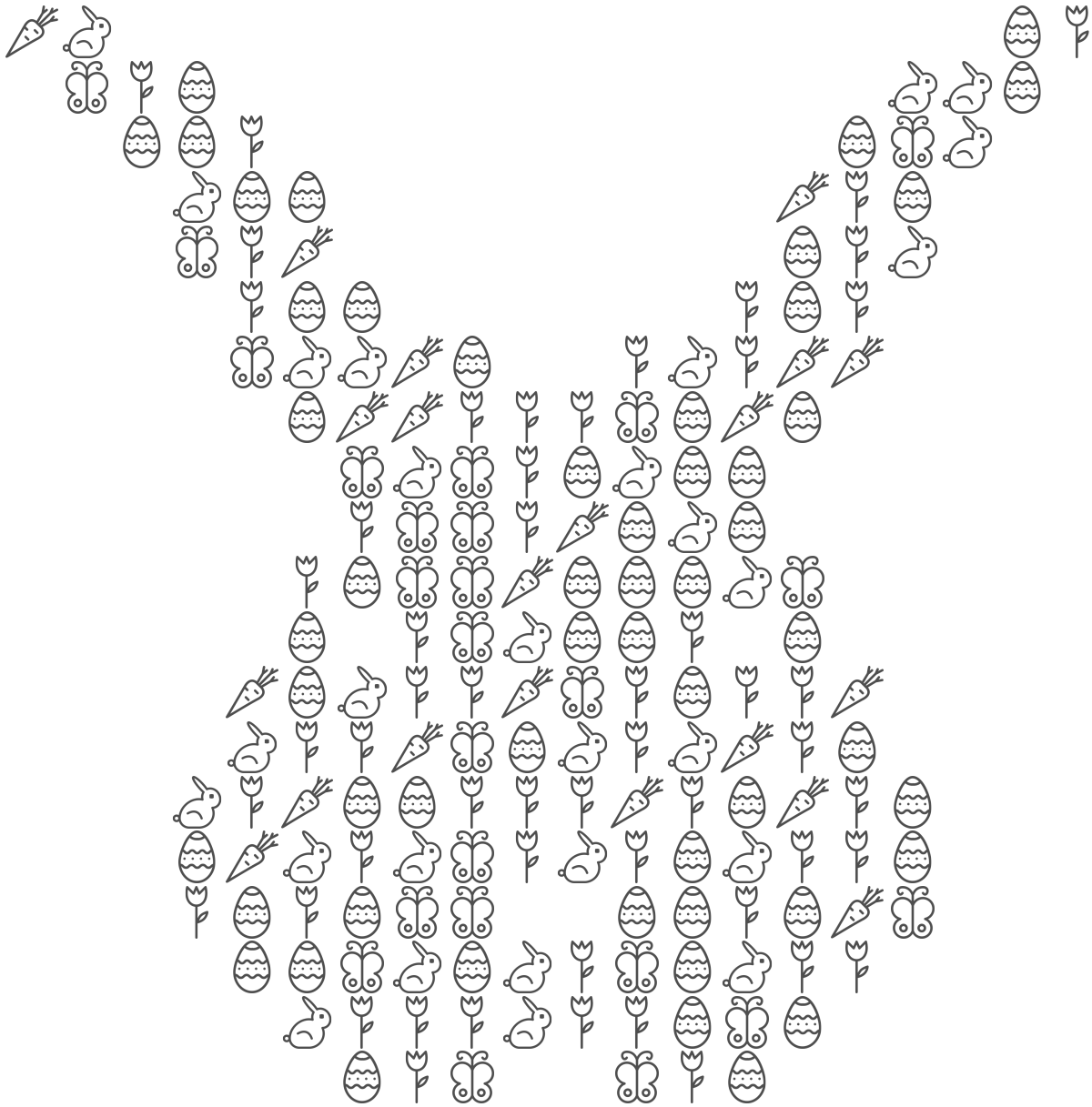

Determine the frequency, relative frequency and percentage (one place) of each item.

Item	Frequency	Relative Frequency	Percentage

Happy Easter from Math-Drills.com!

Easter Item Frequencies (I) Answers

Name: _____ Date: _____ Score: _____

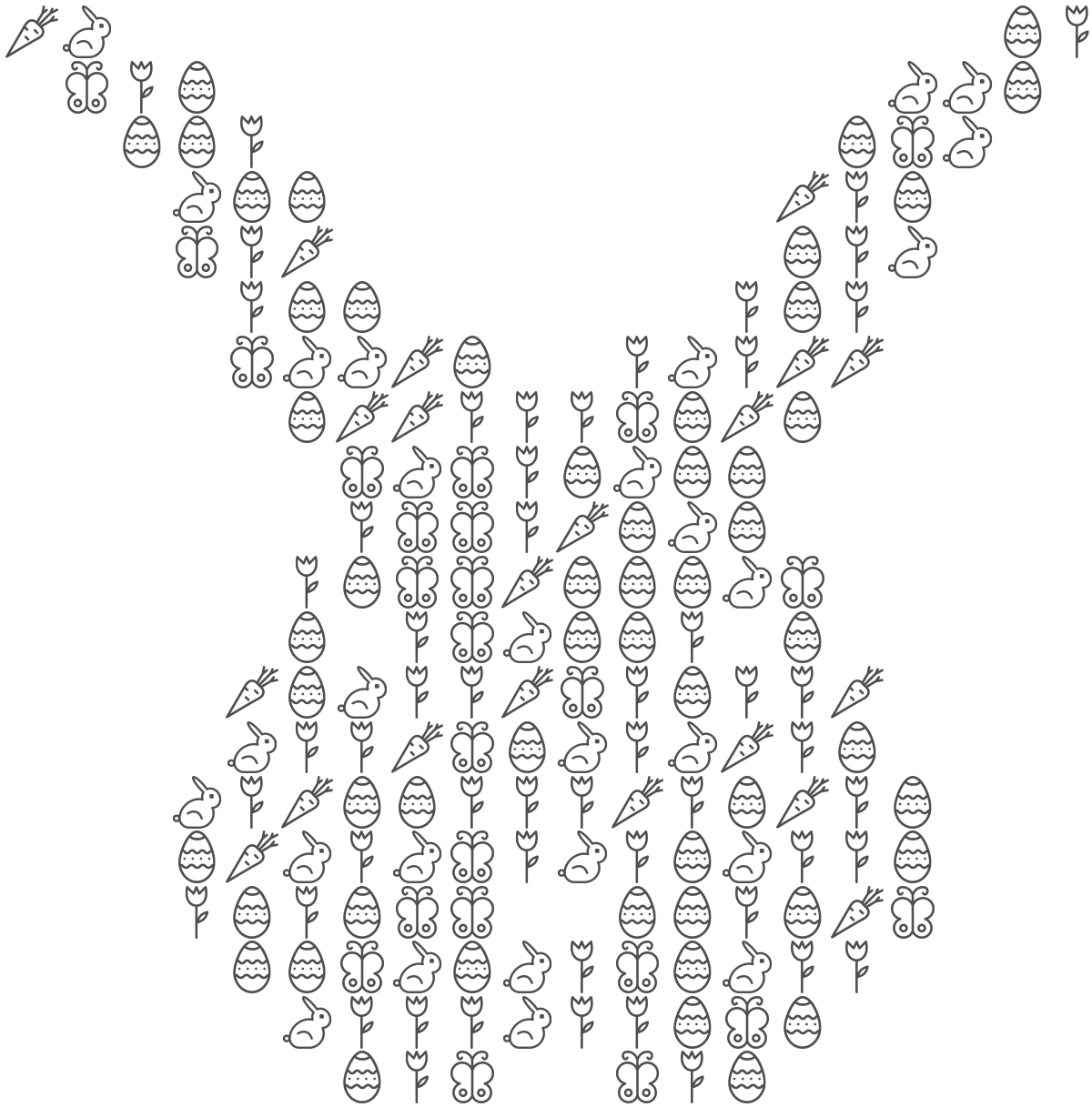

Determine the frequency, relative frequency and percentage (one place) of each item.

Item	Frequency	Relative Frequency	Percentage
	24	$24/180 = 2/15$	13.3%
	21	$21/180 = 7/60$	11.7%
	54	$54/180 = 3/10$	30%
	28	$28/180 = 7/45$	15.6%
	53	$53/180$	29.4%