Easter Egg Frequencies (G)

Name: _____ Date: _____ Score: _____

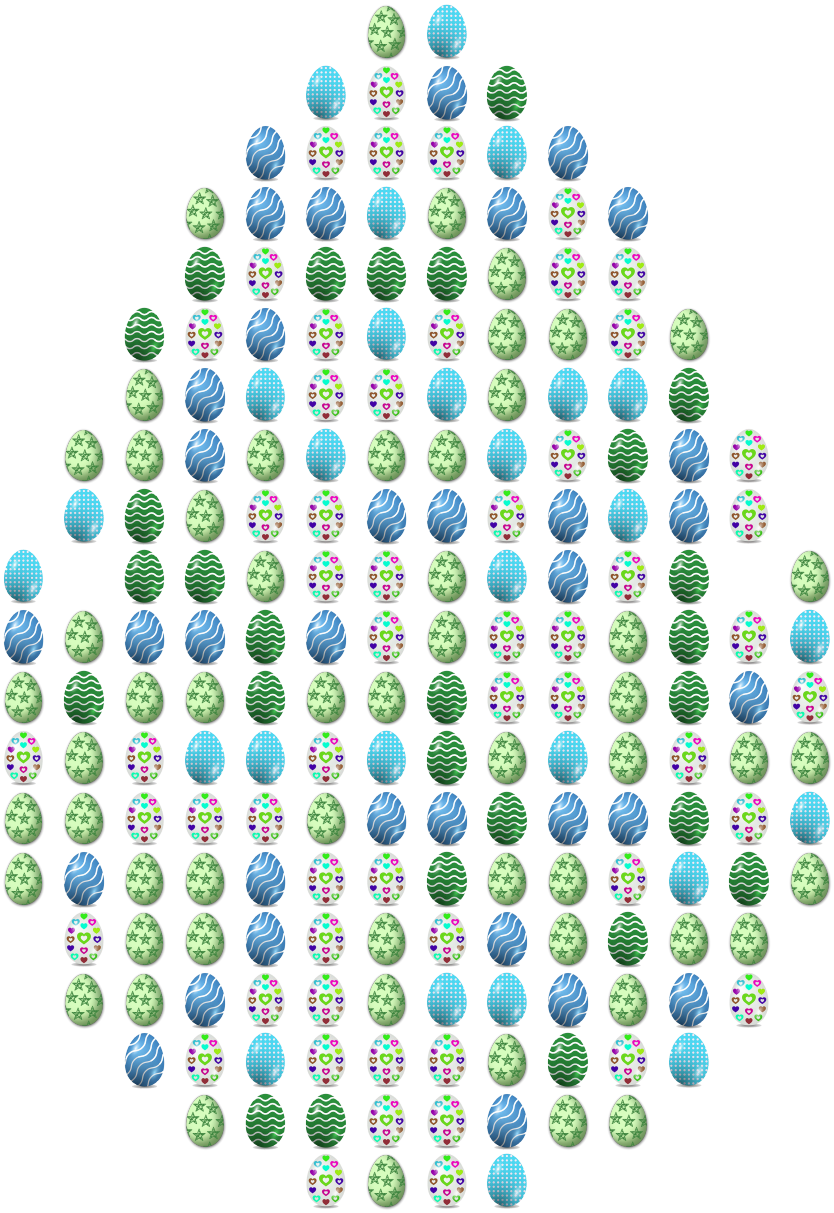

Determine the frequency, relative frequency and percentage (one place) of each item.

Item	Frequency	Relative Frequency	Percentage

Happy Easter from Math-Drills.com!

Easter Egg Frequencies (G) Answers

Name: _____ Date: _____ Score: _____

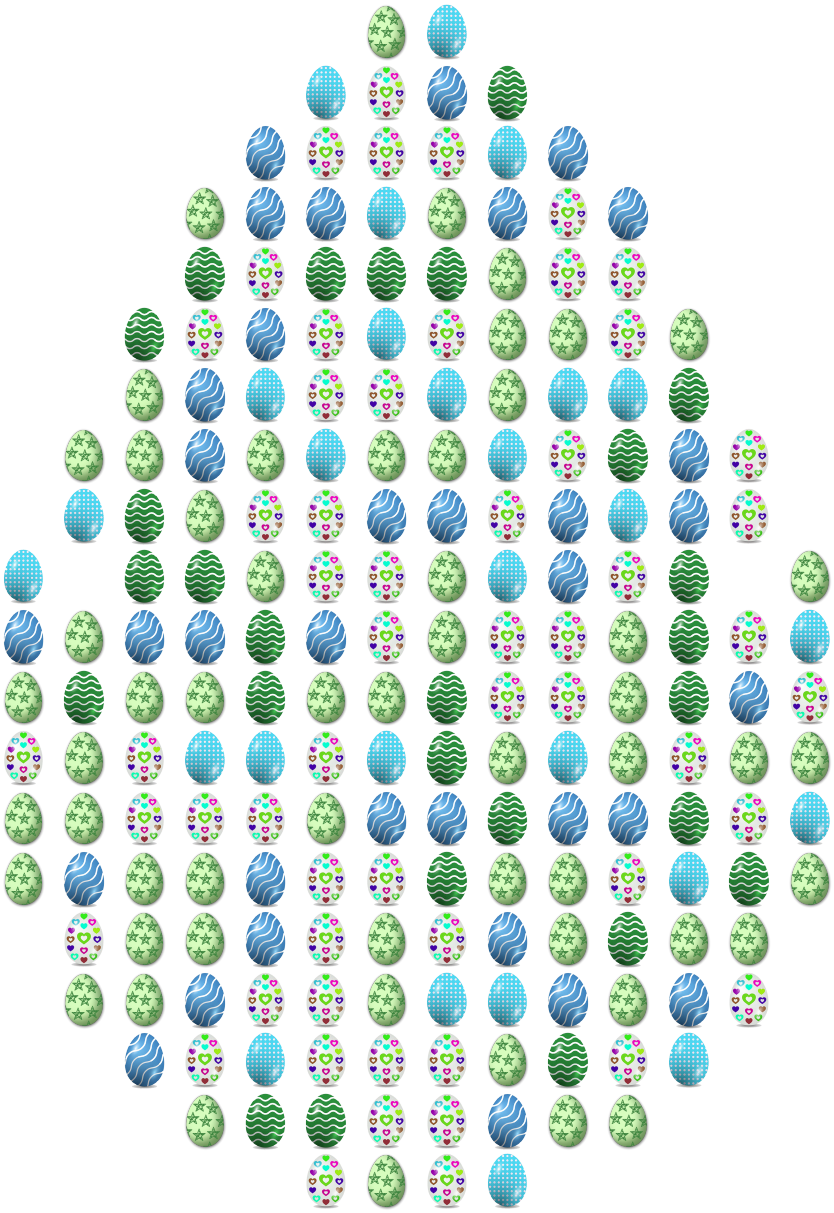

Determine the frequency, relative frequency and percentage (one place) of each item.

Item	Frequency	Relative Frequency	Percentage
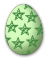	56	$56/200 = 7/25$	28%
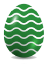	27	$27/200$	13.5%
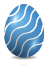	34	$34/200 = 17/100$	17%
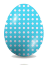	27	$27/200$	13.5%
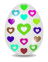	56	$56/200 = 7/25$	28%