Easter Egg Frequencies (F)

Name: _____ Date: _____ Score: _____

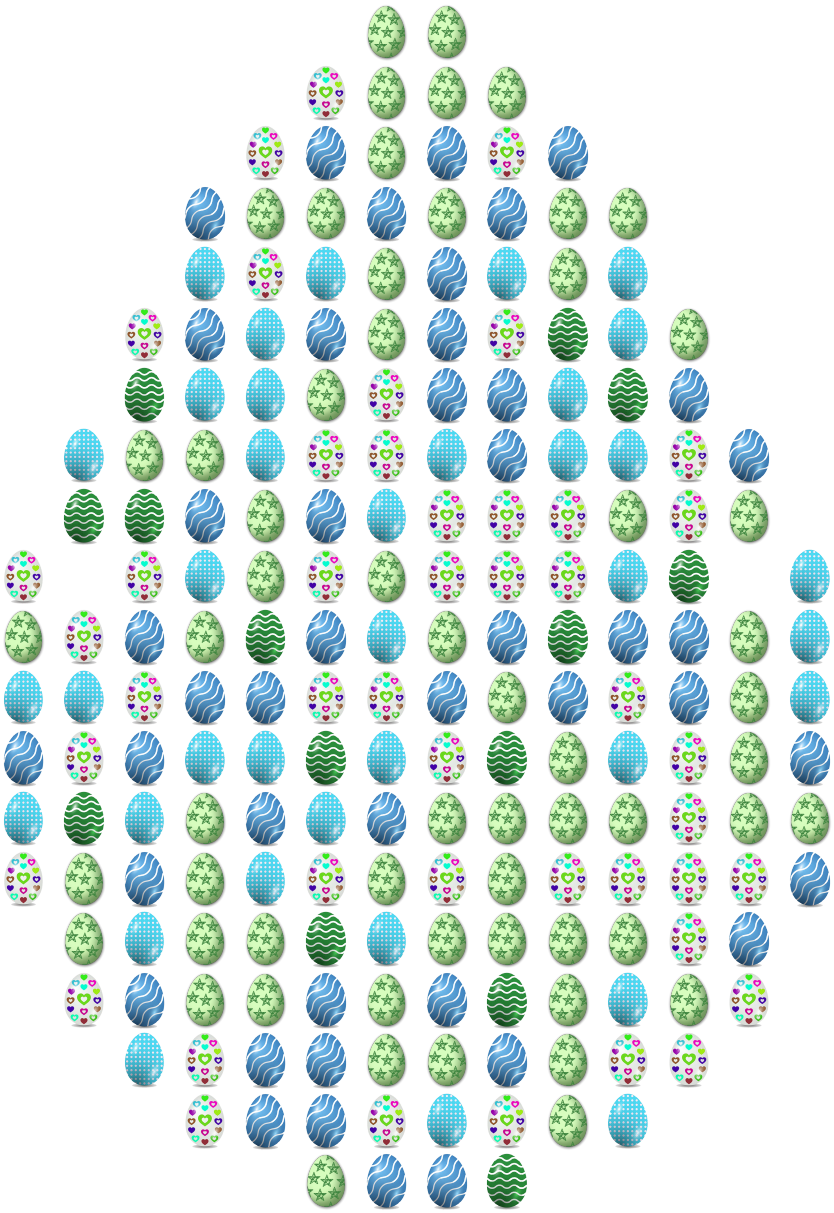

Determine the frequency, relative frequency and percentage (one place) of each item.

Item	Frequency	Relative Frequency	Percentage
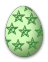			
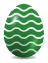			
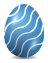			
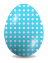			
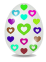			

Easter Egg Frequencies (F) Answers

Name: _____ Date: _____ Score: _____

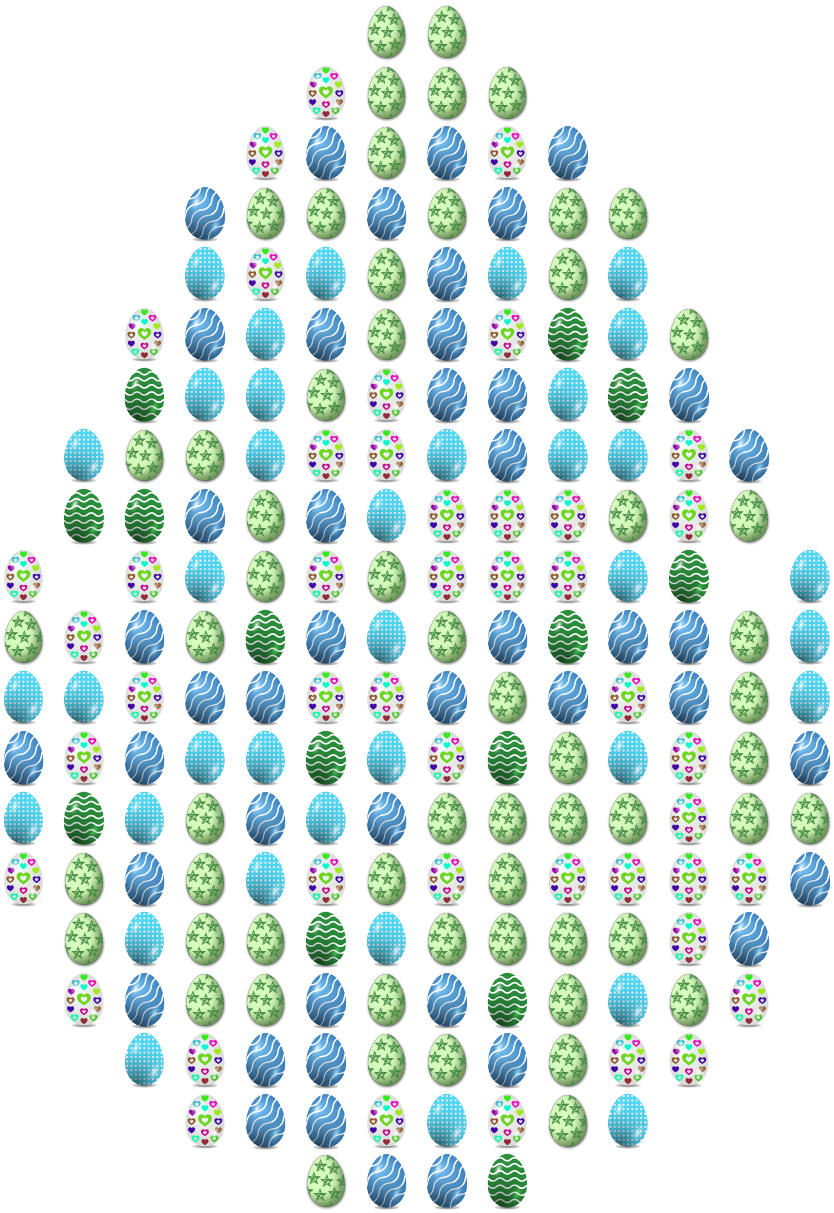

Determine the frequency, relative frequency and percentage (one place) of each item.

Item	Frequency	Relative Frequency	Percentage
	59	$59/200$	29.5%
	14	$14/200 = 7/100$	7%
	45	$45/200 = 9/40$	22.5%
	37	$37/200$	18.5%
	45	$45/200 = 9/40$	22.5%