Easter Egg Frequencies (E)

Name: _____ Date: _____ Score: _____

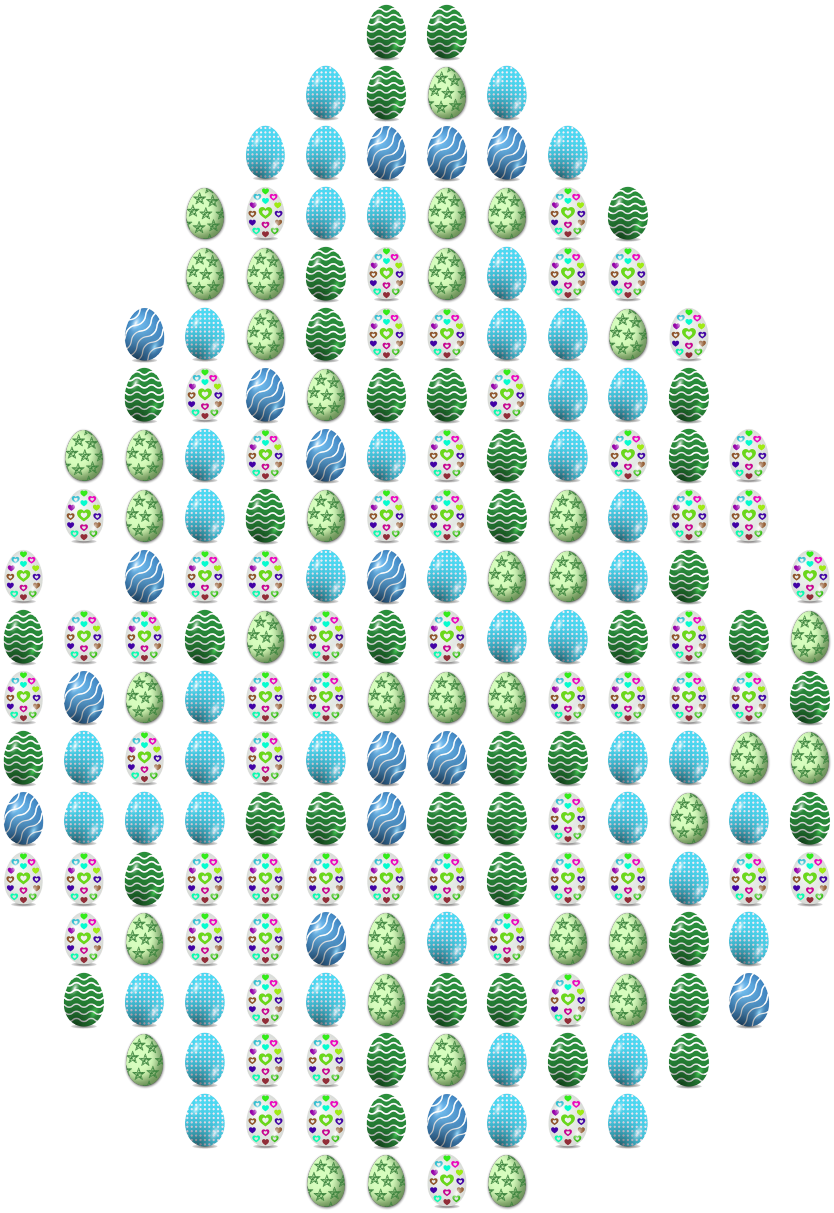

Determine the frequency, relative frequency and percentage (one place) of each item.

Item	Frequency	Relative Frequency	Percentage
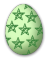			
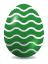			
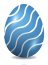			
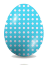			
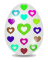			

Easter Egg Frequencies (E) Answers

Name: _____ Date: _____ Score: _____

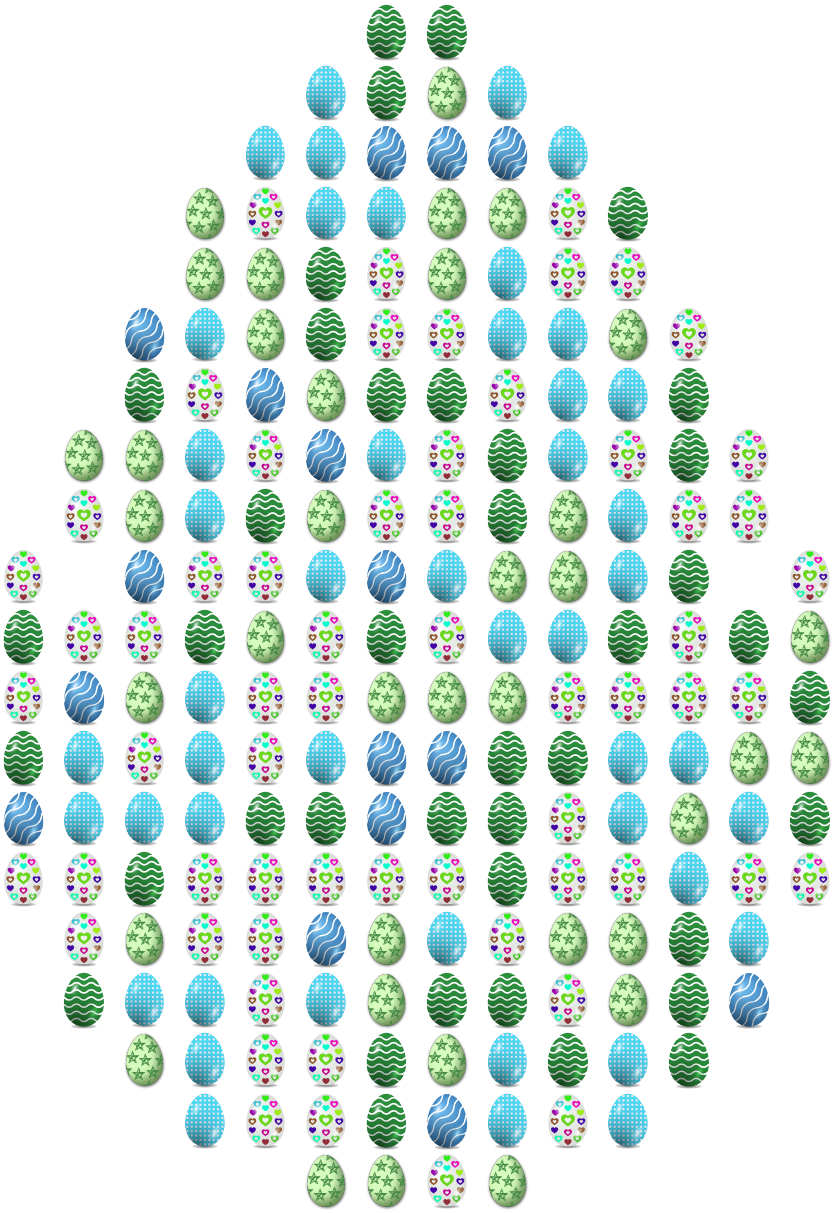

Determine the frequency, relative frequency and percentage (one place) of each item.

Item	Frequency	Relative Frequency	Percentage
	37	$37/200$	18.5%
	40	$40/200 = 1/5$	20%
	16	$16/200 = 2/25$	8%
	46	$46/200 = 23/100$	23%
	61	$61/200$	30.5%