Easter Egg Map (J)

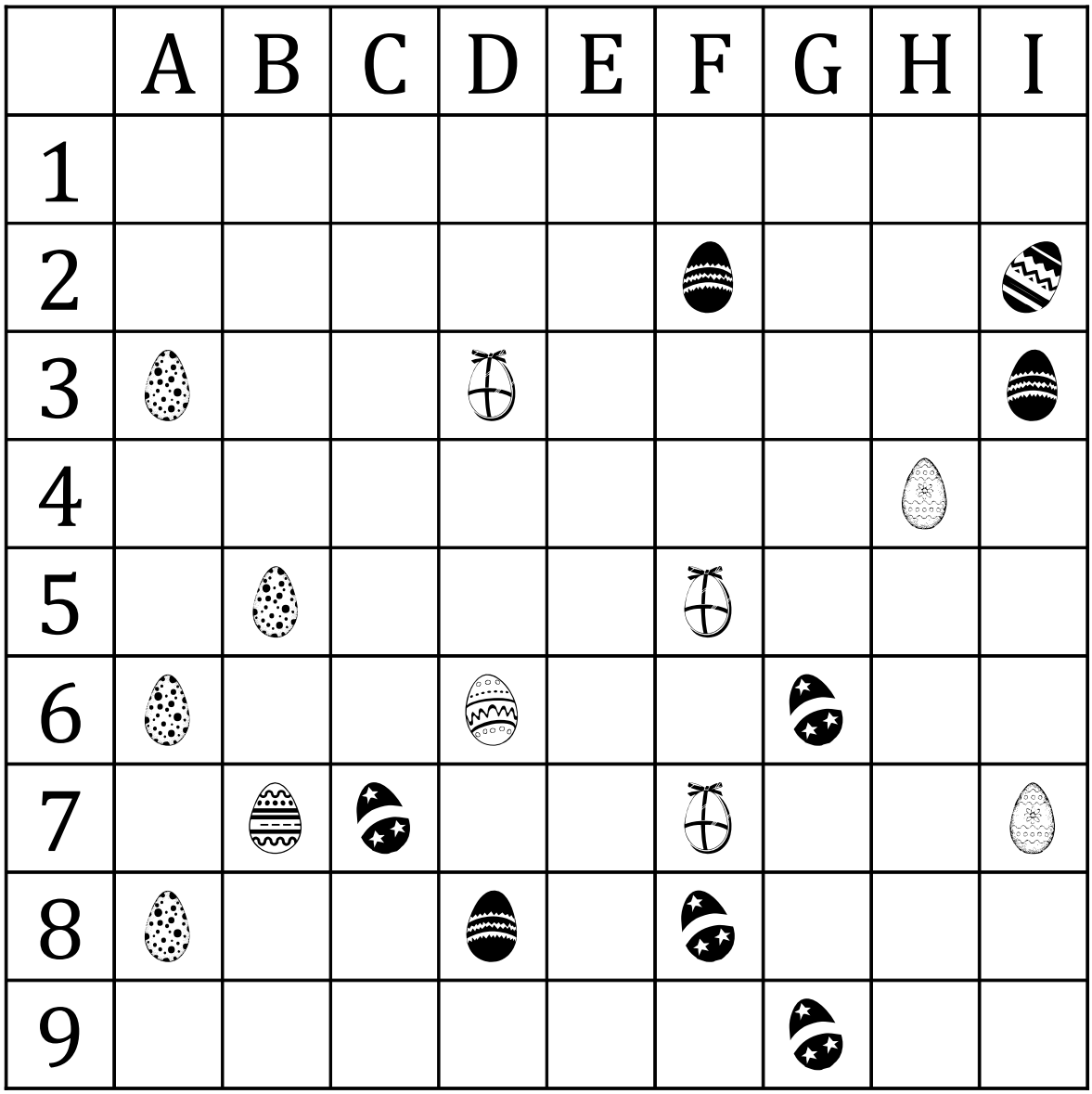

What is the grid reference of each Easter egg?

How many Easter eggs are there? _____

How many 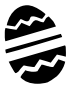 Easter eggs are there? _____

How many blanks are there? _____

Happy Easter from Math-Drills.Com!