# Easter Egg Map (F)

What is the grid reference of each Easter egg?

| | A | B | C | D | E | F | G | H | I |
|---|---|---|---|---|---|---|---|---|---|
| 1 | | | | | | | | | |
| 2 | | | | | | | | | |
| 3 | | | | | | | | | |
| 4 | | | | | | | | | |
| 5 | | | | | | | | | |
| 6 | | | | | | | | | |
| 7 | | | | | | | | | |
| 8 | | | | | | | | | |
| 9 | | | | | | | | | |

How many Easter eggs are there? _____

How many 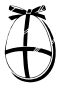 Easter eggs are there? _____

How many blanks are there? _____

Happy Easter from Math-Drills.Com!