Easter Super Scatter (A)

Name: _____ Date: _____

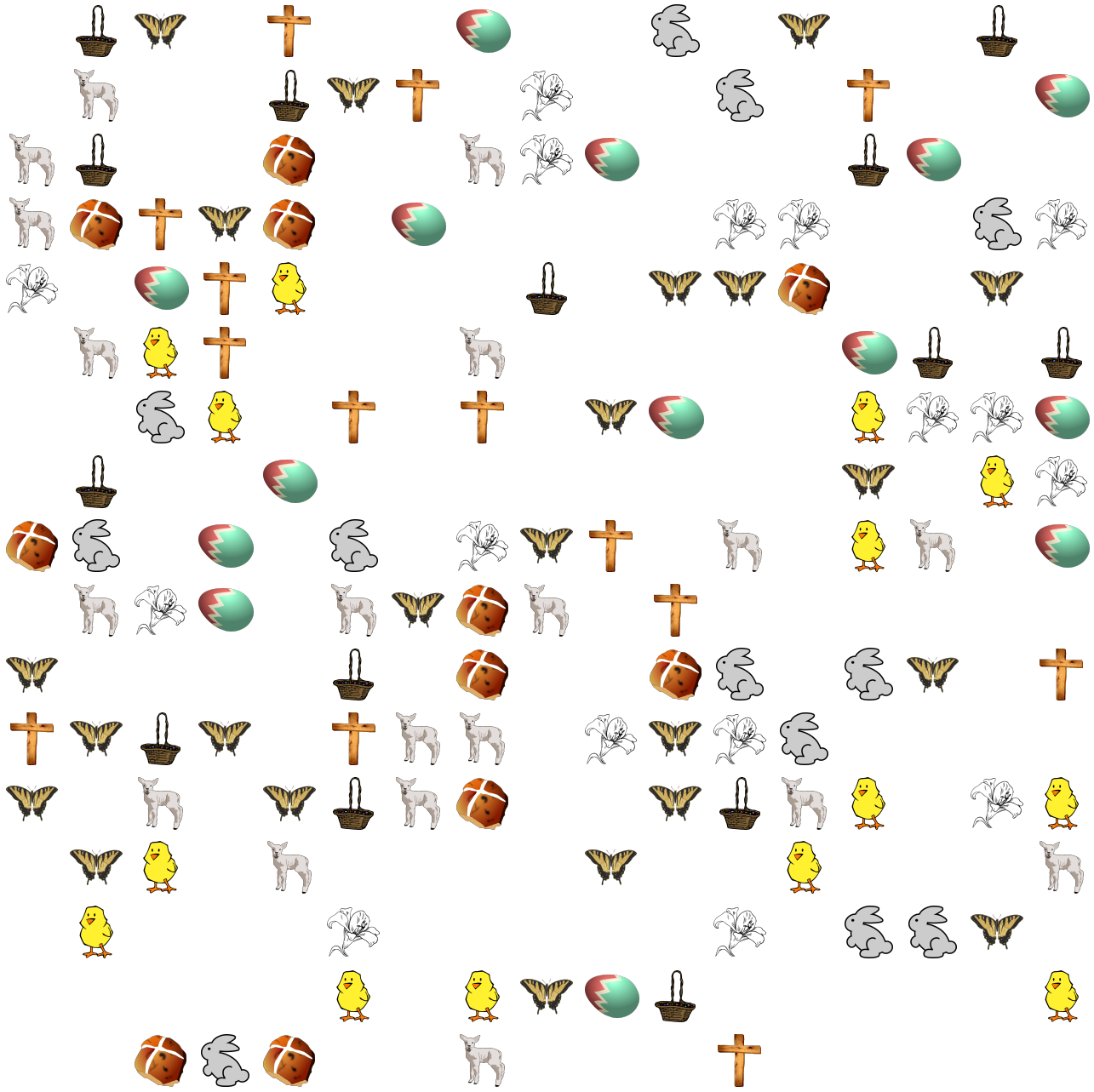

Count how many of each item.

	Lilies		Lambs		Bunnies
	Hot Cross Buns		Baskets		Chicks
	Old Rugged Crosses		Easter Eggs		Butterflies

Easter Super Scatter (A) Answers

Name: _____ Date: _____

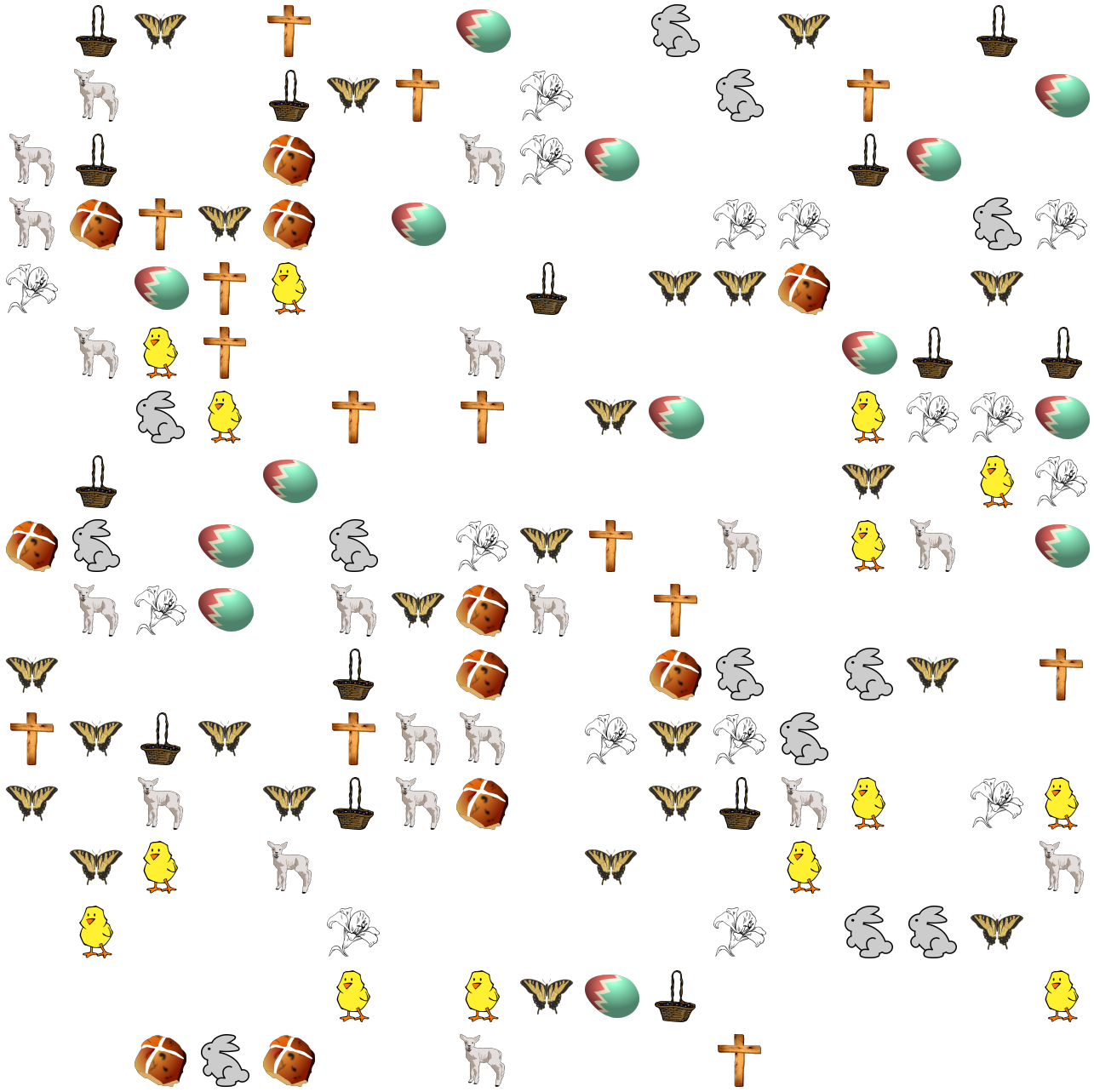

Count how many of each item.

16	Lilies	19	Lambs	12	Bunnies
11	Hot Cross Buns	14	Baskets	14	Chicks
14	Old Rugged Crosses	14	Easter Eggs	23	Butterflies

Easter Super Scatter (B)

Name: _____ Date: _____

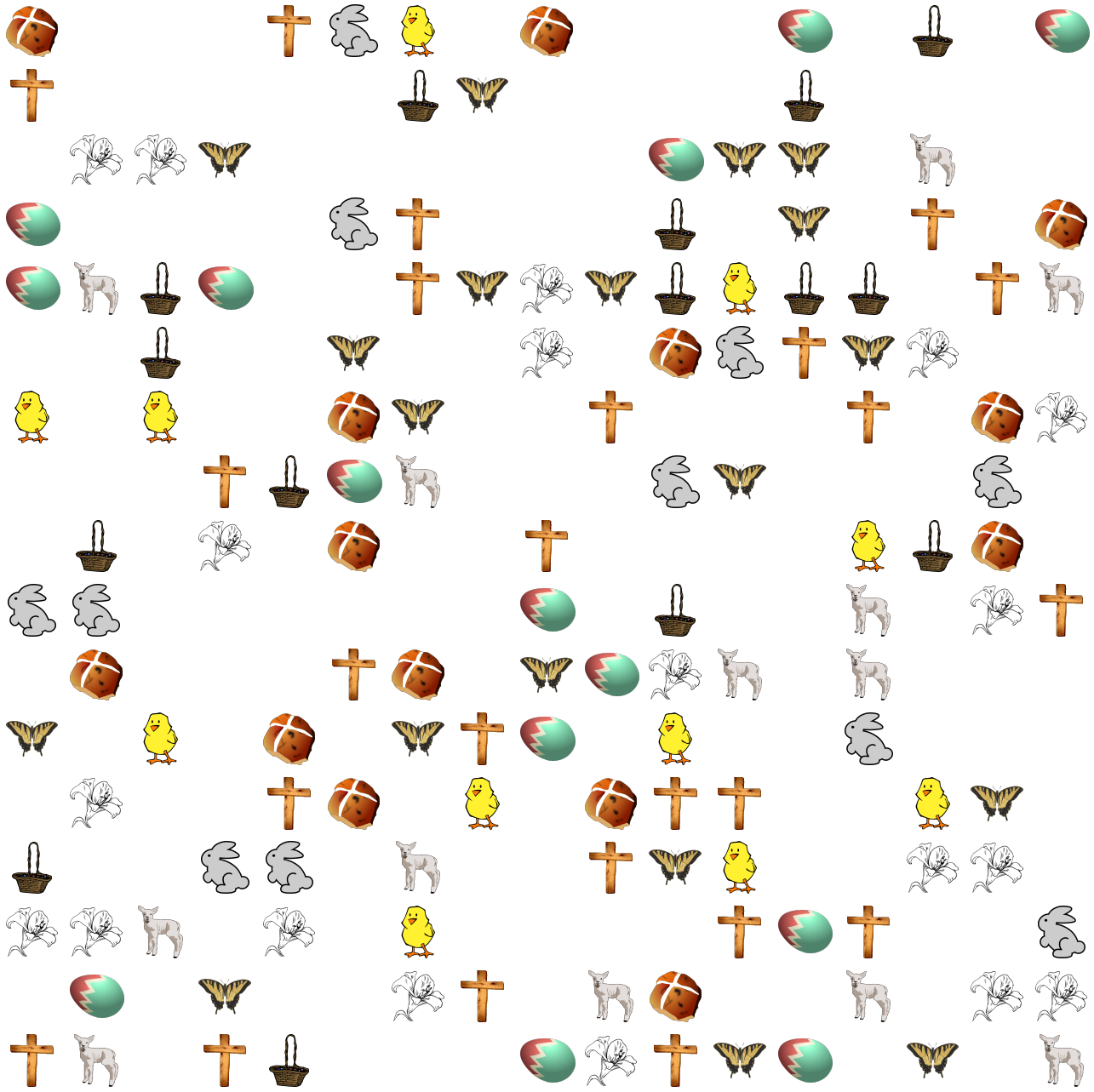

Count how many of each item.

	Lilies		Lambs		Bunnies
	Hot Cross Buns		Baskets		Chicks
	Old Rugged Crosses		Easter Eggs		Butterflies

Happy Easter from Math-Drills.com!

Easter Super Scatter (B) Answers

Name: _____ Date: _____

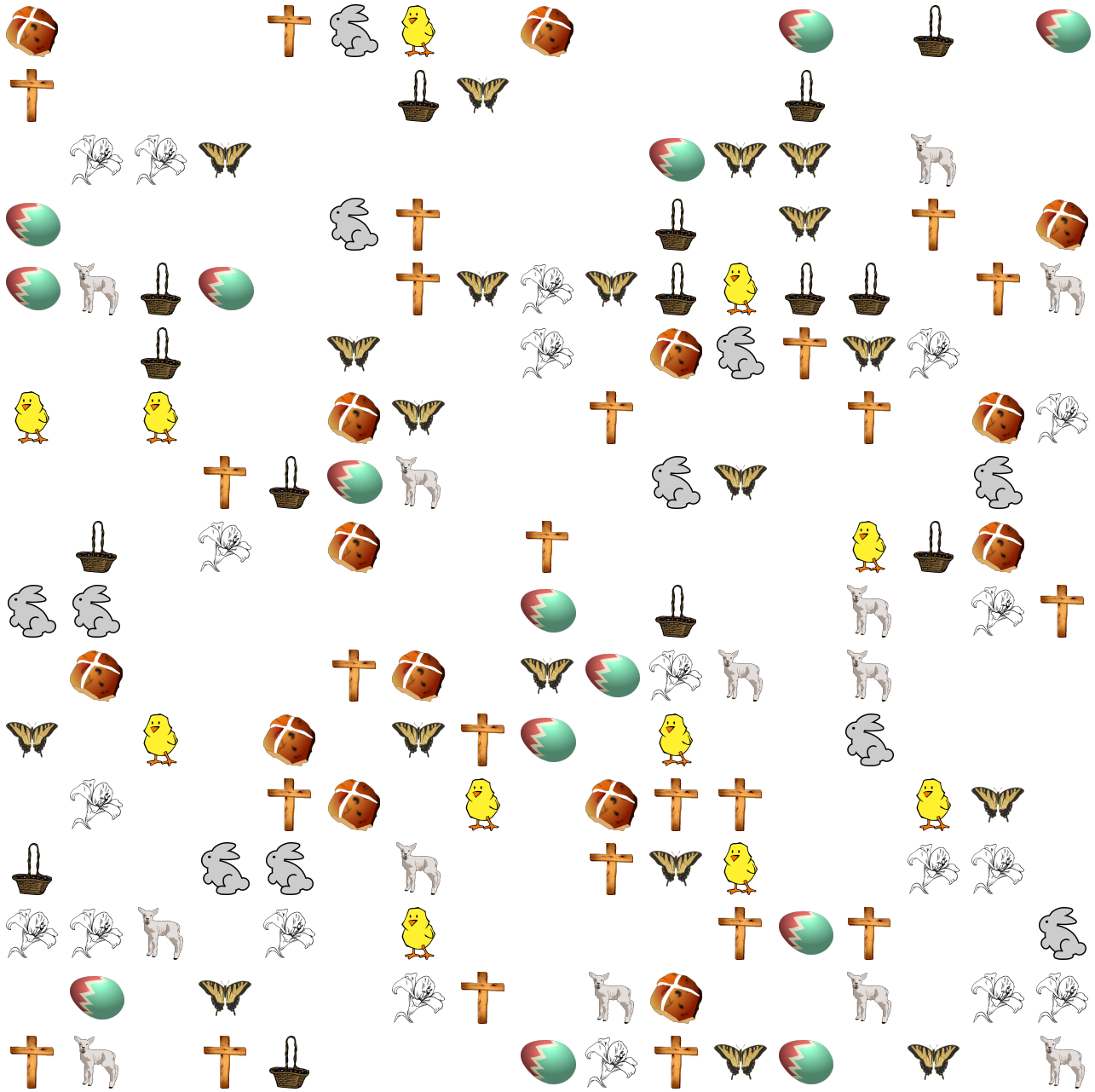

Count how many of each item.

19	Lilies	13	Lambs	11	Bunnies
14	Hot Cross Buns	15	Baskets	11	Chicks
24	Old Rugged Crosses	14	Easter Eggs	19	Butterflies

Easter Super Scatter (C)

Name: _____ Date: _____

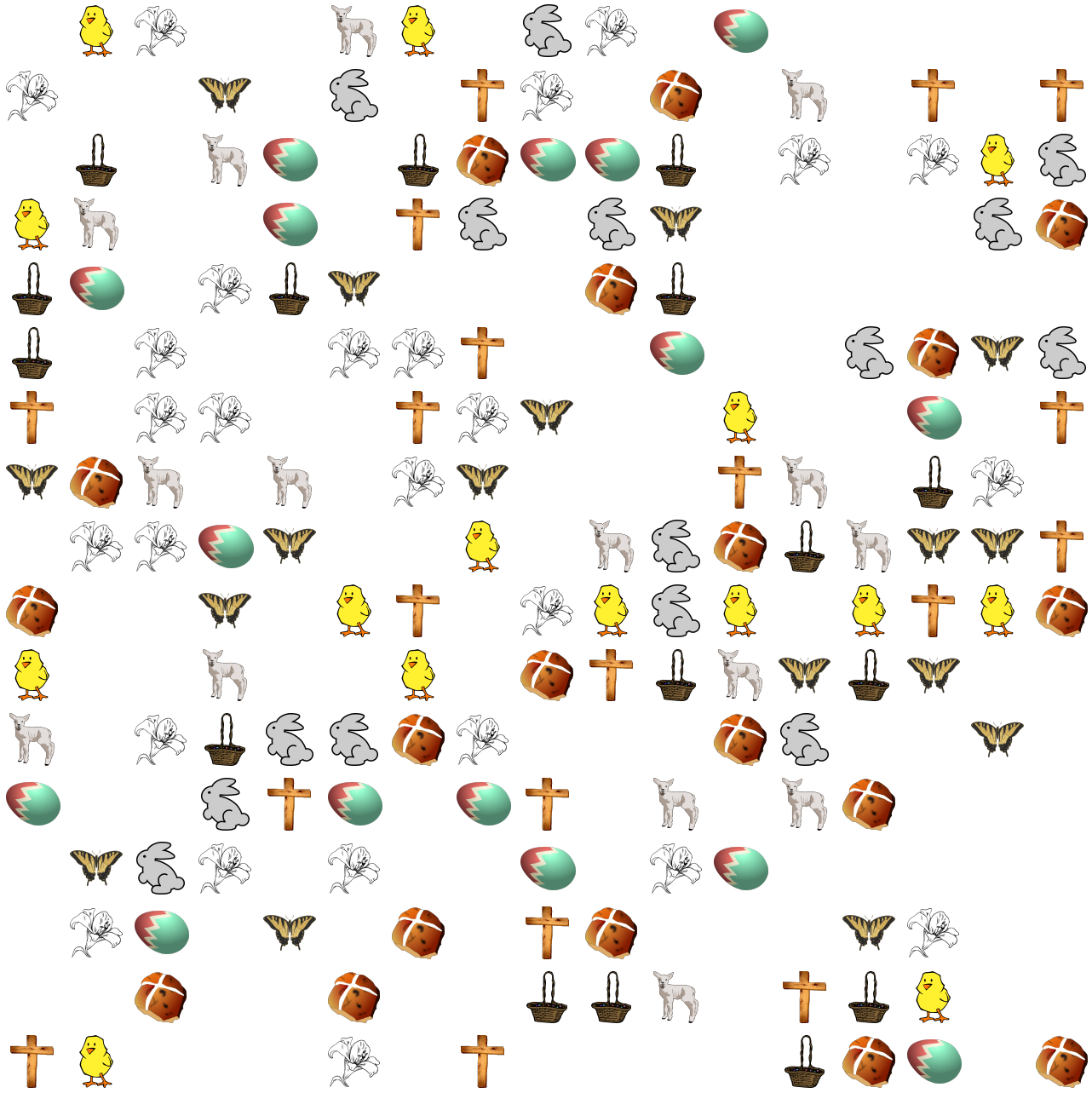

Count how many of each item.

	Lilies		Lambs		Bunnies
	Hot Cross Buns		Baskets		Chicks
	Old Rugged Crosses		Easter Eggs		Butterflies

Happy Easter from Math-Drills.com!

Easter Super Scatter (C) Answers

Name: _____ Date: _____

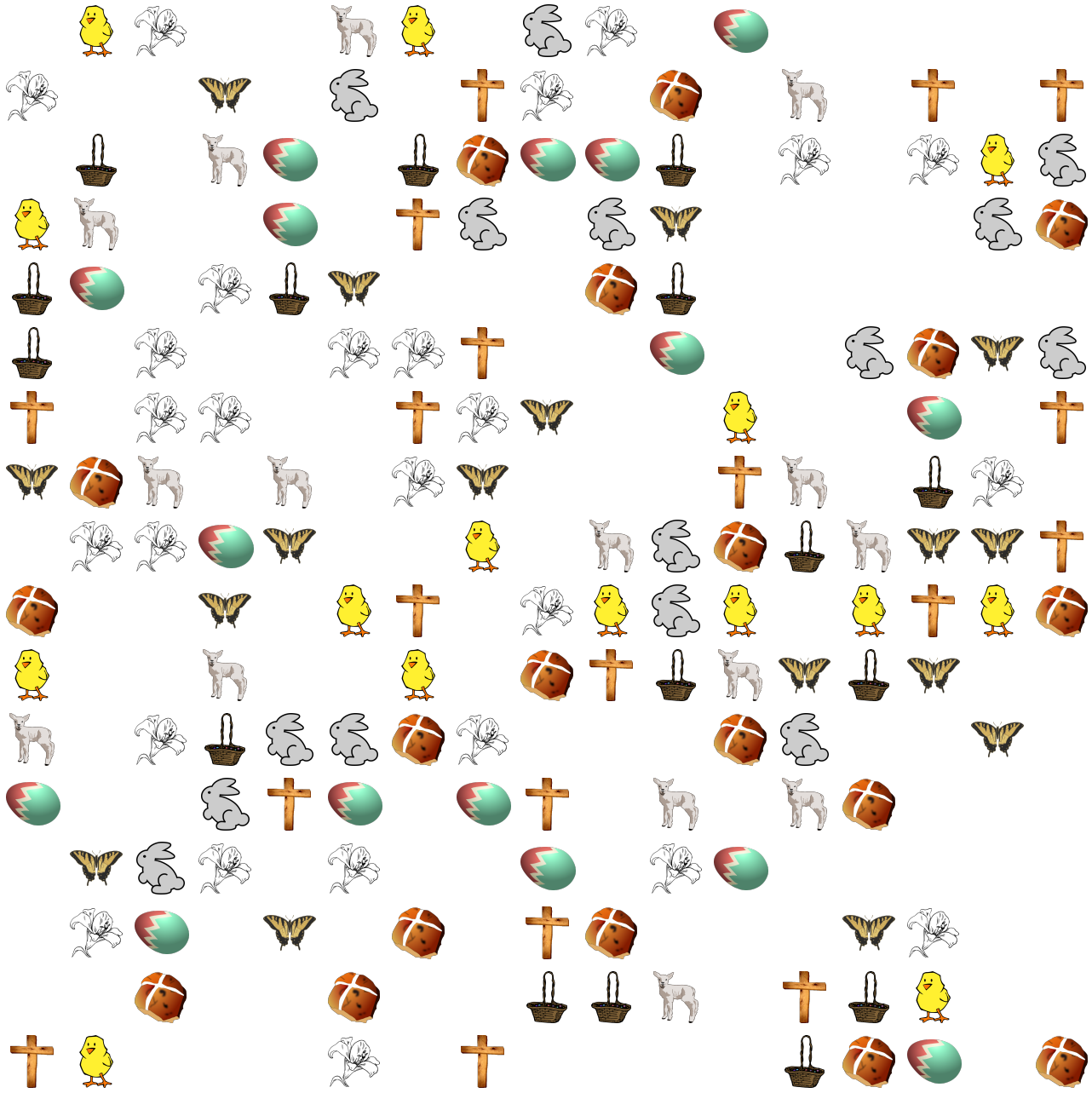

Count how many of each item.

26	Lilies	15	Lambs	15	Bunnies
19	Hot Cross Buns	16	Baskets	15	Chicks
19	Old Rugged Crosses	16	Easter Eggs	17	Butterflies

Easter Super Scatter (D)

Name: _____ Date: _____

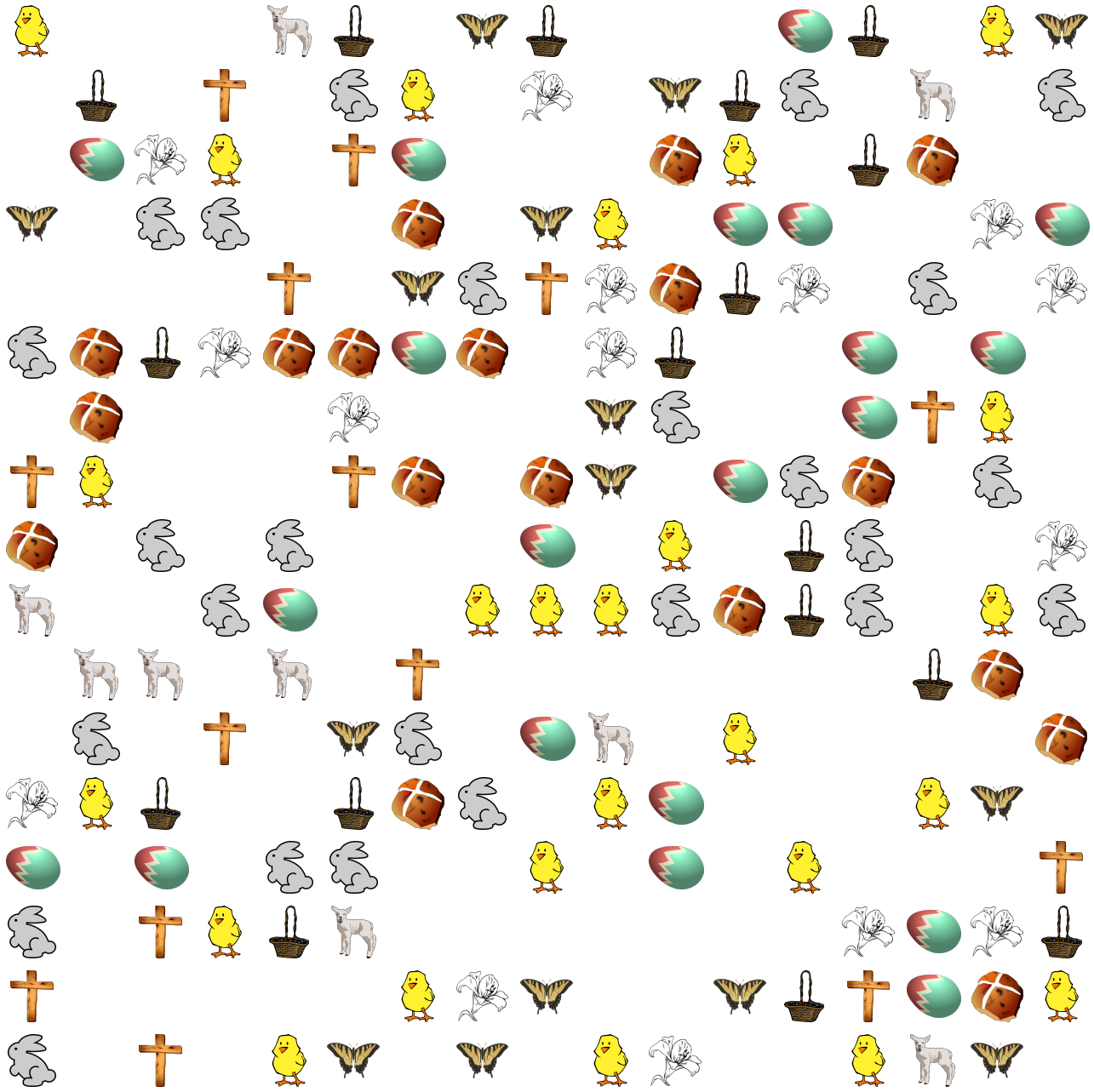

Count how many of each item.

	Lilies		Lambs		Bunnies
	Hot Cross Buns		Baskets		Chicks
	Old Rugged Crosses		Easter Eggs		Butterflies

Easter Super Scatter (D) Answers

Name: _____ Date: _____

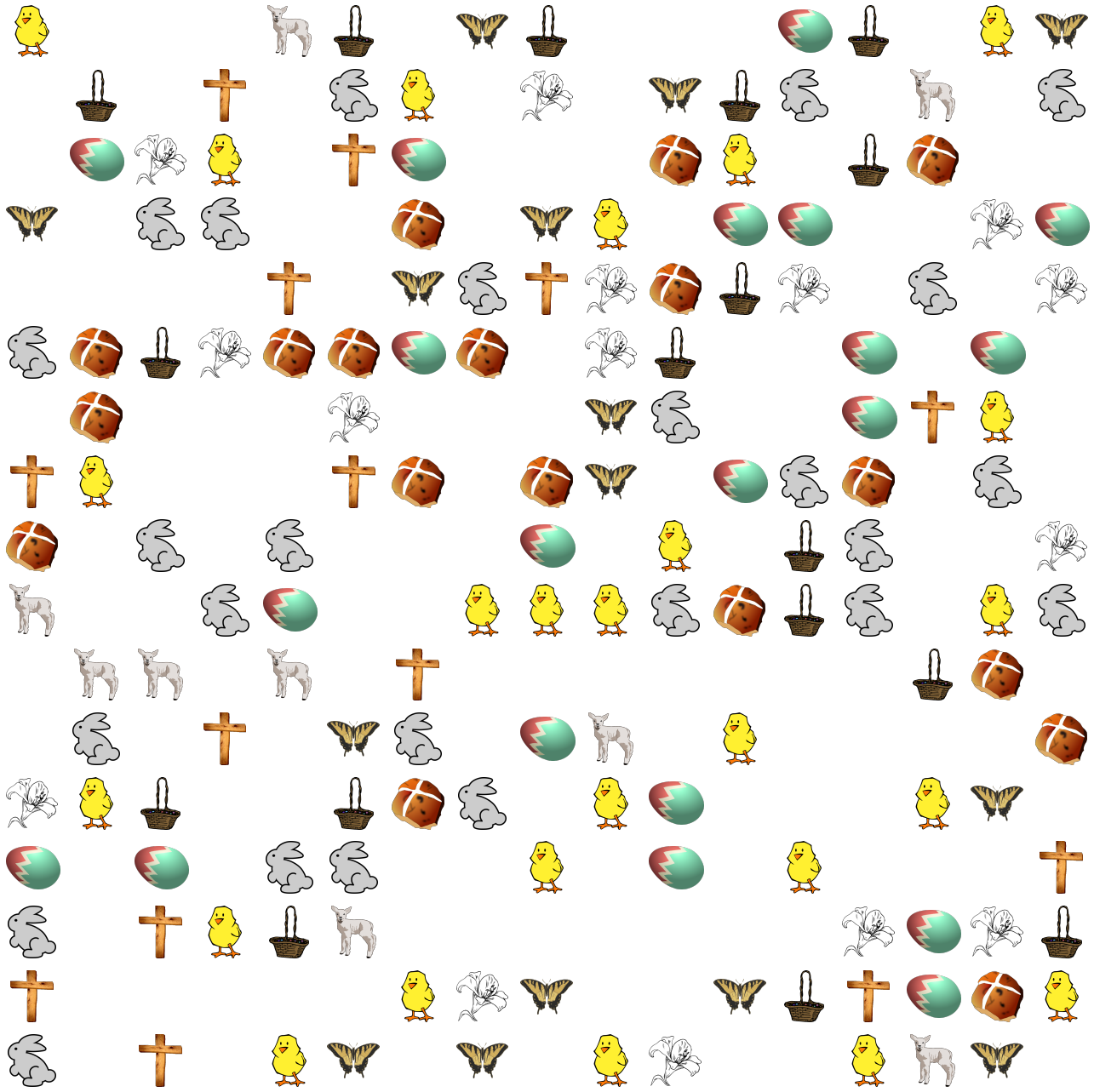

Count how many of each item.

15	Lilies	9	Lambs	25	Bunnies
18	Hot Cross Buns	17	Baskets	25	Chicks
14	Old Rugged Crosses	20	Easter Eggs	15	Butterflies

Easter Super Scatter (E)

Name: _____ Date: _____

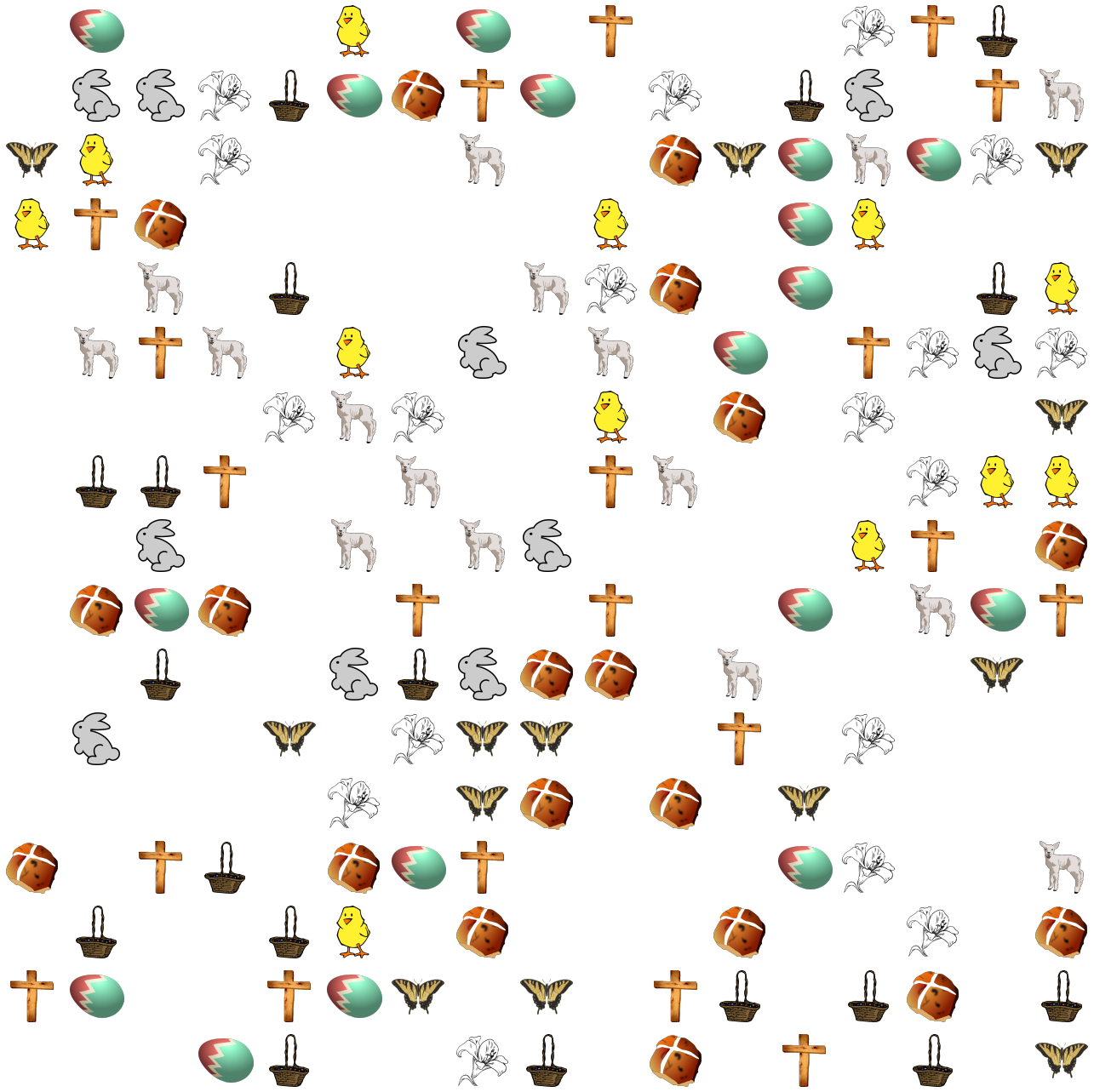

Count how many of each item.

	Lilies		Lambs		Bunnies
	Hot Cross Buns		Baskets		Chicks
	Old Rugged Crosses		Easter Eggs		Butterflies

Easter Super Scatter (E) Answers

Name: _____ Date: _____

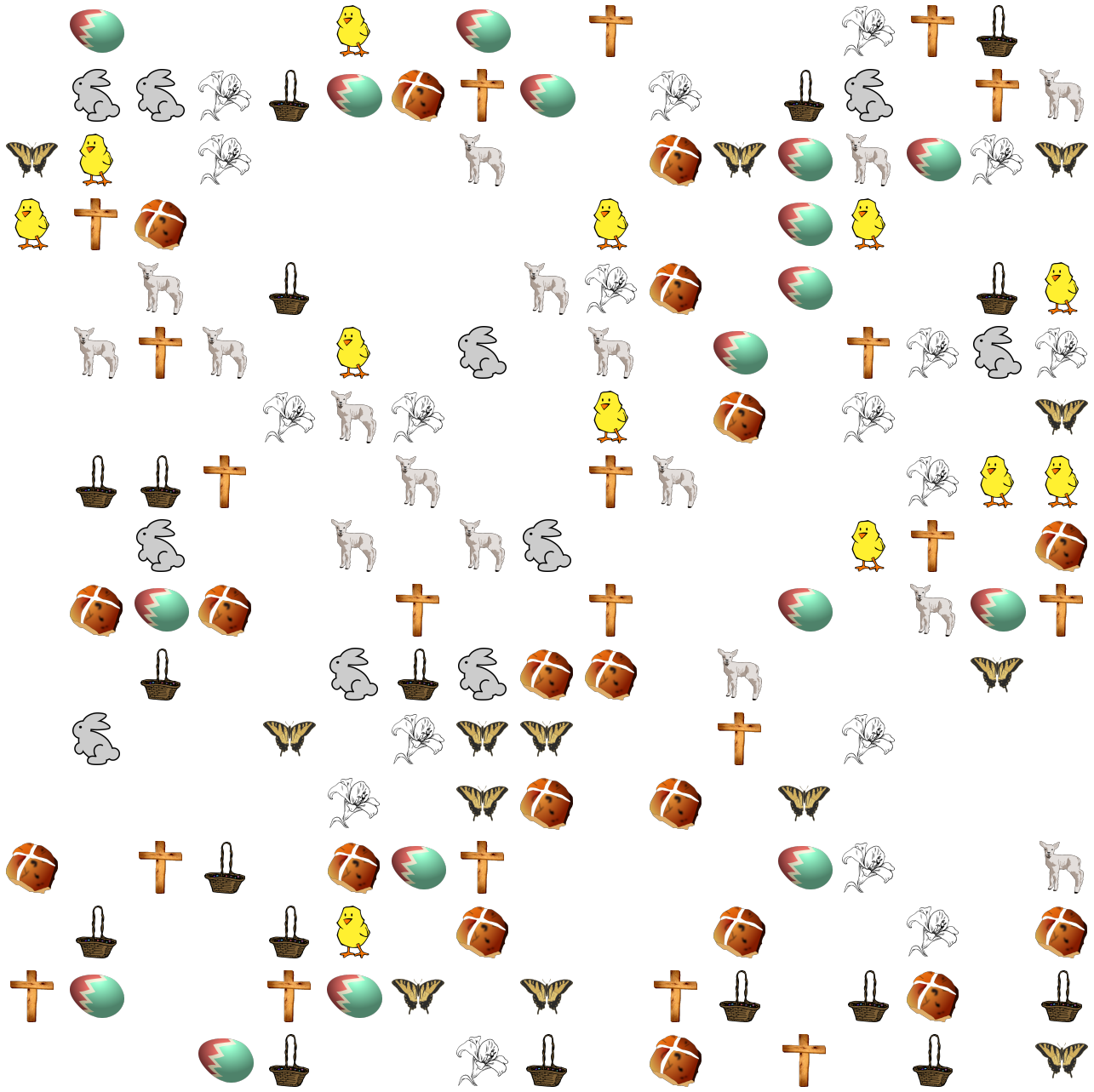

Count how many of each item.

18	Lilies	16	Lambs	10	Bunnies
19	Hot Cross Buns	18	Baskets	12	Chicks
20	Old Rugged Crosses	17	Easter Eggs	13	Butterflies

Easter Super Scatter (F)

Name: _____ Date: _____

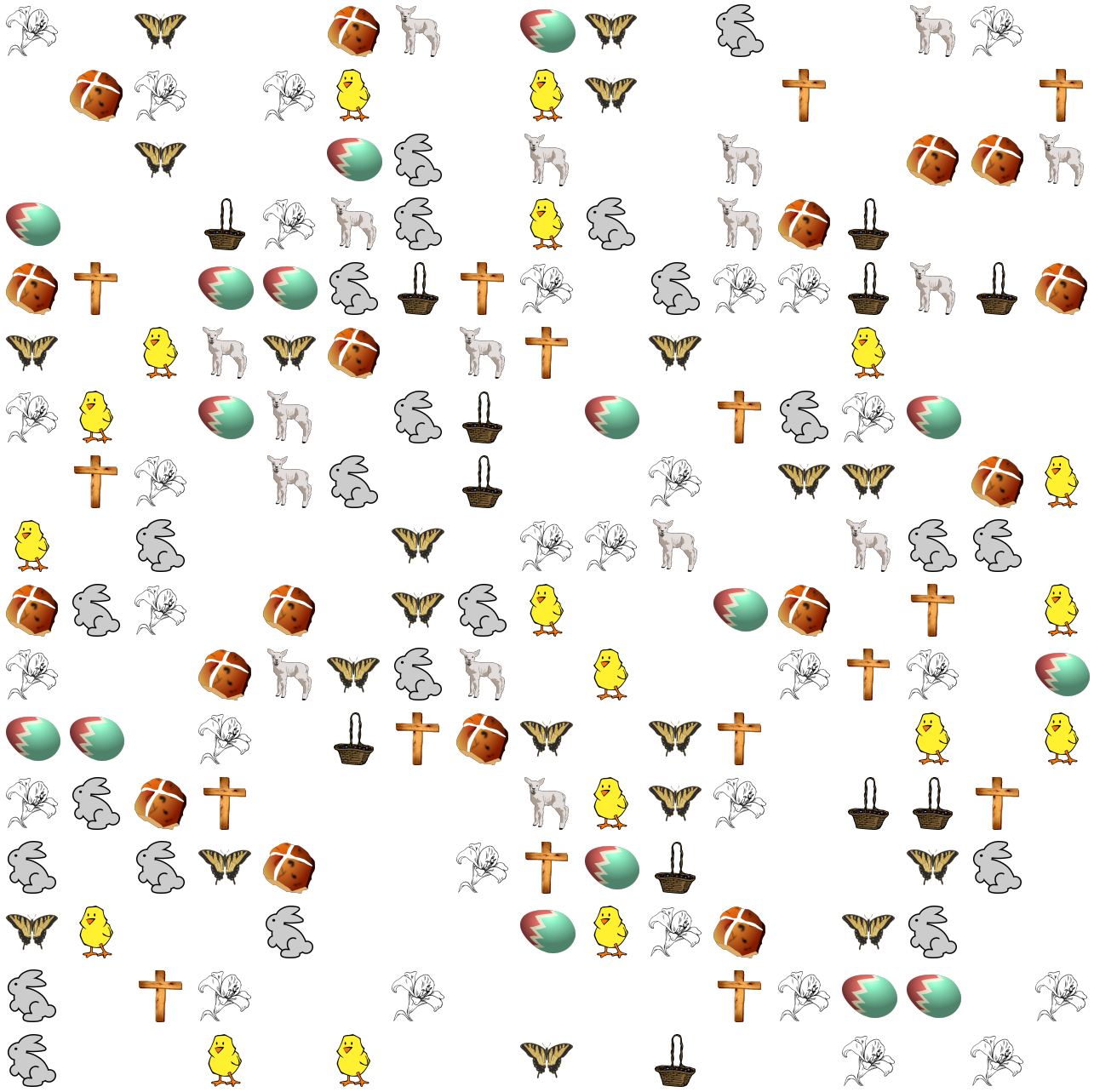

Count how many of each item.

	Lilies		Lambs		Bunnies
	Hot Cross Buns		Baskets		Chicks
	Old Rugged Crosses		Easter Eggs		Butterflies

Easter Super Scatter (F) Answers

Name: _____ Date: _____

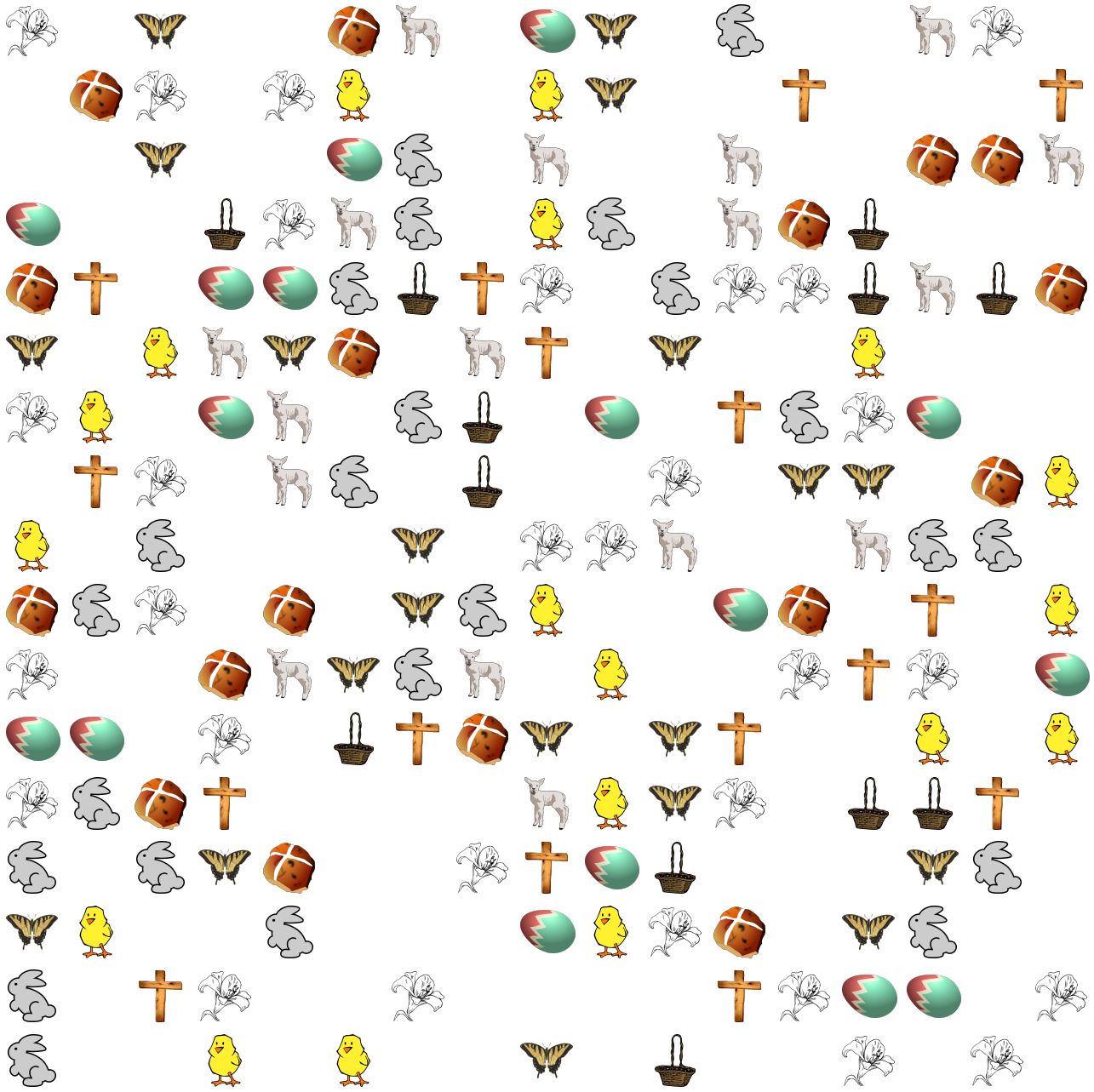

Count how many of each item.

29	Lilies	17	Lambs	23	Bunnies
17	Hot Cross Buns	12	Baskets	18	Chicks
16	Old Rugged Crosses	16	Easter Eggs	20	Butterflies

Easter Super Scatter (G)

Name: _____ Date: _____

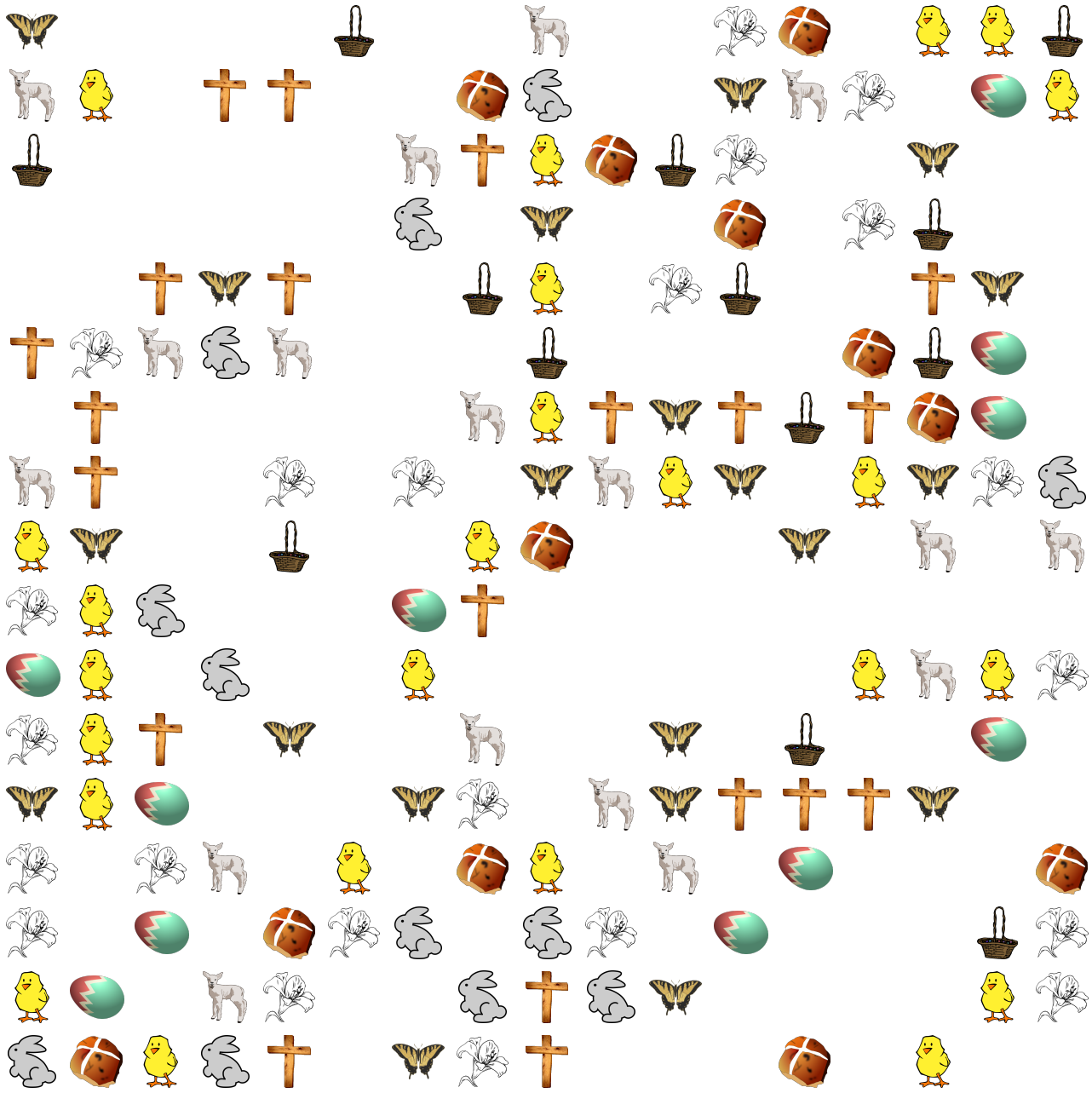

Count how many of each item.

	Lilies		Lambs		Bunnies
	Hot Cross Buns		Baskets		Chicks
	Old Rugged Crosses		Easter Eggs		Butterflies

Easter Super Scatter (G) Answers

Name: _____ Date: _____

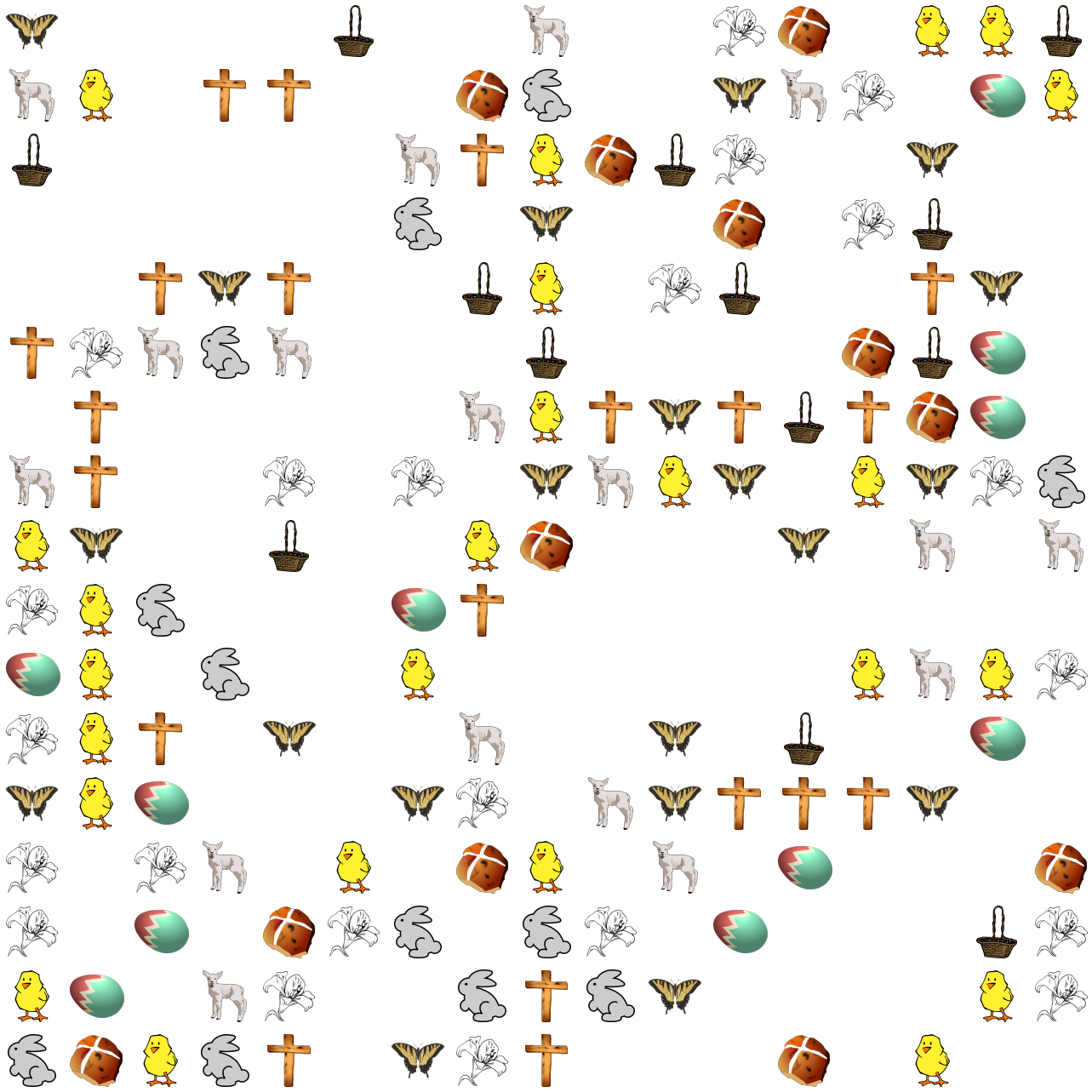

Count how many of each item.

22	Lilies	17	Lambs	12	Bunnies
12	Hot Cross Buns	13	Baskets	24	Chicks
20	Old Rugged Crosses	11	Easter Eggs	20	Butterflies

Easter Super Scatter (H)

Name: _____ Date: _____

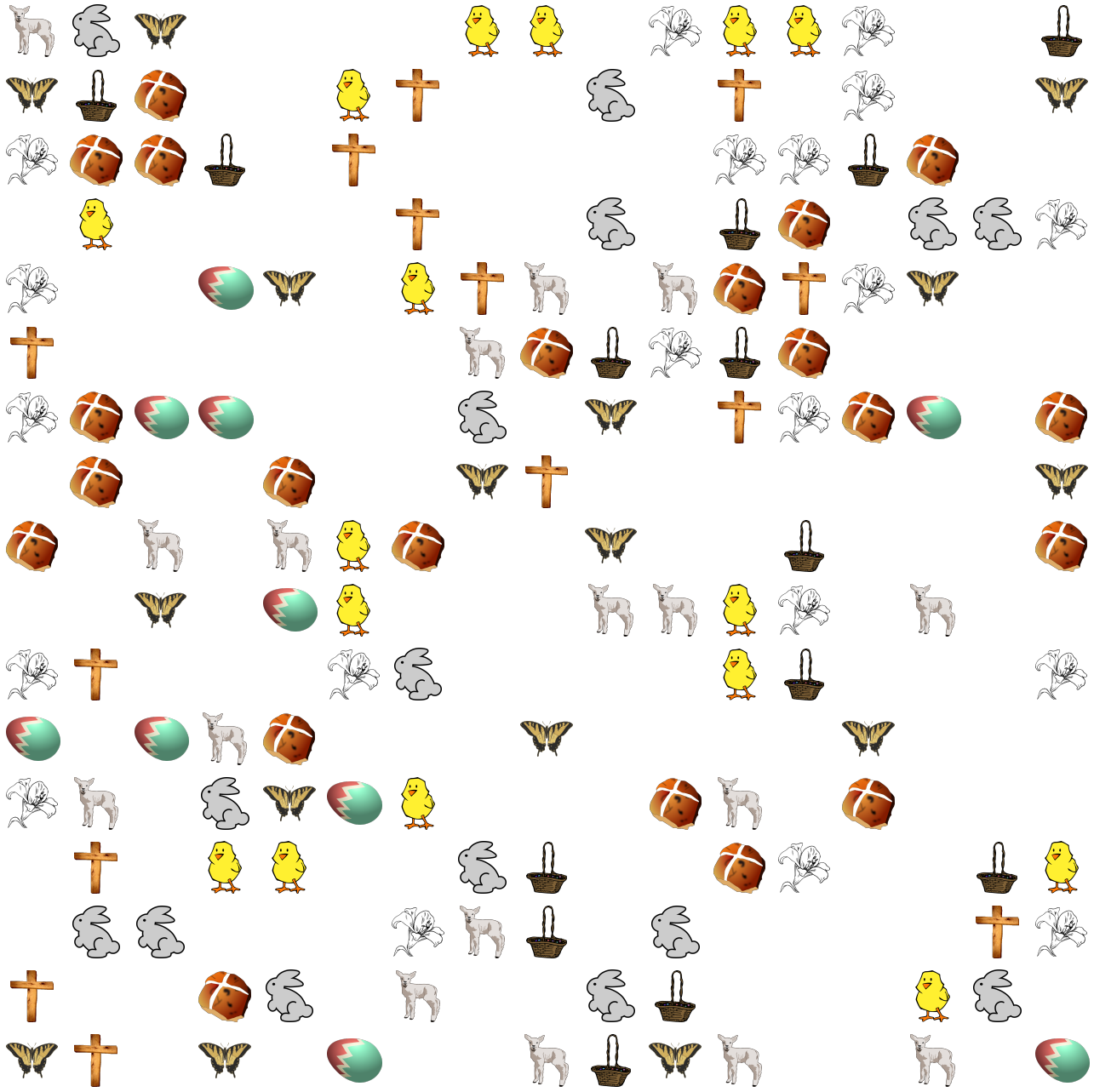

Count how many of each item.

	Lilies		Lambs		Bunnies
	Hot Cross Buns		Baskets		Chicks
	Old Rugged Crosses		Easter Eggs		Butterflies

Easter Super Scatter (H) Answers

Name: _____ Date: _____

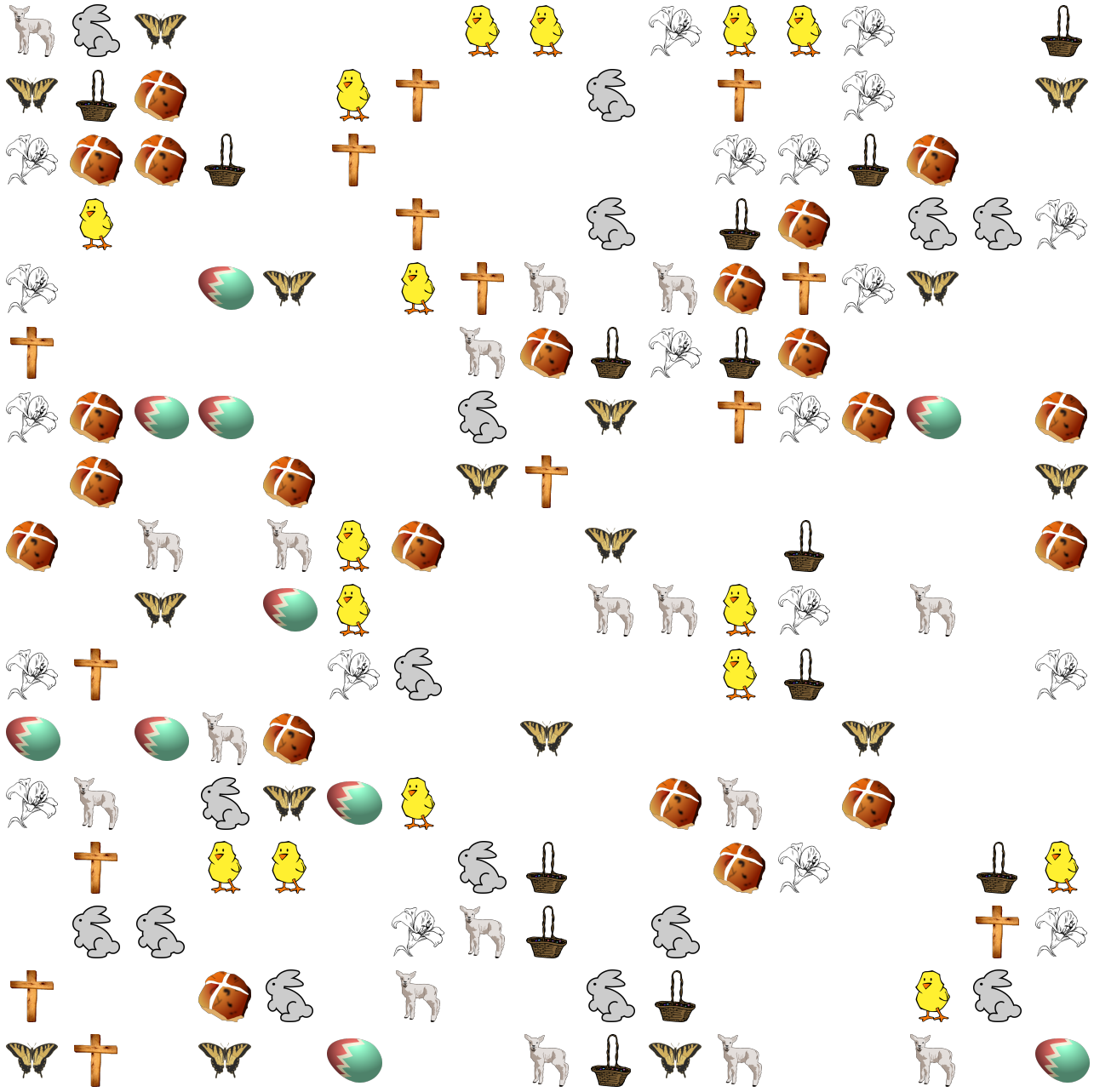

Count how many of each item.

20	Lilies	17	Lambs	15	Bunnies
21	Hot Cross Buns	14	Baskets	16	Chicks
14	Old Rugged Crosses	10	Easter Eggs	16	Butterflies

Easter Super Scatter (I)

Name: _____ Date: _____

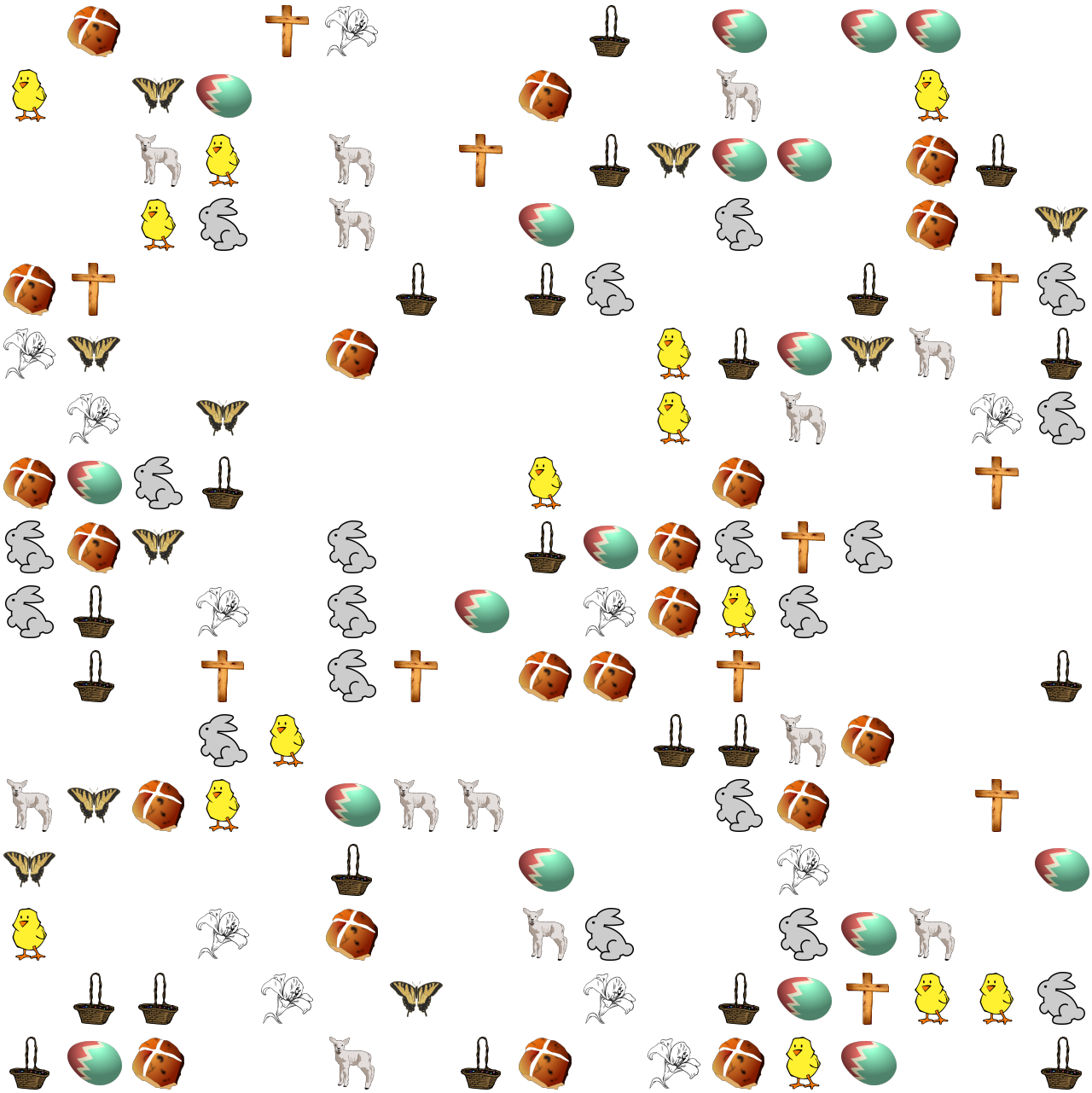

Count how many of each item.

	Lilies		Lambs		Bunnies
	Hot Cross Buns		Baskets		Chicks
	Old Rugged Crosses		Easter Eggs		Butterflies

Happy Easter from Math-Drills.com!

Easter Super Scatter (I) Answers

Name: _____ Date: _____

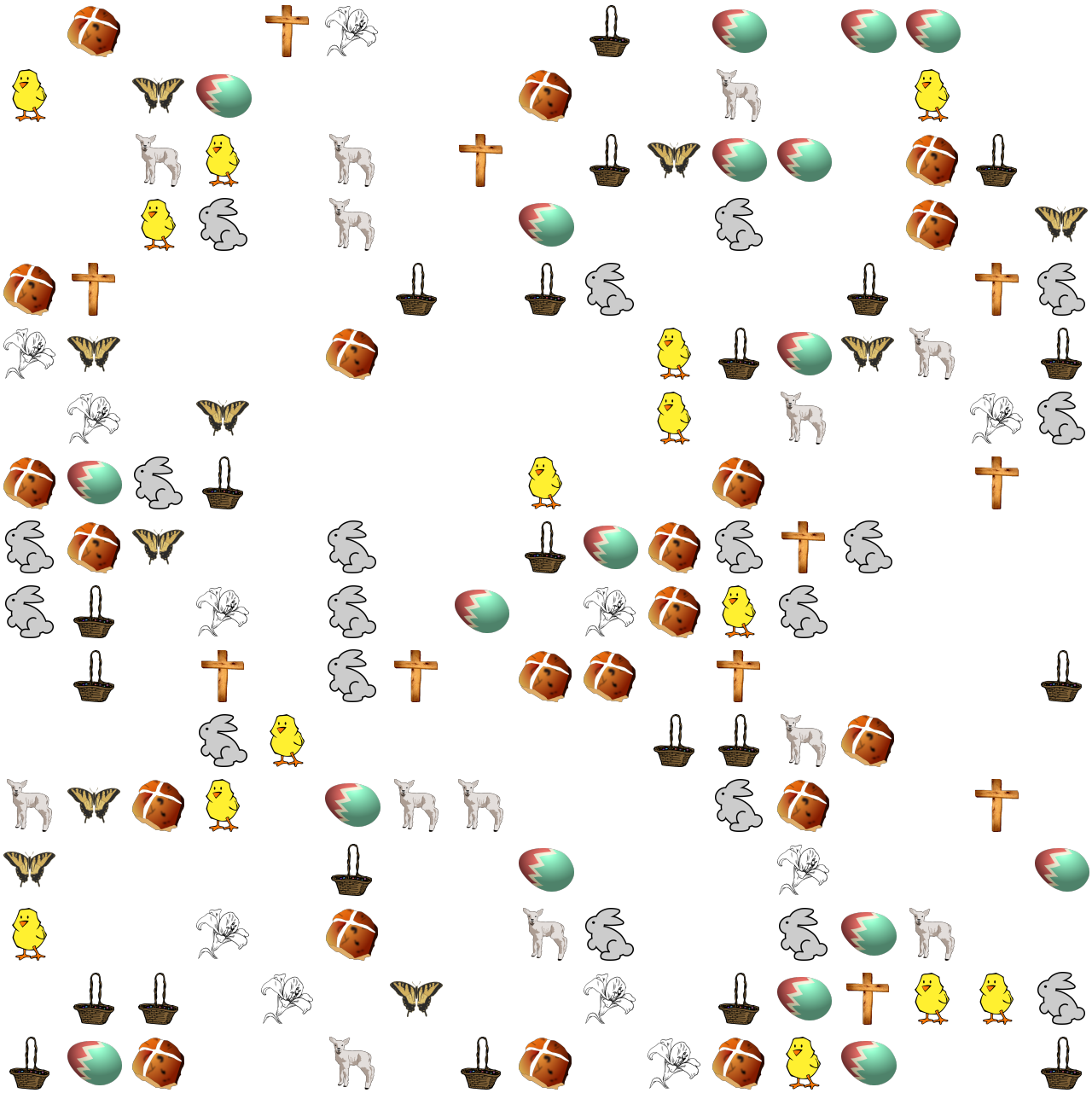

Count how many of each item.

11	Lilies	13	Lambs	19	Bunnies
20	Hot Cross Buns	22	Baskets	14	Chicks
11	Old Rugged Crosses	18	Easter Eggs	10	Butterflies

Happy Easter from Math-Drills.com!

Easter Super Scatter (J)

Name: _____ Date: _____

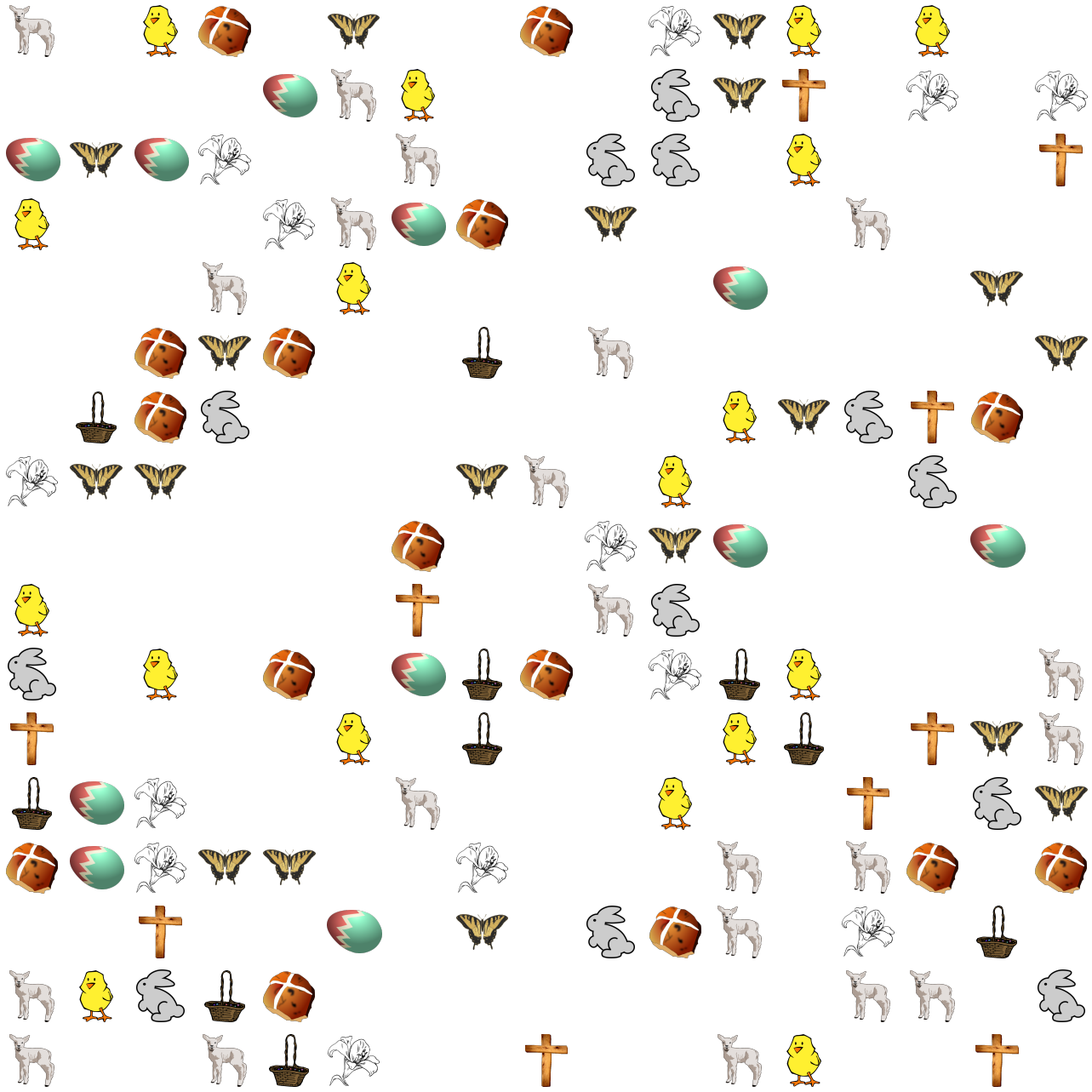

Count how many of each item.

	Lilies		Lambs		Bunnies
	Hot Cross Buns		Baskets		Chicks
	Old Rugged Crosses		Easter Eggs		Butterflies

Easter Super Scatter (J) Answers

Name: _____ Date: _____

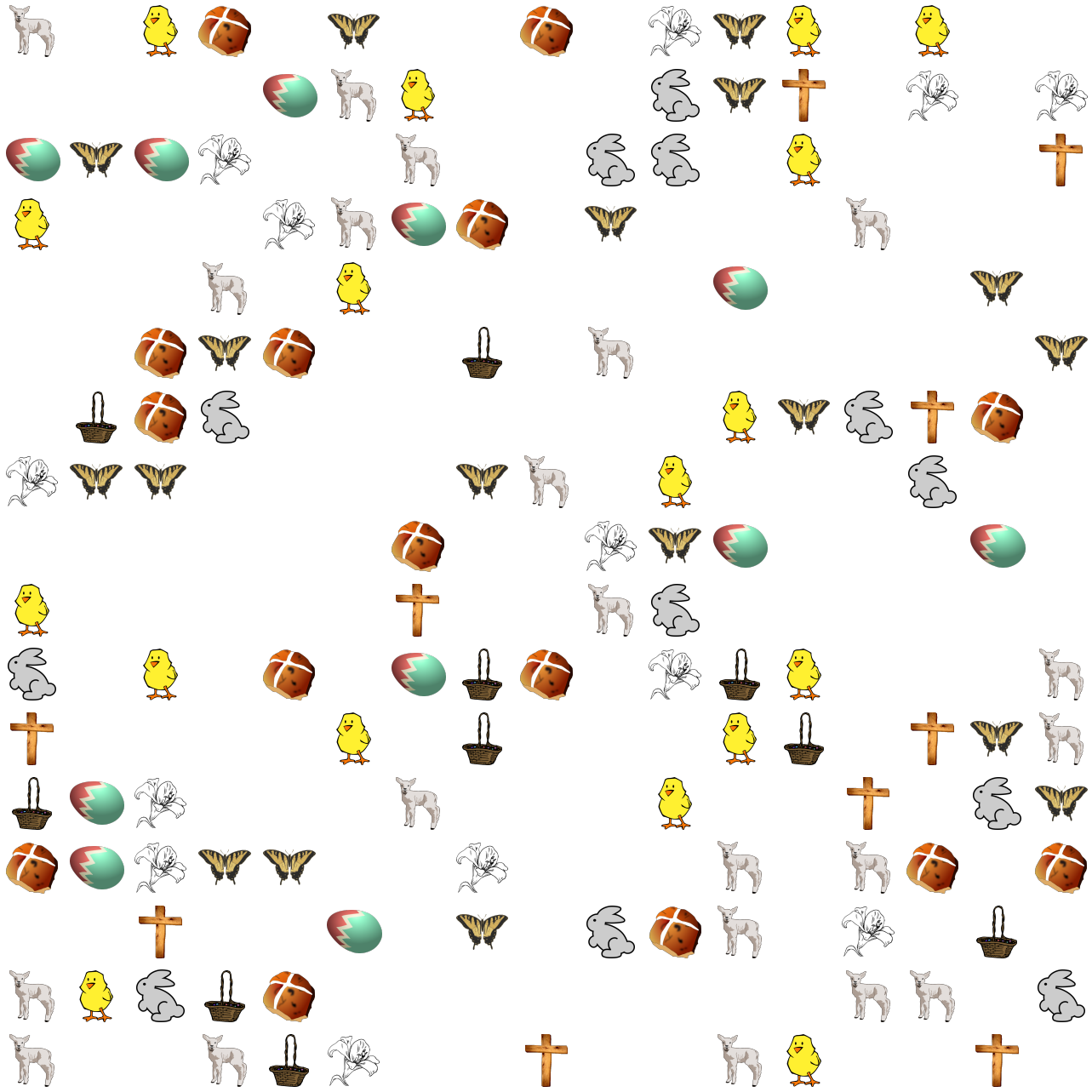

Count how many of each item.

13	Lilies	21	Lambs	12	Bunnies
15	Hot Cross Buns	10	Baskets	17	Chicks
10	Old Rugged Crosses	11	Easter Eggs	18	Butterflies