Counting Christmas Objects (A)

Name: _____ Date: _____

Count how many objects there are in each group.

1.

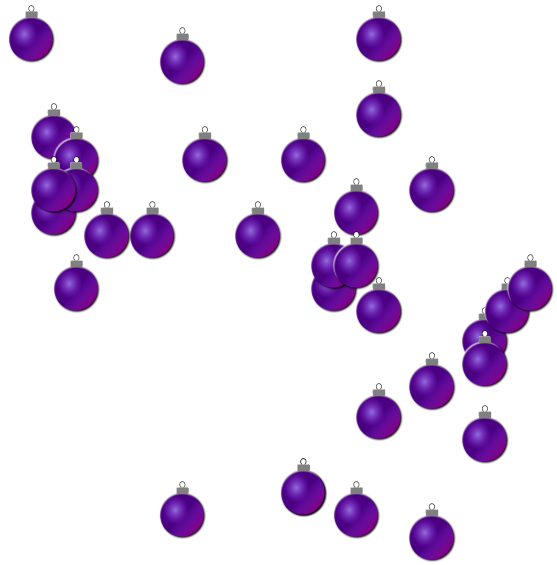

There are _____ baubles in the group below.

2.

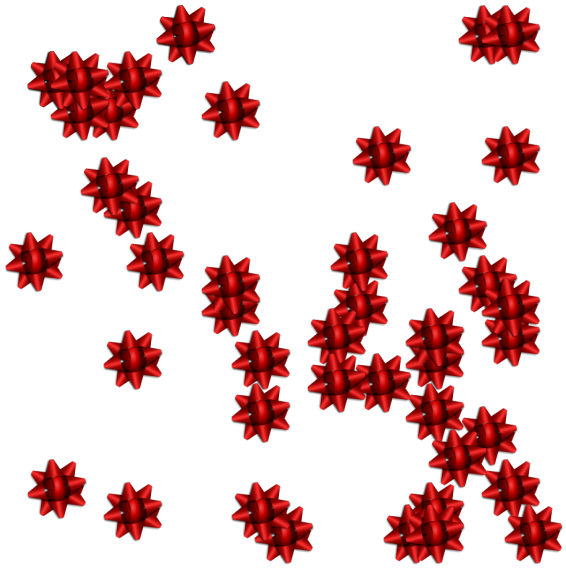

There are _____ bows in the group below.

3.

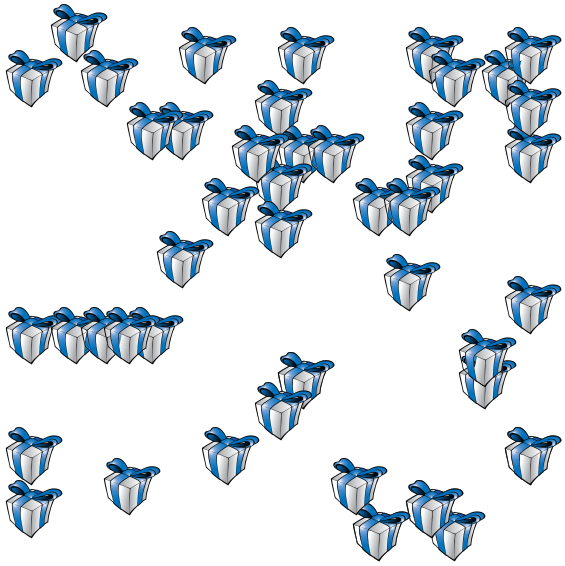

There are _____ presents in the group below.

4.

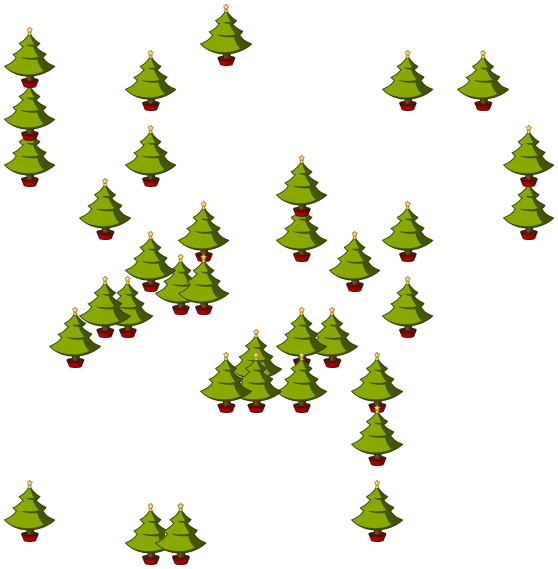

There are _____ Christmas trees in the group below.

Counting Christmas Objects (A) Answers

Name: _____ Date: _____

Count how many objects there are in each group.

1.

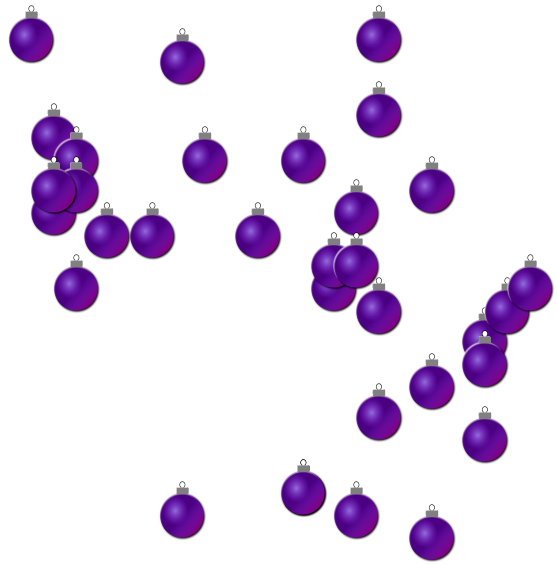

There are 32 baubles in the group below.

2.

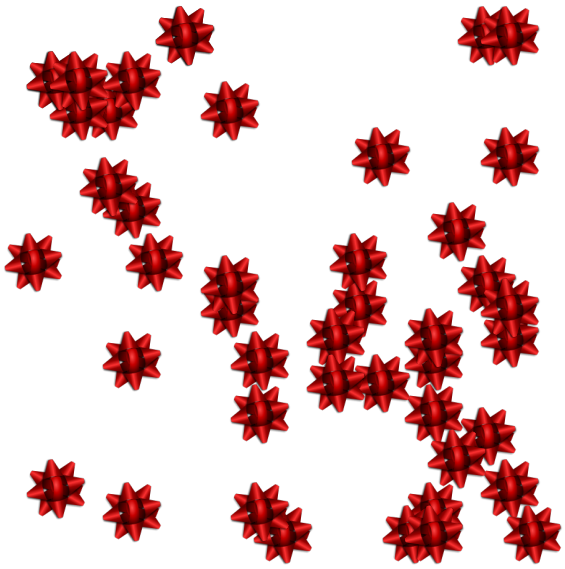

There are 43 bows in the group below.

3.

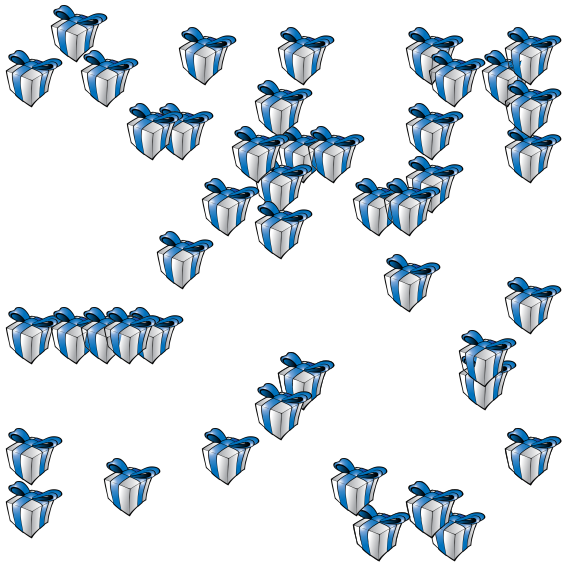

There are 45 presents in the group below.

4.

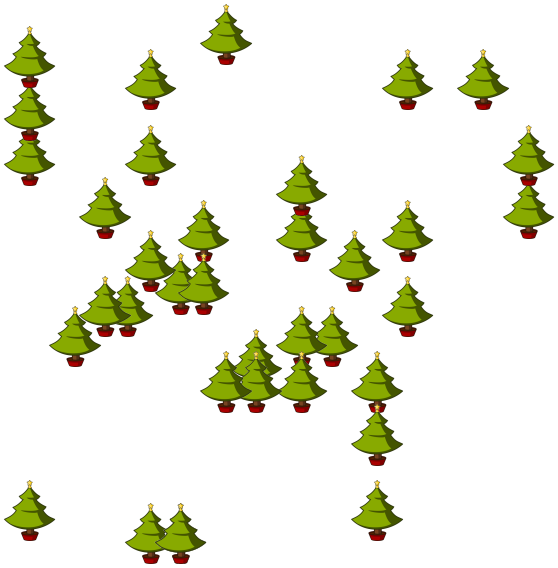

There are 35 Christmas trees in the group below.

Counting Christmas Objects (B)

Name: _____ Date: _____

Count how many objects there are in each group.

1.

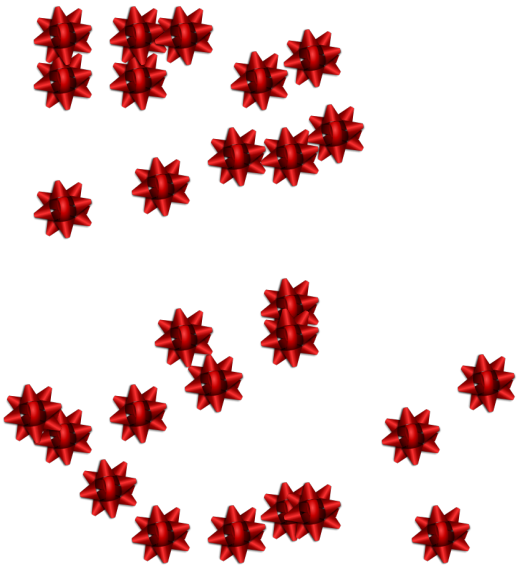

There are _____ bows in the group below.

2.

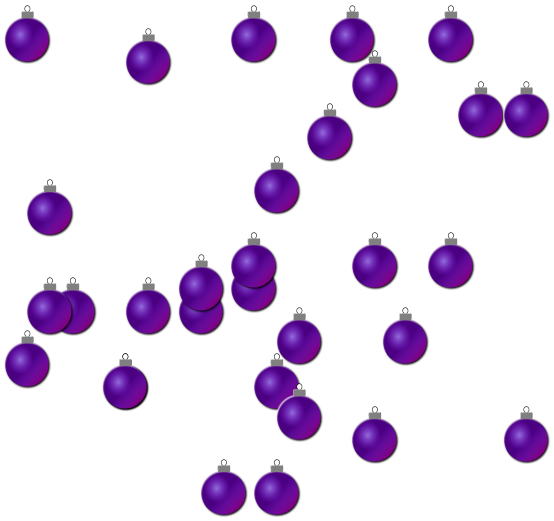

There are _____ baubles in the group below.

3.

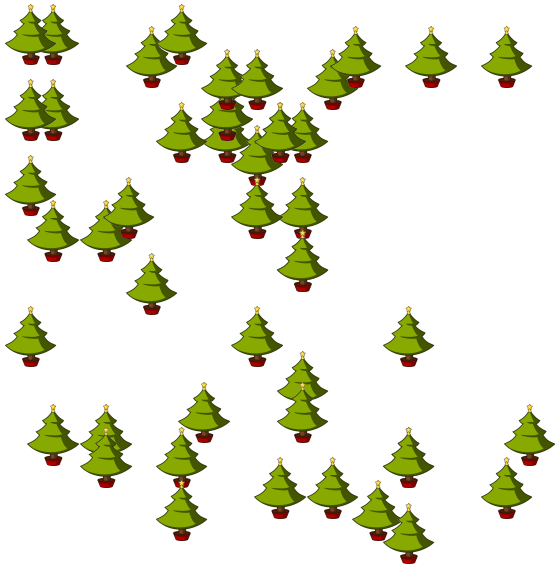

There are _____ Christmas trees in the group below.

4.

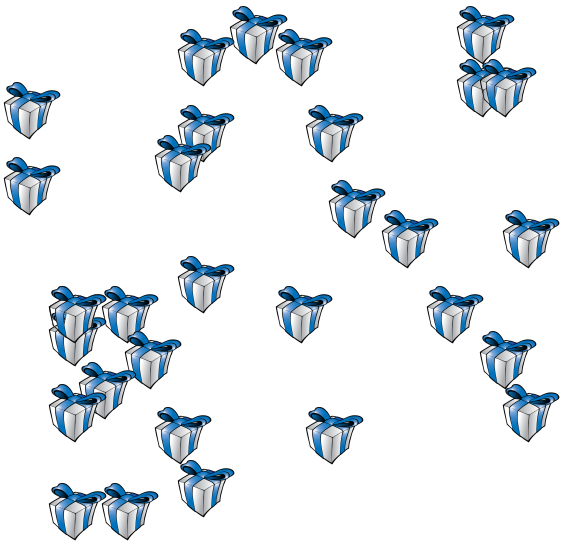

There are _____ presents in the group below.

Counting Christmas Objects (B) Answers

Name: _____ Date: _____

Count how many objects there are in each group.

1.

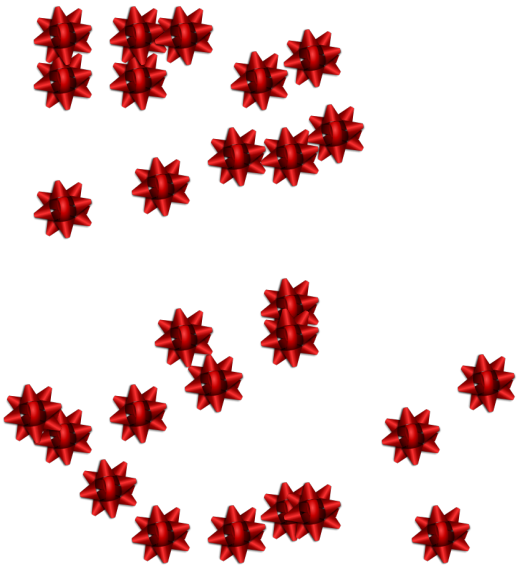

There are 27 bows in the group below.

2.

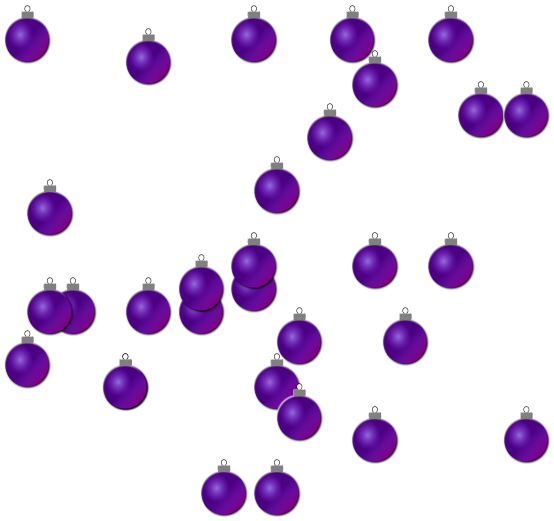

There are 30 baubles in the group below.

3.

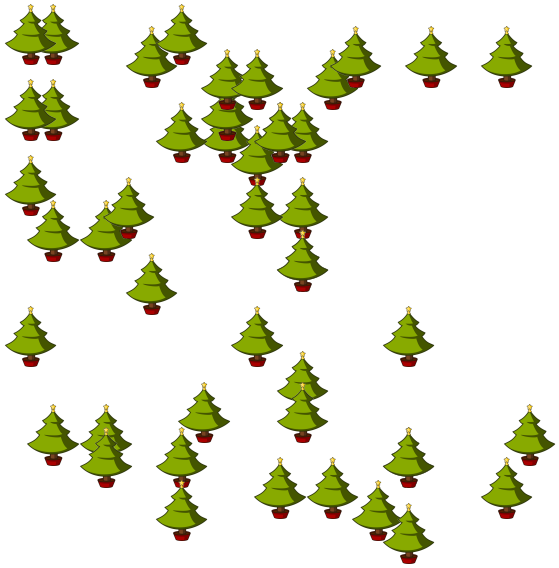

There are 44 Christmas trees in the group below.

4.

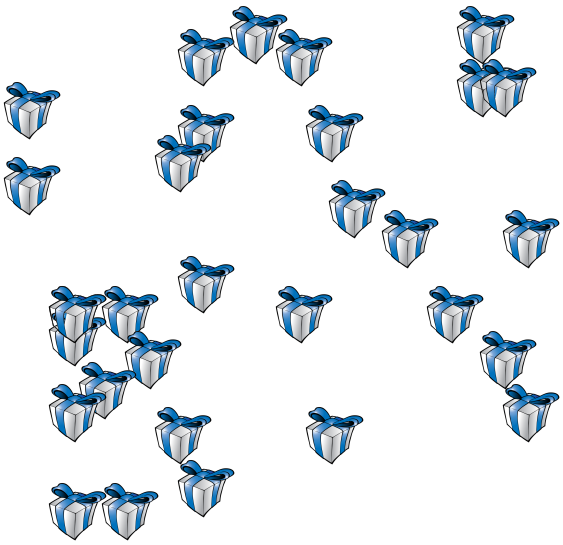

There are 30 presents in the group below.

Counting Christmas Objects (C)

Name: _____ Date: _____

Count how many objects there are in each group.

1.

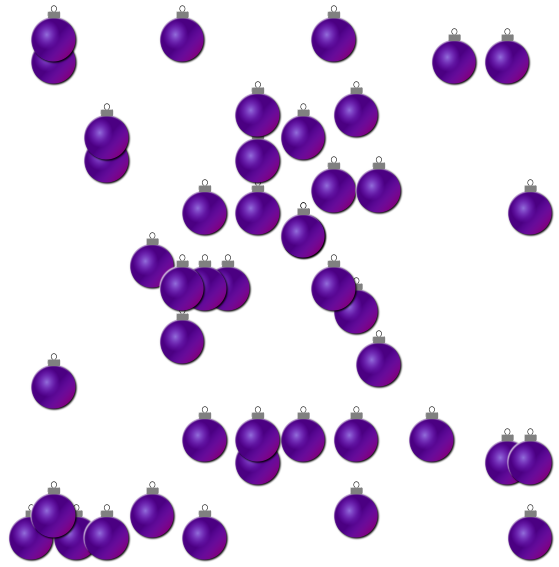

There are _____ baubles in the group below.

2.

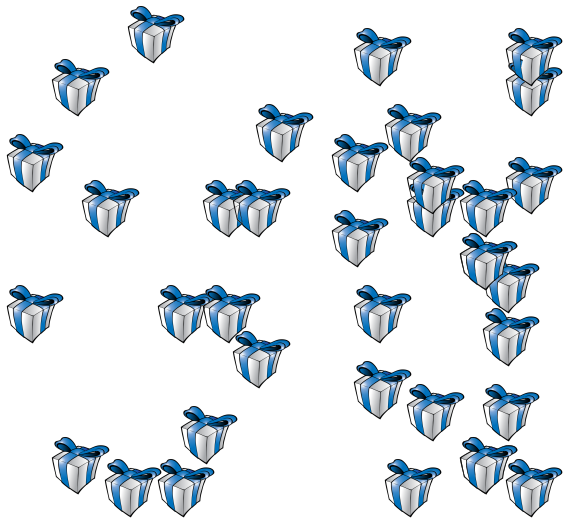

There are _____ presents in the group below.

3.

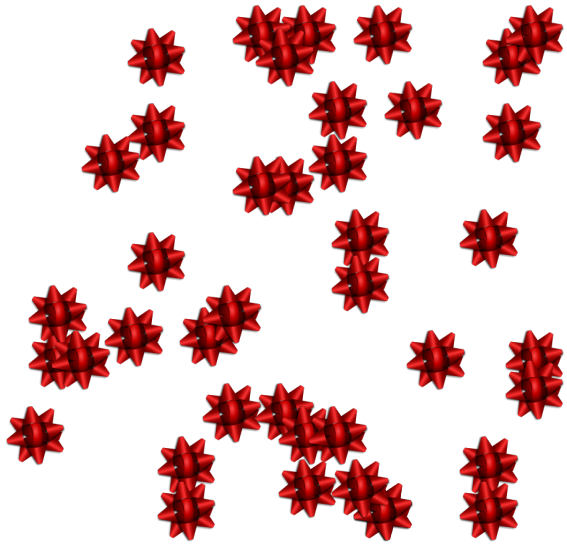

There are _____ bows in the group below.

4.

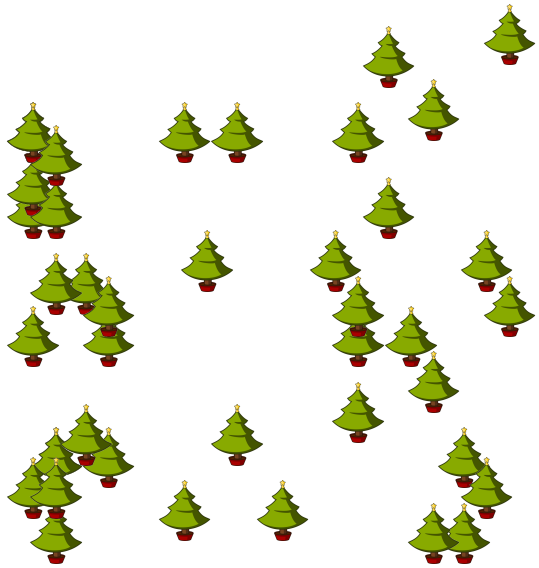

There are _____ Christmas trees in the group below.

Counting Christmas Objects (C) Answers

Name: _____ Date: _____

Count how many objects there are in each group.

1.

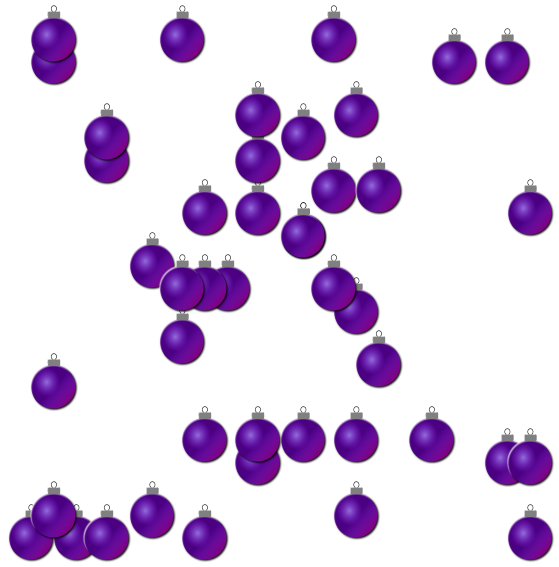

There are 43 baubles in the group below.

2.

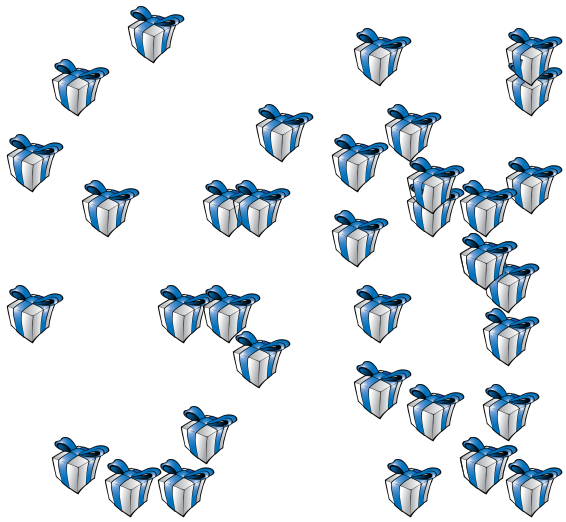

There are 35 presents in the group below.

3.

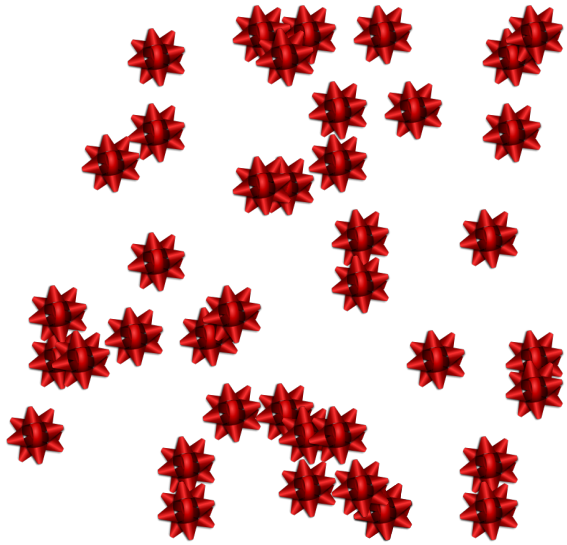

There are 40 bows in the group below.

4.

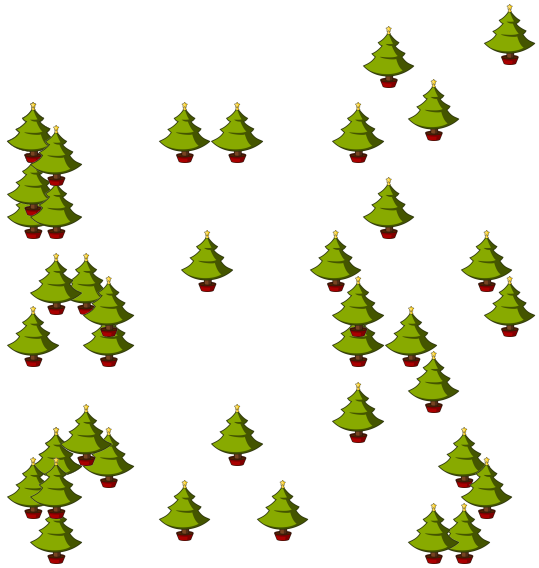

There are 39 Christmas trees in the group below.

Counting Christmas Objects (D)

Name: _____ Date: _____

Count how many objects there are in each group.

1.

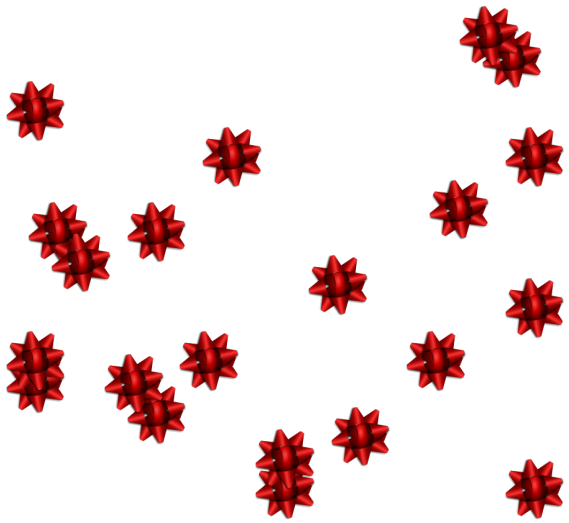

There are _____ bows in the group below.

2.

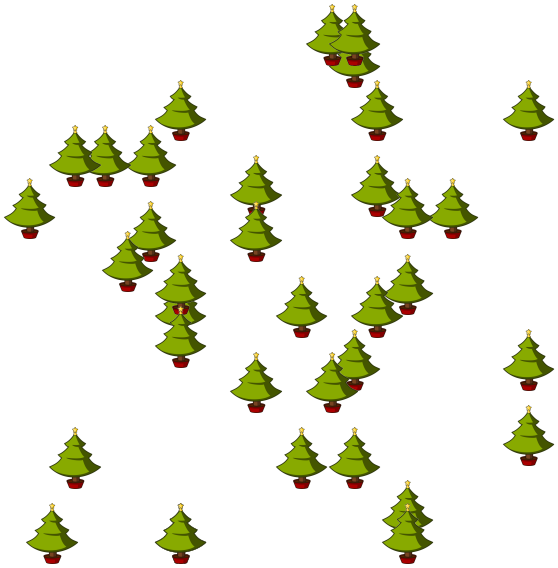

There are _____ Christmas trees in the group below.

3.

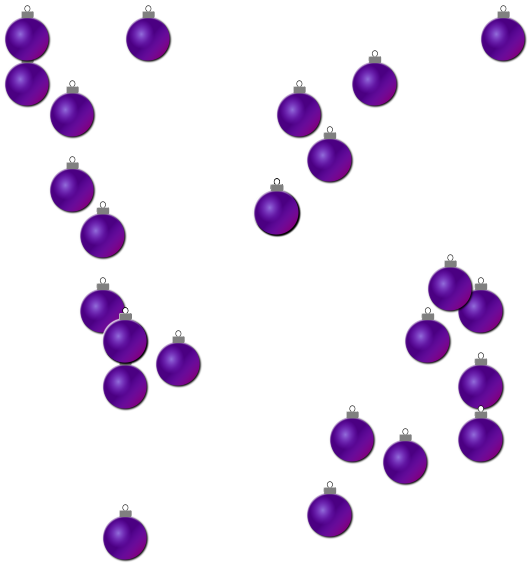

There are _____ baubles in the group below.

4.

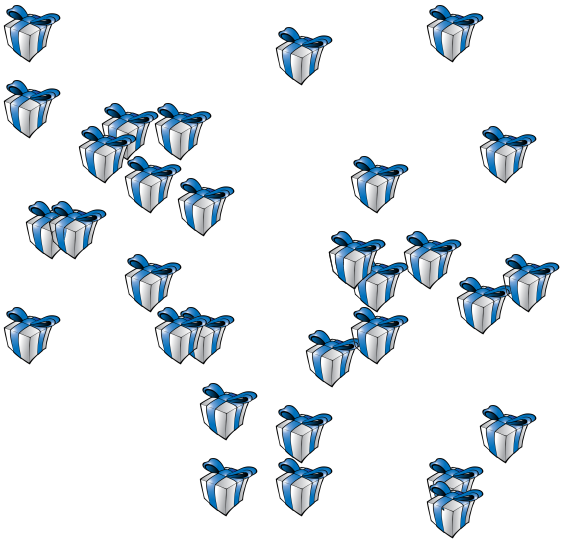

There are _____ presents in the group below.

Counting Christmas Objects (D) Answers

Name: _____ Date: _____

Count how many objects there are in each group.

1.

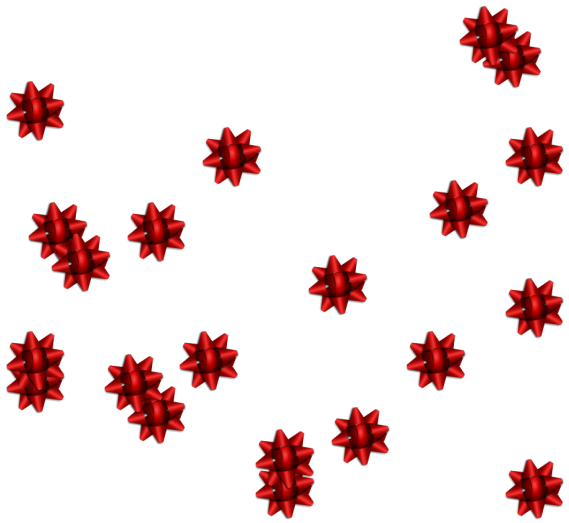

There are 21 bows in the group below.

2.

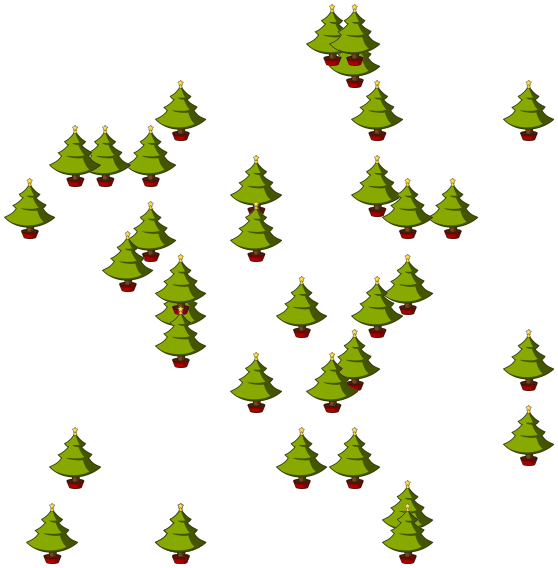

There are 35 Christmas trees in the group below.

3.

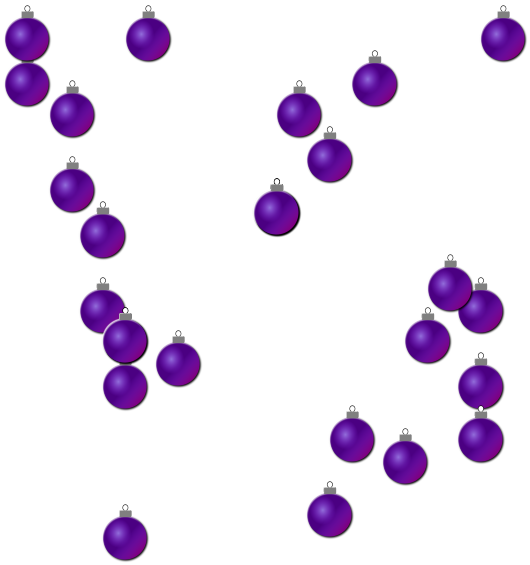

There are 24 baubles in the group below.

4.

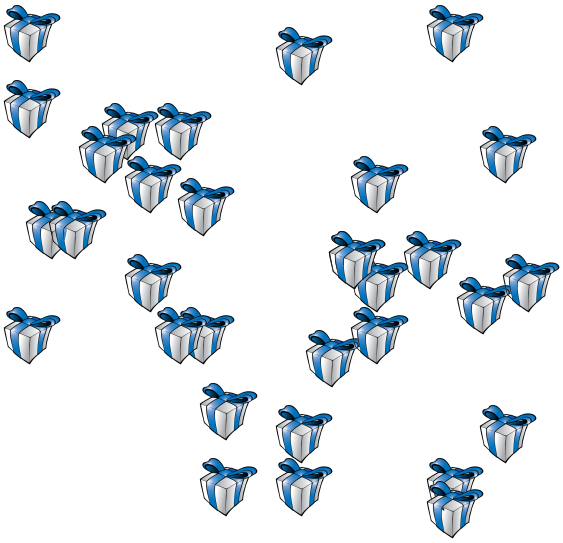

There are 31 presents in the group below.

Counting Christmas Objects (E)

Name: _____ Date: _____

Count how many objects there are in each group.

1.

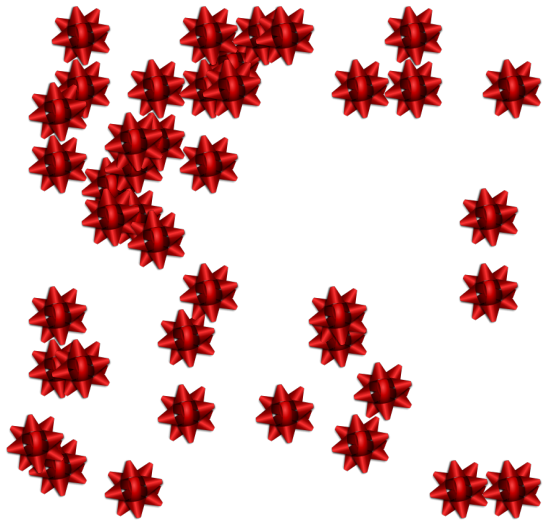

There are _____ bows in the group below.

2.

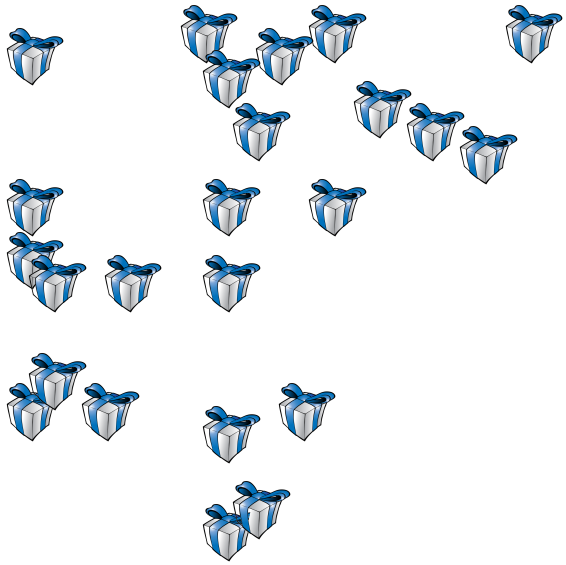

There are _____ presents in the group below.

3.

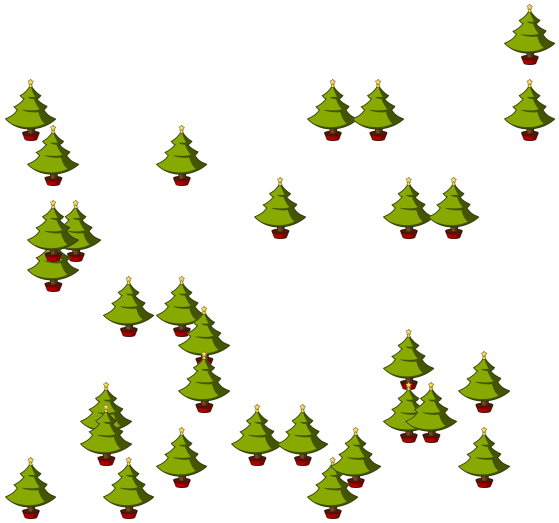

There are _____ Christmas trees in the group below.

4.

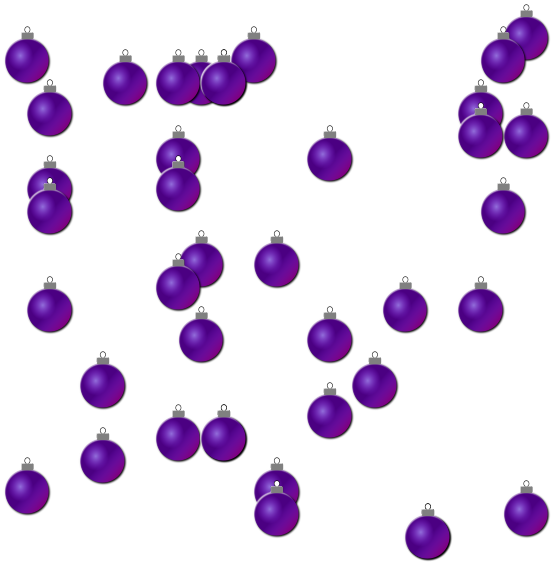

There are _____ baubles in the group below.

Counting Christmas Objects (E) Answers

Name: _____ Date: _____

Count how many objects there are in each group.

1.

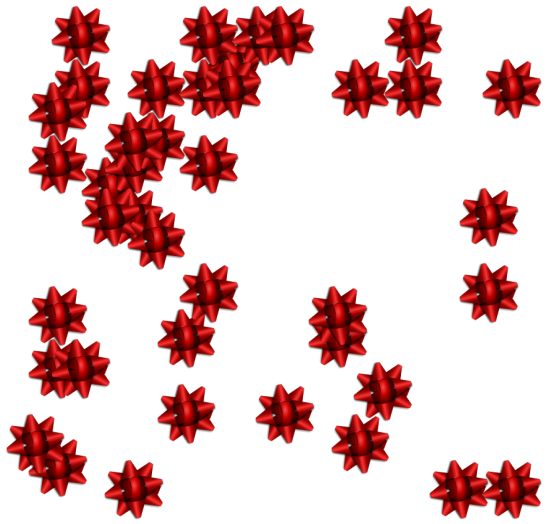

There are 41 bows in the group below.

2.

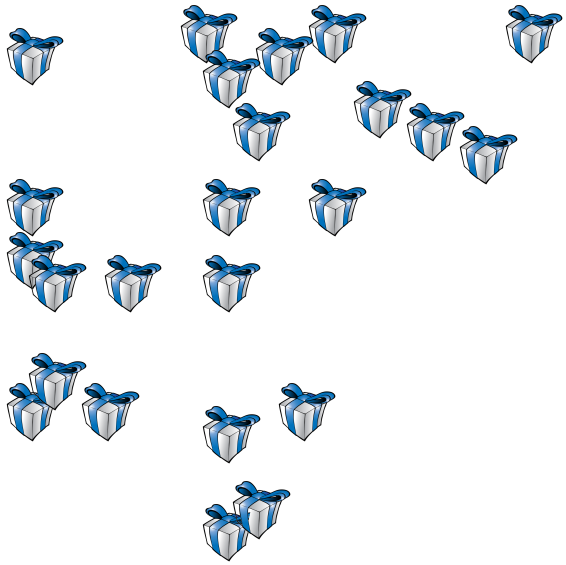

There are 24 presents in the group below.

3.

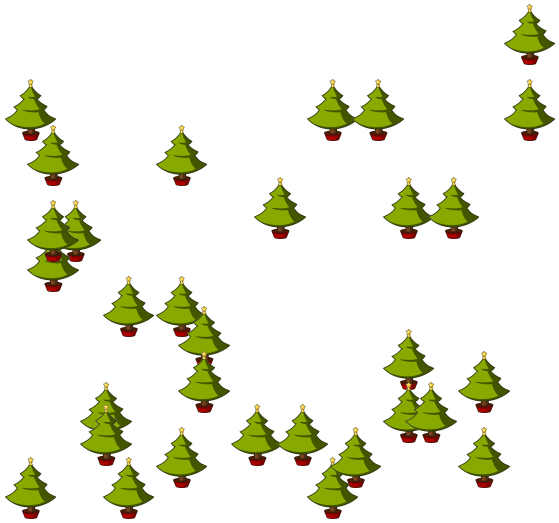

There are 31 Christmas trees in the group below.

4.

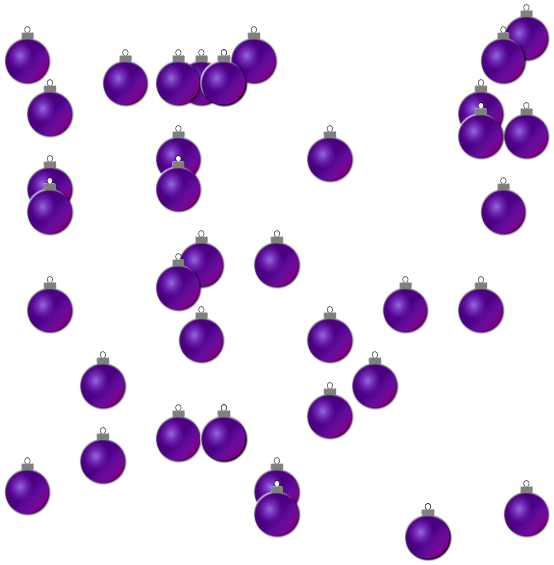

There are 37 baubles in the group below.

Counting Christmas Objects (F)

Name: _____ Date: _____

Count how many objects there are in each group.

1.

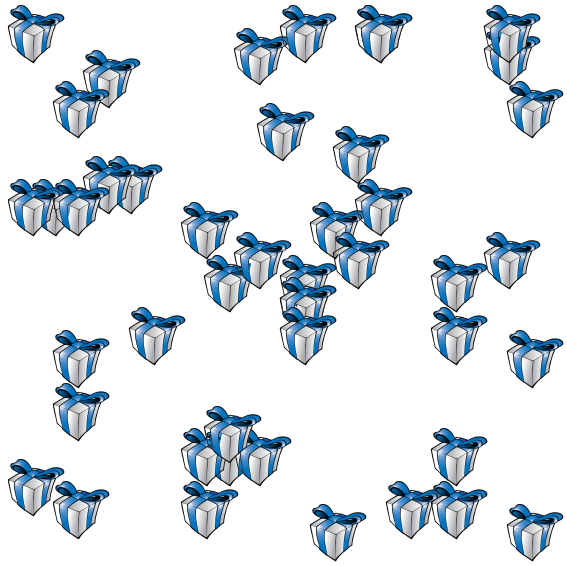

There are _____ presents in the group below.

2.

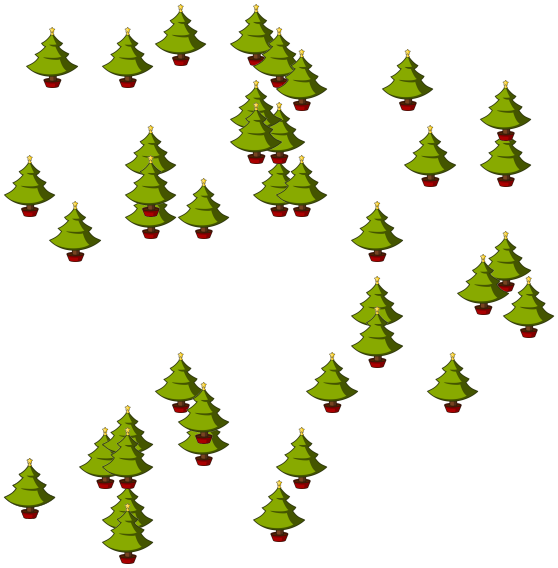

There are _____ Christmas trees in the group below.

3.

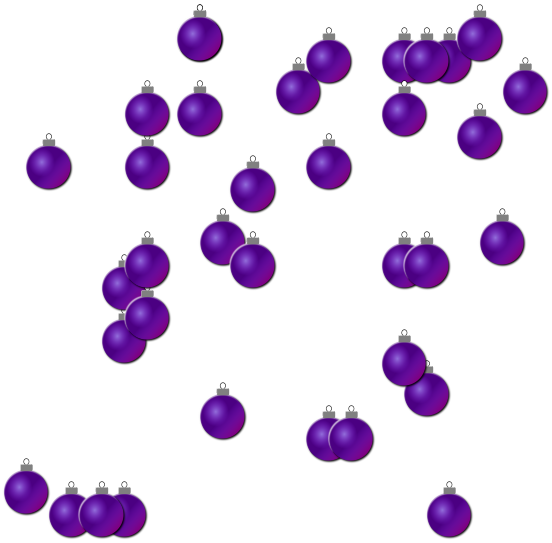

There are _____ baubles in the group below.

4.

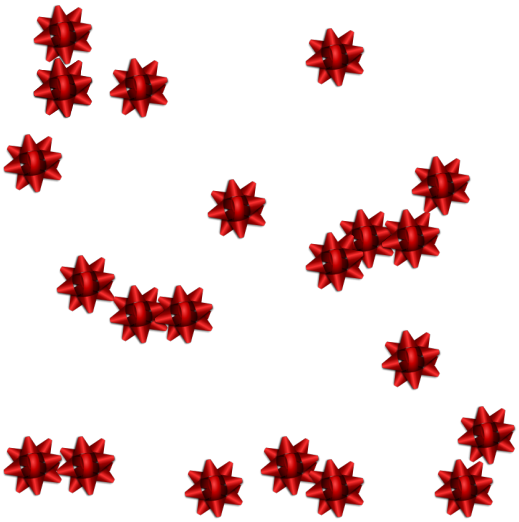

There are _____ bows in the group below.

Counting Christmas Objects (F) Answers

Name: _____ Date: _____

Count how many objects there are in each group.

1.

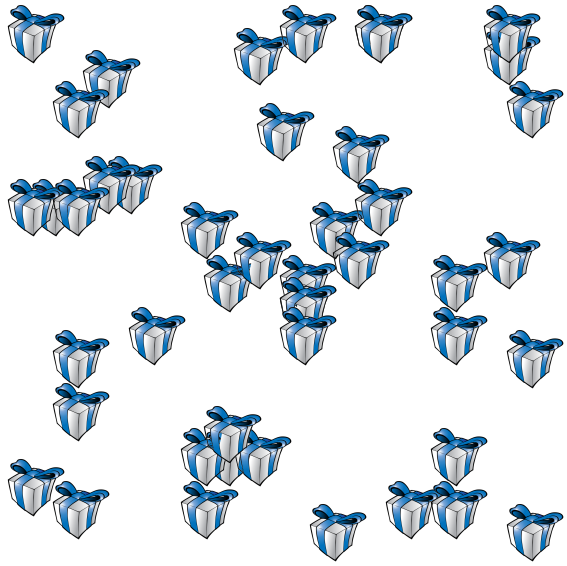

There are 44 presents in the group below.

2.

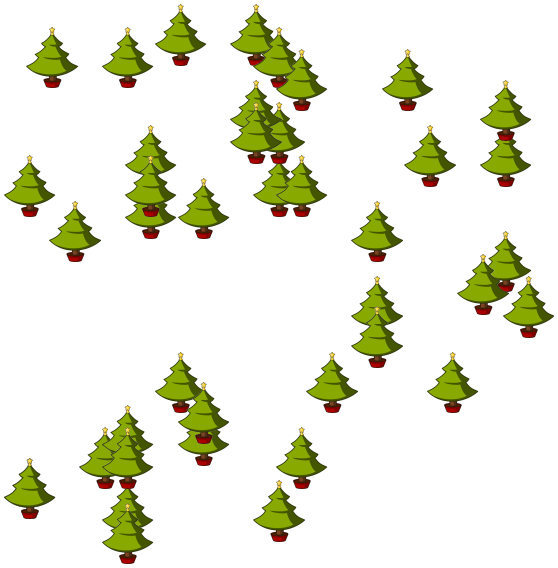

There are 40 Christmas trees in the group below.

3.

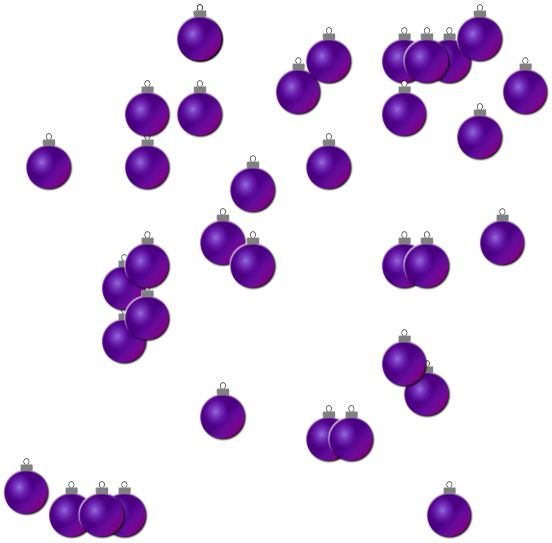

There are 35 baubles in the group below.

4.

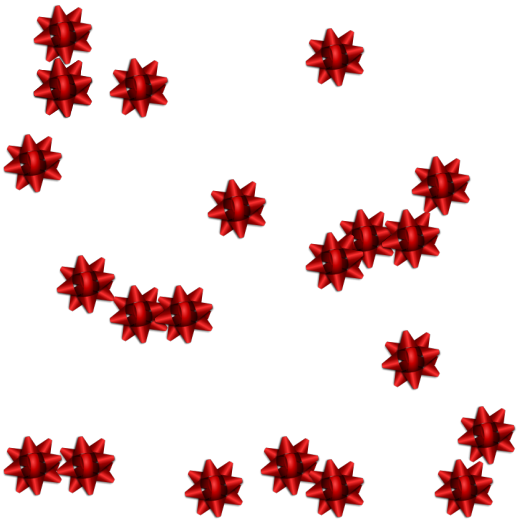

There are 21 bows in the group below.

Counting Christmas Objects (G)

Name: _____ Date: _____

Count how many objects there are in each group.

1.

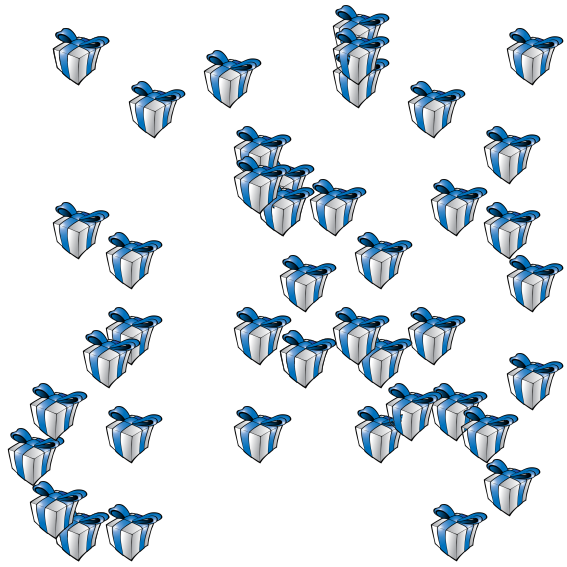

There are _____ presents in the group below.

2.

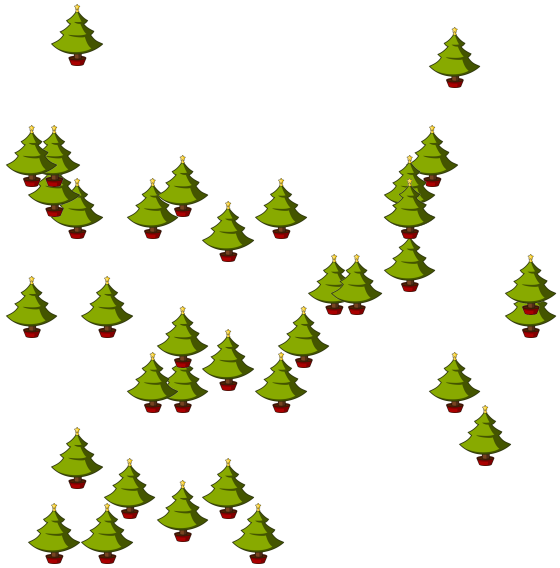

There are _____ Christmas trees in the group below.

3.

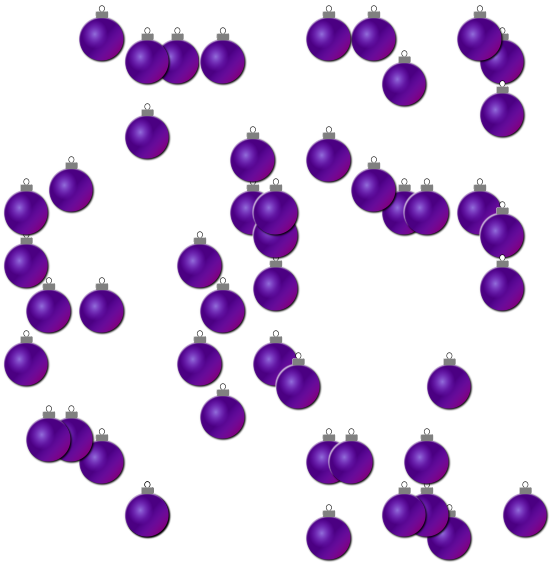

There are _____ baubles in the group below.

4.

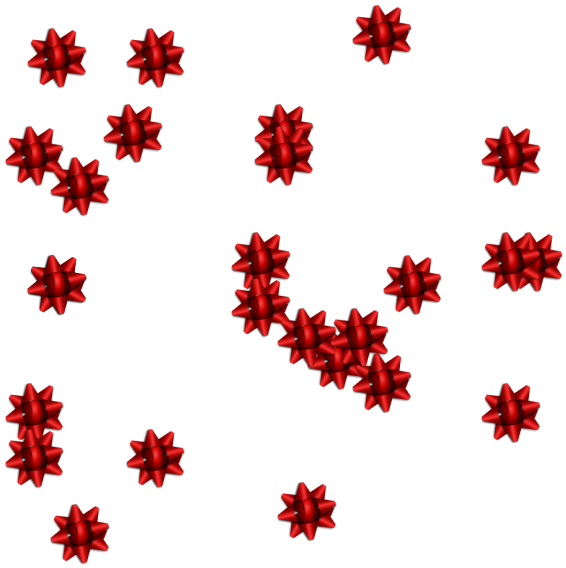

There are _____ bows in the group below.

Counting Christmas Objects (G) Answers

Name: _____ Date: _____

Count how many objects there are in each group.

1.

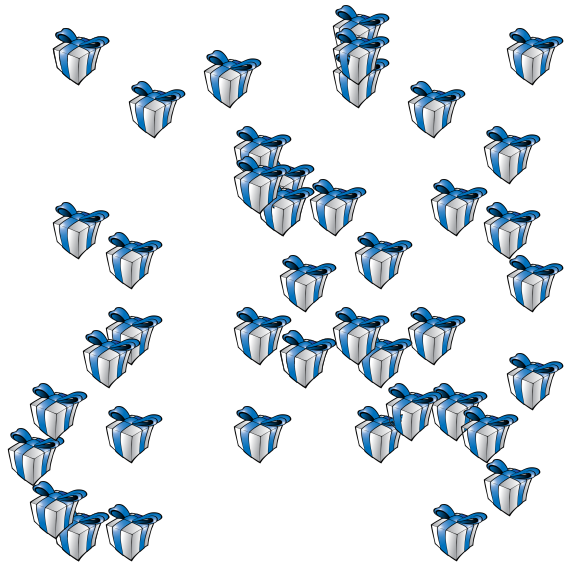

There are 42 presents in the group below.

2.

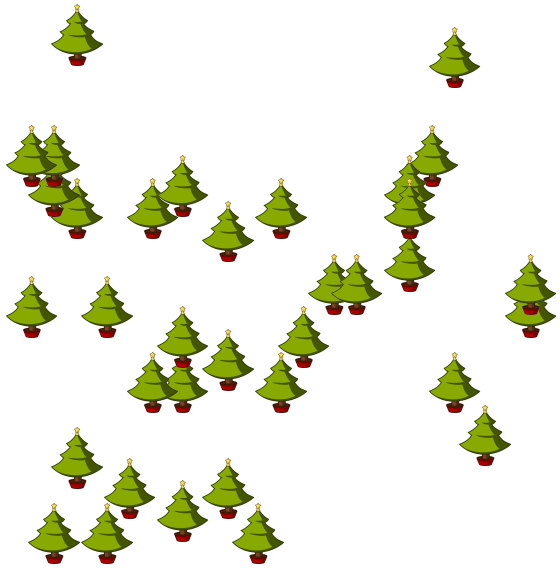

There are 36 Christmas trees in the group below.

3.

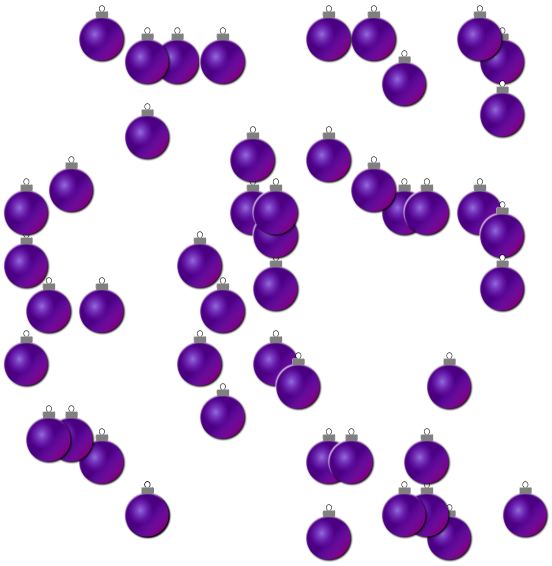

There are 48 baubles in the group below.

4.

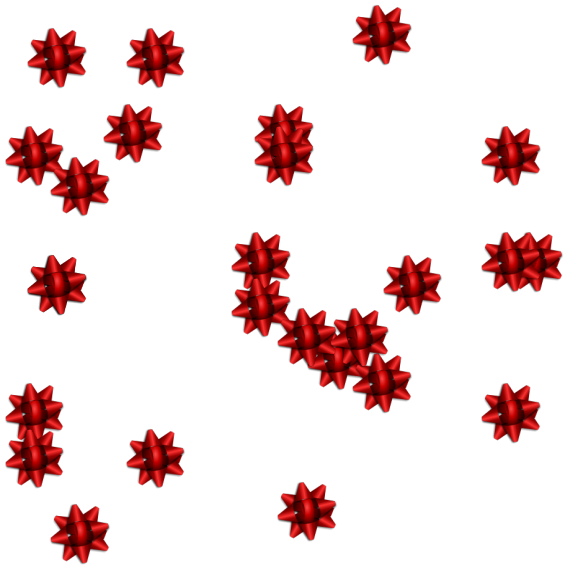

There are 25 bows in the group below.

Counting Christmas Objects (H)

Name: _____ Date: _____

Count how many objects there are in each group.

1.

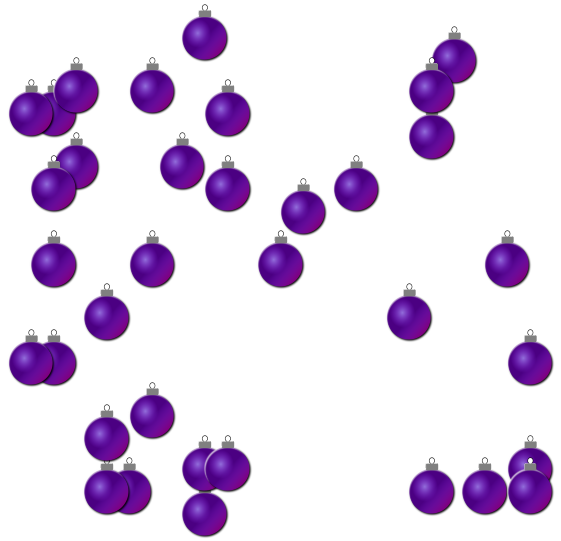

There are _____ baubles in the group below.

2.

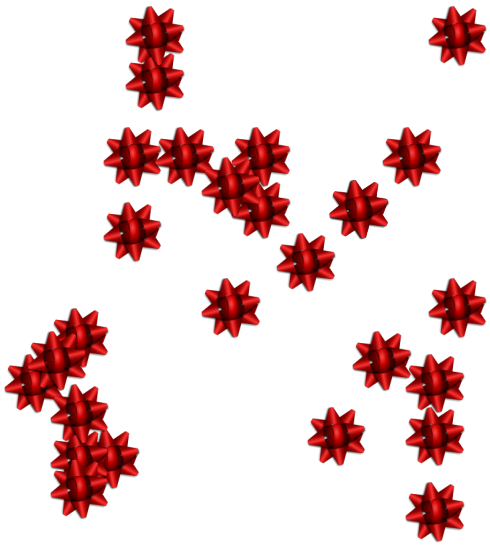

There are _____ bows in the group below.

3.

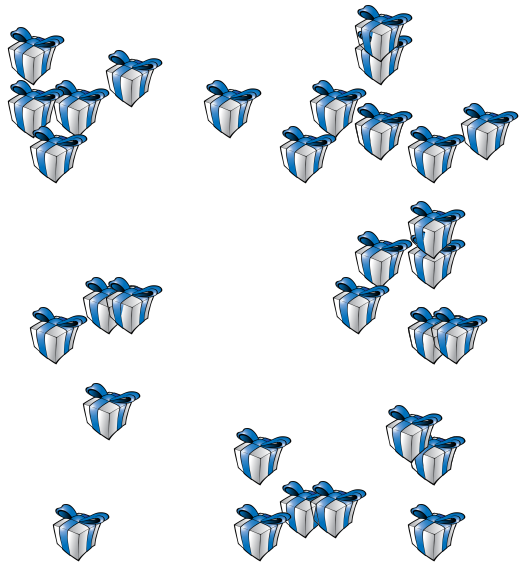

There are _____ presents in the group below.

4.

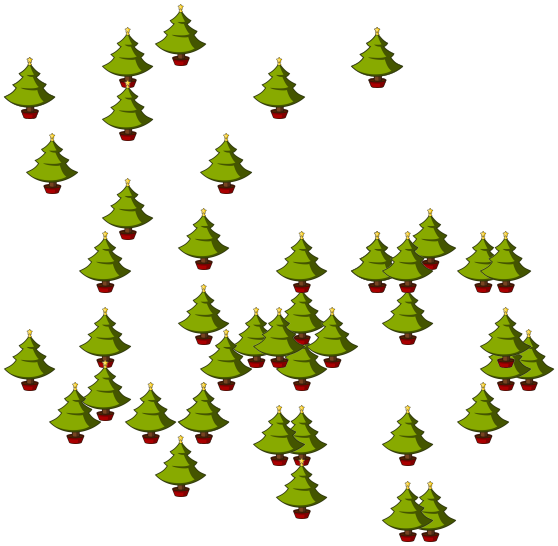

There are _____ Christmas trees in the group below.

Counting Christmas Objects (H) Answers

Name: _____ Date: _____

Count how many objects there are in each group.

1.

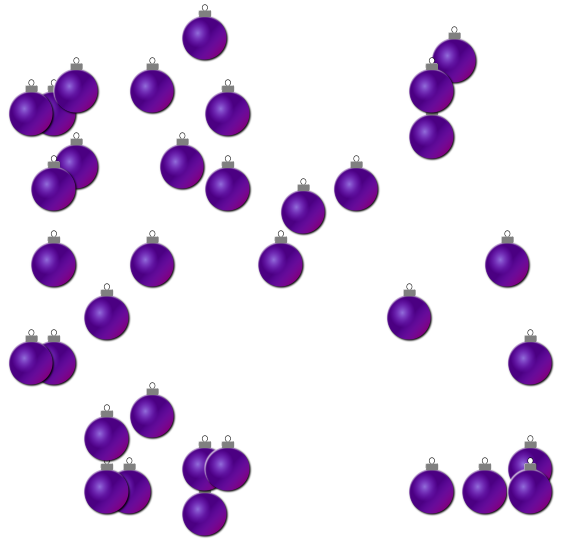

There are 35 baubles in the group below.

2.

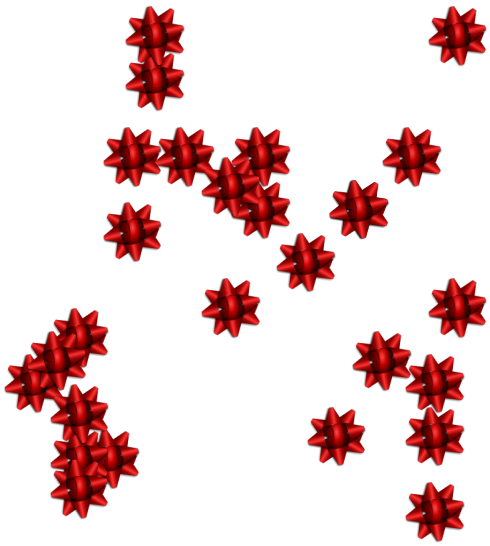

There are 26 bows in the group below.

3.

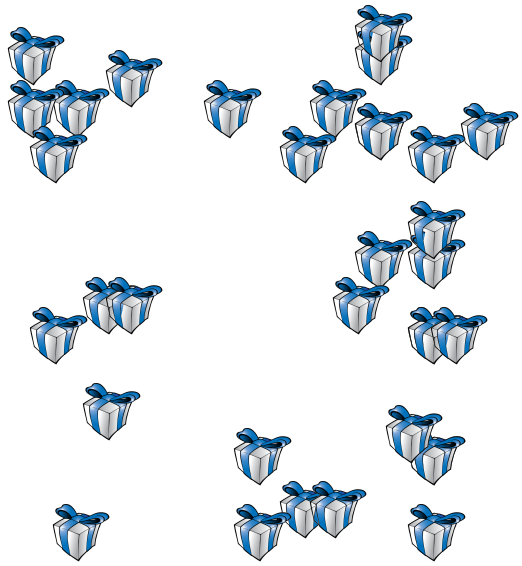

There are 31 presents in the group below.

4.

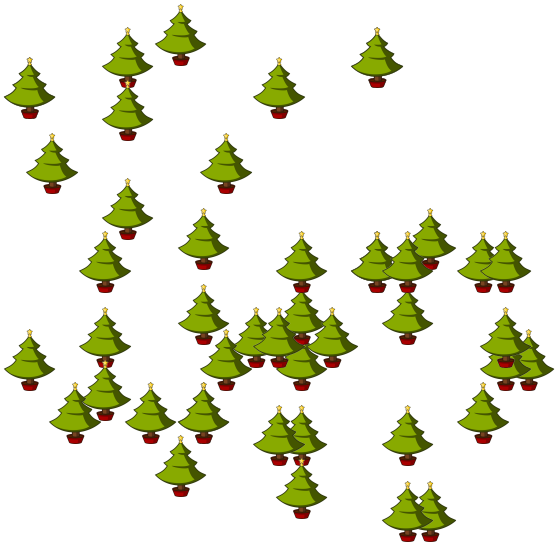

There are 43 Christmas trees in the group below.

Counting Christmas Objects (I)

Name: _____ Date: _____

Count how many objects there are in each group.

1.

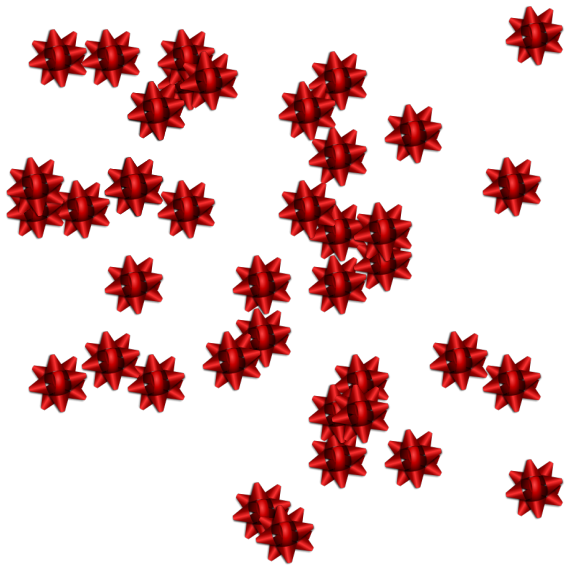

There are _____ bows in the group below.

2.

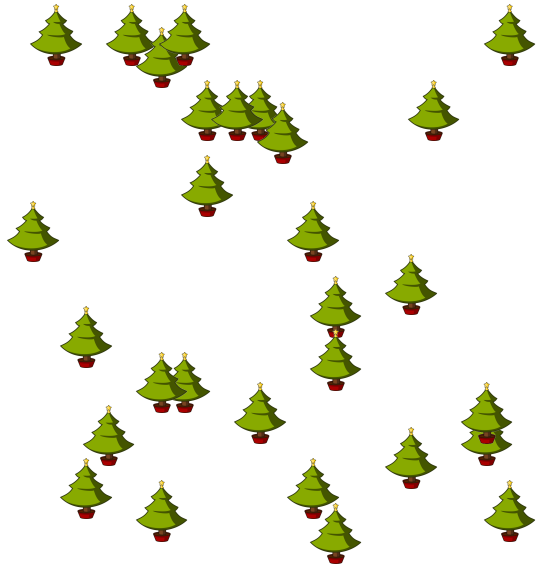

There are _____ Christmas trees in the group below.

3.

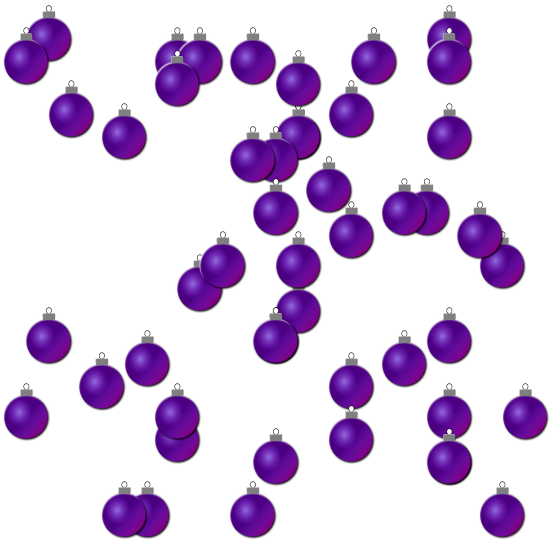

There are _____ baubles in the group below.

4.

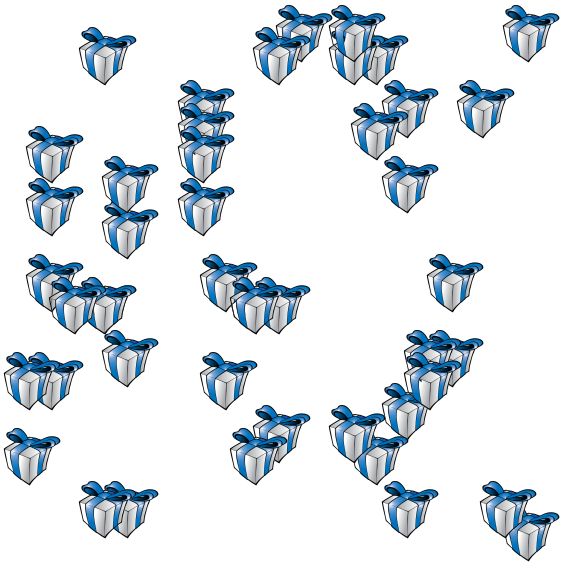

There are _____ presents in the group below.

Counting Christmas Objects (I) Answers

Name: _____ Date: _____

Count how many objects there are in each group.

1.

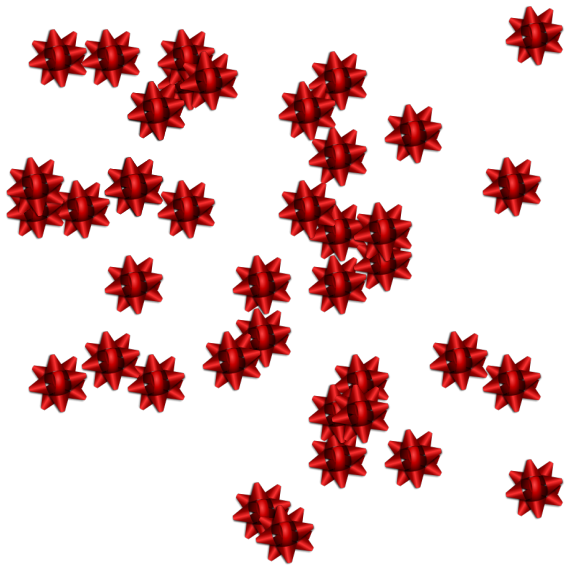

There are 39 bows in the group below.

2.

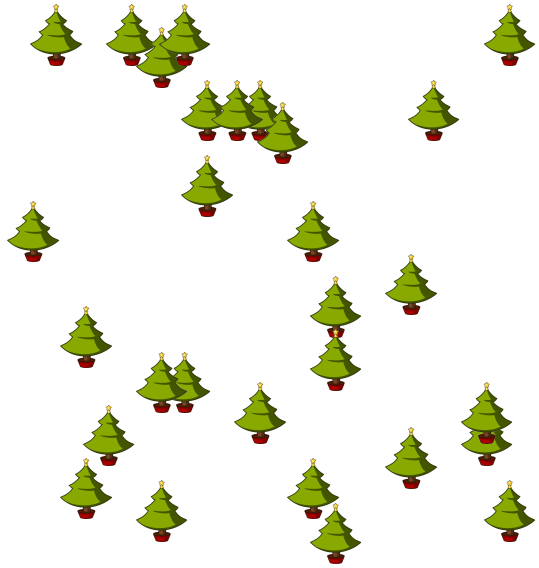

There are 29 Christmas trees in the group below.

3.

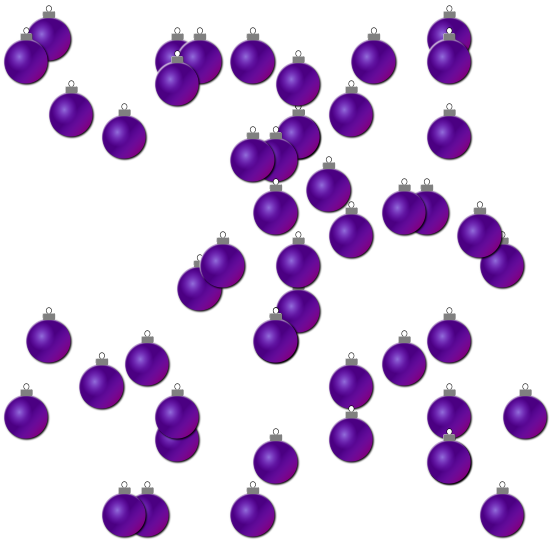

There are 47 baubles in the group below.

4.

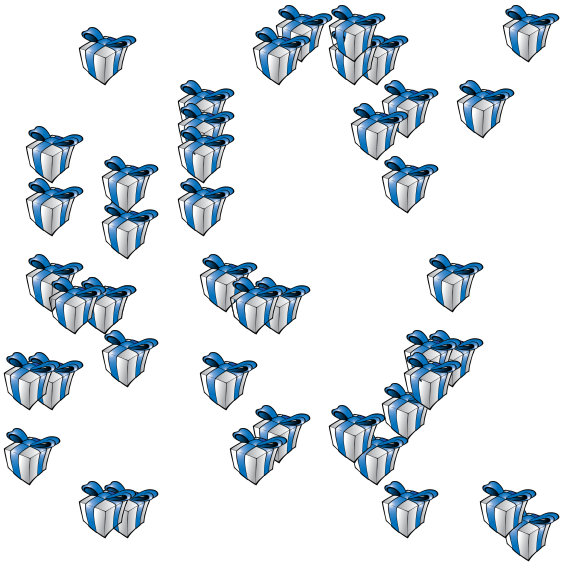

There are 44 presents in the group below.

Counting Christmas Objects (J)

Name: _____ Date: _____

Count how many objects there are in each group.

1.

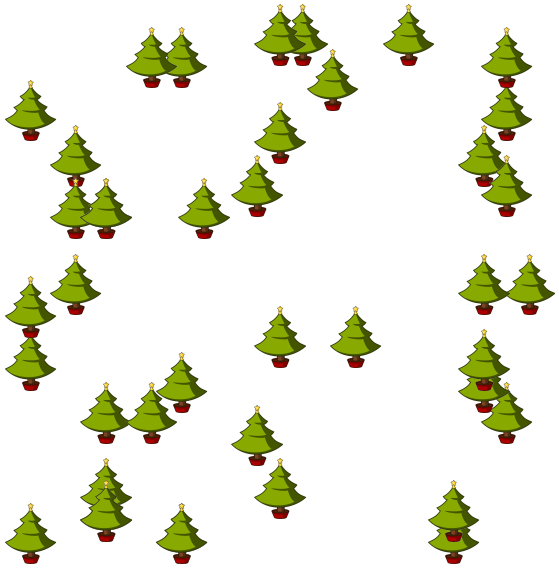

There are _____ Christmas trees in the group below.

2.

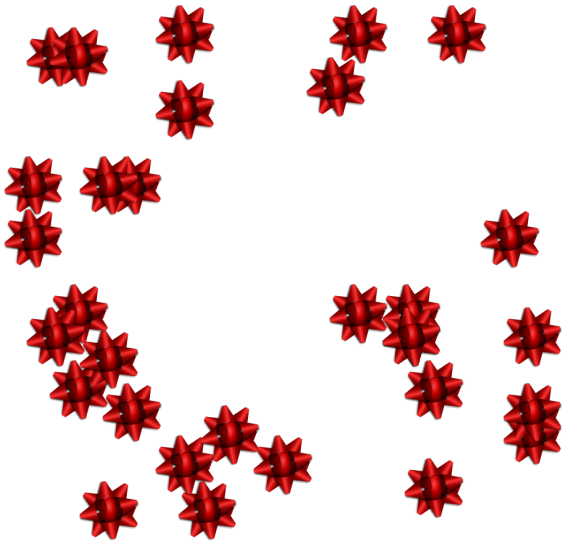

There are _____ bows in the group below.

3.

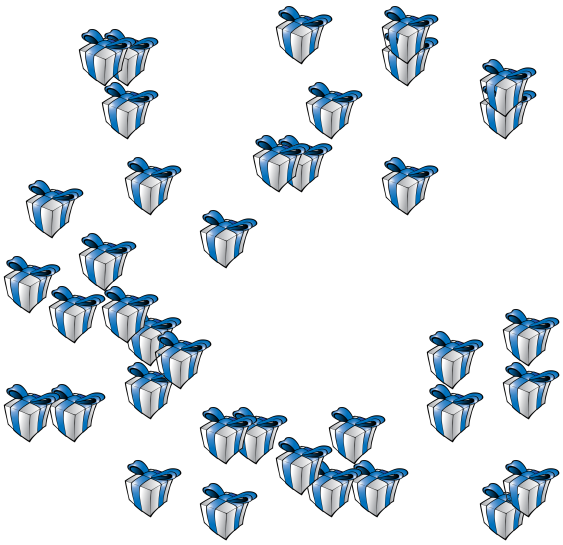

There are _____ presents in the group below.

4.

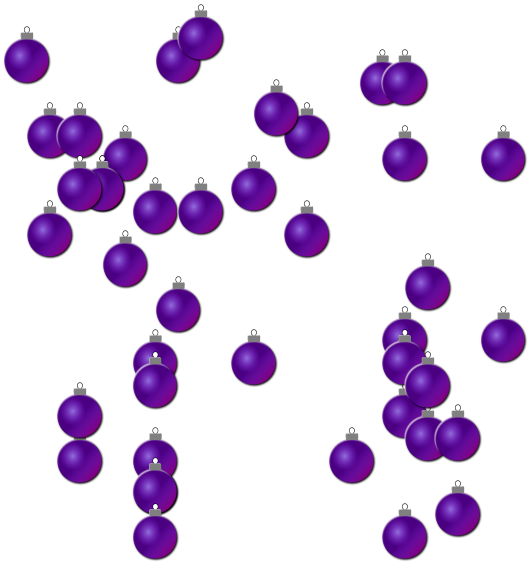

There are _____ baubles in the group below.

Counting Christmas Objects (J) Answers

Name: _____ Date: _____

Count how many objects there are in each group.

1.

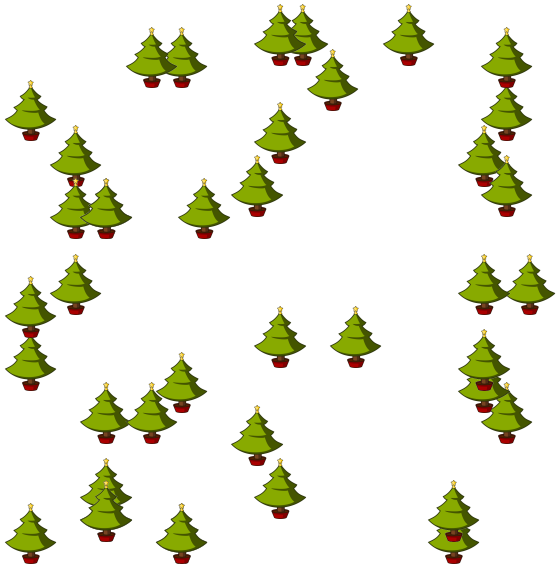

There are 39 Christmas trees in the group below.

2.

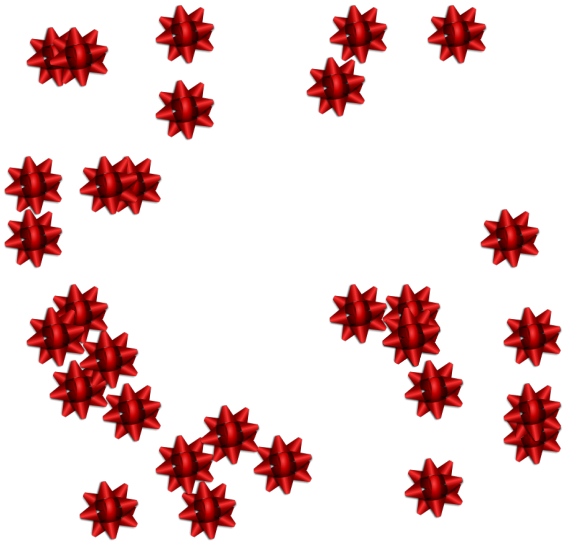

There are 31 bows in the group below.

3.

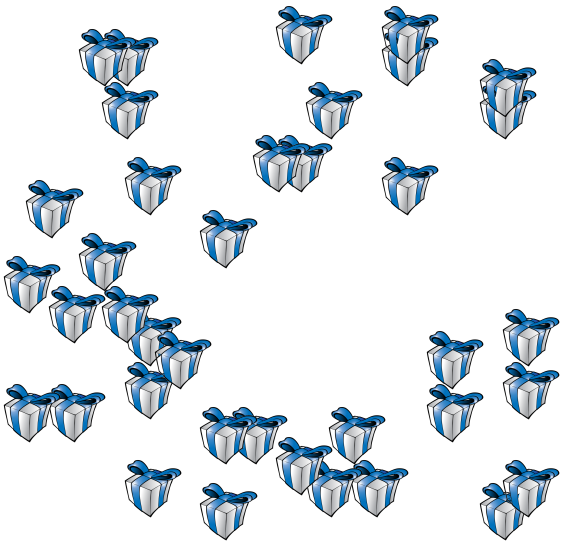

There are 38 presents in the group below.

4.

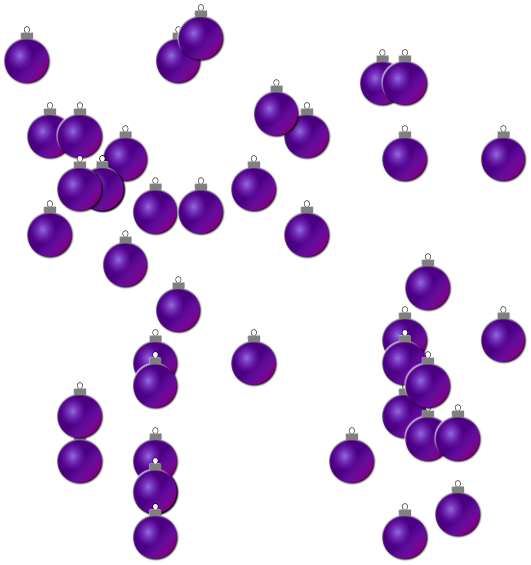

There are 40 baubles in the group below.