Base Ten Blocks—Counting Rods (B)

Instructions: The value of each rod is 10. What is the value of each set of rods?

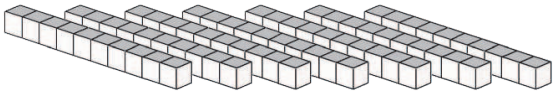

The value of the rods is ____.

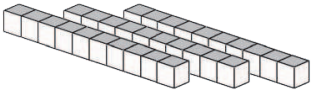

The value of the rods is ____.

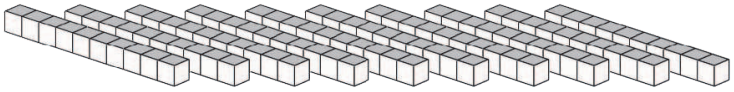

The value of the rods is ____.

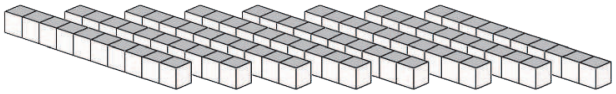

The value of the rods is ____.

More Free Math Worksheets at http://www.math-drills.com